LET'S STOP BULLYING WITH

BUDDY BUNNY

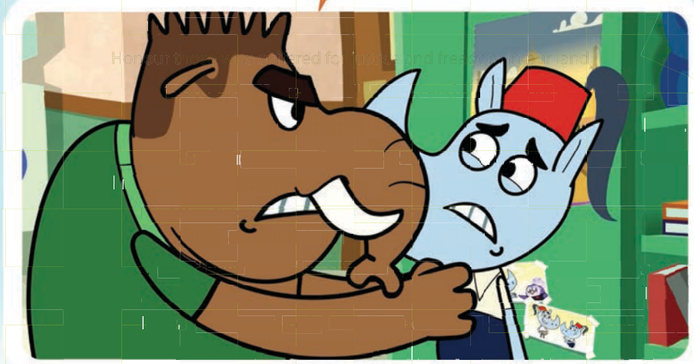

WHEN YOU'RE BEING BULLIED, BUDDY BUNNY SAYS...

STOP. TELL THE BULLY TO STOP

WALK. WALK AWAY

TALK. TALK TO AN ADULT YOU TRUST

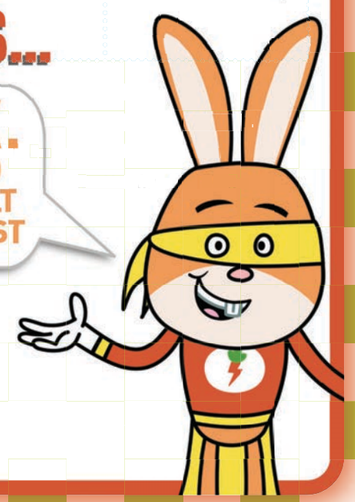

FOR RESOURCES ON BULLYING VISIT:

www.stopwalktalk.co.za

basic education
Department: Basic Education
REPUBLIC OF SOUTH AFRICA

mindset

Rainbow WORKBOOKS

ISBN 978-1-4315-0136-6

9 781431 501366

MATHEMATICS IN ENGLISH

GRADE 2 – BOOK 2 • TERMS 3 & 4

ISBN 978-1-4315-0136-6

THIS BOOK MAY NOT BE SOLD.

9th Edition

MATHEMATICS IN ENGLISH – Grade 2 Book 2

ISBN 978-1-4315-0136-6

Revised and CAPS aligned

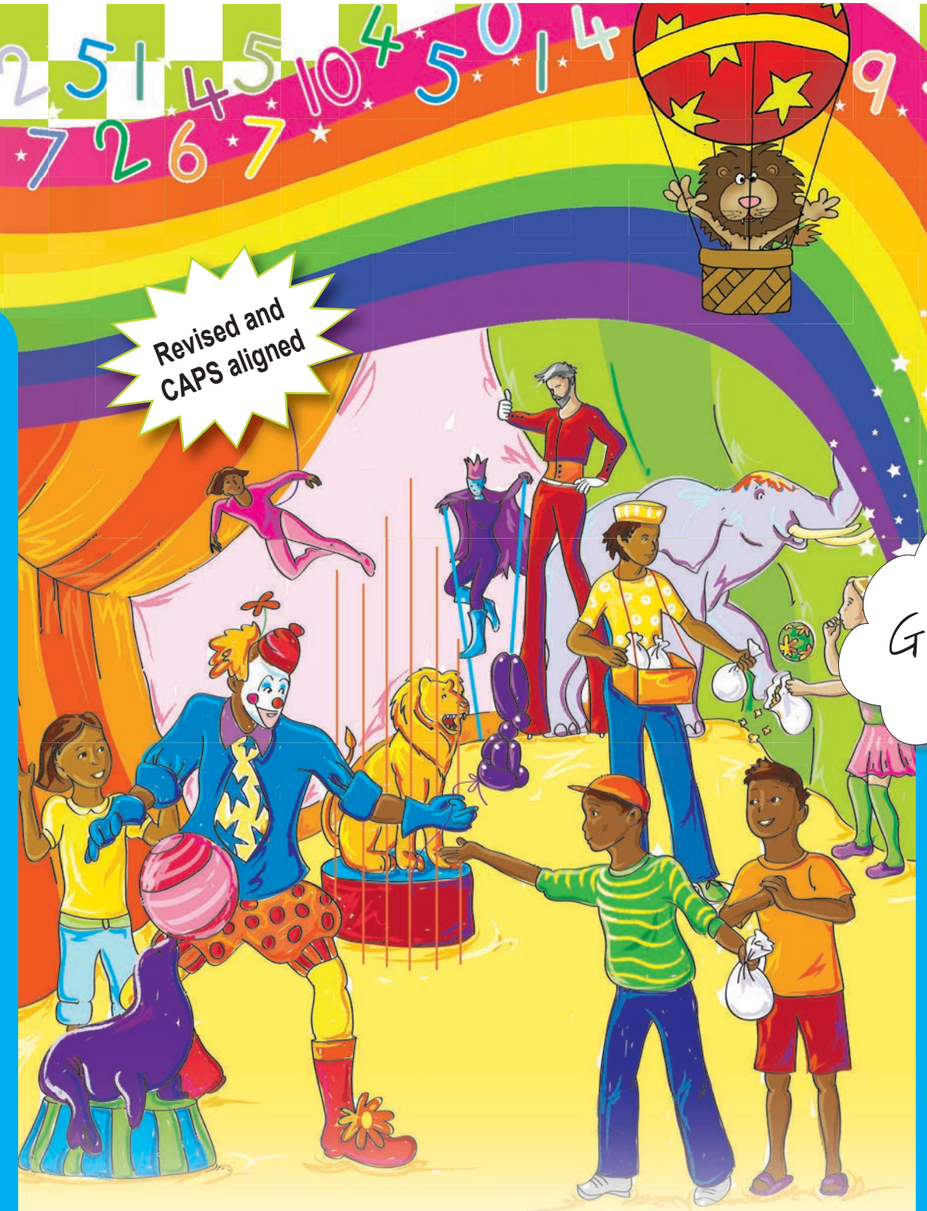

Grade 2

MATHEMATICS IN ENGLISH

Book 2
Terms 3 & 4

Name:

Class:

basic education
Department:
Basic Education
REPUBLIC OF SOUTH AFRICA

Contents

No	Worksheet Topic	Pg
65	Numbers 50 to 99	2
66	Numbers 100 to 150	4
67	Full, half full, empty	6
68	More capacity	8
69	Numbers 150 to 170	10
70	Counting and estimating (0 – 100)	12
71	More data	14
72	Addition: 0 to 50	16
73	Addition: 0 to 75	18
74	More addition: 0 to 75	20
75	Balls, boxes and cylinders	22
76	Slide, roll and build with 3-D objects	24
77	More addition and subtraction 0 to 75	26
78	More money	28
79	Note money	30
80	Time-patterns	32
81a	Hours and minutes	34
81b	Minutes and hours	36
82	Repeated addition	38
83	Multiply by 5	40
84	Multiply by 2	42
85a	Quarter past	44
85b	Time passes	46
86	Double up	48
87	Doubling and halving	50
88	More multiplication	52
89	Number patterns	54
90	Fractions – halves	56
91	Fractions – more halves	58
92	Position and views	60
93	More and more data	62
94a	Fractions – quarters	64
94b	Fractions – more quarters	66
95	Geometric patterns	68
96	Data sorting	70

No	Worksheet Topic	Pg
97	Numbers 150 to 180	72
98	Numbers 170 to 200	74
99	2-D shapes	76
100	Numbers 0 to 200	78
101	Addition and subtraction	80
102	Addition and subtraction again	82
103	Shape patterns	84
104	More addition and subtraction	86
105	Even more additon and subtraction	88
106	3-D objects	90
107	Even more data	92
108	Calculating money	94
109	Solve money problems	96
110	Grouping and sharing	98
111	Even more capacity	100
112	Number patterns	102
113	Multiply by 3	104
114	Mixed multiplication	106
115	More multiplication	108
116a	Days of the week	110
116b	Days, weeks and months	112
117	More number patterns	114
118	Equal sharing leading to fractions	116
119	Length	118
120	More heavier and lighter	120
121	More sharing leading to fractions	122
122	Fractions	124
123	More fractions	126
124	Symmetry and shapes	128
125	Arrays and fractions	130
126	A fraction of a collection of objects	132
127	Symmetry in patterns	134
128	More symmetry	136

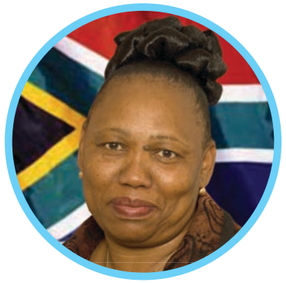

Mrs Angie Motshekga,
Minister of
Basic Education

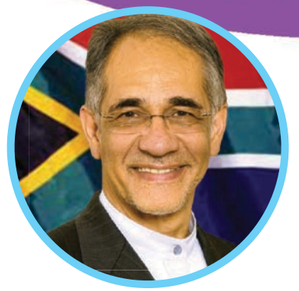

Mr Enver Surty,
Deputy Minister of
Basic Education

These workbooks have been developed for the children of South Africa under the leadership of the Minister of Basic Education, Mrs Angie Motshekga, and the Deputy Minister of Basic Education, Mr Enver Surty.

The Rainbow Workbooks form part of the Department of Basic Education's range of interventions aimed at improving the performance of South African learners in the first six grades. As one of the priorities of the Government's Plan of Action, this project has been made possible by the generous funding of the National Treasury. This has enabled the Department to make these workbooks, in all the official languages, available at no cost.

We hope that teachers will find these workbooks useful in their everyday teaching and in ensuring that their learners cover the curriculum. We have taken care to guide the teacher through each of the activities by the inclusion of icons that indicate what it is that the learner should do.

We sincerely hope that children will enjoy working through the book as they grow and learn, and that you, the teacher, will share their pleasure.

We wish you and your learners every success in using these workbooks.

Published by the Department of Basic Education
222 Struben Street
Pretoria
South Africa

© Department of Basic Education

Ninth edition 2019

ISBN 978-1-4315-0136-6

This book may not be sold.

The Department of Basic Education has made every effort to trace copyright holders but if any have been inadvertently overlooked the Department will be pleased to make the necessary arrangements at the first opportunity.

Grade 2

Rainbow WORKBOOKS

Mathematics

This book belongs to:

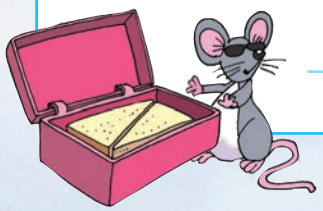

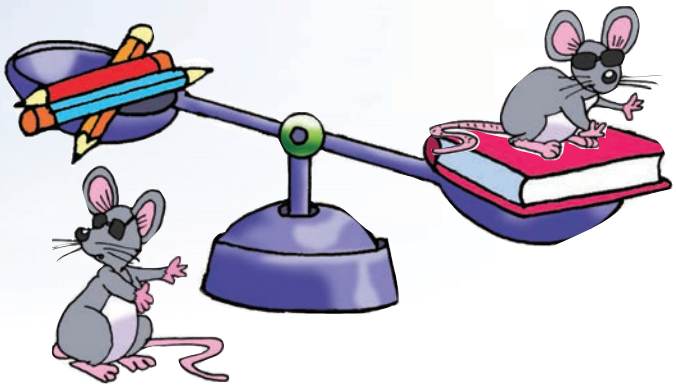

ENGLISH

Book 2

ENG NUM G2 BK2_BODY.indb 1 2014/07/03 10:31 PM

Date:

Numbers 50 to 99

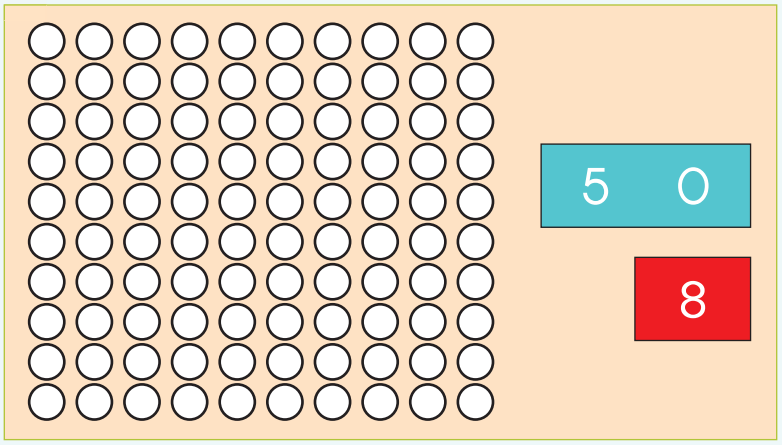

1 Colour in 58 circles.

2 Write an answer. The first example will guide you.

60 + 8 = 68 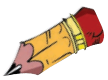 6 0 8	= 8 0 6	= 5 0 3
= 7 0 1	= 9 0 5	= 6 0 9

3 Write your answers for the above in words:

sixty-eight

ENG NUM G2 BK2_BODY.indb 2 2014/07/03 10:31 PM

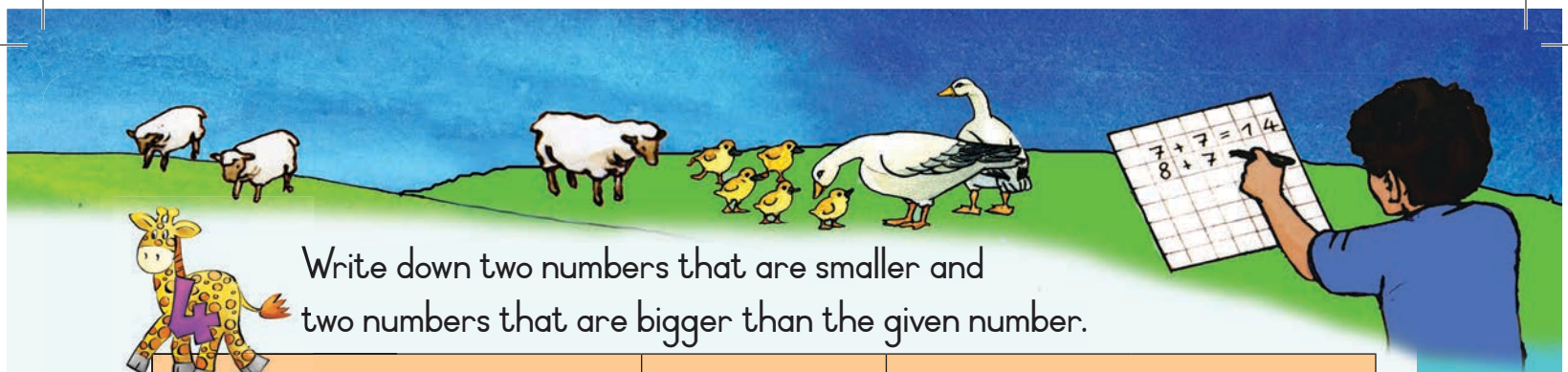

4 Write down two numbers that are smaller and two numbers that are bigger than the given number.

Smaller		Number	Bigger	
		55		
		63		
		88		
		95		
		71		

5 Complete these number lines.

80 81 82 [ ] [ ] [ ] 86 87 [ ] 89 90

60 59 58 [ ] [ ] [ ] [ ] [ ] [ ] [ ] 50

67 68 69 [ ] [ ] [ ] 73 74 [ ] [ ] 77

6 Cut three numbers between 50 and 99 from a magazine or newspaper. Paste them here.

Teacher:
Sign:
Date:

11 12 13 14 15 16 17 18 19 20

ENG NUM G2 BK2_BODY.indb 3 2014/07/03 10:31 PM

Numbers 100 to 150

Date:

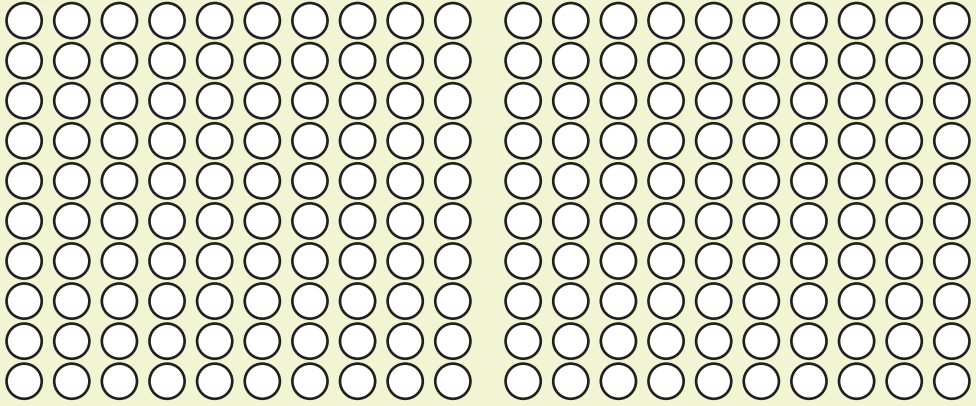

1 Colour in 139 circles.

1 0 0

3 0

9

2 Write a number sentence for:

1 0 0 2 0 8 100 + 20 + 8 = 128	1 0 0 4 0 9 =	1 0 0 4 0 2 =
1 0 0 5 0 =	1 0 0 2 0 7 =	1 0 0 3 0 5 =

3 What number comes between?

103 and 105? _____

139 and 141? _____

120 and 122? _____

150 and 148? _____

146 and 148? _____

ENG NUM G2 BK2_BODY.indb 4 2014/07/03 10:31 PM

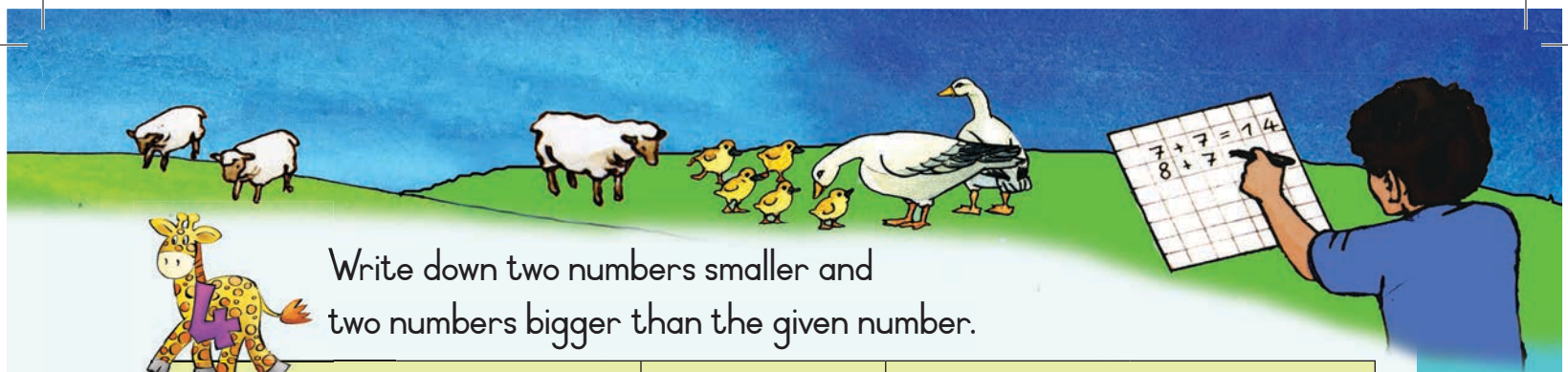

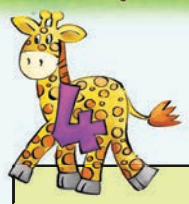

Write down two numbers smaller and two numbers bigger than the given number.

Smaller		Number	Bigger	
		123		
		145		
		108		
		141		
		134		

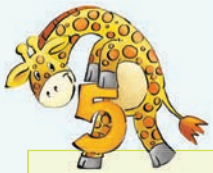

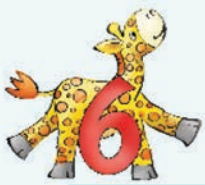

Complete these number lines.

150 151 ☐ 153 ☐ ☐ 156 ☐ ☐ ☐ 160

180 179 178 ☐ ☐ ☐ ☐ ☐ ☐ ☐ ☐

166 167 ☐ ☐ ☐ ☐ 172 ☐ ☐ 175 176

Cut three numbers between 100 and 150 from a magazine or newspaper. If you cannot find any, cut digits to make up the three numbers. Paste them here in order from smallest to biggest.

Teacher:
Sign:
Date:

11 12 13 14 15 16 17 18 19 20

ENG NUM G2 BK2_BODY.indb 5 2014/07/03 10:31 PM

Date:

Full, half full, empty

1 Talk about the bottles on the teacher's table.

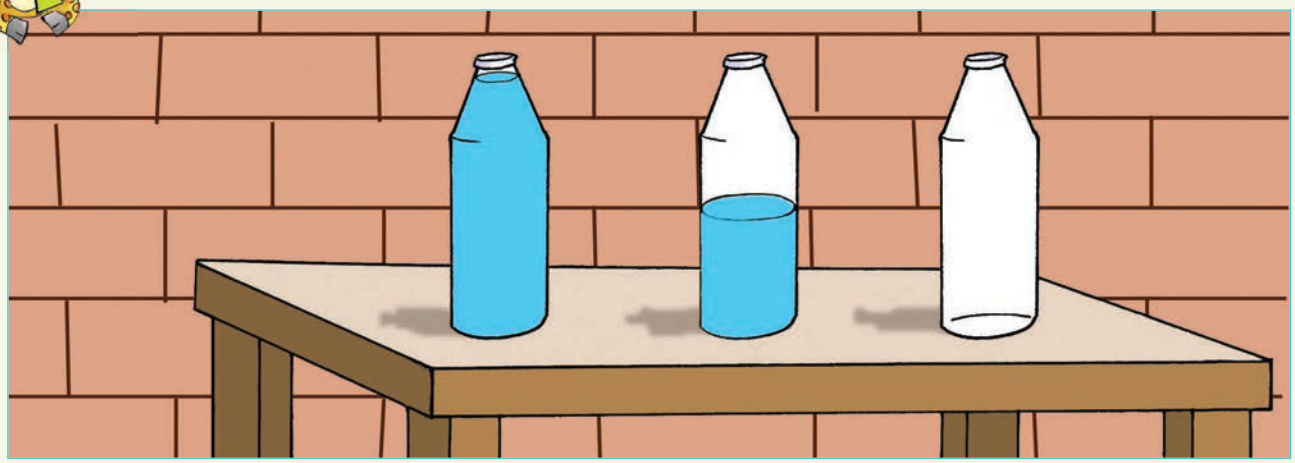

2 Say if the container is full, half full or empty.

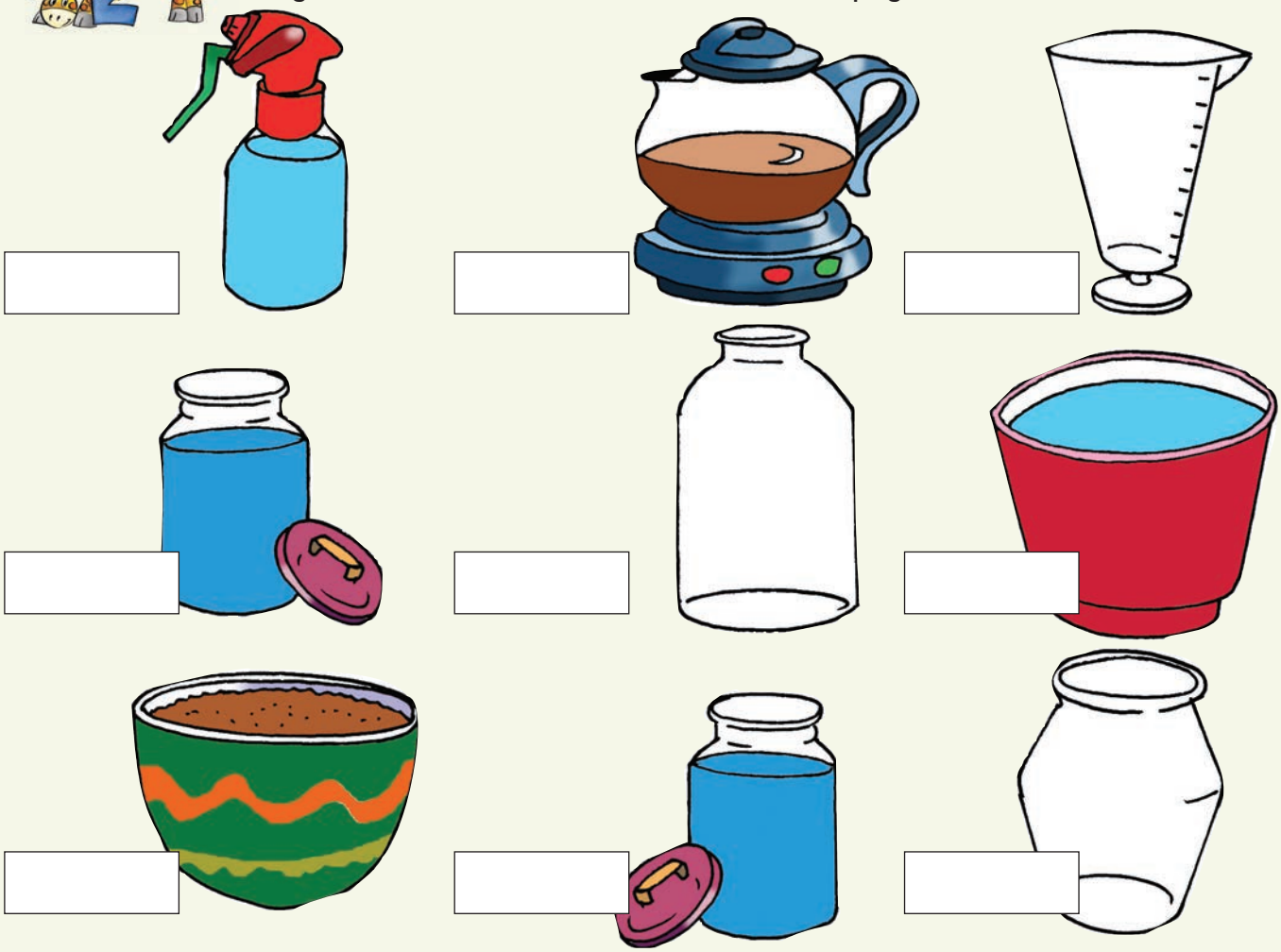

ENG NUM G2 BK2_BODY.indb 6 2014/07/03 10:31 PM

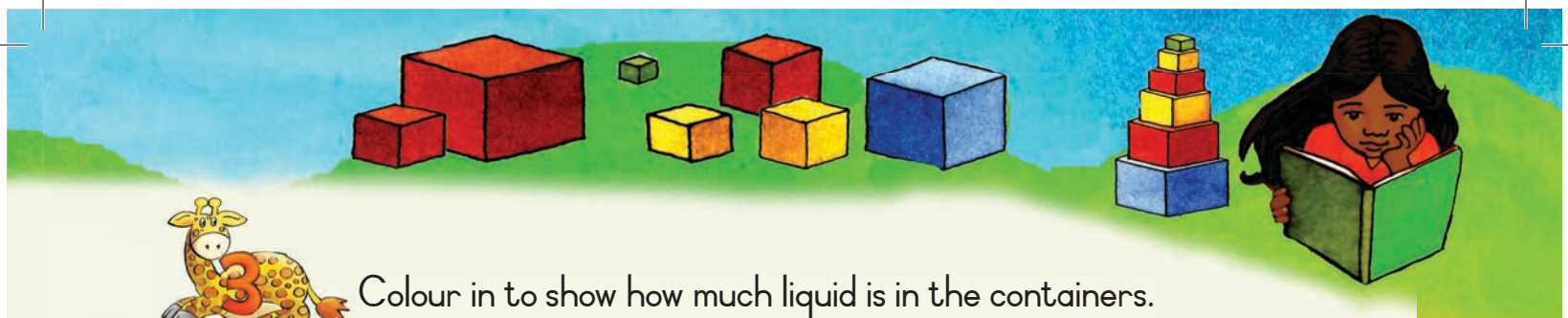

3 Colour in to show how much liquid is in the containers.

Full	Half full	Empty
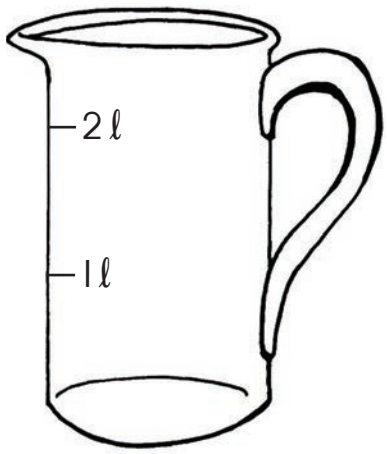	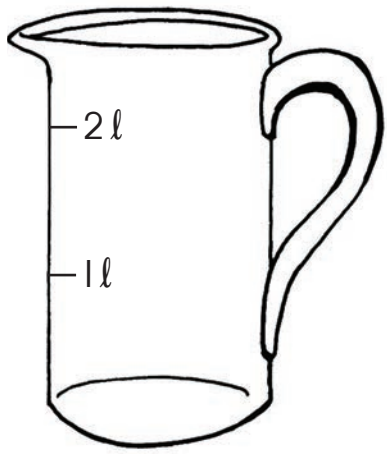	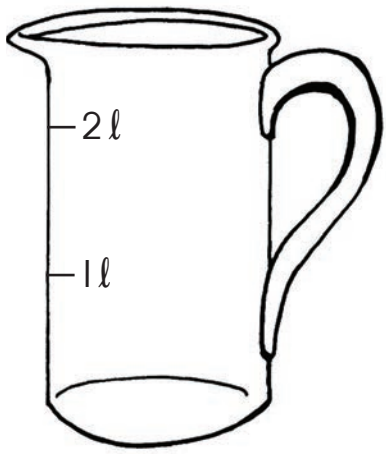

4 Draw three of your own containers. Each container can hold 4 litres. Then colour them to show that the container is:

Full	Half full	Empty

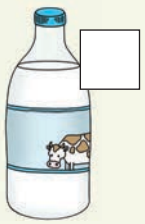

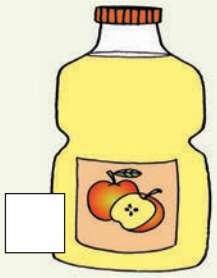

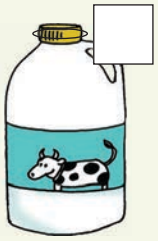

5 Which container holds the most?

Teacher:
Sign:
Date:

11 12 13 14 15 16 17 18 19 20

ENG NUM G2 BK2_BODY.indb 7 2014/07/03 10:31 PM

Date:

More capacity

Term 3

1 Look at the pictures. What are the children doing?

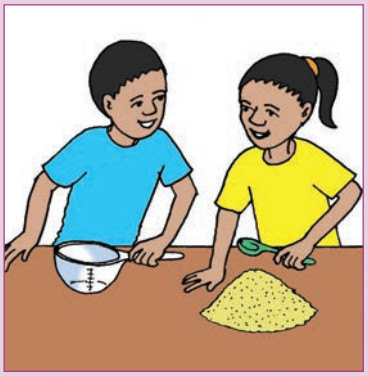

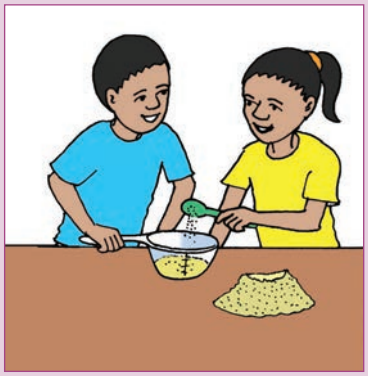

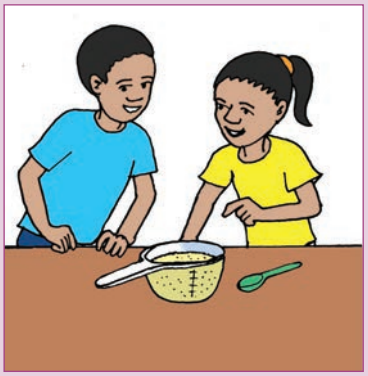

2 Up to where will the spoons fill the measuring cup? Colour in.

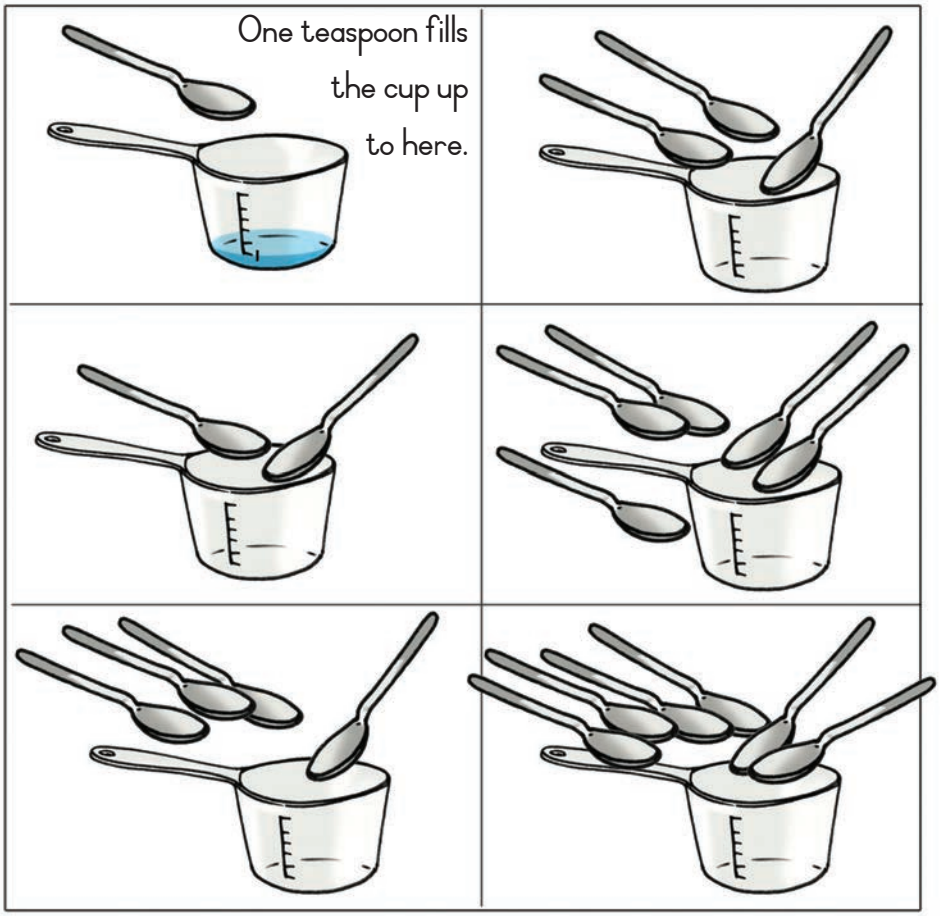

ENG NUM G2 BK2_BODY.indb 8 2014/07/03 10:31 PM

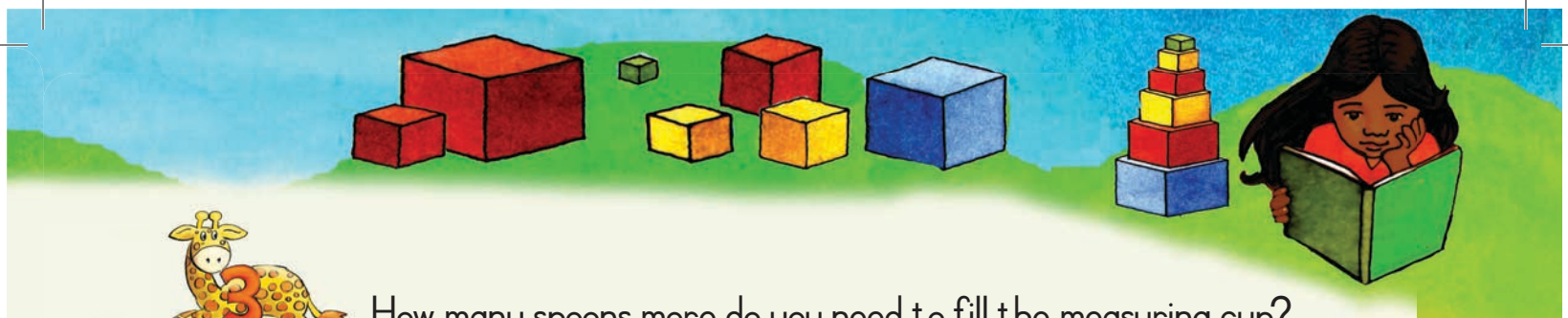

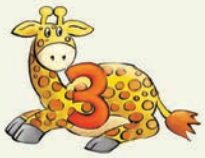

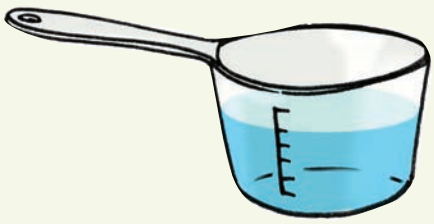

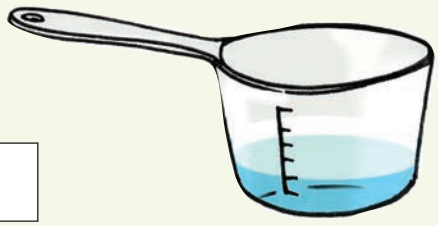

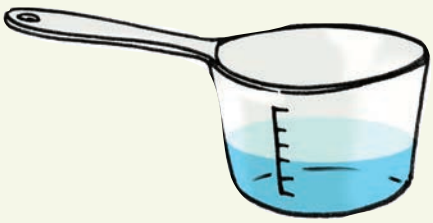

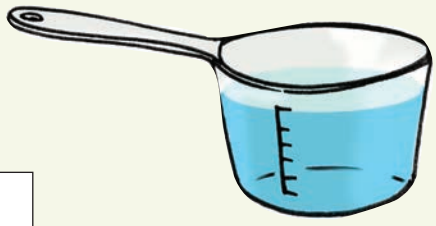

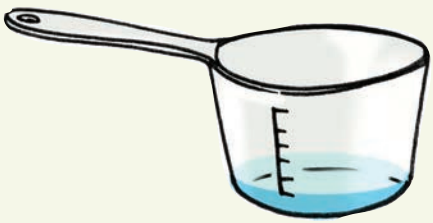

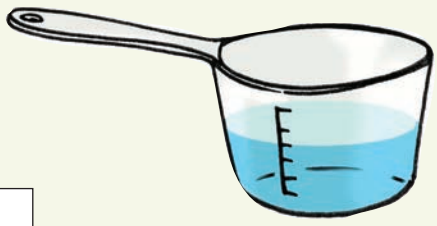

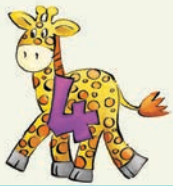

How many spoons more do you need to fill the measuring cup?

Gogo uses 2 cups of milk to make a pudding.
If she doubles the recipe, how much milk will she need?

Teacher:
Sign:
Date:

11 12 13 14 15 16 17 18 19 20

ENG NUM G2 BK2_BODY.indb 9 2014/07/03 10:31 PM

Date:

Numbers 150 to 170

Term 3

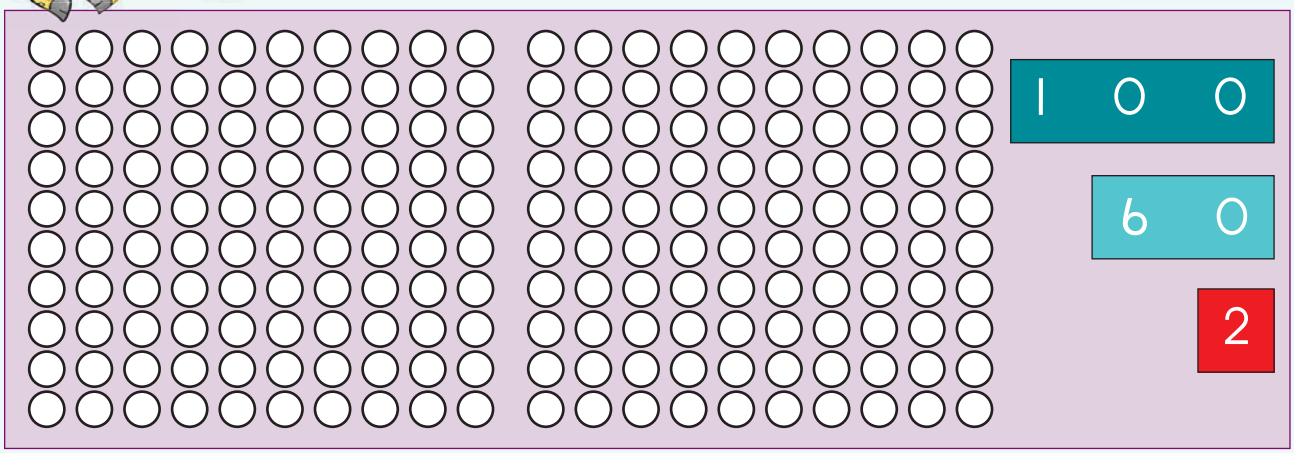

1 Colour in 162 circles.

2 Write a number for:

1 0 0 5 0 2 100 + 50 + 2 = 152	1 0 0 6 0 7 =	1 0 0 7 0 =
1 0 0 6 0 9 =	1 0 0 5 0 4 =	1 0 0 6 0 1 =

3 Which numbers come between:

150 and 155 _____

158 and 162 _____

170 and 165 _____

163 and 167 _____

172 and 166 _____

ENG NUM G2 BK2_BODY.indb 10 2014/07/03 10:31 PM

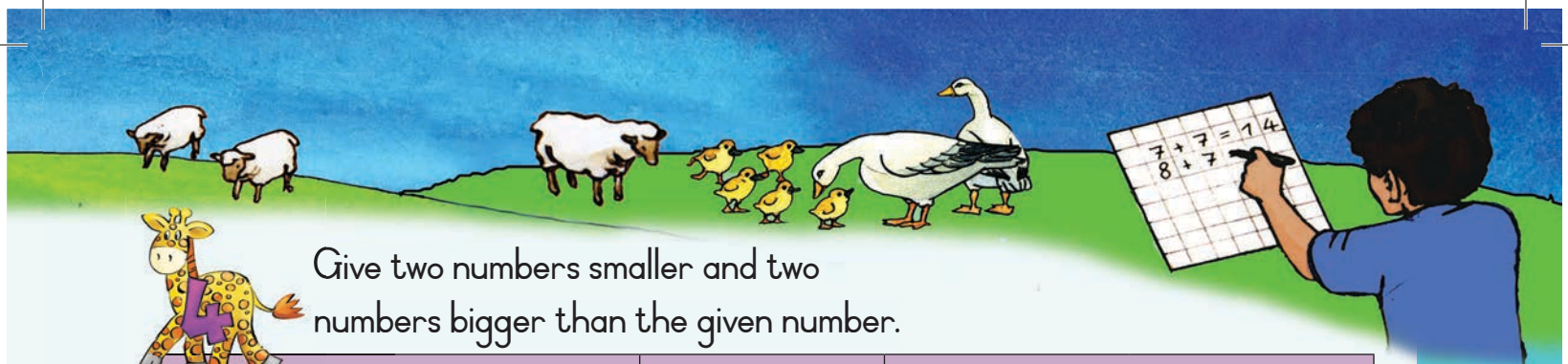

Give two numbers smaller and two numbers bigger than the given number.

Smaller		Number	Bigger	
		155		
		168		
		151		
		162		
		160		

Complete the number lines.

150 151 152 ☐ ☐ ☐ ☐ 157 158 ☐ ☐

154 155 156 ☐ ☐ ☐ ☐ ☐ ☐ ☐ ☐

160 ☐ 162 ☐ 164 165 ☐ ☐ ☐ ☐ 170

Cut three numbers between 150 and 170 from a magazine or newspaper. Paste them here from biggest to smallest.

Teacher:
Sign:
Date:

11 12 13 14 15 16 17 18 19 20

ENG NUM G2 BK2_BODY.indb 11 2014/07/03 10:31 PM

70

Counting and estimating (0 – 100)

Date:

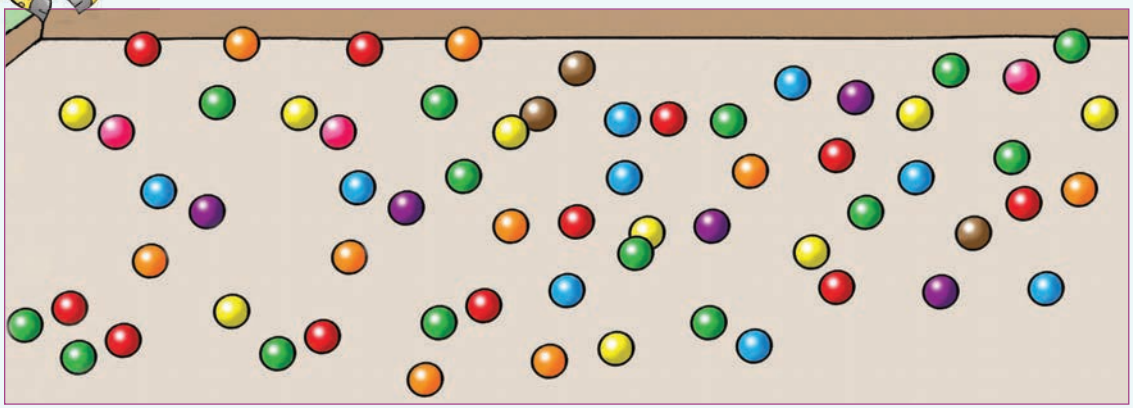

1 Estimate and then count the beads.

estimate

count

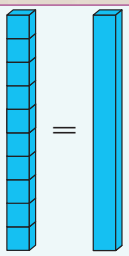

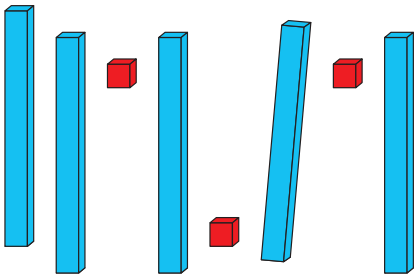

2 There are 10 blocks in the container.
Estimate and then count.

estimate

count

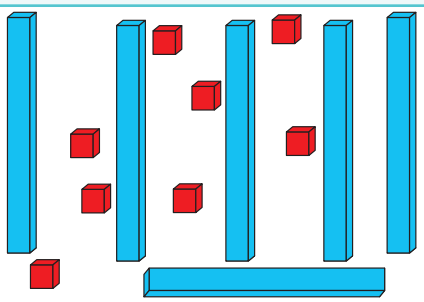

estimate

count

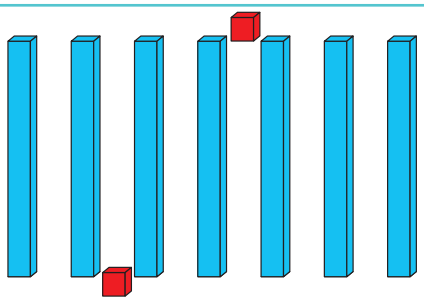

estimate

count

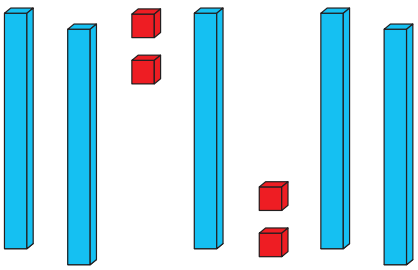

estimate

count

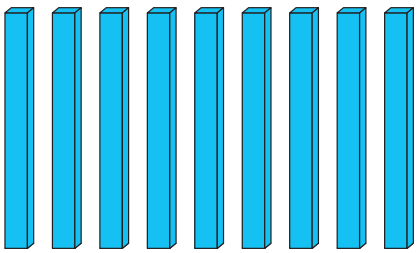

estimate

count

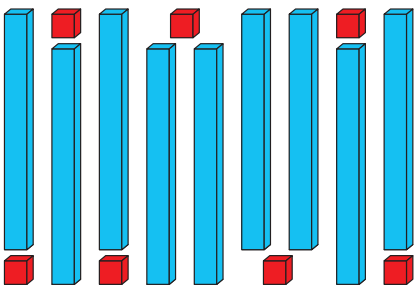

estimate

count

ENG NUM G2 BK2_BODY.indb 12 2014/07/03 10:31 PM

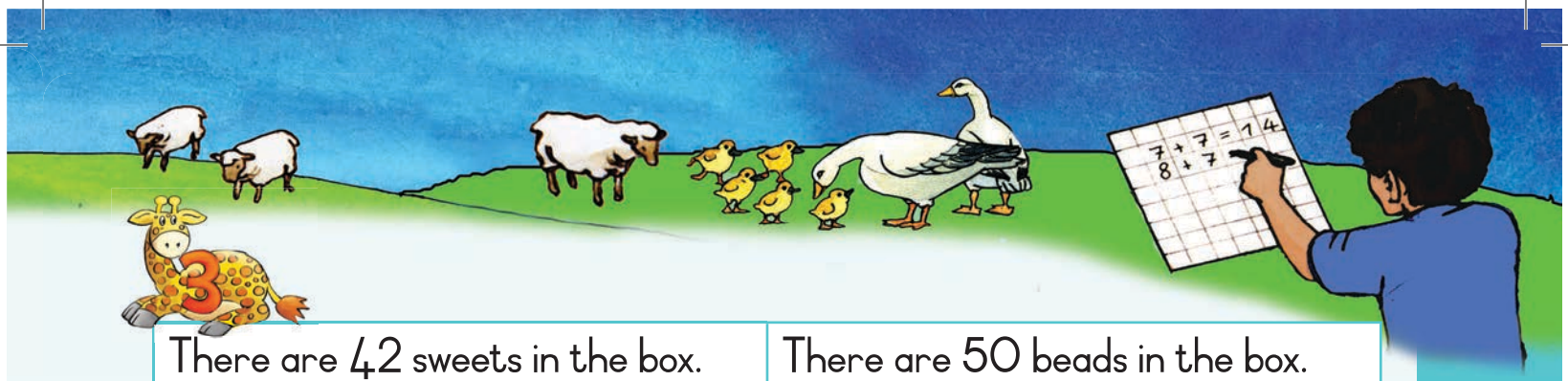

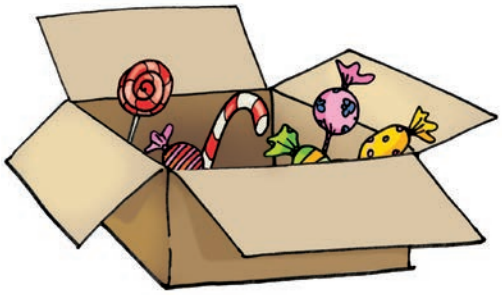

There are 42 sweets in the box.
How many are hidden?

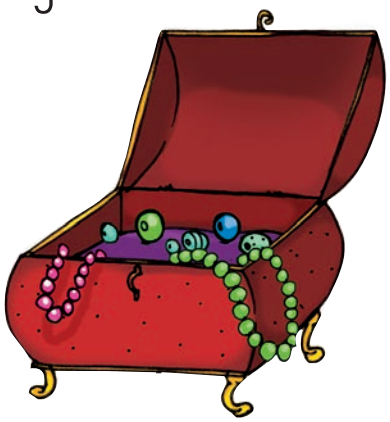

There are 50 beads in the box.
How many are hidden?

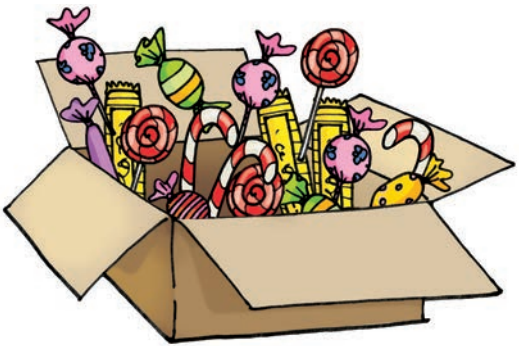

There are 78 sweets in the box.
How many are hidden?

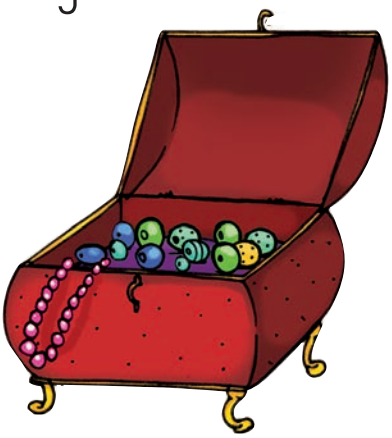

There are 100 beads in the box.
How many are hidden?

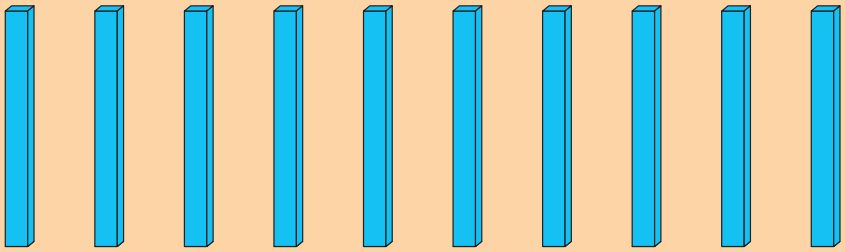

How fast can you do this?

Each container holds 10 blocks. How many blocks are here?

Teacher:
Sign:
Date:

11 12 13 14 15 16 17 18 19 20

ENG NUM G2 BK2_BODY.indb 13 2014/07/03 10:31 PM

Date:

More data

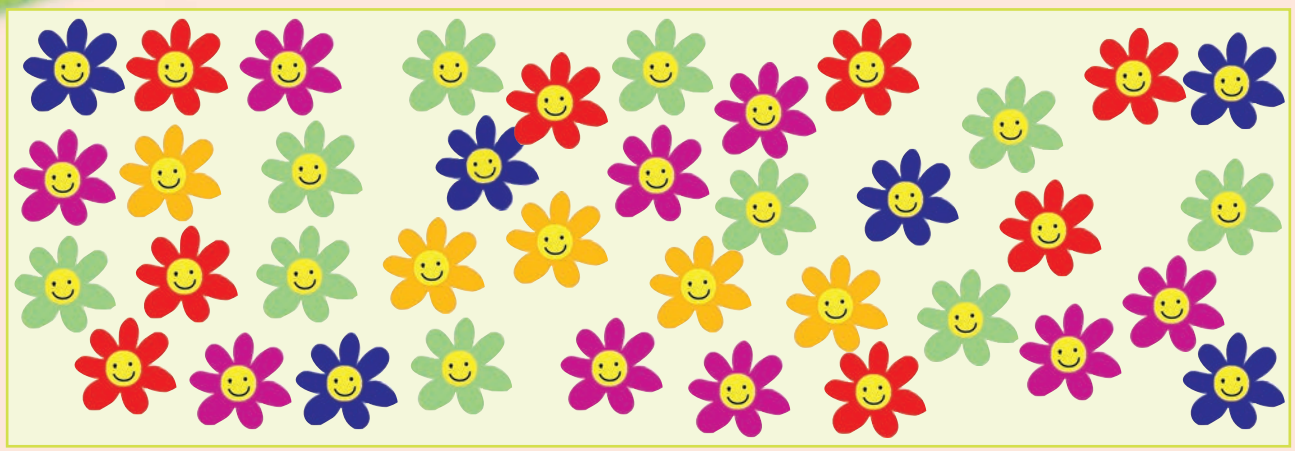

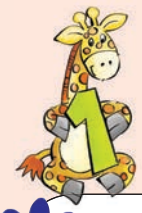

Sort the flowers. Make your own drawing. Write the total in the box.

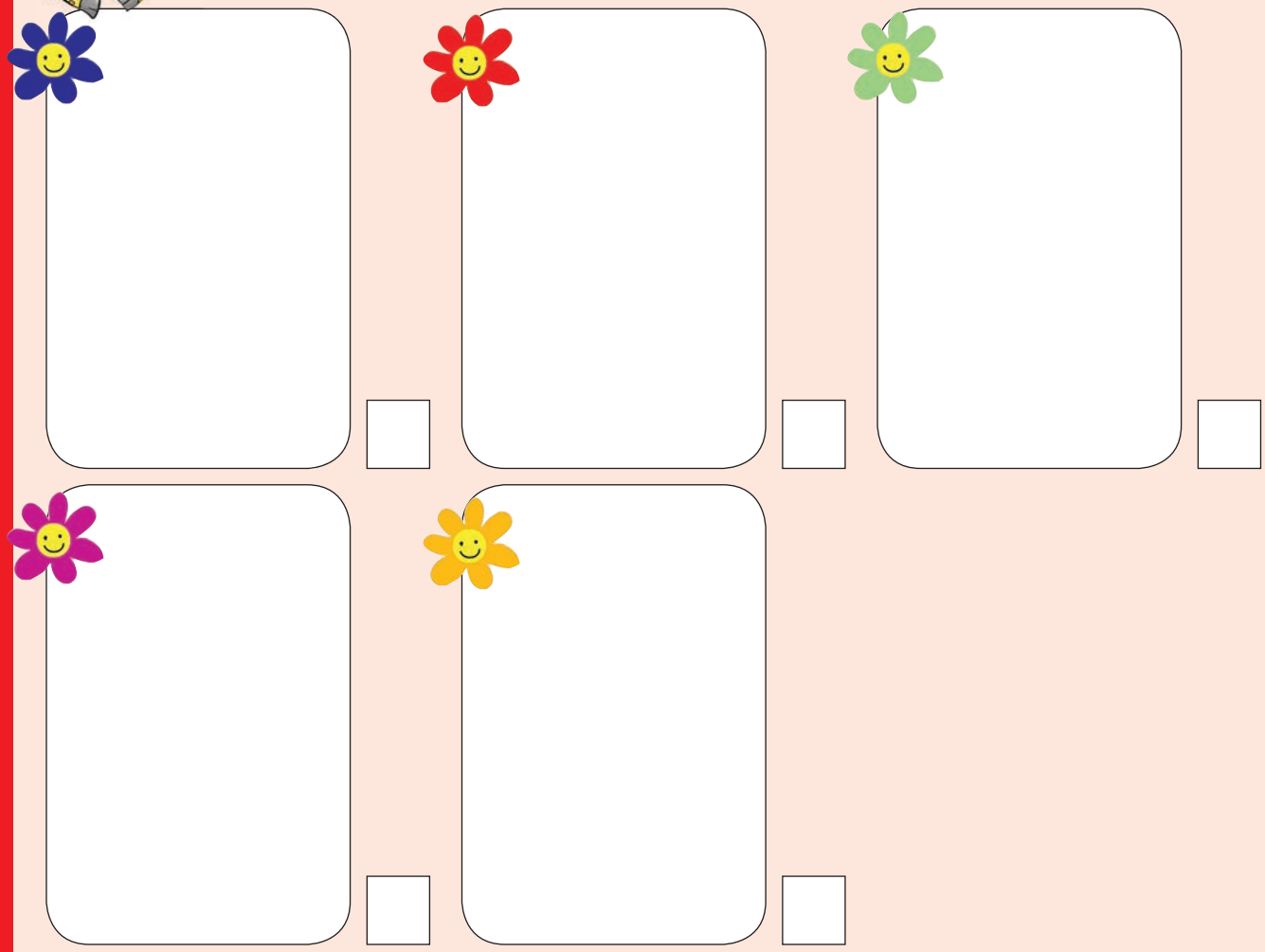

ENG NUM G2 BK2_BODY.indb 14 2014/07/03 10:31 PM

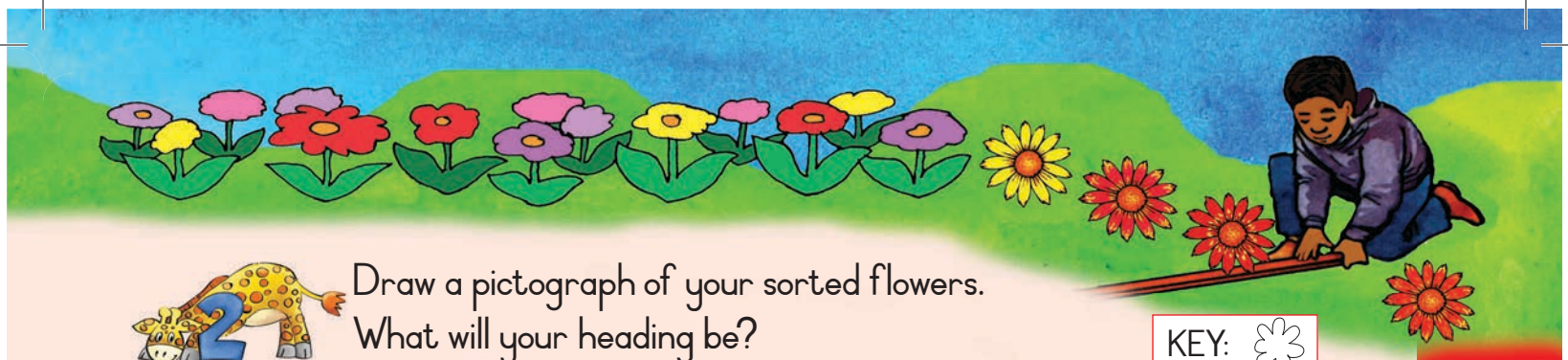

Draw a pictograph of your sorted flowers.
What will your heading be?

KEY:

Answer the following questions:

How many purple flowers are there? ____

How many red flowers are there? ____

How many green flowers are there? ____

How many pink flowers are there? ____

How many yellow flowers are there? ____

What is the most popular colour flower? ____

What is the least popular colour flower? ____

What is your favourite colour flower? ____

Teacher:
Sign:
Date:

11 12 13 14 15 16 17 18 19 20

ENG NUM G2 BK2_BODY.indb 15 2014/07/03 10:31 PM

Date:

Addition: 0 to 50

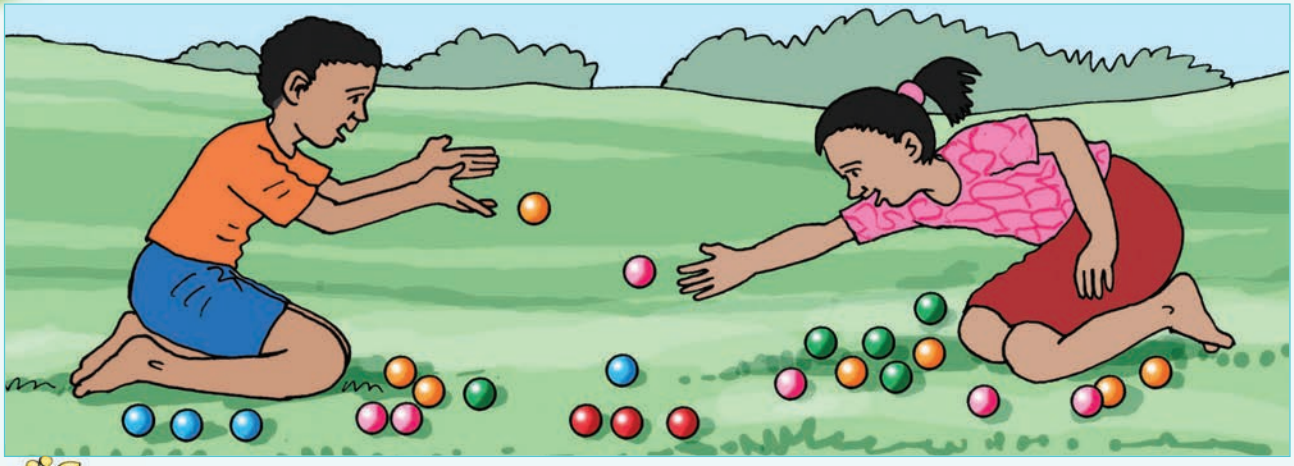

Look at the picture and add the marbles.

red	+	blue		+		=		
green	+	blue		+		=		
pink	+	blue		+		=		
green	+	orange		+		=		
red	+	green		+		=		

Match the cards with the correct sums. Draw a line from the sum to the correct cards.

2	5	3	7
1 0	2 0	3 0	4 0

7 + 40 = 47	10 + 2 = 12	20 + 5 = 25	3 + 30 = 33

ENG NUM G2 BK2_BODY.indb 16 2014/07/03 10:31 PM

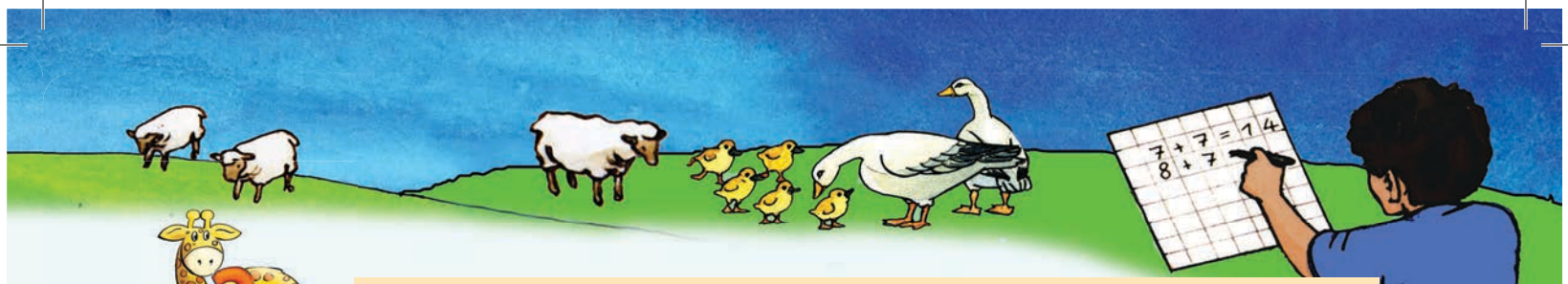

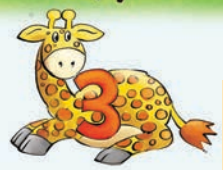

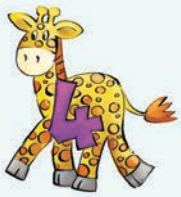

Add.

10	+	3	=	30	+	2	=
20	+	5	=	30	+	7	=
40	+	1	=	20	+	6	=
10	+	4	=	40	+	8	=
30	+	9	=				

Add.

16 + 13

6	+	3	=	9
10		10		20

16	+	13	=	29

24 + 12

4	+	2	=	
20		10		

	+		=	

37 + 11

7	+	1	=	
30		10		

	+		=	

25 + 23

5	+	3	=	
20		20		

	+		=	

36 + 12

6	+	2	=	
30		10		

	+		=	

28 + 21

8	+	1	=	
20		20		

	+		=	

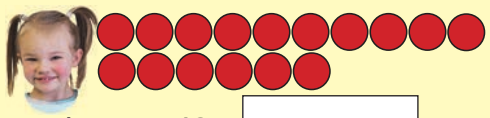

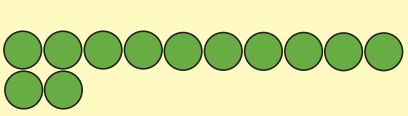

Lisa has 16 counters and Aakar has 12.

What is the total?

Teacher:

Sign:

Date:

11 12 13 14 15 16 17 18 19 20

ENG NUM G2 BK2_BODY.indb 17 2014/07/03 10:31 PM

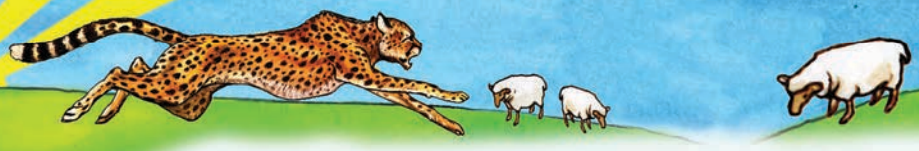

Date:

Addition: 0 to 75

1 What is the total of each block?

1 10	6 20	3 20	4 40
5 10	2 10	5 30	4 30

2 Add.

12 + 11

[ ] [ ] + [ ] [ ]

= [ ] + [ ] + [ ] + [ ]

= [ ] + [ ]

= [ ]

23 + 41

[ ] [ ] + [ ] [ ]

= [ ] + [ ] + [ ] + [ ]

= [ ] + [ ]

= [ ]

3 Complete.

28	+	11	=	2	8	+	1	0	+	1	=	38	+	1	=	39
34	+	12	=	3	4	+	1	0	+	2	=		+		=	
43	+	23	=	4	3	+	2	0	+	3	=		+		=	
45	+	23	=	4	5	+	2	0	+	3	=		+		=	
56	+	11	=	5	6	+	1	0	+	1	=		+		=	

ENG NUM G2 BK2_BODY.indb 18 2014/07/03 10:31 PM

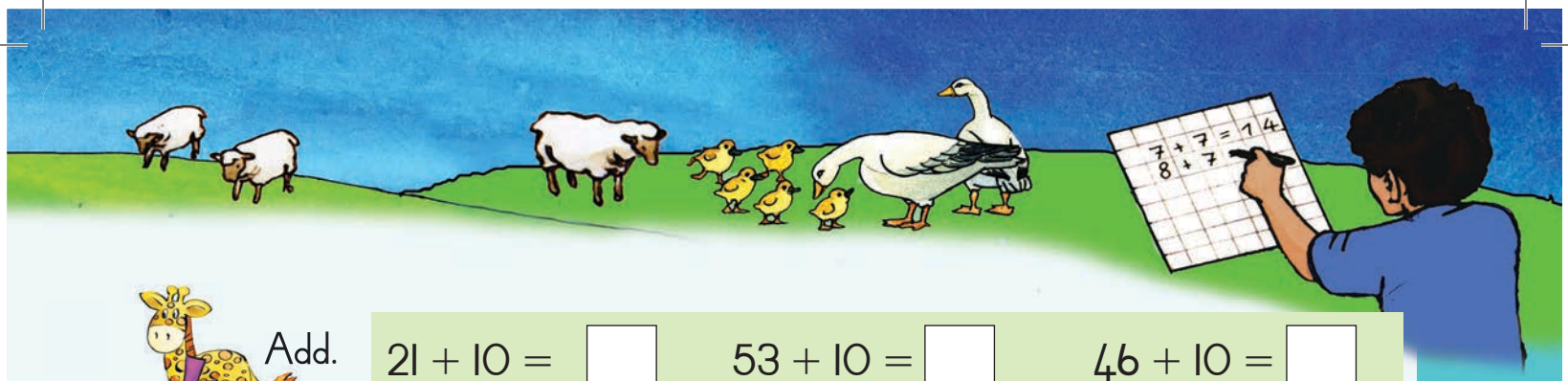

4 Add.

21 + 10 = ☐	53 + 10 = ☐	46 + 10 = ☐
68 + 10 = ☐	37 + 10 = ☐	42 + 10 = ☐
74 + 10 = ☐	19 + 10 = ☐	55 + 10 = ☐

5 The sum of 47 and 6 is? ☐

Draw a picture to show your answer.

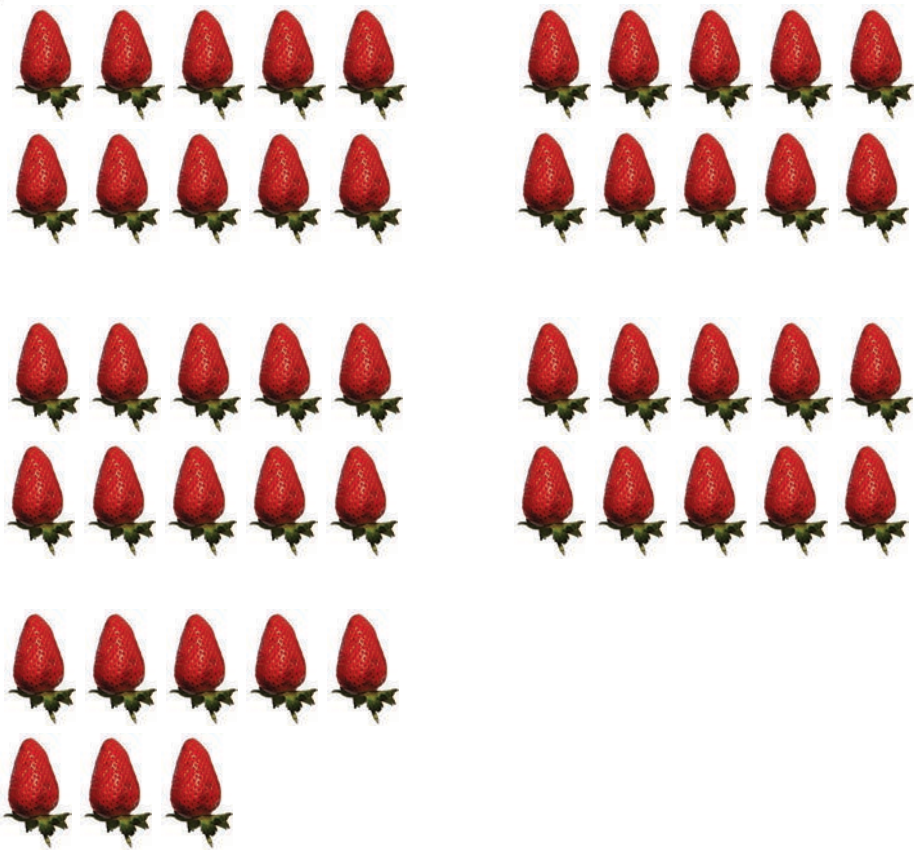

6 Make your own word sum using the pictures.

Teacher:

Sign:

Date:

11 12 13 14 15 16 17 18 19 20

ENG NUM G2 BK2_BODY.indb 19 2014/07/03 10:31 PM

Date:

More addition: 0 to 75

1 Match the cards. Draw a line from the sum to the correct cards.

9	5	4	7
6 0	5 0	7 0	4 0

7 + 40 = 47	60 + 9 = 69	50 + 5 = 55	4 + 70 =74

2 Write a sum for the following and then fill in the answers.

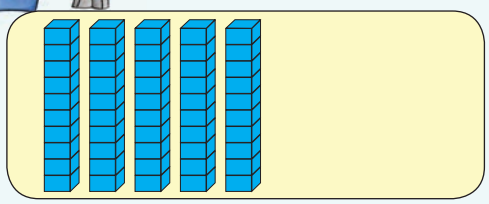
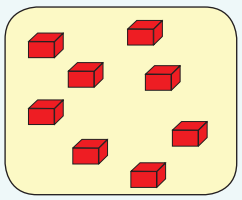

☐ + ☐ = ☐

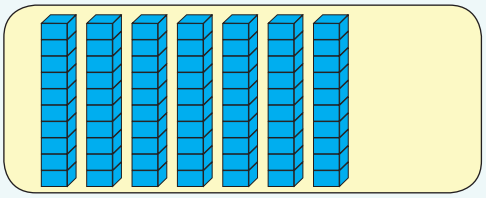
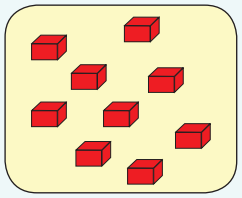

☐ + ☐ = ☐

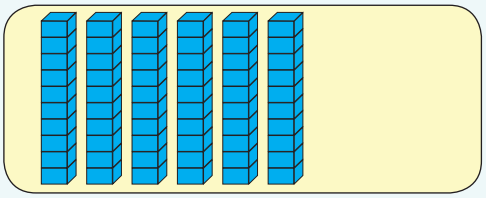
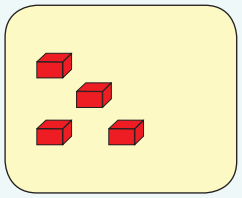

☐ + ☐ = ☐

3 Add.

6 0 + 4 = ☐	3 0 + 2 = ☐
4 0 + 9 = ☐	5 0 + 4 = ☐
2 0 + 8 = ☐	1 0 + 7 = ☐
7 0 + 5 = ☐	7 0 + 8 = ☐
5 0 + 6 = ☐	

ENG NUM G2 BK2_BODY.indb 20 2014/07/03 10:31 PM

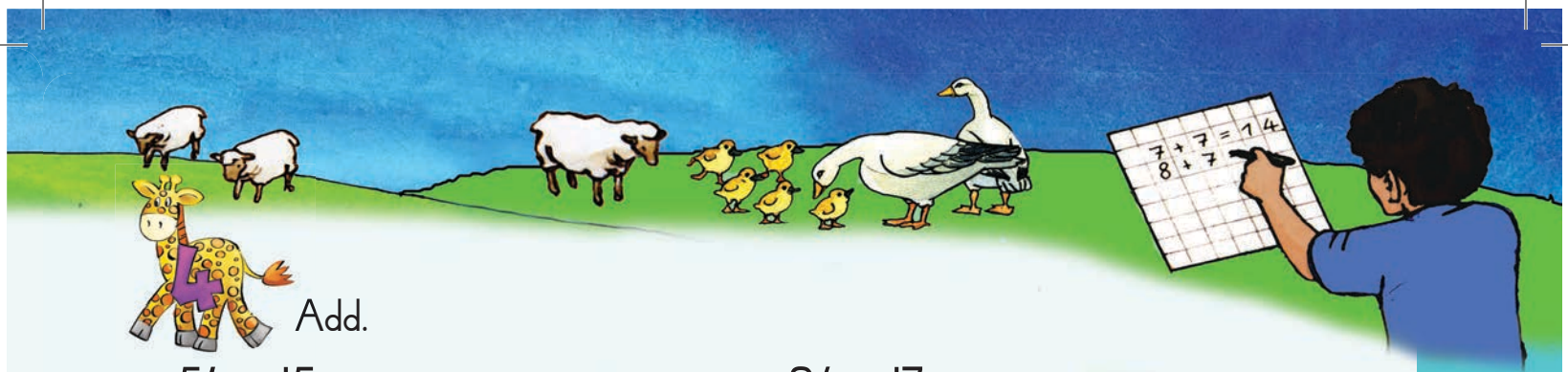

4 Add.

56 + 15

56	+	15	=	71

34 + 17

	+		=	

48 + 13

	+		=	

63 – 41

	+		=	

75 – 51

	+		=	

72 – 49

	+		=	

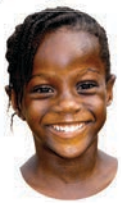

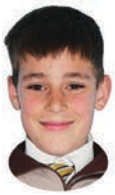

5 Make a drawing to show that Mbali has 52 blocks and Zander has 36.

What is the total? _____

Teacher:
Sign:
Date:

11 12 13 14 15 16 17 18 19 20

ENG NUM G2 BK2_BODY.indb 21 2014/07/03 10:31 PM

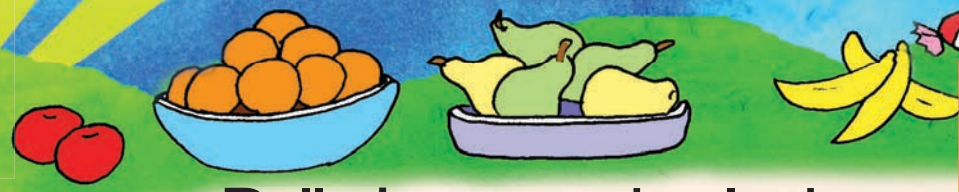

Date:

Balls, boxes and cylinders

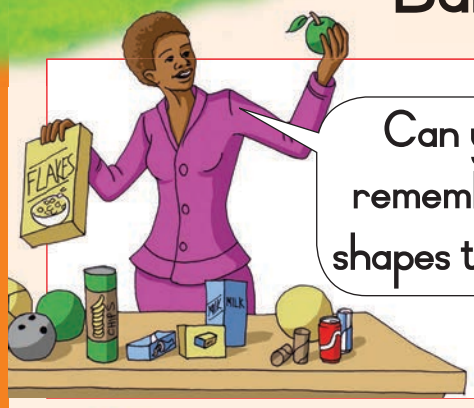

Can you still remember what shapes these are?

These words might help you:

- boxes
- balls
- cylinders

1 Identify the balls, boxes and cylinders by writing the word below each.

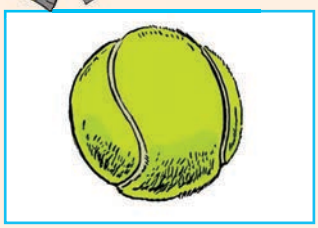

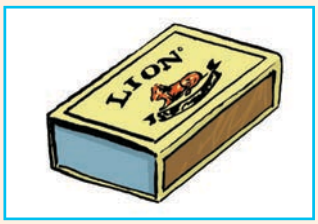

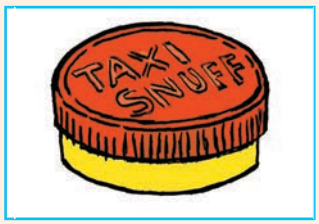

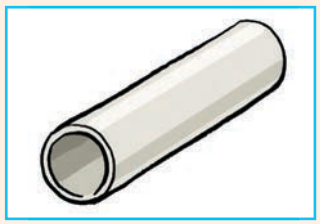

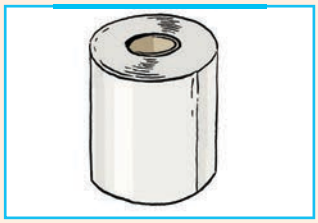

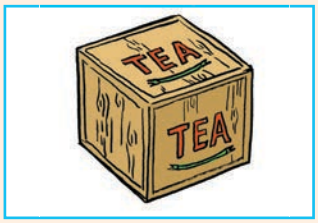

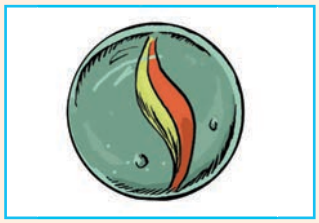

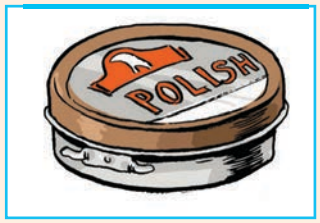

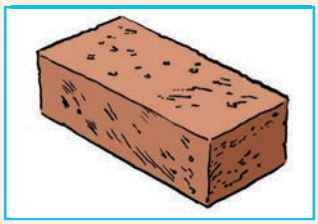

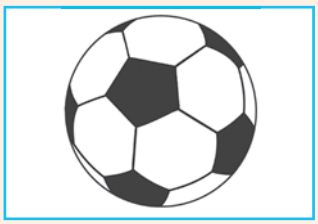

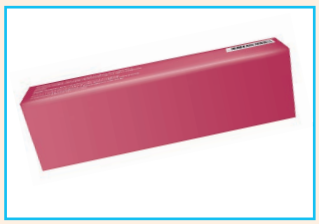

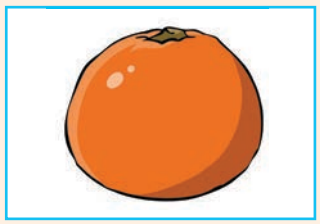

ENG NUM G2 BK2_BODY.indb 22 2014/07/03 10:31 PM

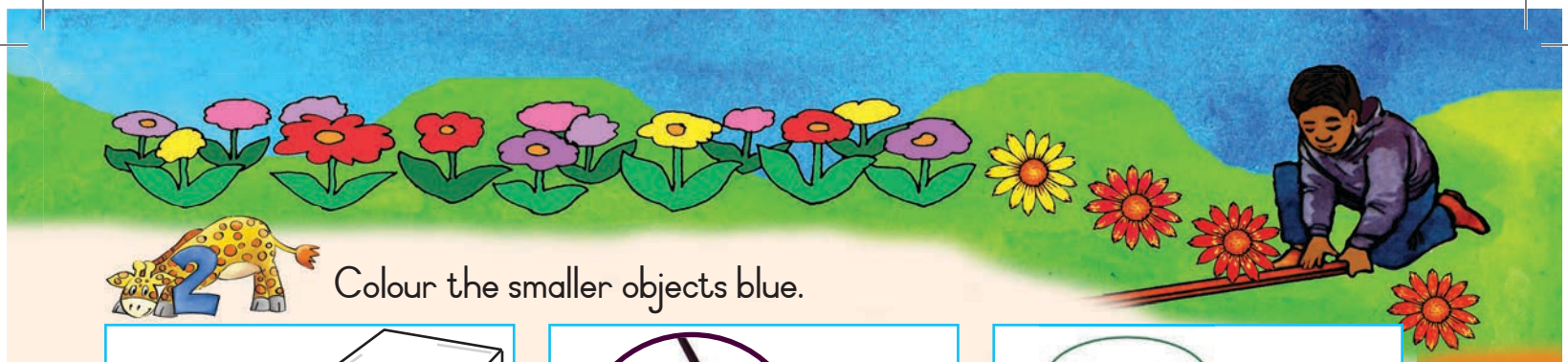

2 Colour the smaller objects blue.

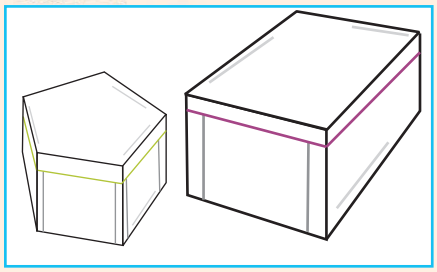

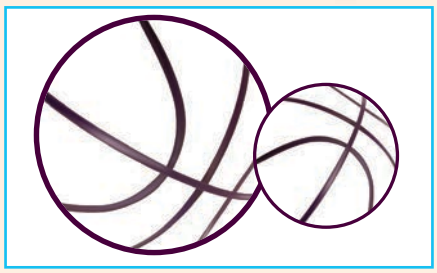

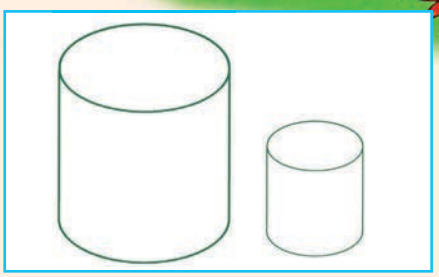

boxes	balls	cylinders

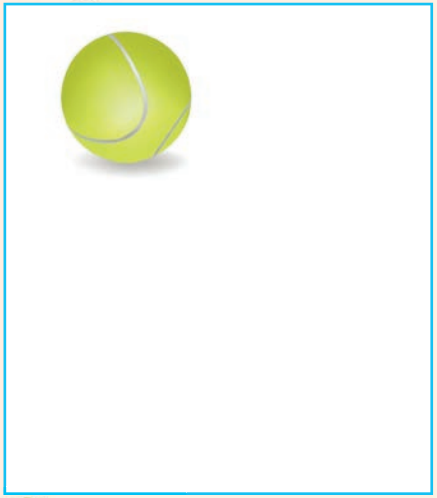

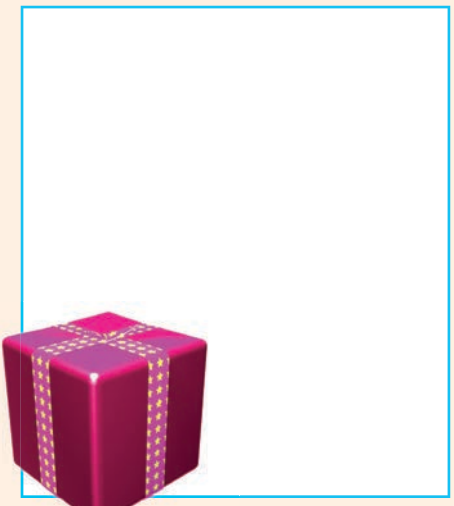

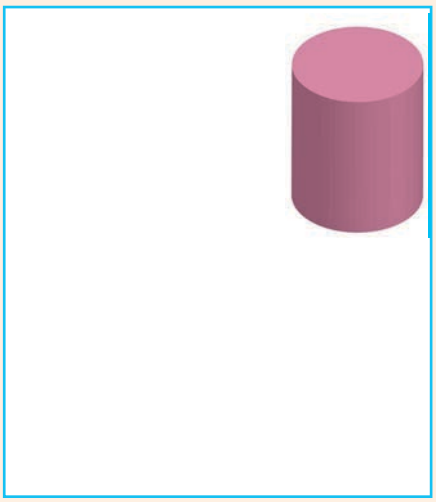

3 Draw a bigger object.

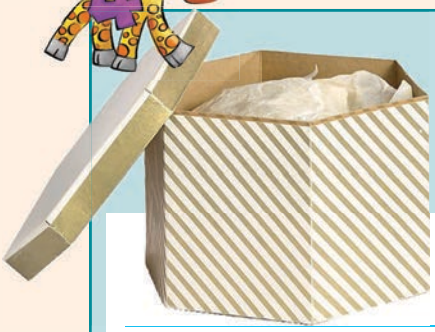

4 You want to put your mother's birthday present in this container. You need to explain to the shop assistant what you are looking for. How would you explain it.

Teacher:
Sign:
Date:

11 12 13 14 15 16 17 18 19 20

ENG NUM G2 BK2_BODY.indb 23 2014/07/03 10:32 PM

76

Slide, roll and build with 3-D objects

Date:

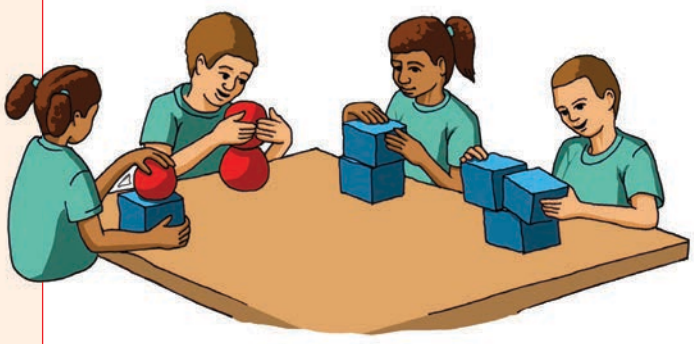

Your teacher will do this activity practically with you to see if the following will balance:

- A box on top of a box.
- A ball on top of a box.
- A ball on top of a ball.
- Two boxes on top of one box.

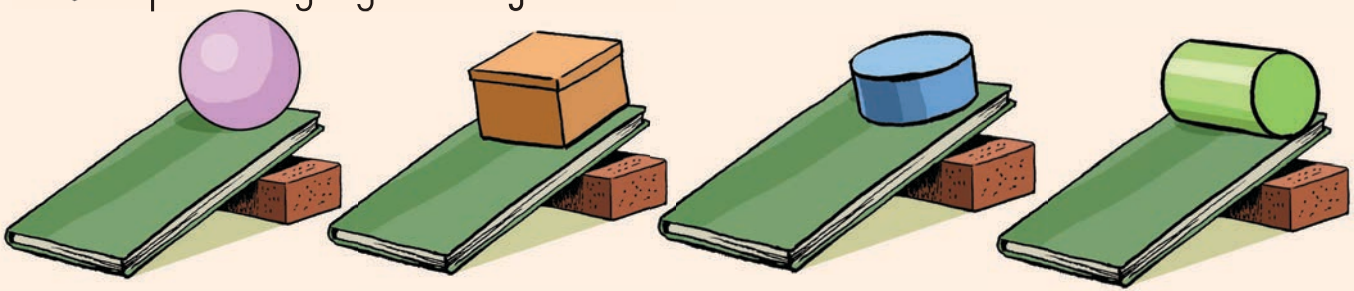

1 Boxes, balls and cylinders can roll or slide. Your teacher will give you the following objects to see if it will roll or slide. After doing the activity practically say if the objects will roll or slide.

2 Find pictures of objects in magazines that will roll or slide and paste it here.

roll	slide

ENG NUM G2 BK2_BODY.indb 24 2014/07/03 10:32 PM

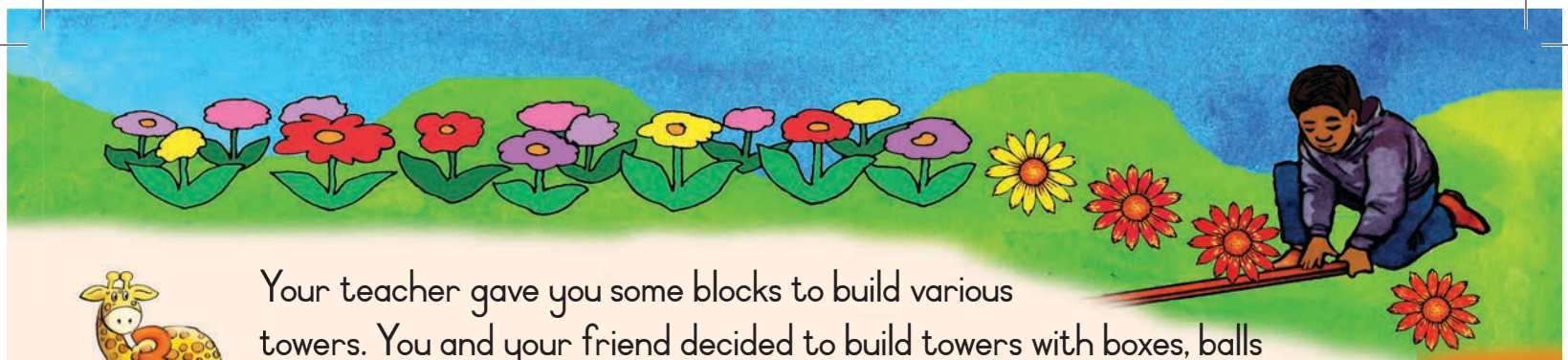

Your teacher gave you some blocks to build various towers. You and your friend decided to build towers with boxes, balls and cylinders. This is what you build or tried to build. Say if it worked or not.

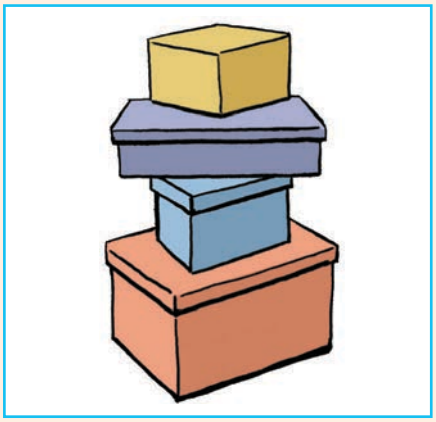

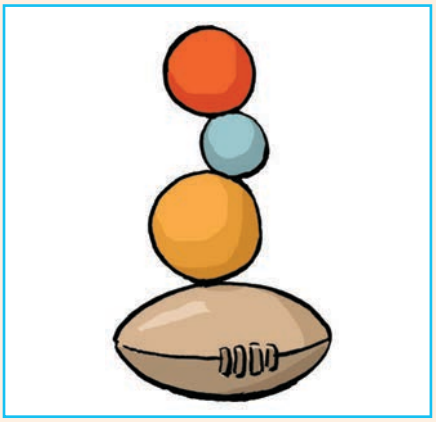

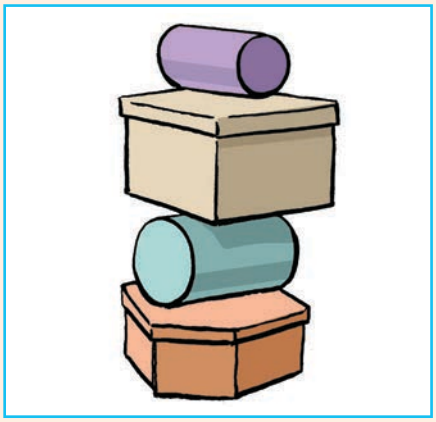

This will work

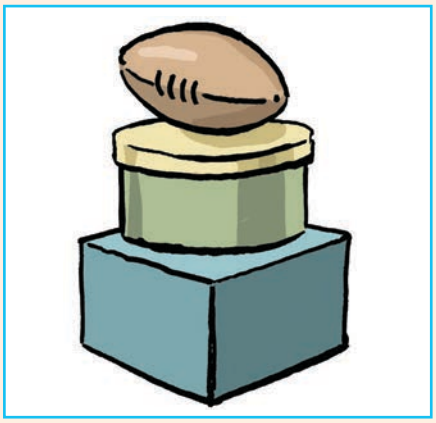

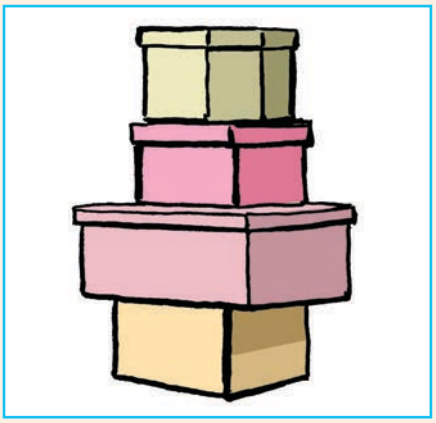

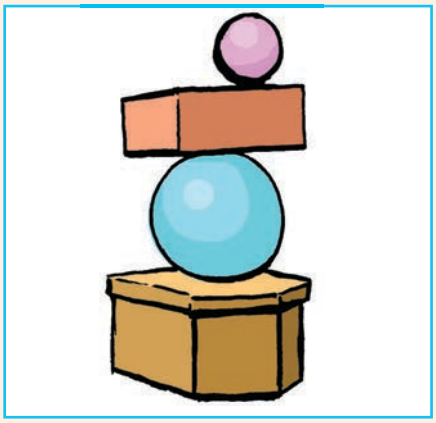

Here are some match box towers.

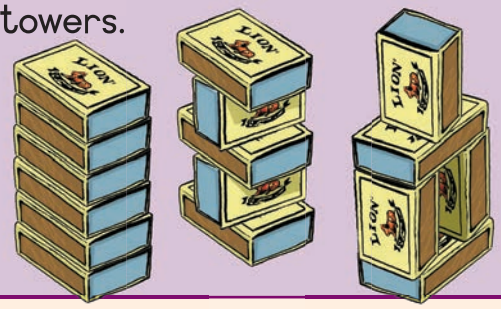

You need:
Match boxes.

What to do:
Now try to build a match box tower as high as you can without using glue.

Teacher:
Sign:
Date:

11 12 13 14 15 16 17 18 19 20

ENG NUM G2 BK2_BODY.indb 25 2014/07/03 10:32 PM

77

More addition and subtraction 0 to 75

Date:

1 Add the numbers in each block and write down the answer.

50	50	40	30
2	7	4	8
20	10	10	20
3	2	3	1

2 Add using your own method.

52 + 21

43 + 28

3 Complete.

28	+	31	=	2	8	+	30	+	1	=	58	+	1	=	59
45	+	32	=	4	5	+	30	+	2	=		+		=	
52	+	14	+	5	2	+	10	+	4	=		+		=	

4 Add. 41 + 10 = ☐ 44 + 10 = ☐ 71 + 10 = ☐

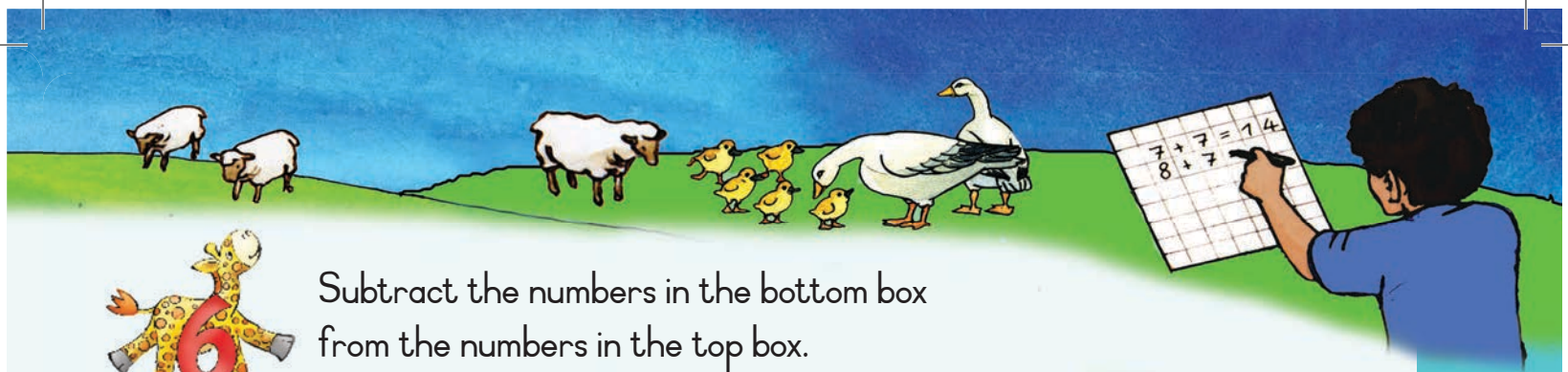

5 The sum of 36 and 24 is _____.
Draw a picture to show your answer.

ENG NUM G2 BK2_BODY.indb 26 2014/07/03 10:32 PM

6 Subtract the numbers in the bottom box from the numbers in the top box.

5 70	2 60	7 50	9 30
3 40	1 20	6 10	5 10

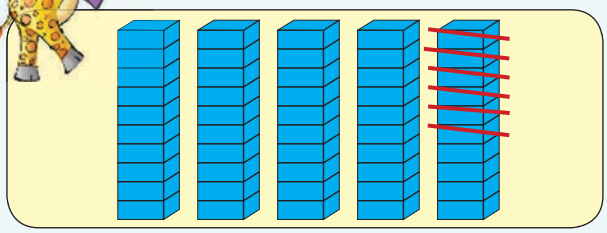

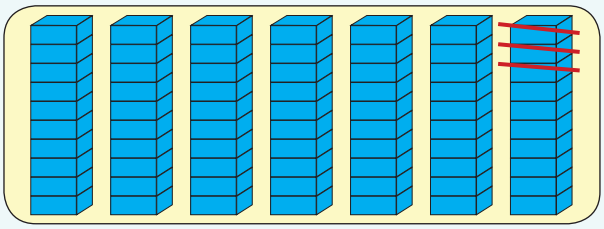

7 Write a sum for the following.

[ ] – [ ] = [ ] [ ] – [ ] = [ ]

8 Subtract:

65 – 23

72 – 29

9 Minus.

61 – 10 = [ ] 42 – 10 = [ ] 37 – 10 = [ ]

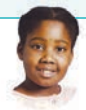

10 Make a drawing to show that Palesa had 62 marbles and then lost 21.

How many marbles are left? _____

Teacher:
Sign:
Date:

11 12 13 14 15 16 17 18 19 20

ENG NUM G2 BK2_BODY.indb 27 2014/07/03 10:32 PM

Date:

More money

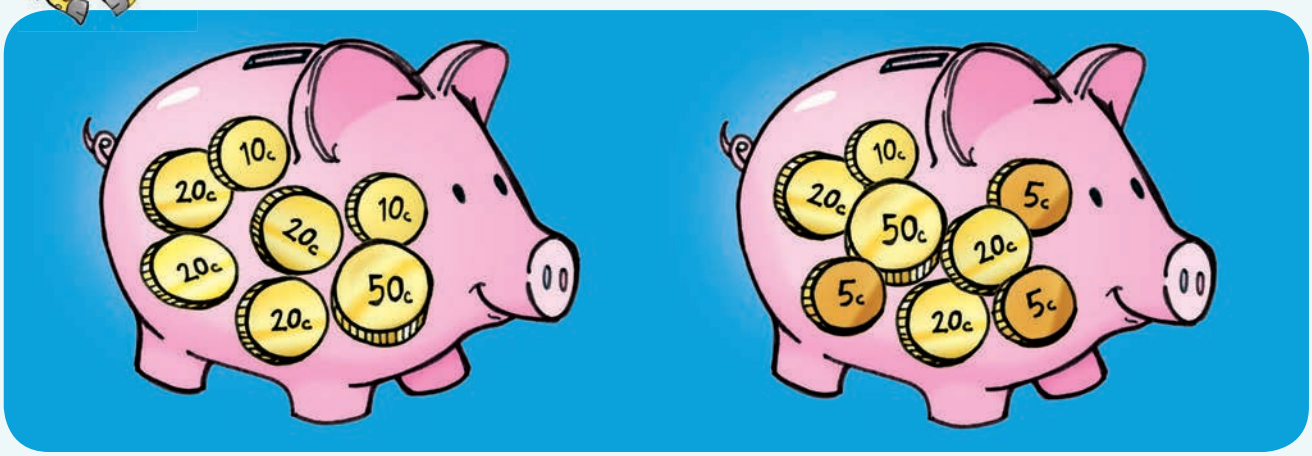

What is in my piggy bank?

Use the coins from Cut-out 3 and paste the right amounts here.

100c	110c
120c	140c
155c	175c

ENG NUM G2 BK2_BODY.indb 28 2014/07/03 10:32 PM

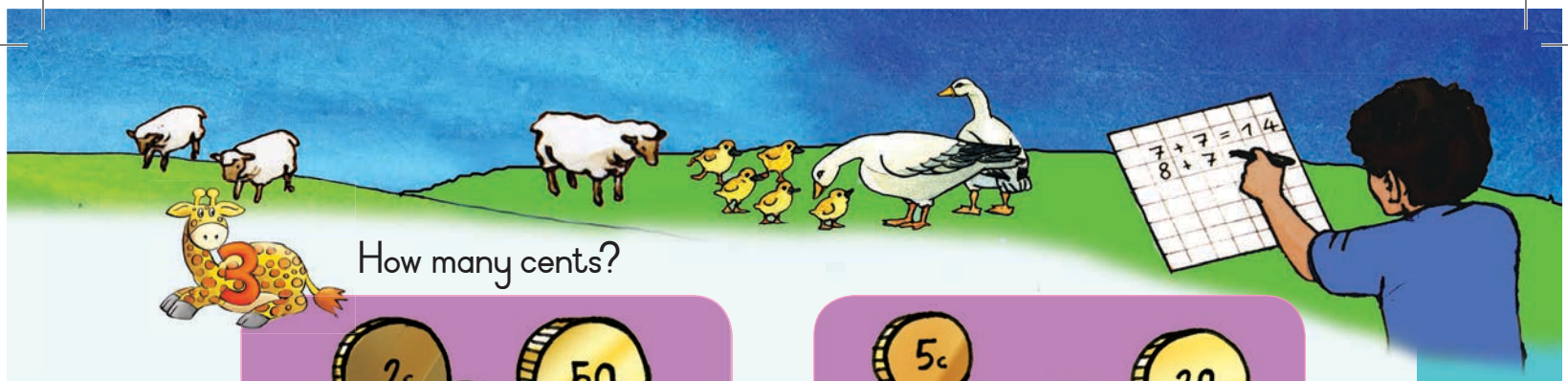

3 How many cents?

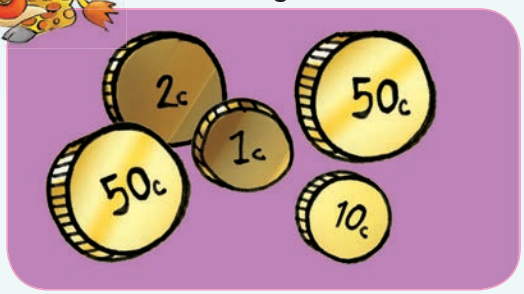

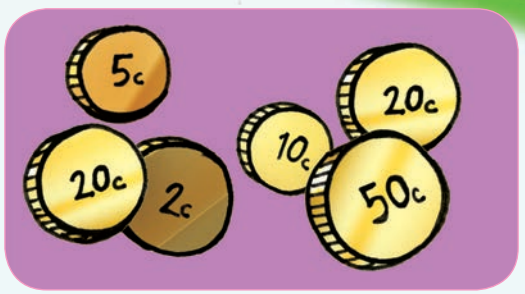

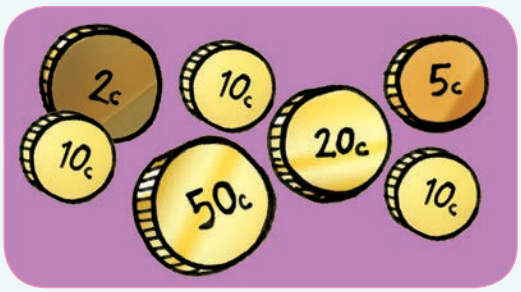

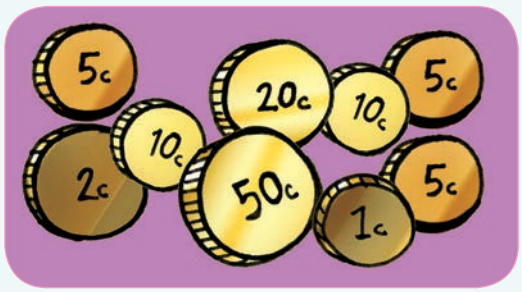

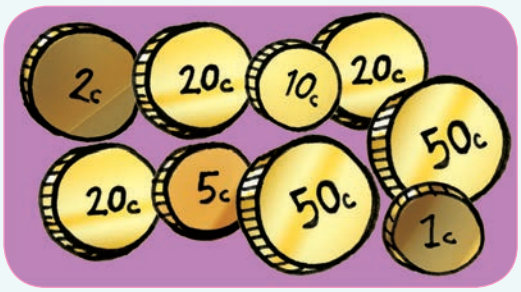

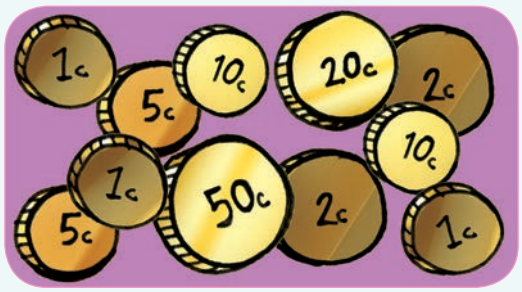

4 Word sums:

I have 100c. My father gives me another 50c. How much do I have? Draw a picture to show your answer.

I have 170c. I bought a sweet for 100c. How much money do I have left? Draw a picture to show your answer.

Teacher:
Sign:
Date:

11 12 13 14 15 16 17 18 19 20

ENG NUM G2 BK2_BODY.indb 29 2014/07/03 10:32 PM

Date:

Note money

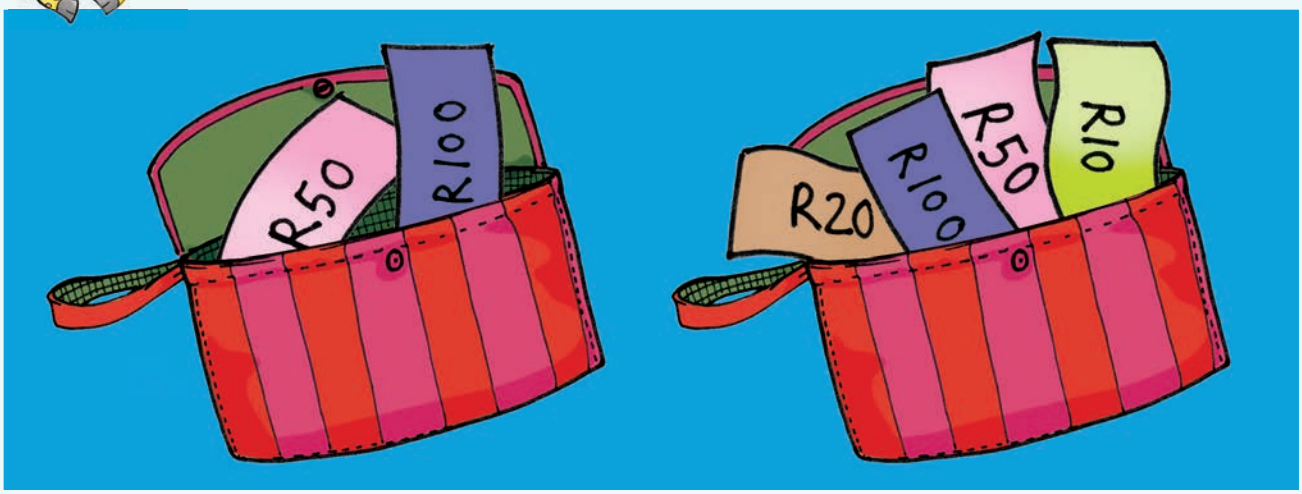

1 How much money is in my purse?

2 Use the money notes from Cut-out 3 and paste the correct amounts here.

R 170	R 150
R 110	R 130
R 160	R 190

ENG NUM G2 BK2_BODY.indb 30 2014/07/03 10:32 PM

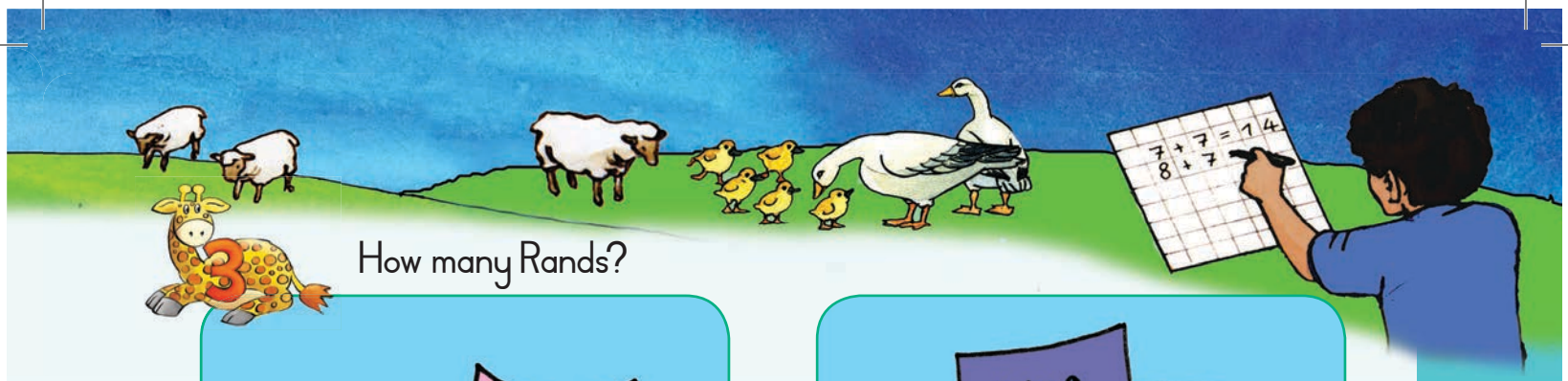

3 How many Rands?

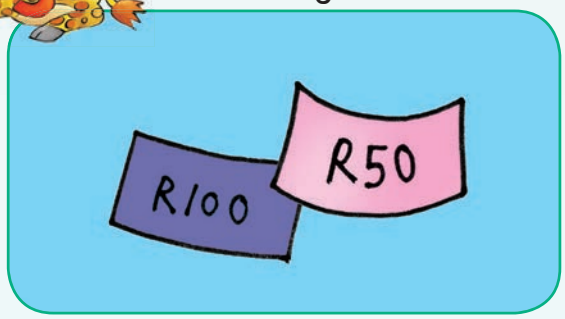

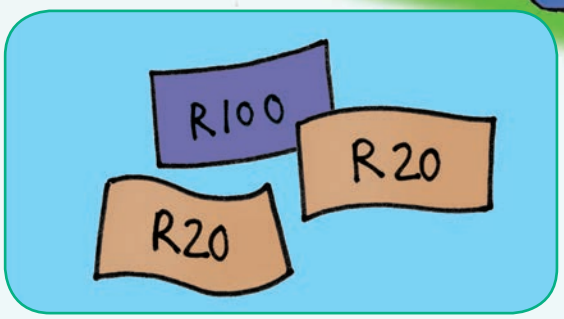

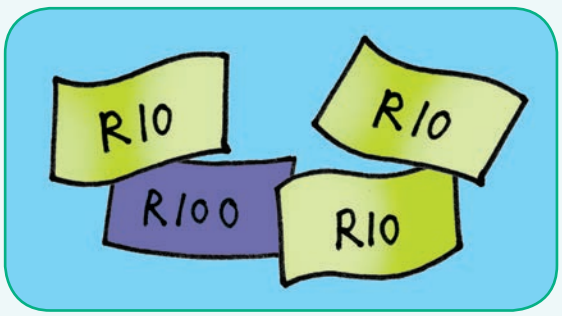

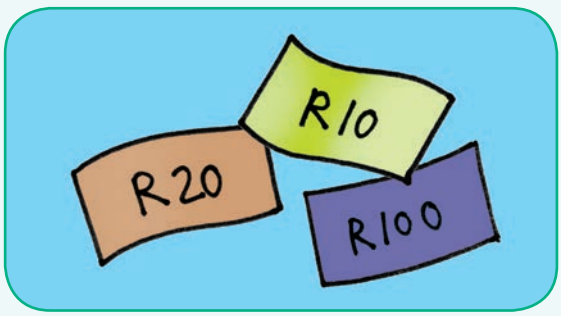

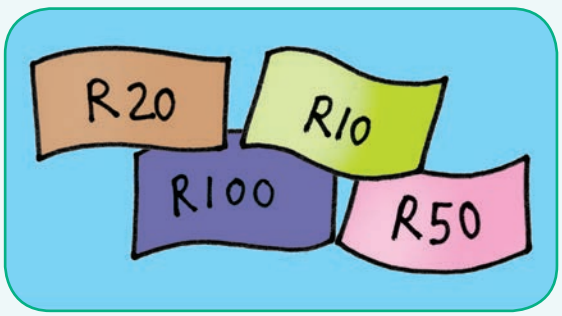

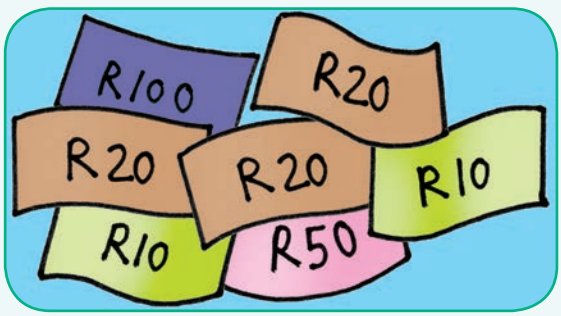

4 Word sums:

My brother has R100. I have R50 and my little sister has R20. How much money do we have altogether? _____

I have R160. I bought a shirt for R50. How much money do I have left?

_____

Teacher:
Sign:
Date:

11 12 13 14 15 16 17 18 19 20

ENG NUM G2 BK2_BODY.indb 31 2014/07/03 10:32 PM

Date:

Time-patterns

1 Talk about the clock.

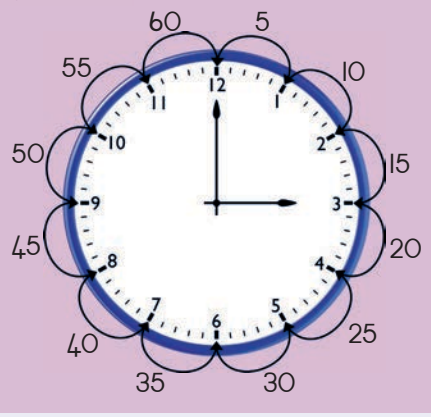

A clock shows us the time.

The short hand shows us hours.

The long hand shows us minutes.

Here we count the minutes in fives.

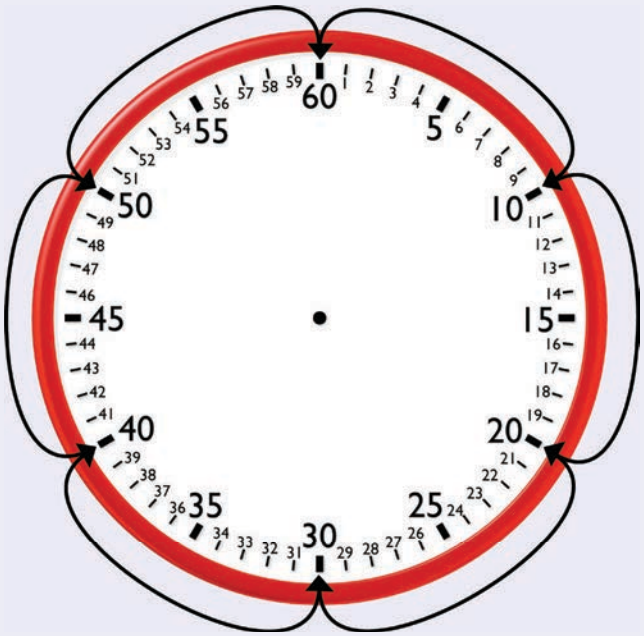

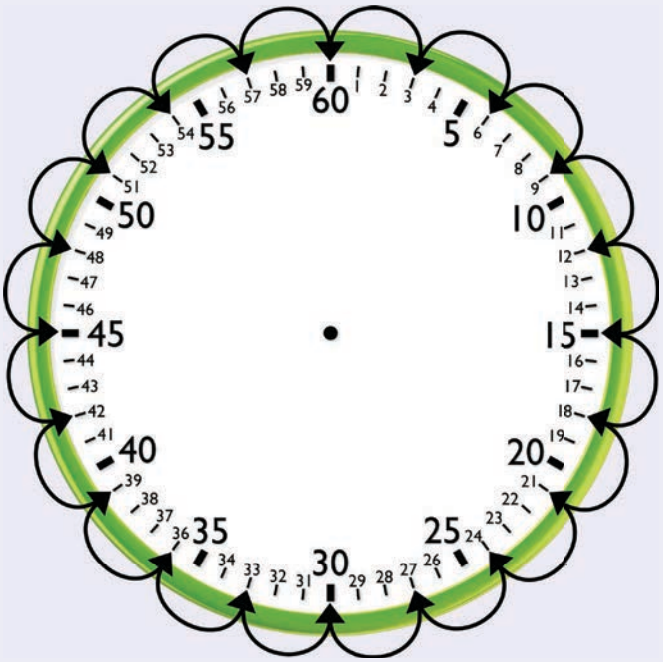

2 What is the pattern? Look at the arrows each time and write down the pattern.

10 ___, ___, ___, ___, ___,

3 ___, ___, ___, ___, ___, ___, ___,
___, ___, ___, ___, ___, ___, ___, ___,
___, ___, ___, ___,

ENG NUM G2 BK2_BODY.indb 32 2014/07/03 10:32 PM

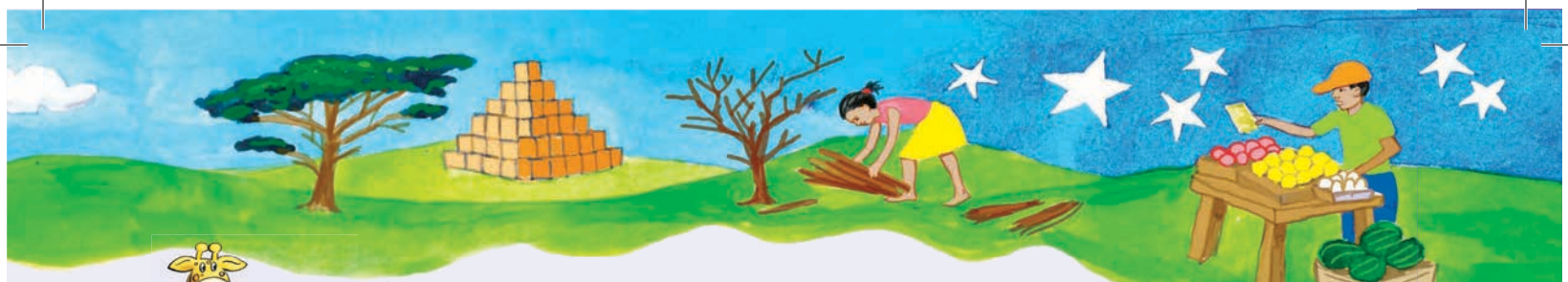

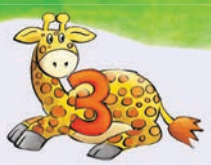

Show the pattern using arrows.

Count in 3s start at 4.

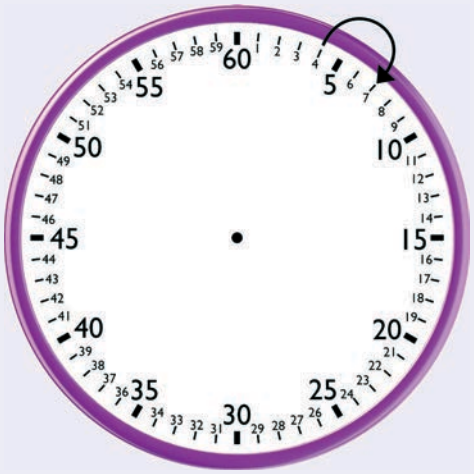

Count in 2s start at 3.

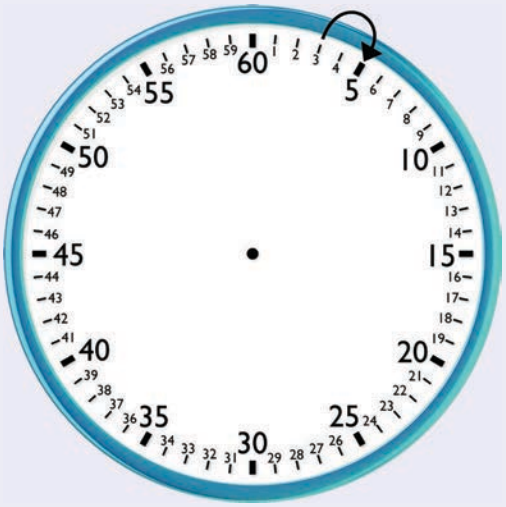

Count in 10s start at 1.

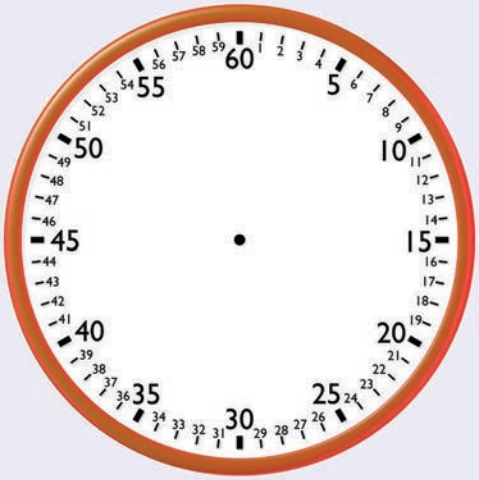

Count in 5s start at 2.

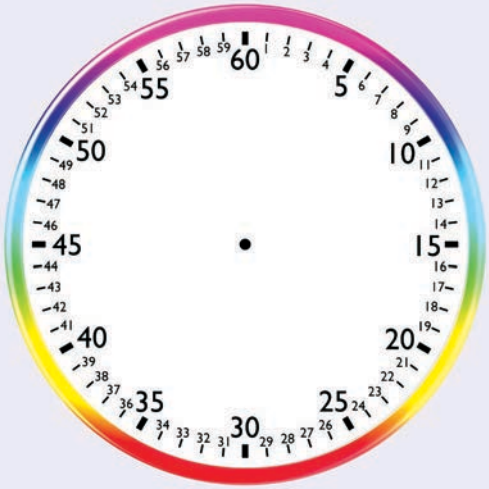

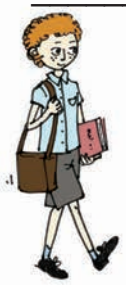

What time do you go to school?

_____

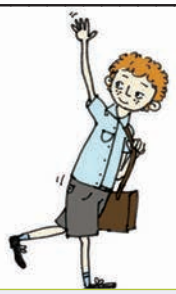

What time do you go home?

_____

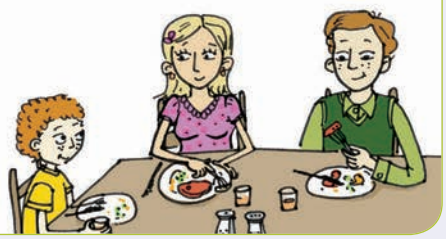

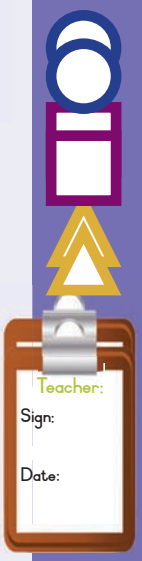

What time do you eat supper?

_____

ENG NUM G2 BK2_BODY.indb 33 2014/07/03 10:32 PM

Date:

Hours and minutes

1 Talk about the clock.

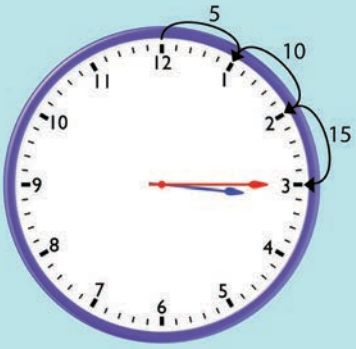

The short hand shows us a little past 3 hours.
The long hand shows us it is 15 minutes.
We say it is a quarter past three.
We mean it is fifteen minutes after 3 hours.
Fifteen minutes is a quarter of sixty minutes (an hour).

2 What is the time?

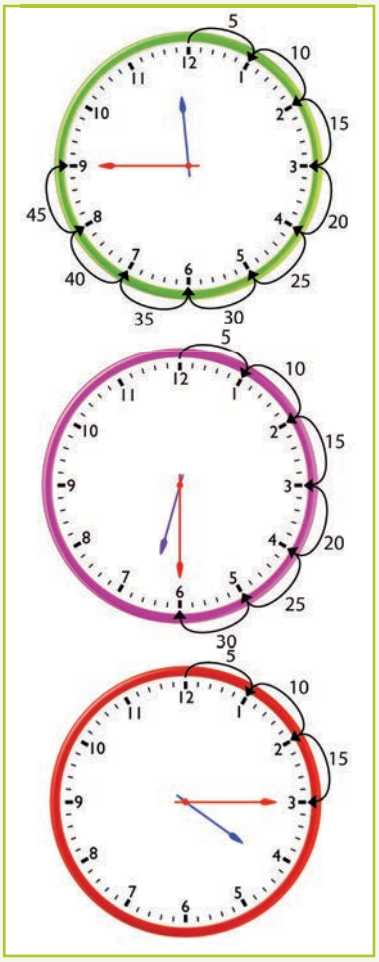

The short hand is nearly at _____ .
The long hand shows us it is _____ .
We say it is _____ .

The short hand is between _____ .
The long hand shows us it is _____ .
We say it is _____ .

The short hand is just past _____ .
The long hand shows us it is _____ .
We say it is _____ .

ENG NUM G2 BK2_BODY.indb 34 2014/07/03 10:32 PM

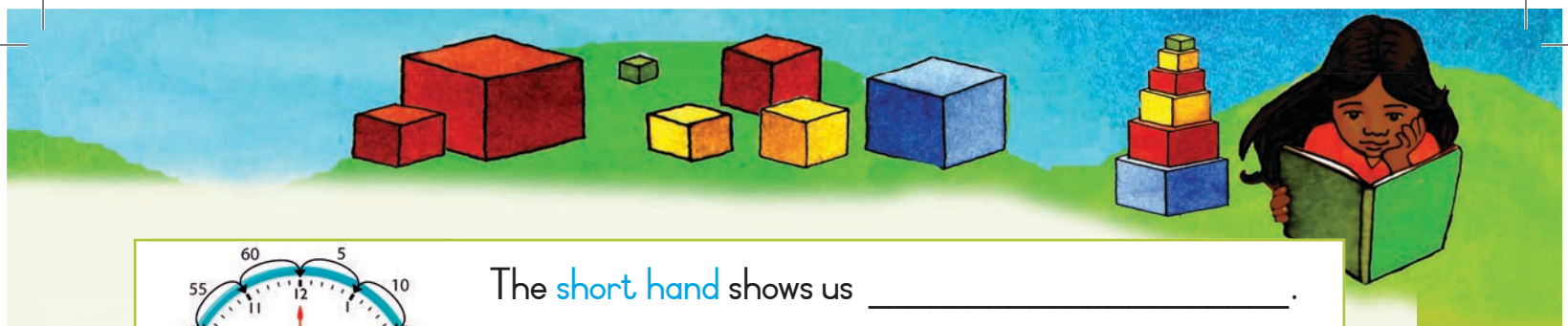

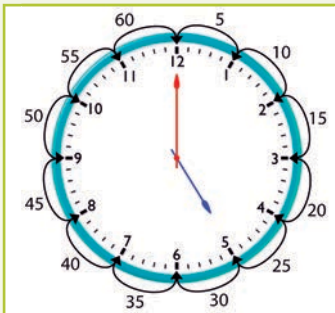

The short hand shows us _____.

The long hand shows us it is _____.

We say it is _____.

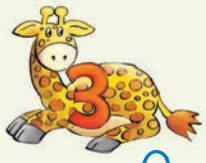

Draw the long hand and short hand to show.

Quarter past two.

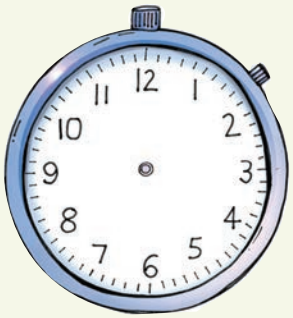

Half past nine.

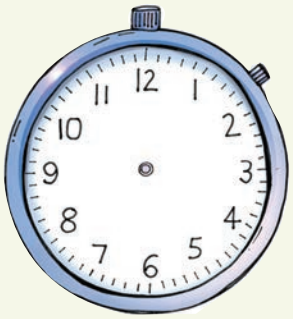

Ten o'clock.

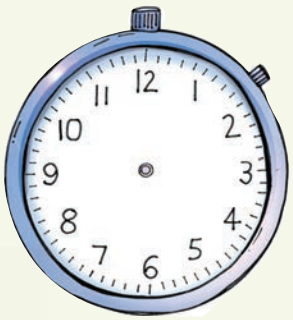

Quarter to six.

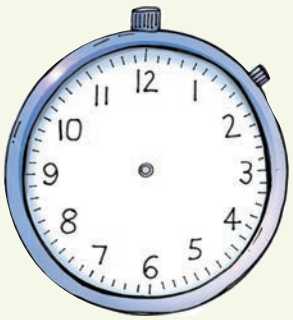

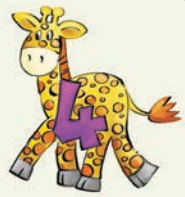

What do you do during this time in the week? Draw a picture.

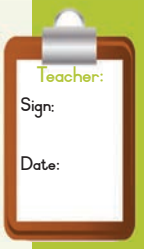

Quarter past eight in the morning.

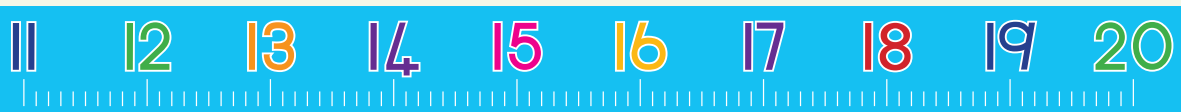

Quarter past eight in the evening.

ENG NUM G2 BK2_BODY.indb 35 2014/07/03 10:32 PM

Minutes and hours

Date:

1 Talk about the clock.

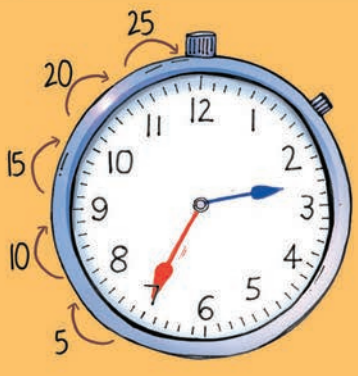

The short hand is just before three.

The long hand stands on 35 minutes.

It is 25 minutes before the long hand is on 12.

We say it is twenty five to three.

We mean it is 25 minutes before the 3rd hour.

2 What is the time?

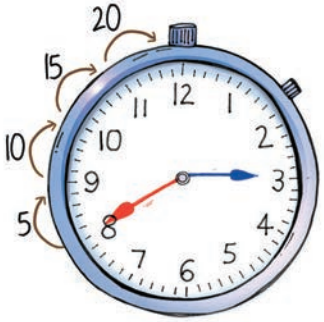

The short hand stands on _____ .

The long hand stands on _____ .

It is _____ before the long hand is on 12.

We say it is _____ to _____ .

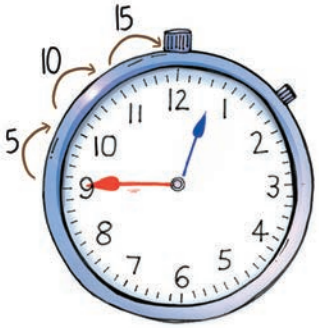

The short hand stands on _____ .

The long hand stands on _____ .

It is _____ before the long hand is on 12.

We say it is _____ to _____ .

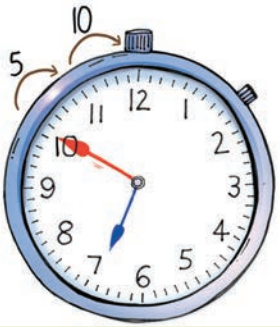

The short hand stands on _____ .

The long hand stands on _____ .

It is _____ before the long hand is on 12.

We say it is _____ to _____ .

ENG NUM G2 BK2_BODY.indb 36 2014/07/03 10:32 PM

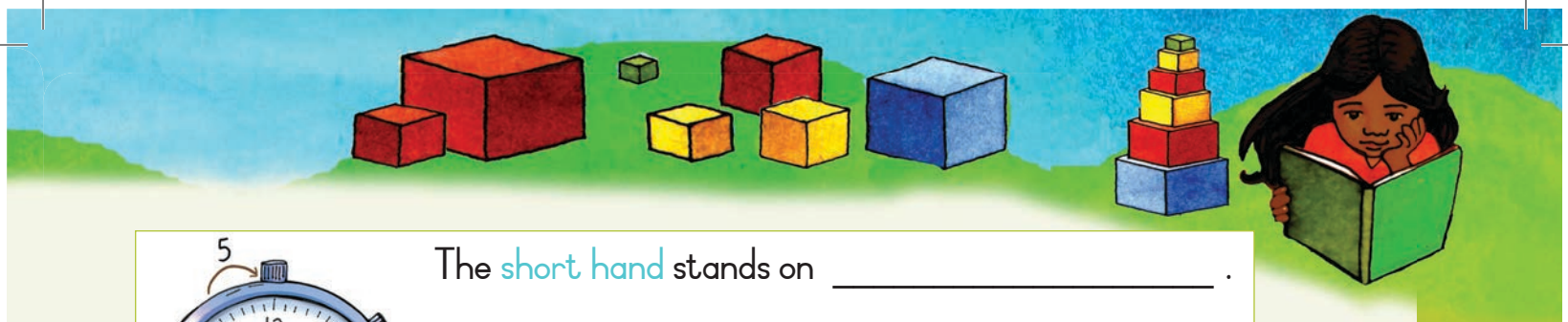

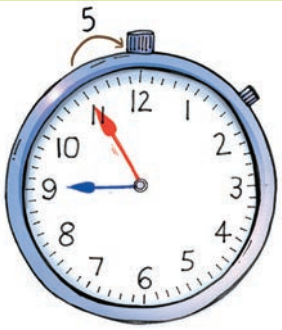

The short hand stands on _____ .

The long hand stands on _____.

It is _____ before the long hand is on 12.

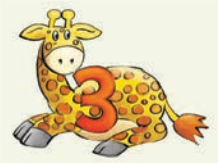

We say it is _____ to _____.

Draw the long hand and short hand to show:

Five to eight.

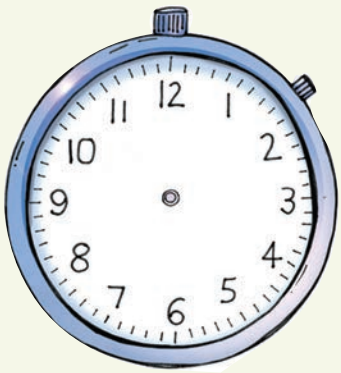

Twenty to three.

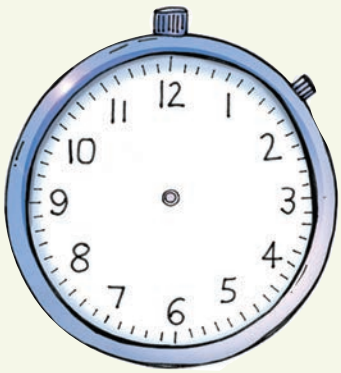

Five to one.

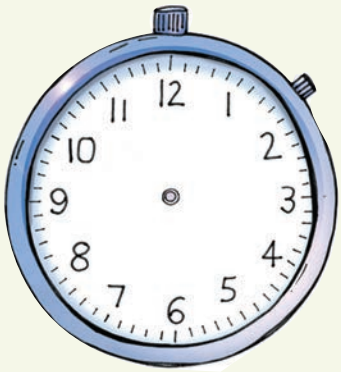

Ten to six.

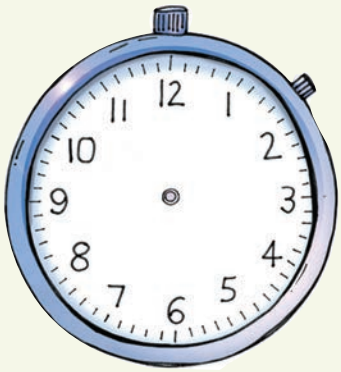

Thirteen to seven.

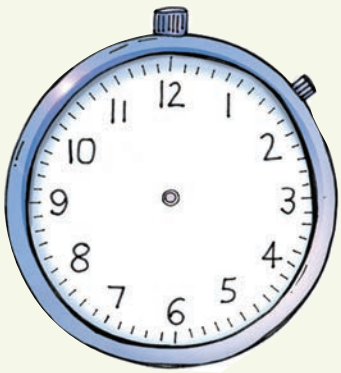

Twelve to twelve.

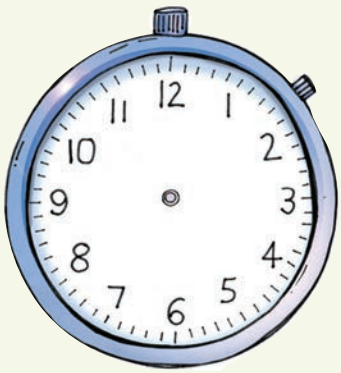

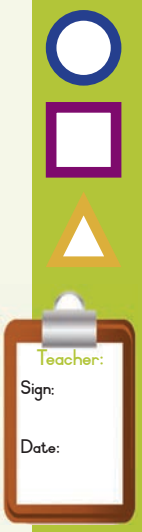

11 12 13 14 15 16 17 18 19 20

ENG NUM G2 BK2_BODY.indb 37 2014/07/03 10:32 PM

Date:

Repeated addition

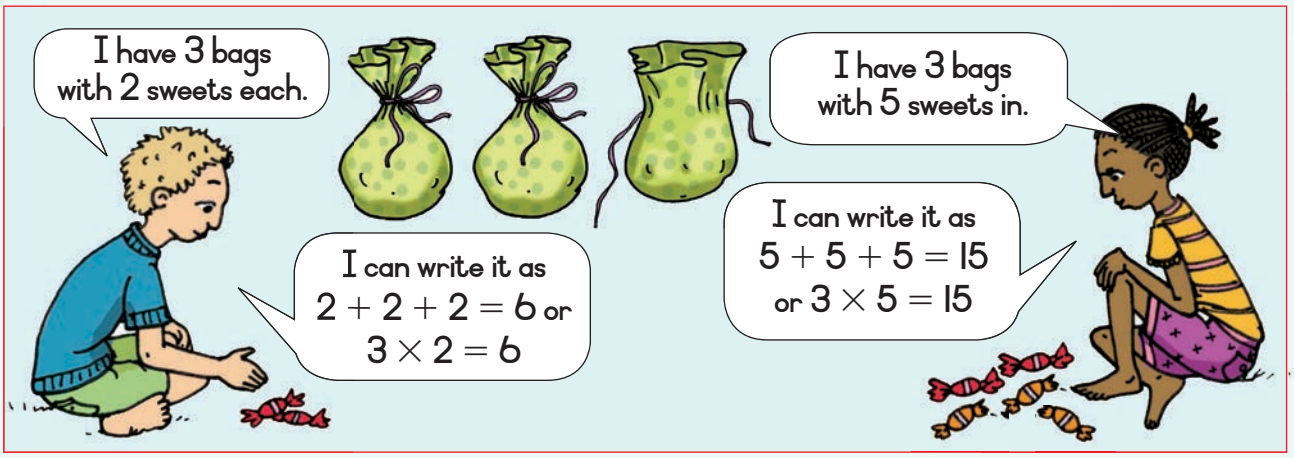

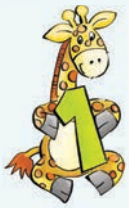

Look at the bags with sweets:

- Write a sentence on each.
- Write an addition sum for each.
- Write a multiplication sum for each.

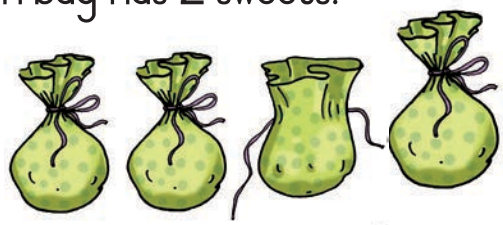

Each bag has 2 sweets.

Sentence: 4 groups of 2

Addition sum: 2 + 2 + 2 + 2 = ___

Multiplication sum: 4 × 2 = _____

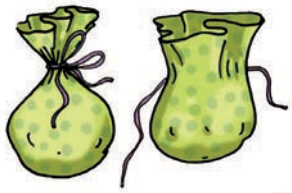

Each bag has 2 sweets.

Sentence: _____

Addition sum: _____

Multiplication sum: _____

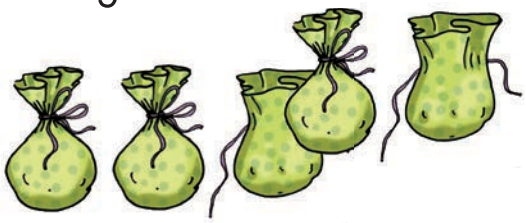

Each bag has 5 sweets.

Sentence: _____

Addition sum: _____

Multiplication sum: _____

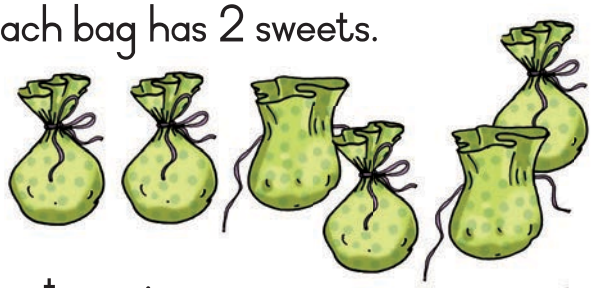

Each bag has 2 sweets.

Sentence: _____

Addition sum: _____

Multiplication sum: _____

ENG NUM G2 BK2_BODY.indb 38 2014/07/03 10:32 PM

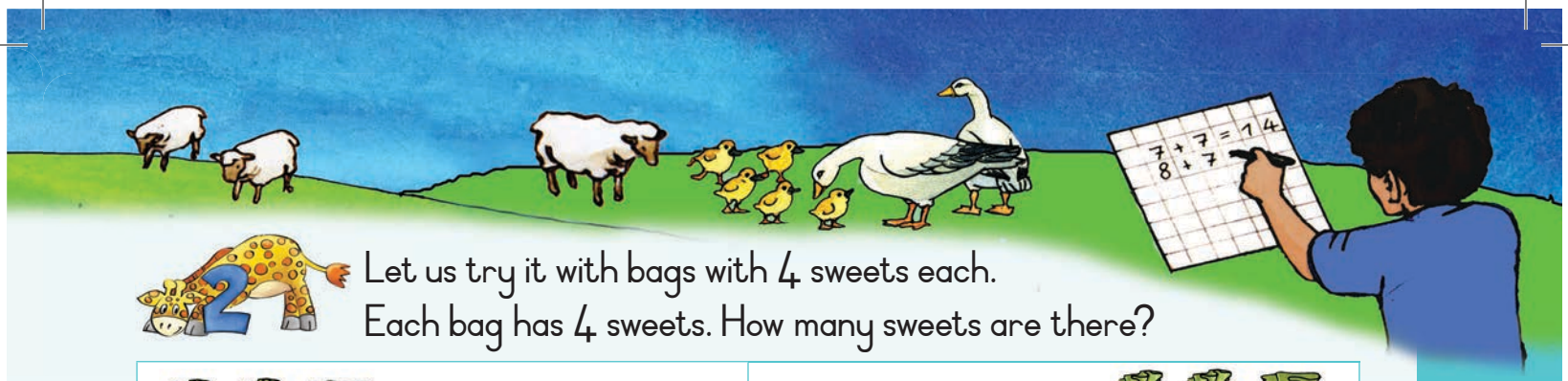

Let us try it with bags with 4 sweets each.

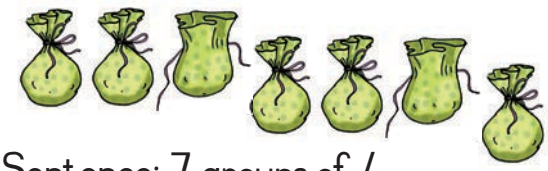

Each bag has 4 sweets. How many sweets are there?

Sentence: 7 groups of 4
Addition sum:
4 + 4 + 4 + 4 + 4 + 4 + 4 = 28
Multiplication sum: 7 × 4 = 28

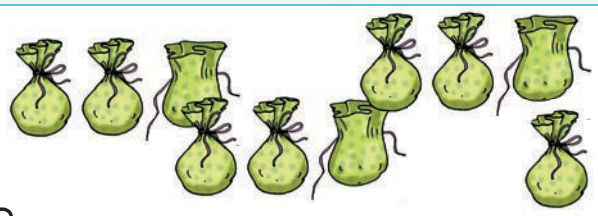

Sentence: _____
Addition sum: _____
Multiplication sum: _____

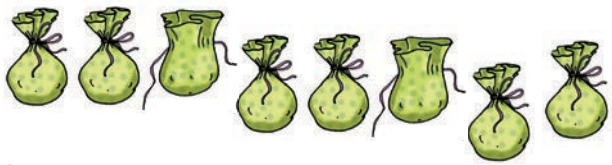

Sentence: _____
Addition sum: _____
Multiplication sum: _____

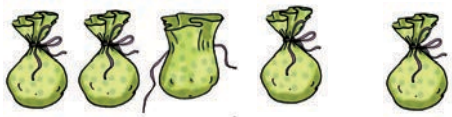

Sentence: _____
Addition sum: _____
Multiplication sum: _____

Complete the multiplication table.

×	1	2	3	4	5	6	7	8	9	10
2			6							
4					20					
5										50

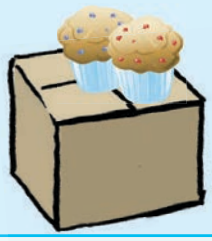

I have five boxes with two muffins in each. How many muffins are there in total?

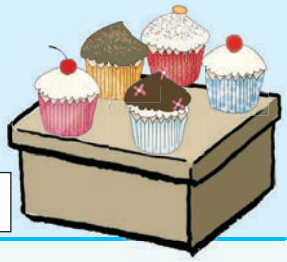

I have four boxes with five cupcakes each. How many cupcakes are there in total?

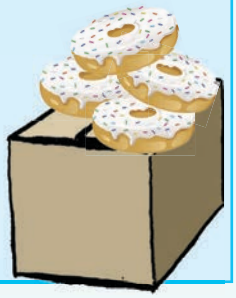

I have three boxes with four doughnuts in each. How many doughnuts are there in total?

Teacher:
Sign:
Date:

11 12 13 14 15 16 17 18 19 20

ENG NUM G2 BK2_BODY.indb 39 2014/07/03 10:32 PM

83

Multiply by 5

Date:

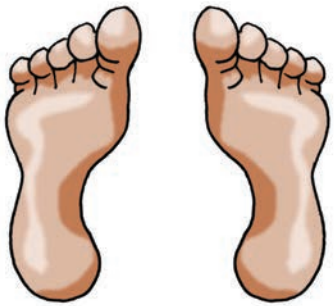

One foot has 5 toes.

What is the total number of toes? ☐

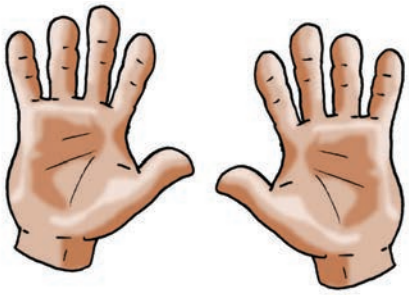

One hand has 5 fingers.

What is the total number of fingers? ☐

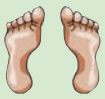

Complete the following:

☐ × ☐ = ☐

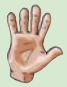

Toes on one foot — Feet

☐ × ☐ = ☐

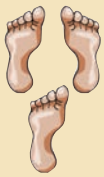

Fingers on one hand — Hand

☐ × ☐ = ☐

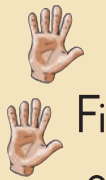

Toes on one foot — Feet

☐ × ☐ = ☐

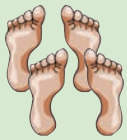

Fingers on one hand — Hands

☐ × ☐ = ☐

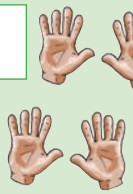

Toes on one foot — Feet

☐ × ☐ = ☐

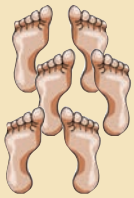

Fingers on one hand — Hands

☐ × ☐ = ☐

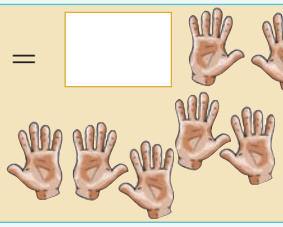

Toes on one foot — Feet

☐ × ☐ = ☐

Fingers on one hand — Hands

ENG NUM G2 BK2_BODY.indb 40 2014/07/03 10:32 PM

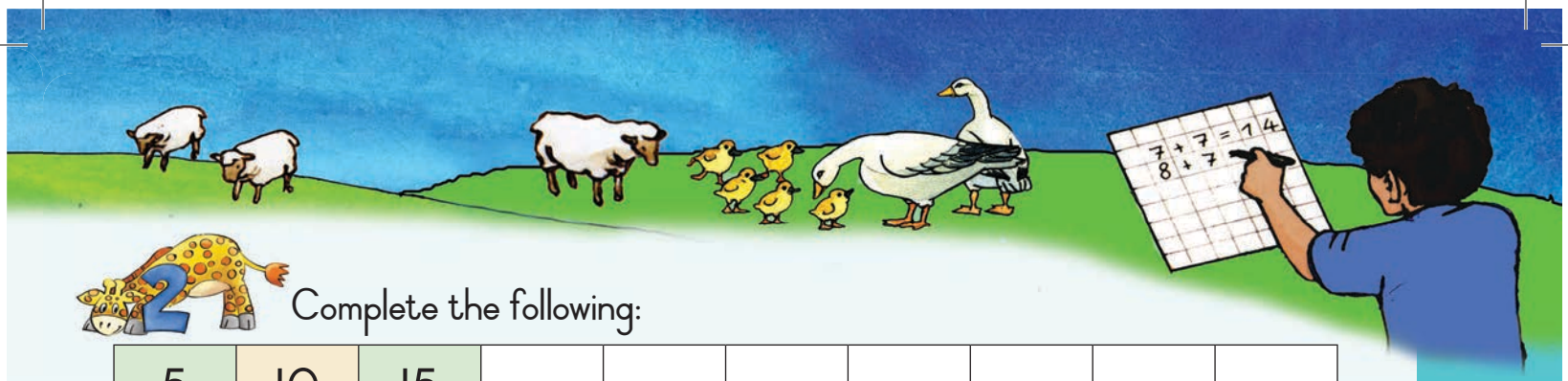

2 Complete the following:

5	10	15							
50	45	40							

3 Complete the following:

5 × 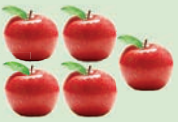 = ☐ apples	4 × 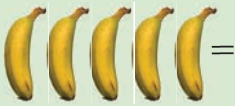 = ☐ bananas
6 × 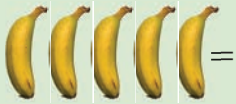 = ☐ bananas	7 × 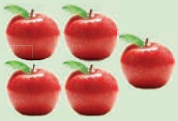 = ☐ apples

4 Complete the following:

15 × 5 = ☐ 10 5 × 5 = 10 + 5 × 5 = 10 × 5 + 5 × 5 = 50 + 25 = 75	12 × 5 = ☐ 10 2 × 5 = ☐ + ☐ × ☐ = ☐ × ☐ + ☐ × ☐ = ☐ + ☐ = ☐
14 × 5 = ☐ 10 4 × 5 = ☐ + ☐ × ☐ = ☐ × ☐ + ☐ × ☐ = ☐ + ☐ = ☐	13 × 5 = ☐ 10 3 × 5 = ☐ + ☐ × ☐ = ☐ × ☐ + ☐ × ☐ = ☐ + ☐ = ☐

Teacher:
Sign:
Date:

11 12 13 14 15 16 17 18 19 20

ENG NUM G2 BK2_BODY.indb 41 2014/07/03 10:32 PM

Date:

Multiply by 2

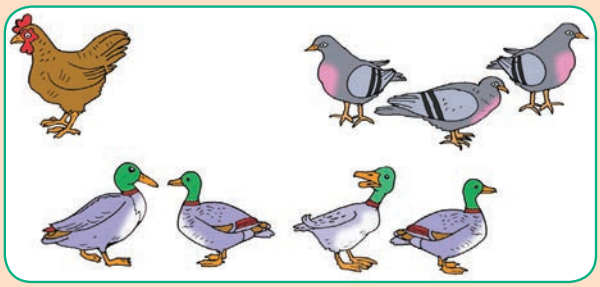

All birds have 2 feet.

All birds have 2 wings.

What is the total number of feet in this picture? ☐

What is the total number of wings in this picture? ☐

Look at the picture and complete the following.

pigeons

☐ × ☐ = ☐

Number of pigeons — Feet per bird

☐ × ☐ = ☐

Number of pigeons — Wings per bird

ducks

☐ × ☐ = ☐

Number of ducks — Feet per bird

☐ × ☐ = ☐

Number of ducks — Wings per bird

Complete the following:

2	4	6							
20	18	16							

Complete the following:

5 × = ☐ apples	4 × = ☐ bananas
6 × = ☐ bananas	7 × = ☐ apples

ENG NUM G2 BK2_BODY.indb 42 2014/07/03 10:32 PM

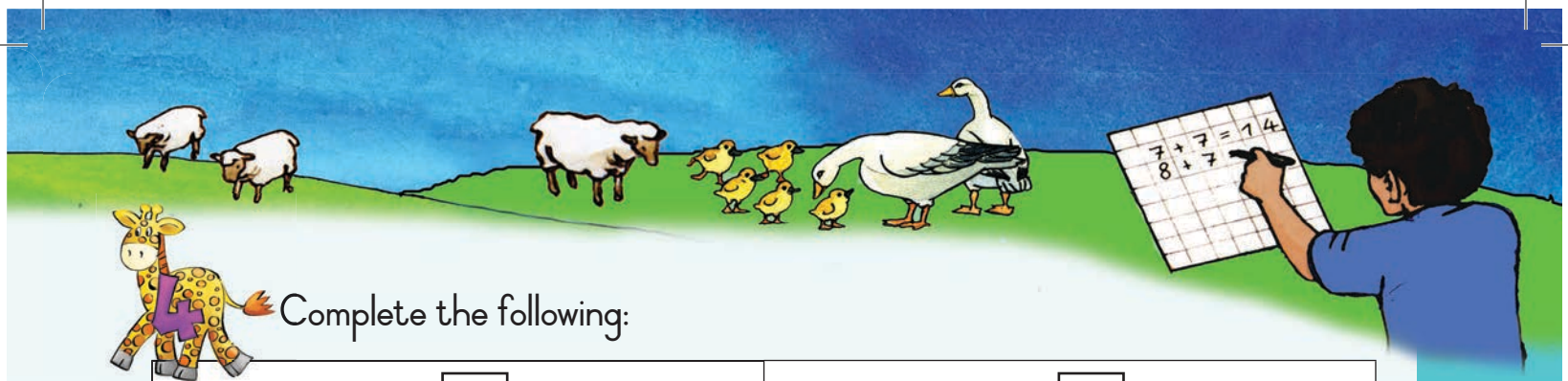

4 Complete the following:

$12 \times 2 = \square$	$15 \times 2 = \square$
$10 + 2 \times 2$	$10 + 5 \times 2$
$= 10 + 2 \times 2$	$= \square + \square \times \square$
$= 10 \times 2 + 2 \times 2$	$= \square \times \square + \square \times \square$
$= 20 + 4$	$= \square + \square$
$= 24$	$= \square$

5

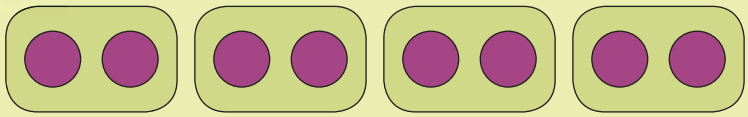

$2 + 2 + 2 + 2 = 8$

or

$4 \times 2 = 8$

or

$8 \div 2 = 4$

This is a division symbol.

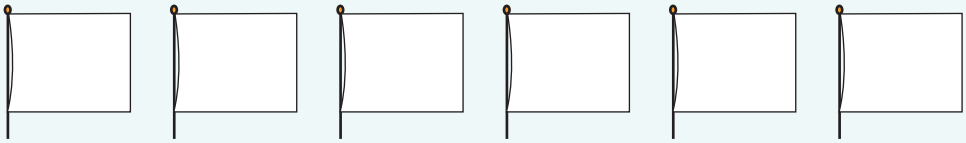

Draw 2 stars on each flag.

2 + ____ + ____ + ____ + ____ + ____ = ____

____ × ____ = ____

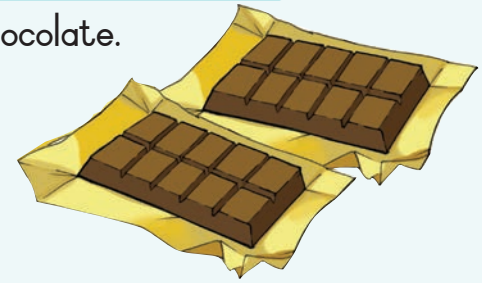

6 How many blocks in these slabs of chocolate.

____ × ____ = ____

____ × ____ = ____

Teacher:
Sign:
Date:

11 12 13 14 15 16 17 18 19 20

ENG NUM G2 BK2_BODY.indb 43 2014/07/03 10:33 PM

Quarter past

Date:

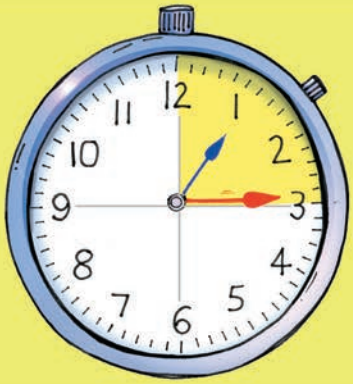

1 Talk about the clock.

The short hand just passed one.

The long hand stands on fifteen minutes.

We say it is quarter past one.

We mean it is a quarter of an hour (15 minutes) after the 1st hour.

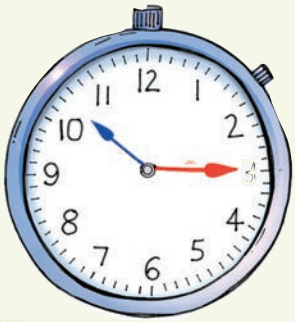

2 What is the time?

The short hand just passed _____ .

The long hand stands on _____ minutes.

We say it is _____ past _____.

3 Draw the long hand and short hand.

Quarter past 8.

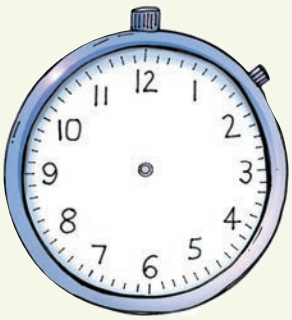

Quarter past 3.

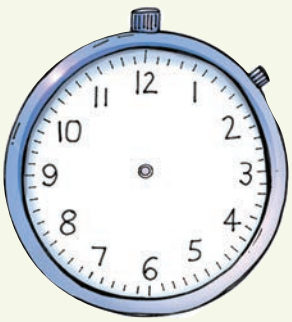

ENG NUM G2 BK2_BODY.indb 44 2014/07/03 10:33 PM

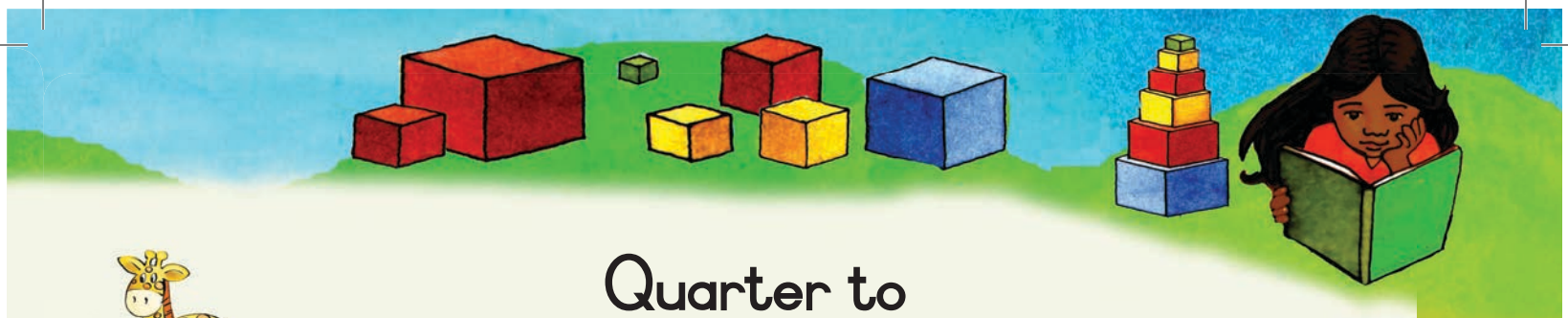

Quarter to

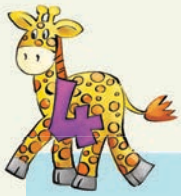

Talk about the clock.

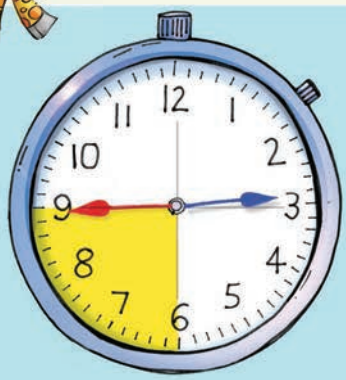

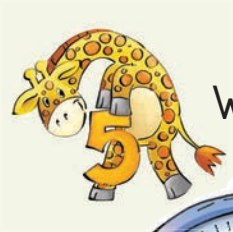

The short hand is just before three.

The long hand stands on forty five minutes.

We say it is quarter to three.

We mean it is a quarter of an hour (15 minutes) before the 3rd hour.

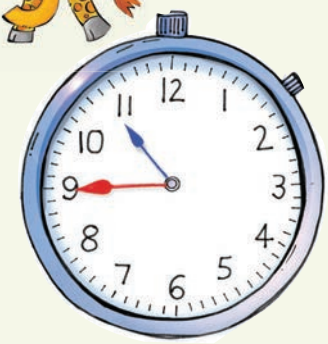

What is the time?

The short hand is just before _____ .

The long hand stands on _____ minutes.

We say it is _____ to _____.

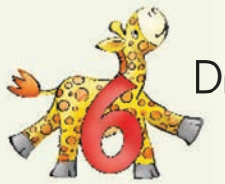

Draw the long hand and short hand.

Quarter to 4.

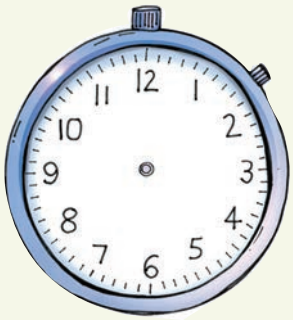

Quarter to 8.

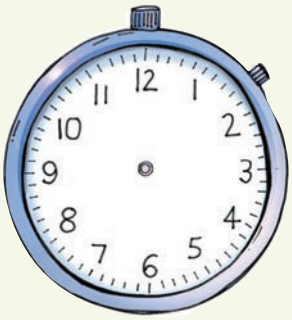

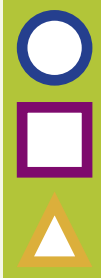

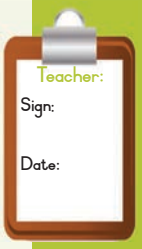

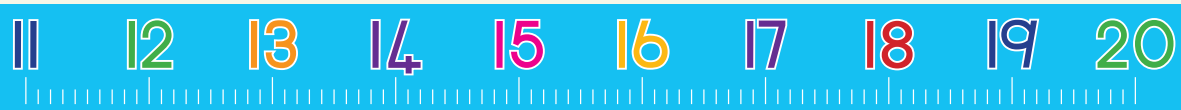

ENG NUM G2 BK2_BODY.indb 45 2014/07/03 10:33 PM

Time passes

Date:

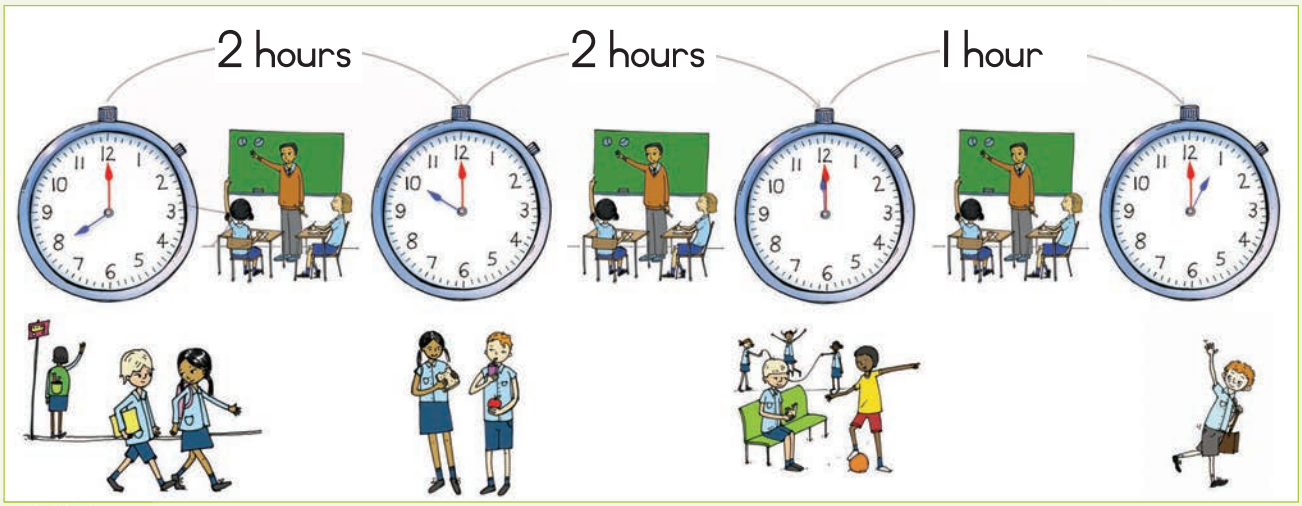

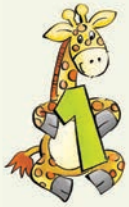

How long did it take to complete the activity?

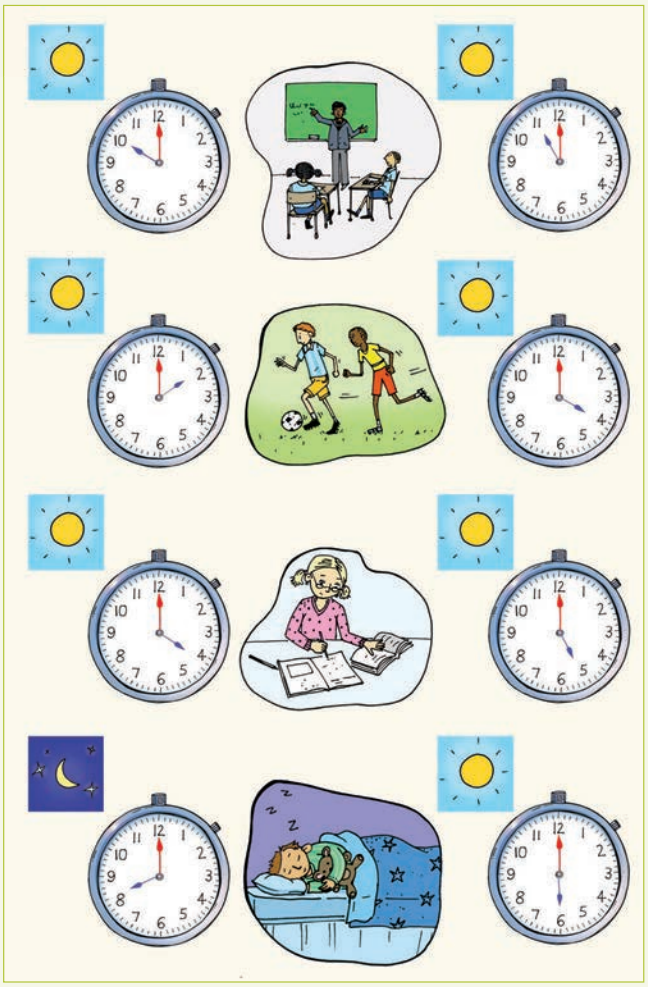

ENG NUM G2 BK2_BODY.indb 46 2014/07/03 10:33 PM

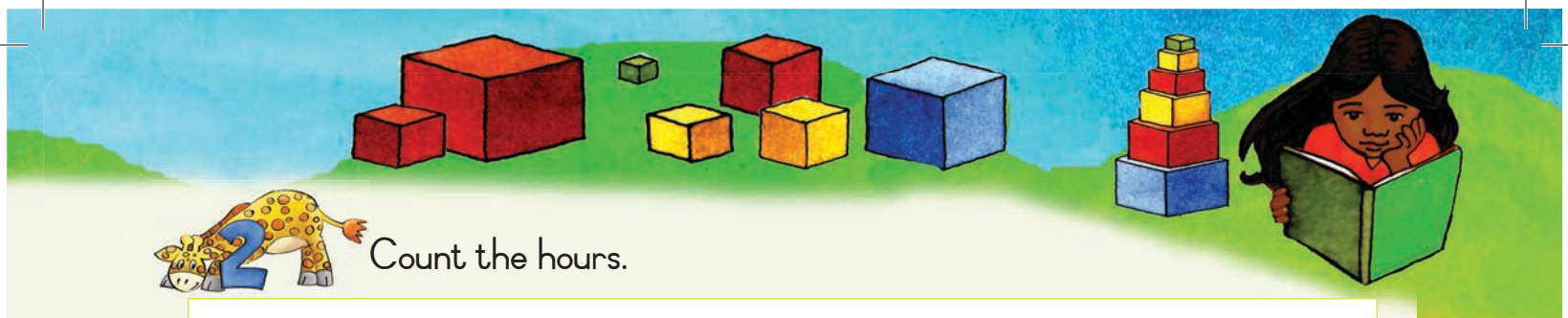

2 Count the hours.

How many hours is it from 4 o'clock to 7 o'clock? _____

How many hours is it from 8 o'clock to 12 o'clock? _____

How many hours is it from 1 o'clock to 8 o'clock? _____

How many hours is it from 5 o'clock to 10 o'clock? _____

How many hours is it from 2 o'clock to 11 o'clock? _____

3 Draw a picture for.

Bongi went to her friend's house at 10 o'clock on Saturday morning. She came home at 3 o'clock in the afternoon. For how many hours was she away?

4 John went fishing with his father. They left at 4 o'clock in the morning and got home at 10 o'clock at night. For how many hours were they away?

Teacher:

Sign:

Date:

11 12 13 14 15 16 17 18 19 20

ENG NUM G2 BK2_BODY.indb 47 2014/07/03 10:33 PM

Date:

Double up

Term 3

1 Look at the first and second picture. What happened?

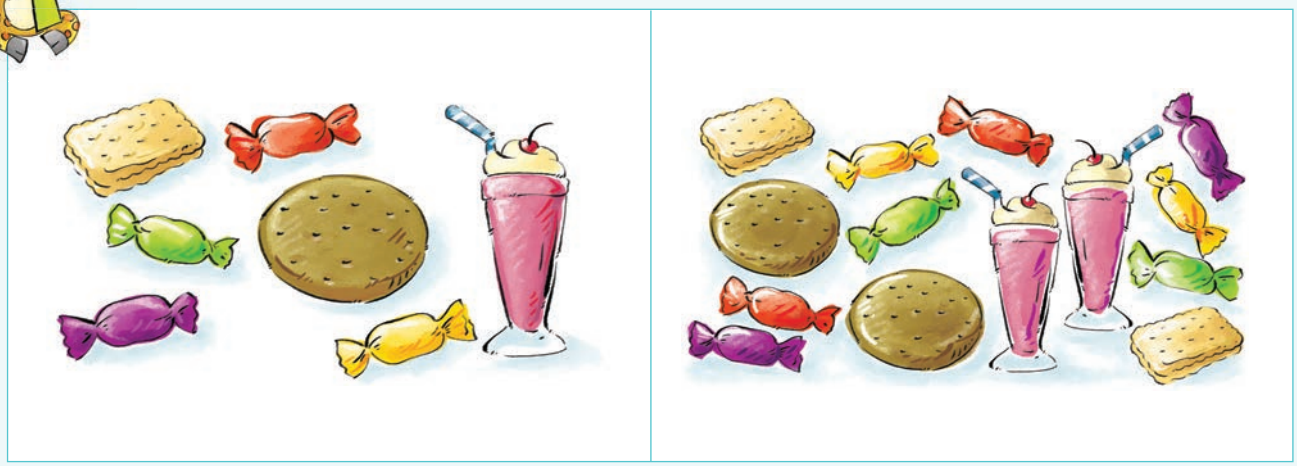

2 Add the dots and write a sum for each.

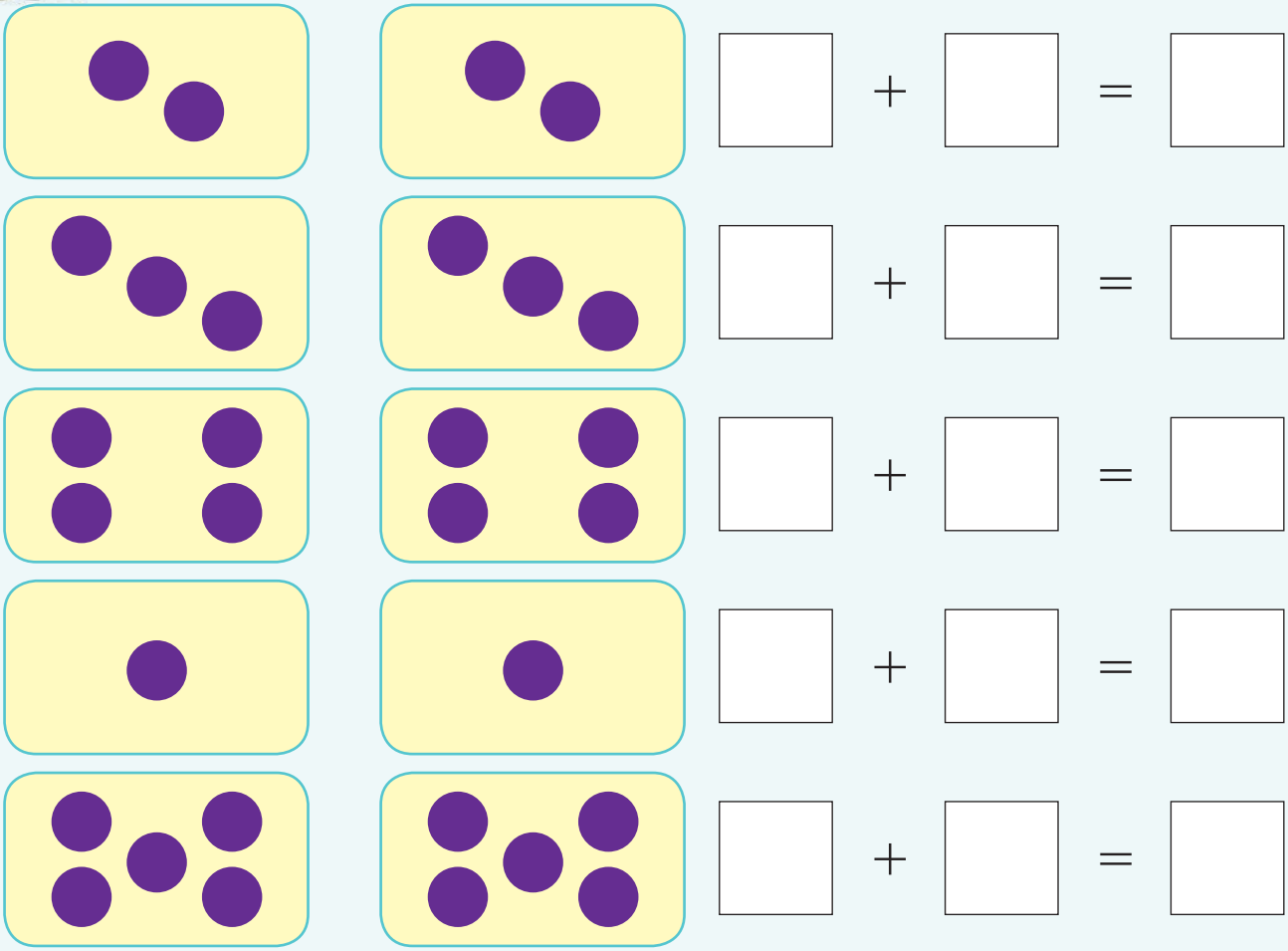

ENG NUM G2 BK2_BODY.indb 48 2014/07/03 10:33 PM

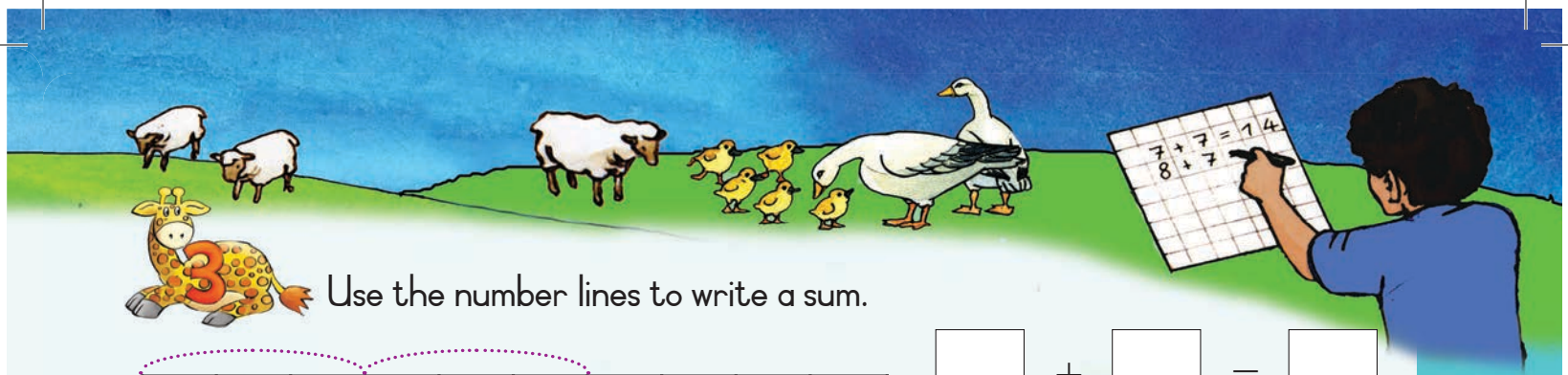

3 Use the number lines to write a sum.

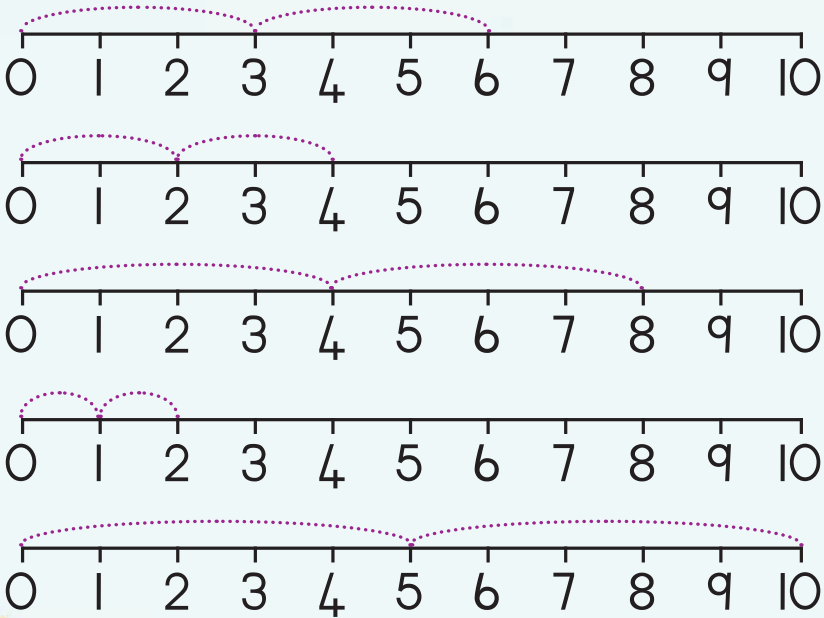

☐	+	☐	=	☐		
☐	+	☐	=	☐		
☐	+	☐	=	☐		
☐	+	☐	=	☐		
☐	+	☐	=	☐		

4 Double the following numbers.

Double 1	☐	+	☐	=	☐	2	×	☐	=	☐
Double 2	☐	+	☐	=	☐	2	×	☐	=	☐
Double 3	☐	+	☐	=	☐	2	×	☐	=	☐
Double 4	☐	+	☐	=	☐	2	×	☐	=	☐
Double 5	☐	+	☐	=	☐	2	×	☐	=	☐

2 4 6 8 10 12 14

Teacher:
Sign:
Date:

11 12 13 14 15 16 17 18 19 20

ENG NUM G2 BK2_BODY.indb 49 2014/07/03 10:33 PM

Date:

Doubling and halving

1 Look at the two pictures. Make your own story.

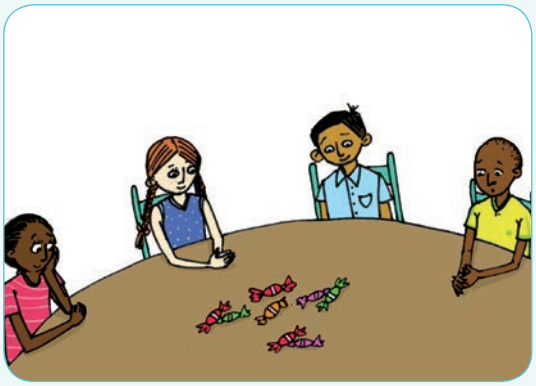

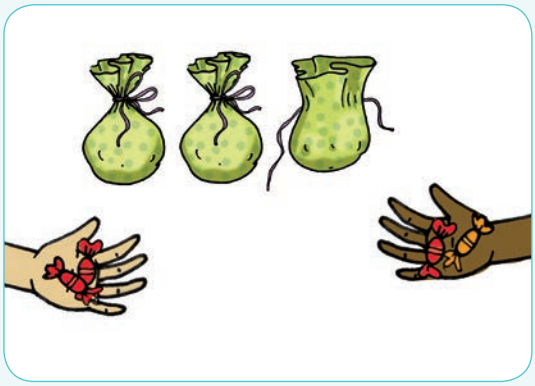

2 Count the objects and colour in half of them.

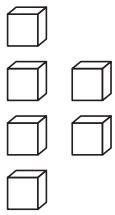

Count ☐

Half is ☐

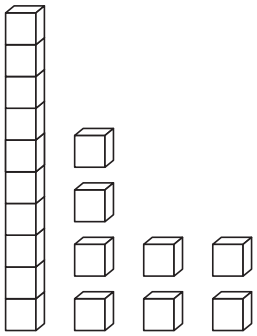

Count ☐

Half is ☐

3 Complete the following and make a drawing.

Double 12 is ☐

☐ + ☐

4 Complete.

14		8			2	16			9

ENG NUM G2 BK2_BODY.indb 50 2014/07/03 10:33 PM

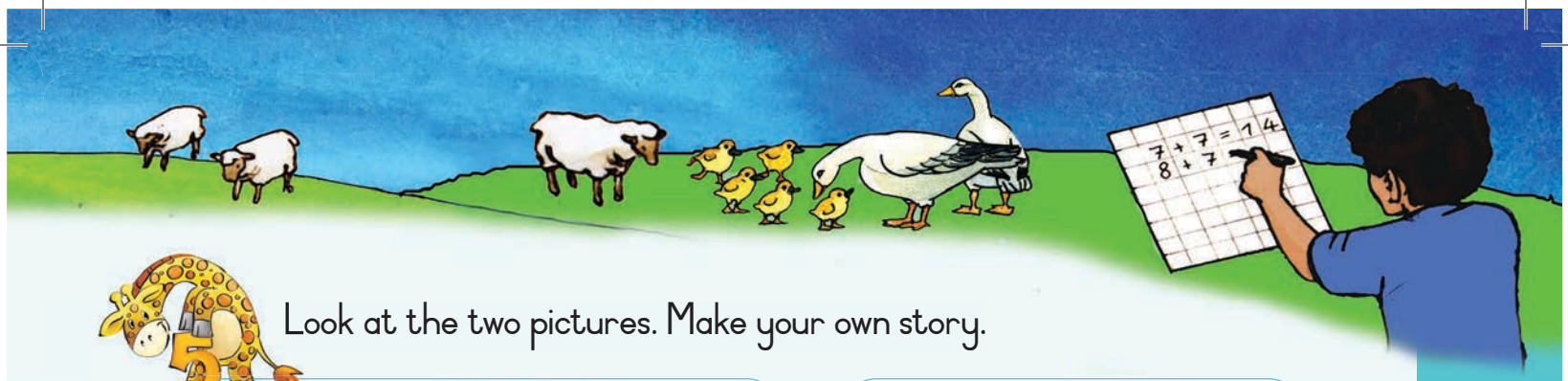

5 Look at the two pictures. Make your own story.

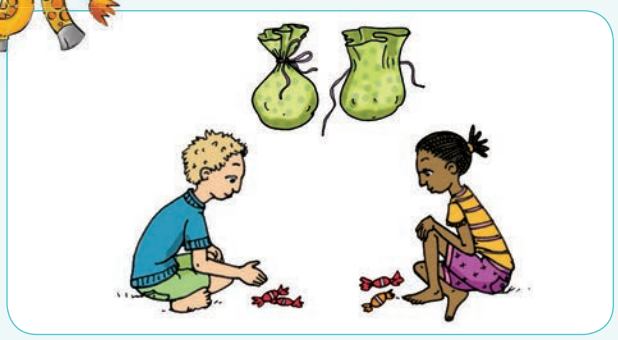

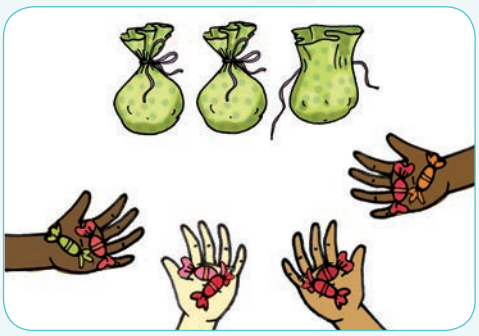

There are 10 sweets in a bag.

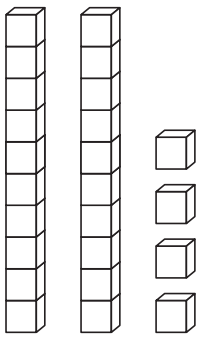

6 Count the objects and colour in half of them.

Count ☐

Half is ☐

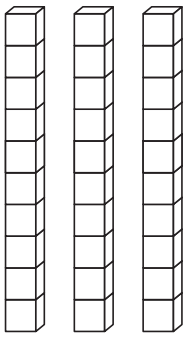

Count ☐

Half is ☐

7 Complete the following and make a drawing.

Double 16 is ☐

☐ + ☐

8 Complete.

34			36	40
	22	19		

Teacher:

Sign:

Date:

11 12 13 14 15 16 17 18 19 20

ENG NUM G2 BK2_BODY.indb 51 2014/07/03 10:33 PM

88

More multiplication

Date:

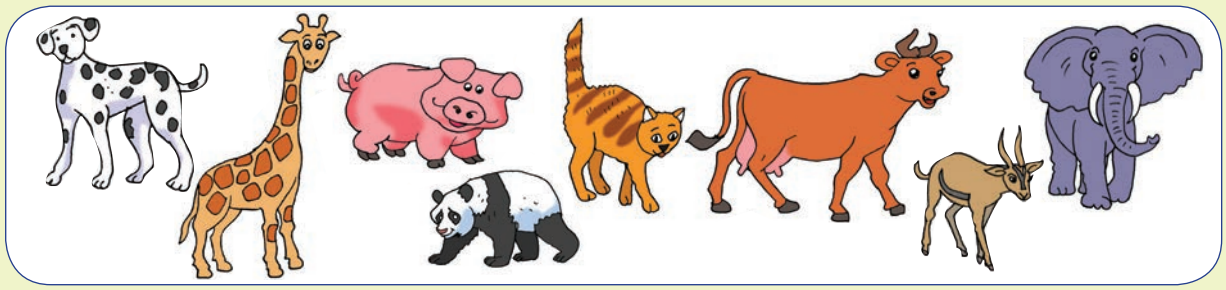

All these animals have 4 legs. All these animals have 2 eyes.

What is the total number of feet in this picture? ☐

What is the total number of ears in this picture? ☐

1 Look at the picture and complete the following:

Dogs

☐ × ☐ = ☐
Number of dogs — Feet per animal

☐ × ☐ = ☐
Number of dogs — Eyes per animal

Wild animals

☐ × ☐ = ☐
Number of wild animals — Legs per animal

☐ × ☐ = ☐
Number of wild animals — Ears per animal

2 Complete the following:

4	8	12							
40	36	32							

3 Complete the following:

5 × 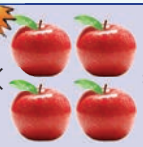 = ☐ apples

4 × 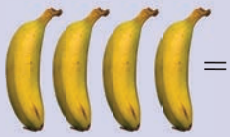 = ☐ bananas

6 × 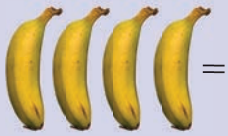 = ☐ bananas

7 × 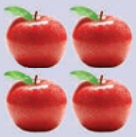 = ☐ apples

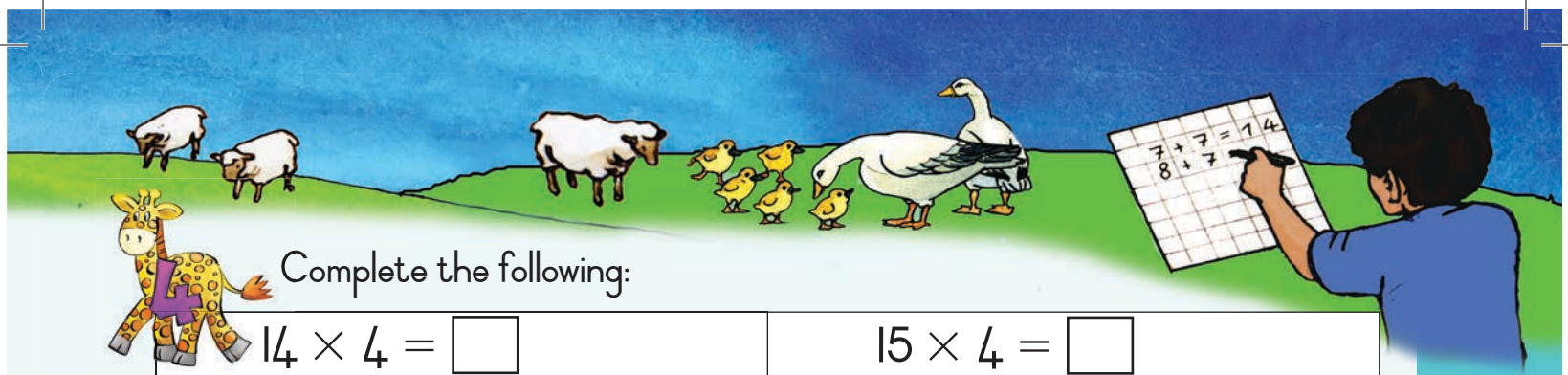

ENG NUM G2 BK2_BODY.indb 52 2014/07/03 10:33 PM

4 Complete the following:

$14 \times 4 = \square$ $10 + 4 \times 4$ $= 10 + 4 \times 4$ $= 10 \times 4 + 4 \times 4$ $= 40 + 16$ $= 56$	$15 \times 4 = \square$ $10 + 5 \times 4$ $= \square + \square \times \square$ $= \square \times \square + \square \times \square$ $= \square + \square$ $= \square$

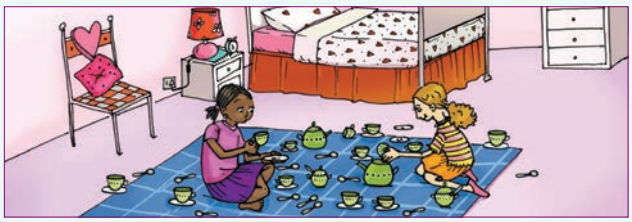

5 Two friends play with two tea sets. Afterwards they sort them. What do they need to have exactly the same of each?

6 Complete the following.

Share 19 marbles equally between 4 children. Each get ☐ Left over ☐	Share 22 pencils equally between 4 children. Each get ☐ Left over ☐

7 Draw pictures to show your answers.

Share 23 books between 4 children. Each get ☐ Left over ☐	Share 15 books between 4 children. Each get ☐ Left over ☐

Teacher:
Sign:
Date:

11 12 13 14 15 16 17 18 19 20

ENG NUM G2 BK2_BODY.indb 53 2014/07/03 10:33 PM

89 Number patterns

Date:

1 What will the number on the next leaf be?

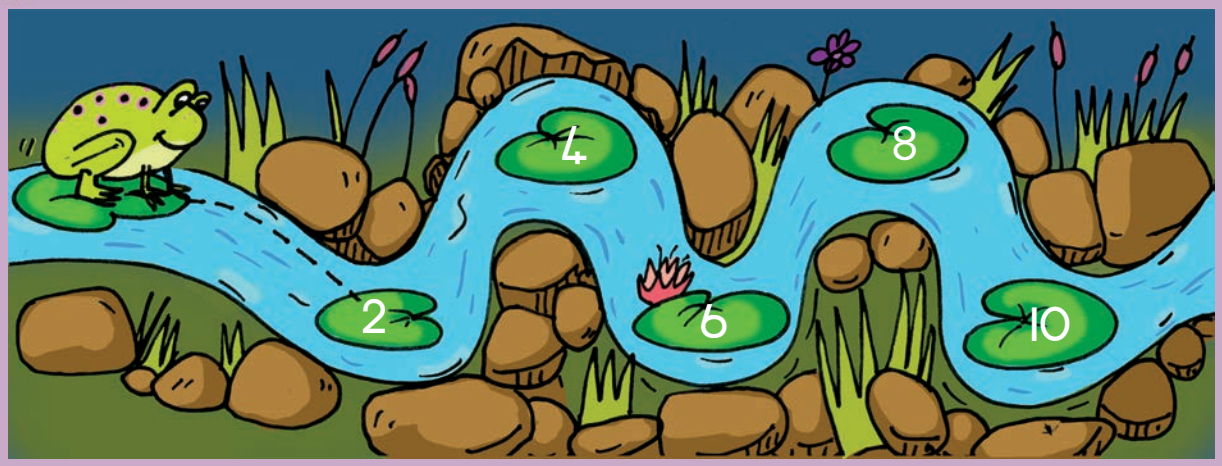

2 Identify the pattern. Draw the path, starting with the smallest number.

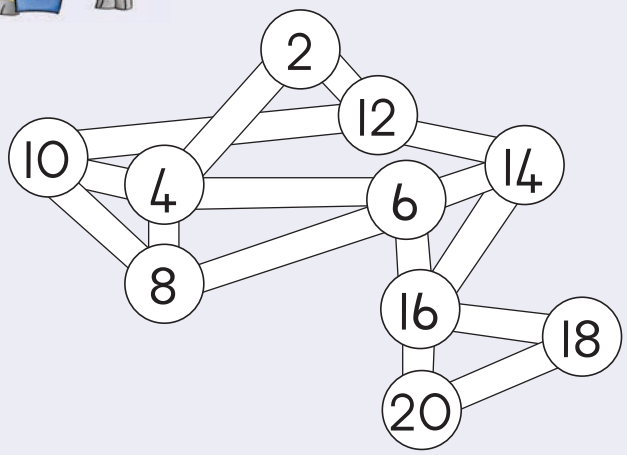

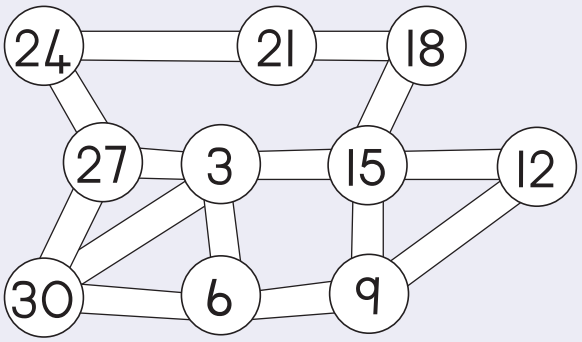

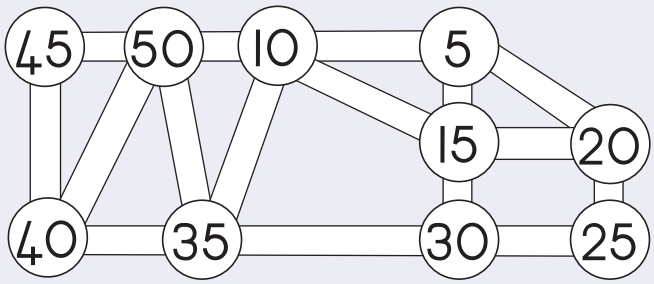

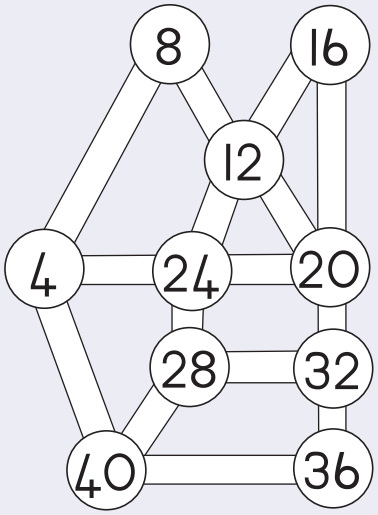

ENG NUM G2 BK2_BODY.indb 54 2014/07/03 10:33 PM

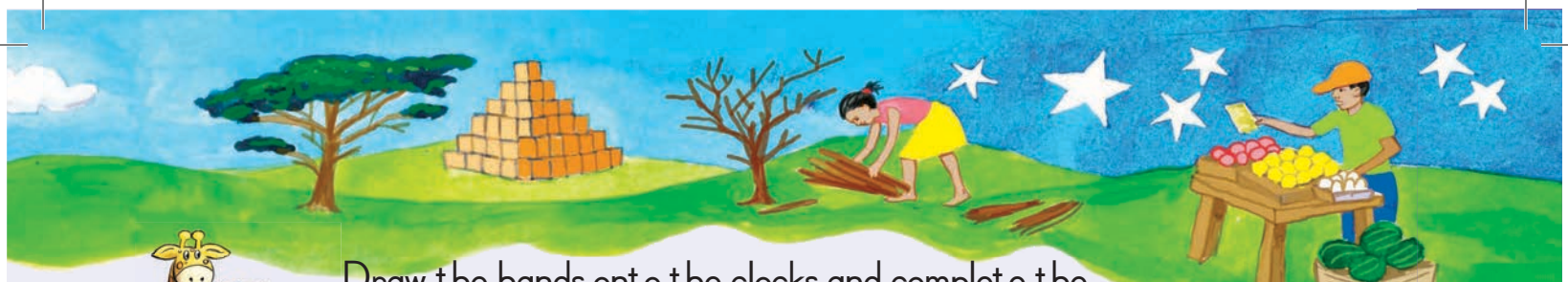

Draw the hands onto the clocks and complete the pattern of times.

4:20	4:25	___:___	___:___	___:___
11:10	11:20	11:30	___:___	___:___
9:25	9:40	9:55	___:___	___:___
10:30	10:35	10:40	___:___	___:___
5:10	5:20	5:30	___:___	___:___

Teacher:
Sign:
Date:

11 12 13 14 15 16 17 18 19 20

ENG NUM G2 BK2_BODY.indb 55 2014/07/03 10:33 PM

Date:

Fractions – halves

Term 3

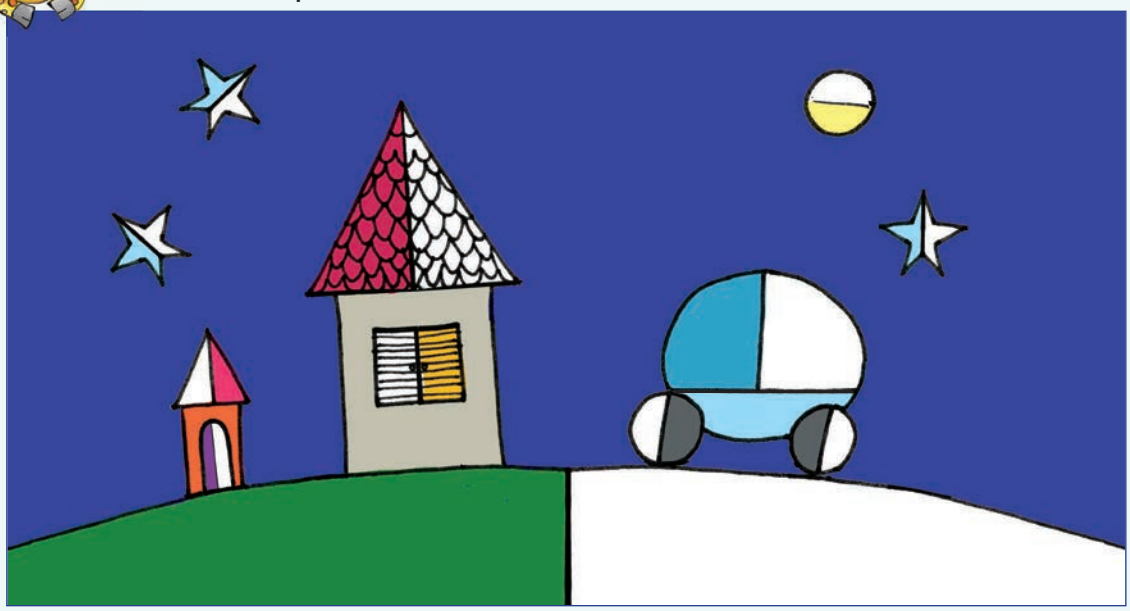

1 Look at the picture. Colour the other halves the same colour.

2 Look at the picture. Tick the shapes that show halves.
Colour one half of each shape that is divided into halves.

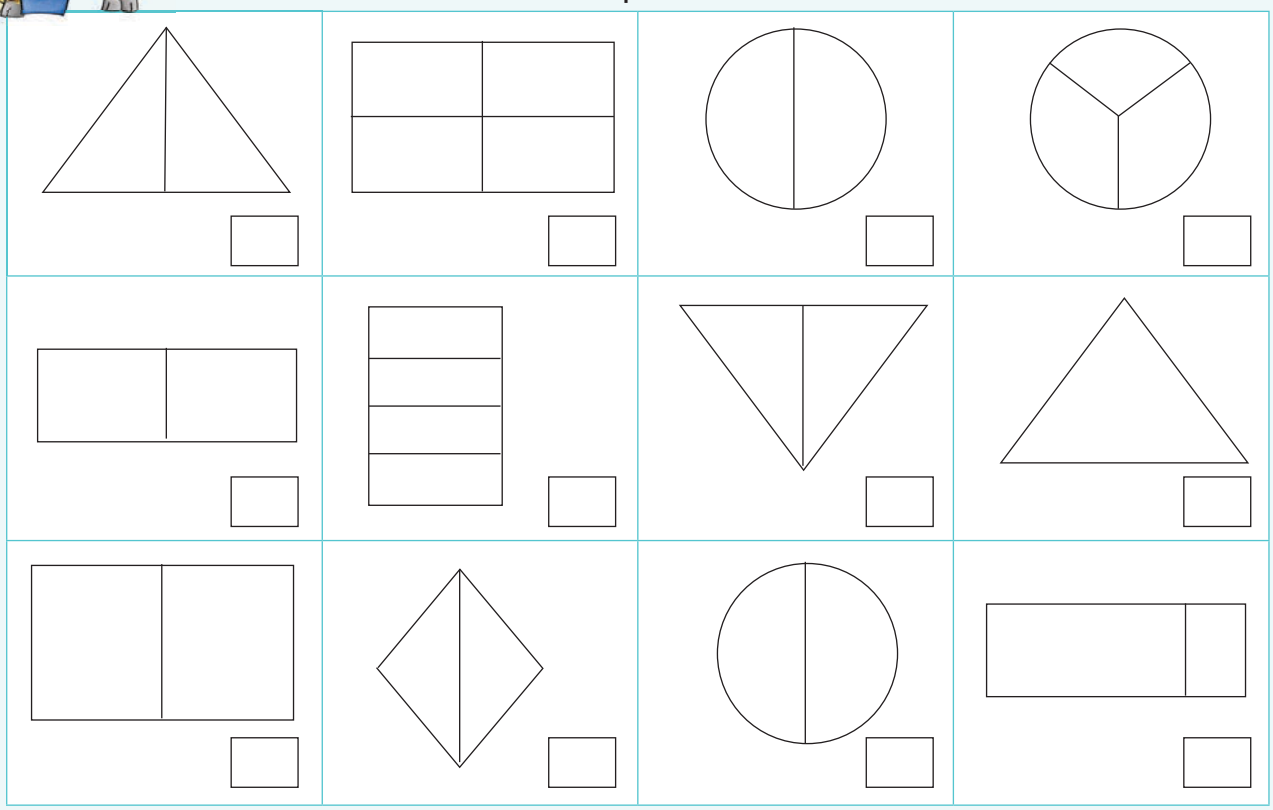

ENG NUM G2 BK2_BODY.indb 56 2014/07/03 10:33 PM

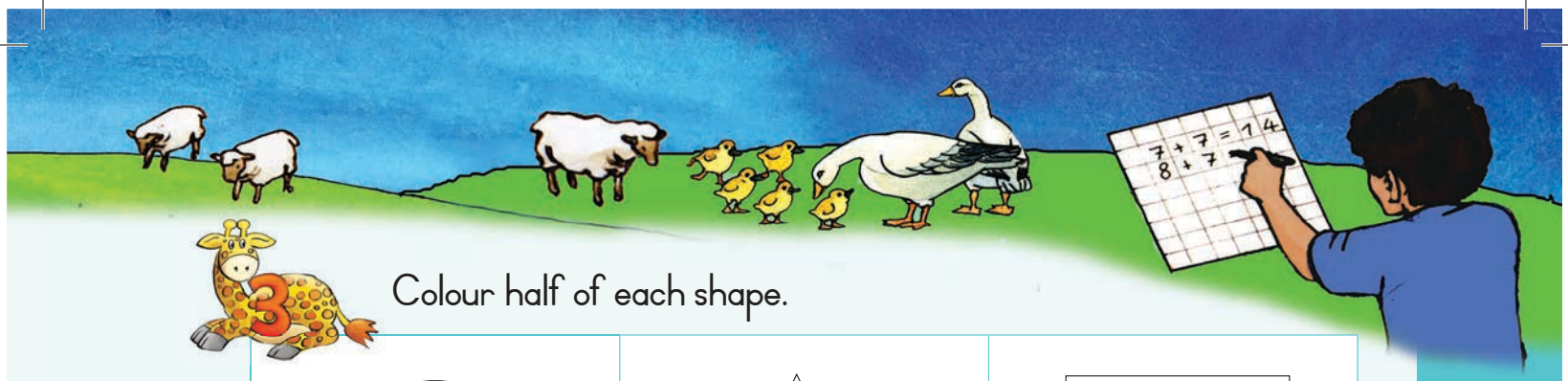

3 Colour half of each shape.

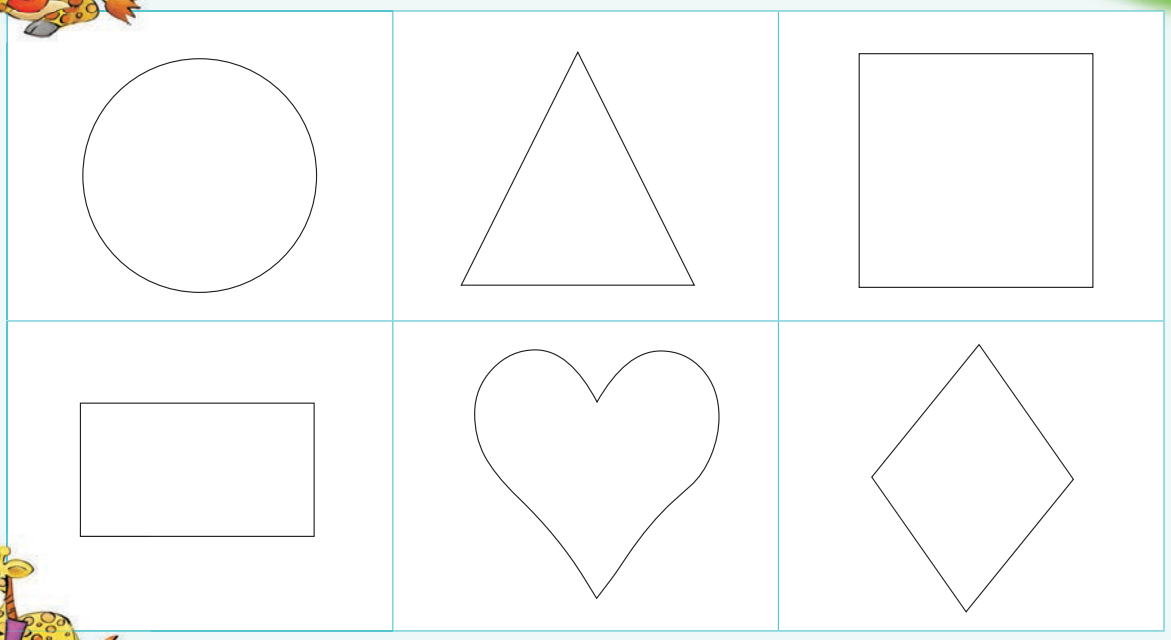

4 Colour half of the animals in each block.

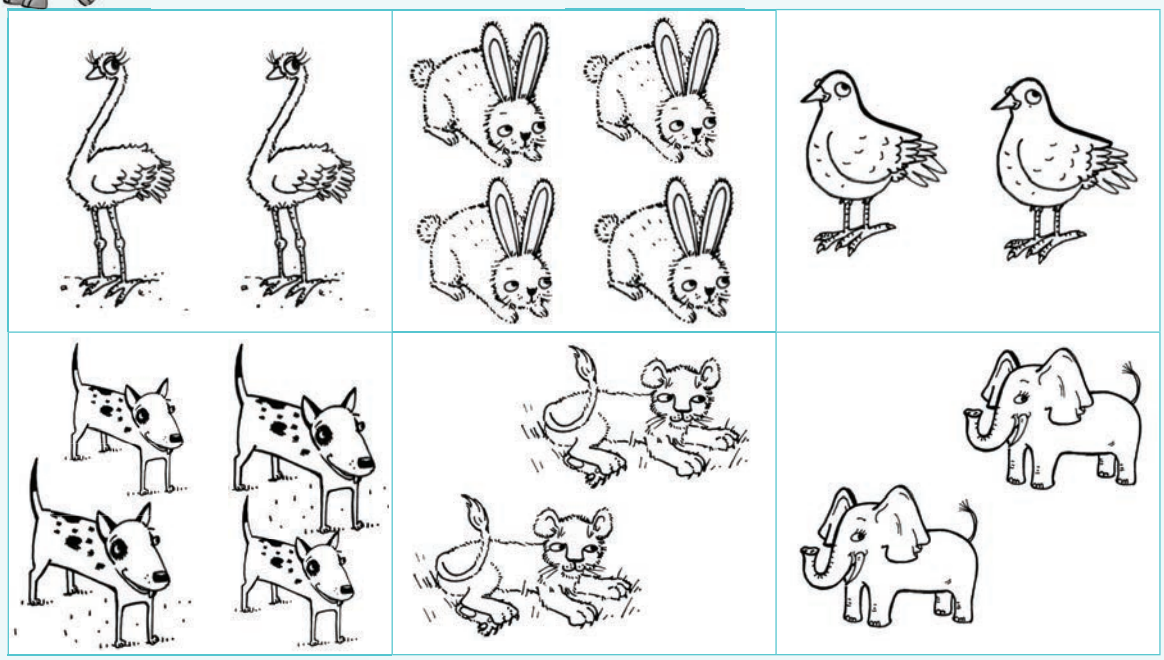

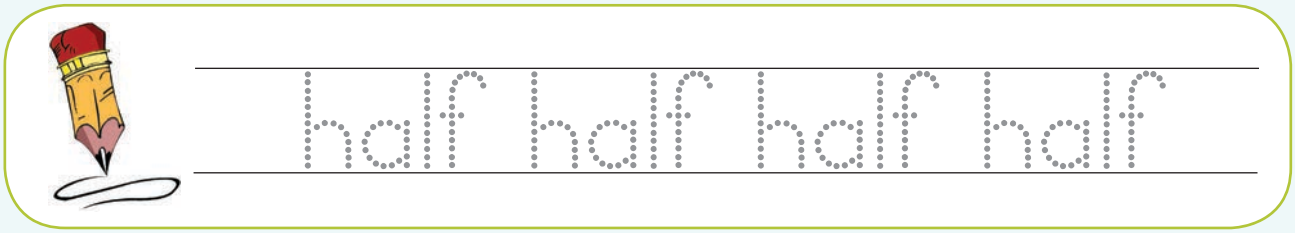

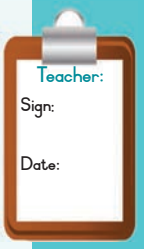

ENG NUM G2 BK2_BODY.indb 57 2014/07/03 10:33 PM

Date:

Fractions – more halves

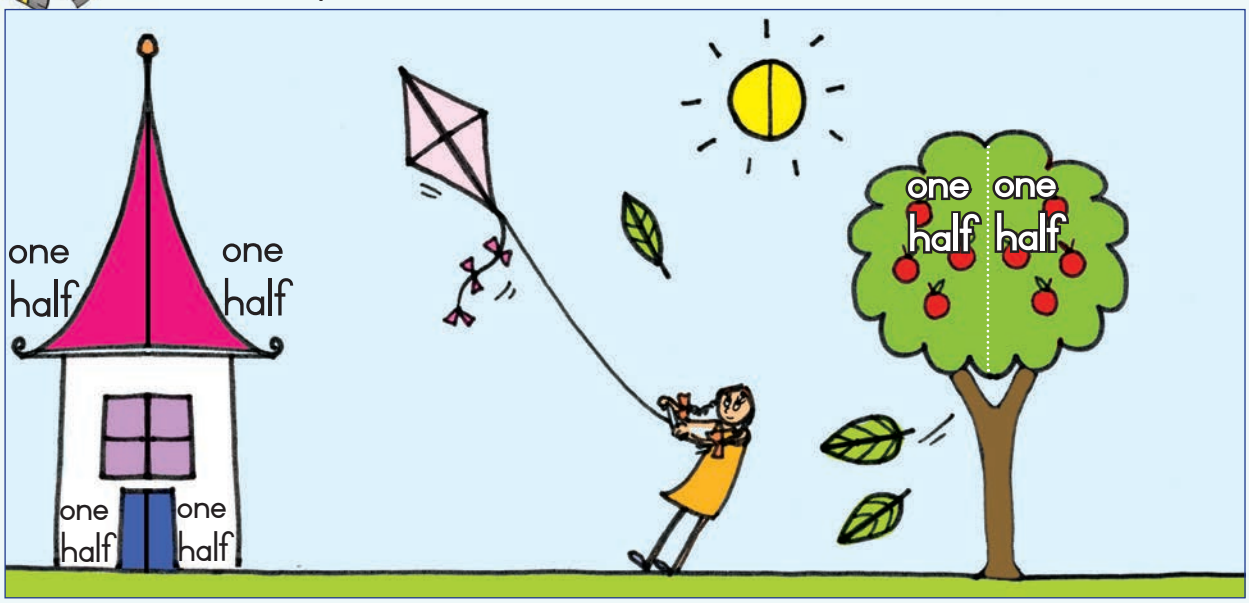

1 Look at the picture. What does one half mean?

2 One half of the apples on the tree is _____.

3 Colour in half the fruit in each group.
What is half the number of fruit in each group?

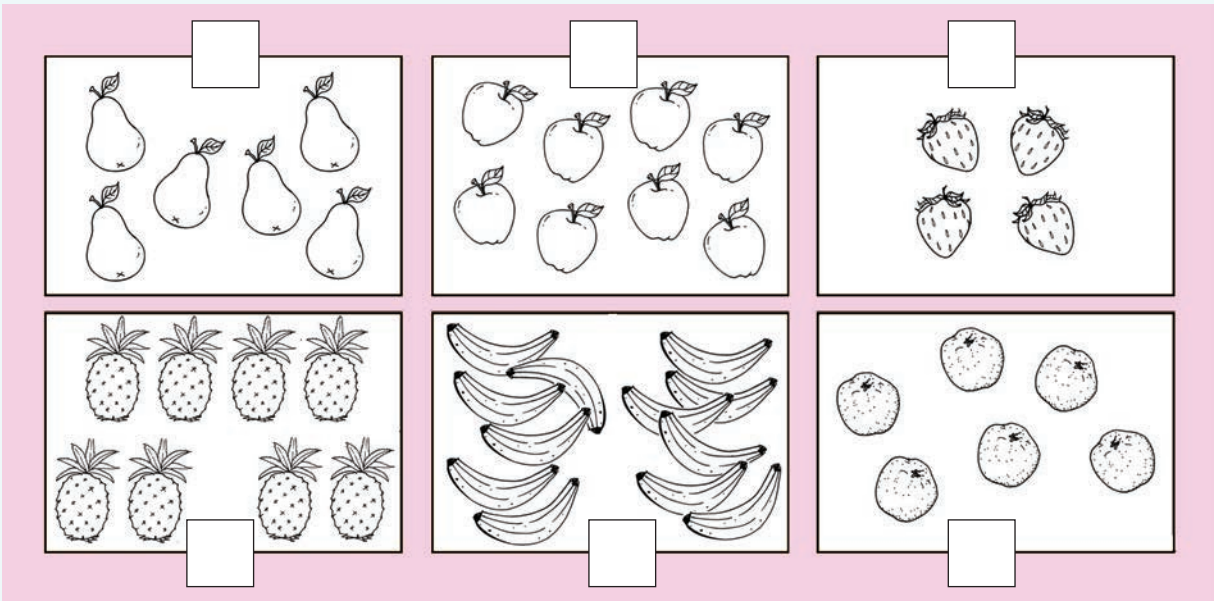

ENG NUM G2 BK2_BODY.indb 58 2014/07/03 10:33 PM

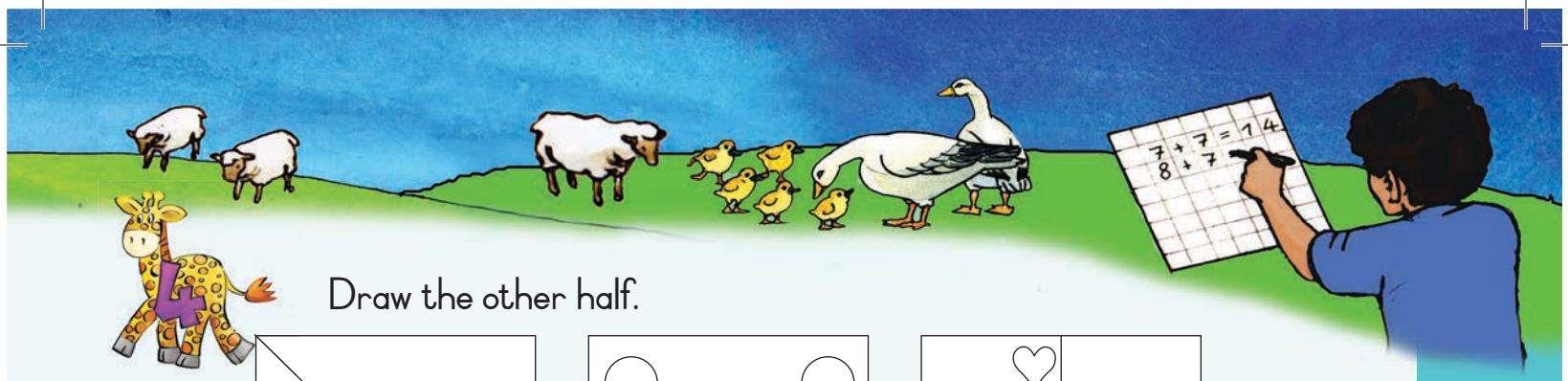

Draw the other half.

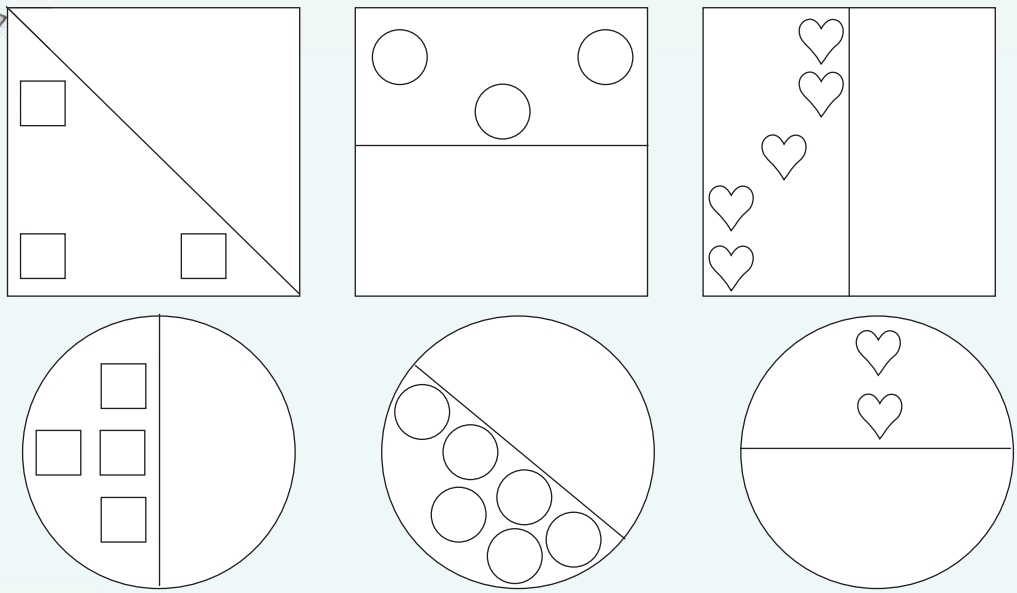

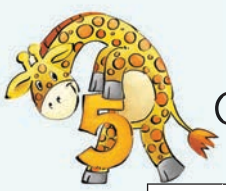

Colour in half of the shapes.

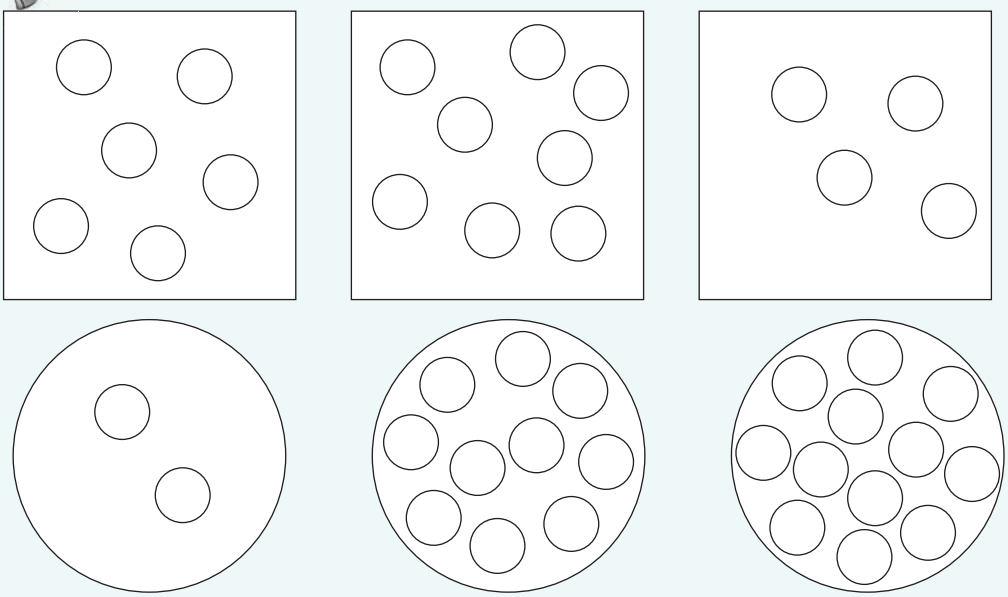

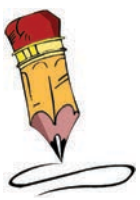

half half half half

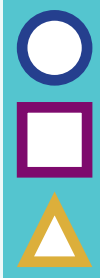

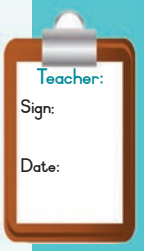

11 12 13 14 15 16 17 18 19 20

ENG NUM G2 BK2_BODY.indb 59 2014/07/03 10:33 PM

Date:

Position and views

Where is the bird standing? The words will help you.

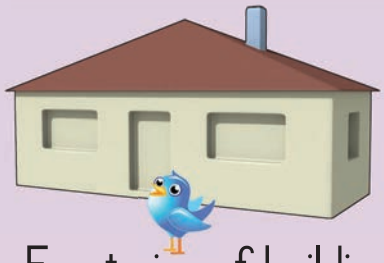

Front view of building.

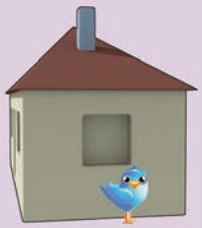

Side view of building.

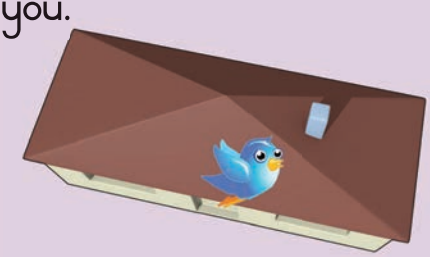

Top view of building.

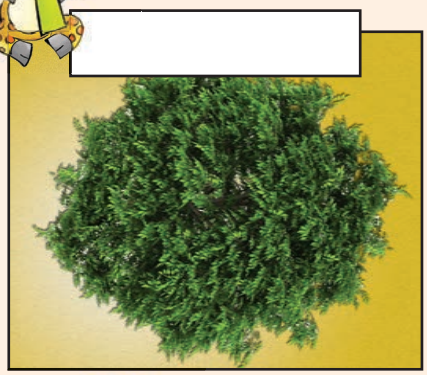

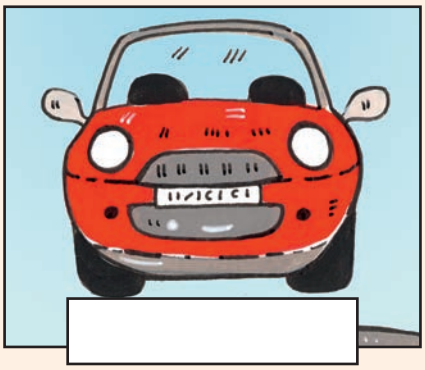

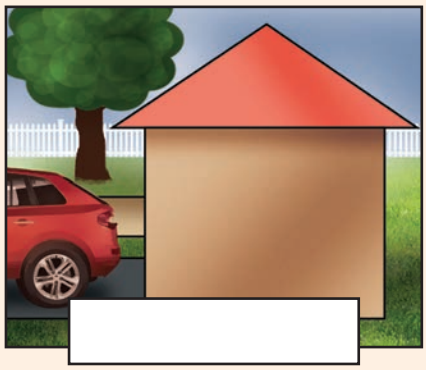

1 Where was this person standing when they saw this?

2 Write these words below the correct picture. What is the person seeing?

front view | top view | side view

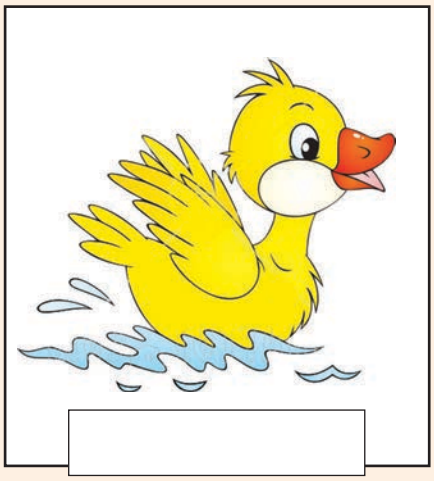

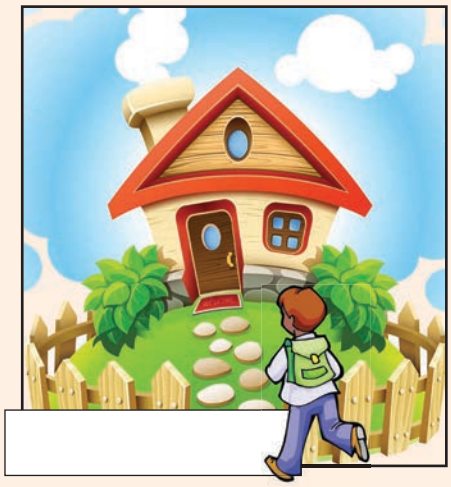

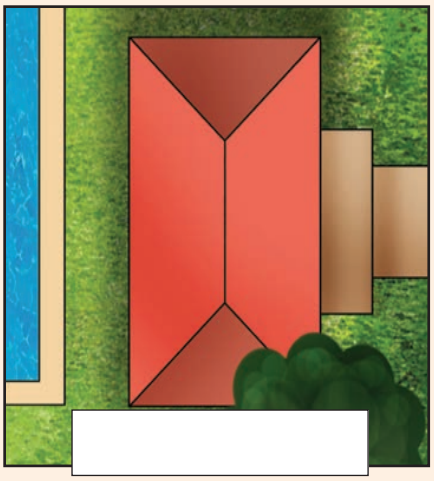

ENG NUM G2 BK2_BODY.indb 60 2014/07/03 10:33 PM

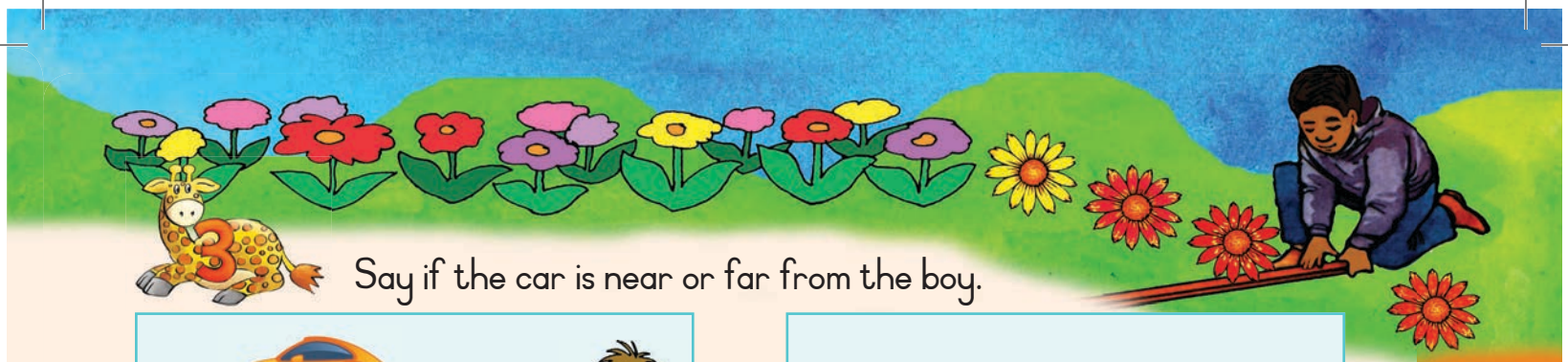

3 Say if the car is near or far from the boy.

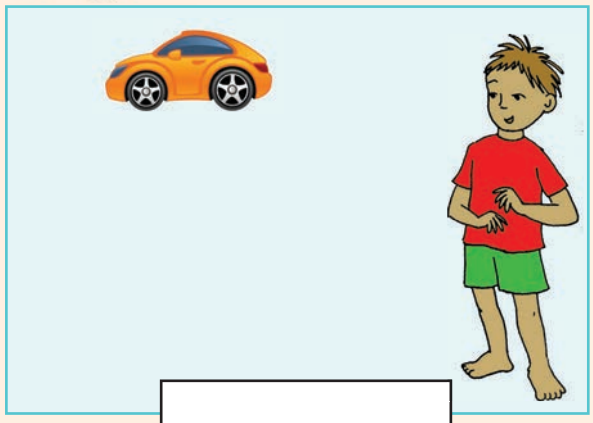

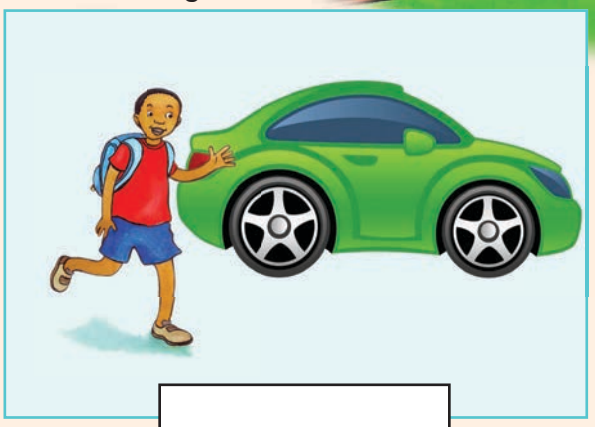

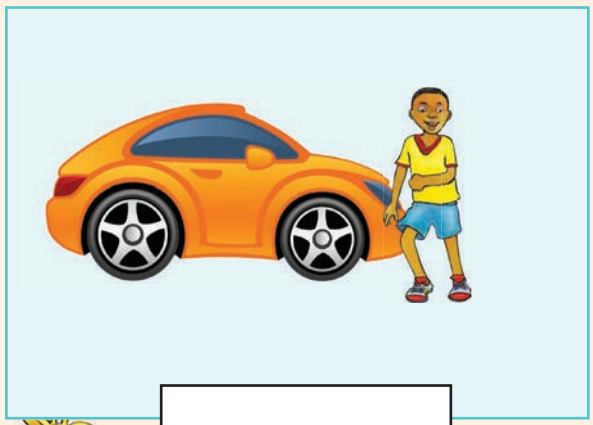

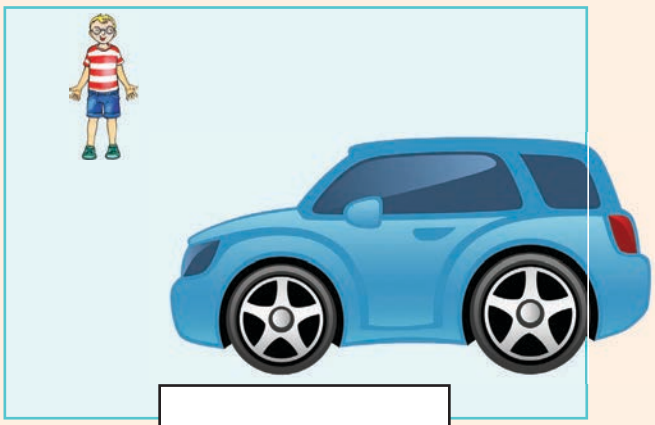

4 Draw a tree near and far from the girl.

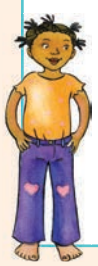

near

far

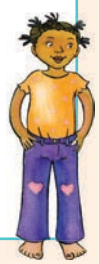

5 Do this activity:

- Look at any two objects with both eyes. What do you see?
- Close the one eye with one hand and what do you see now?

Teacher:

Sign:

Date:

11 12 13 14 15 16 17 18 19 20

ENG NUM G2 BK2_BODY.indb 61 2014/07/03 10:33 PM

93

More and more data

Date:

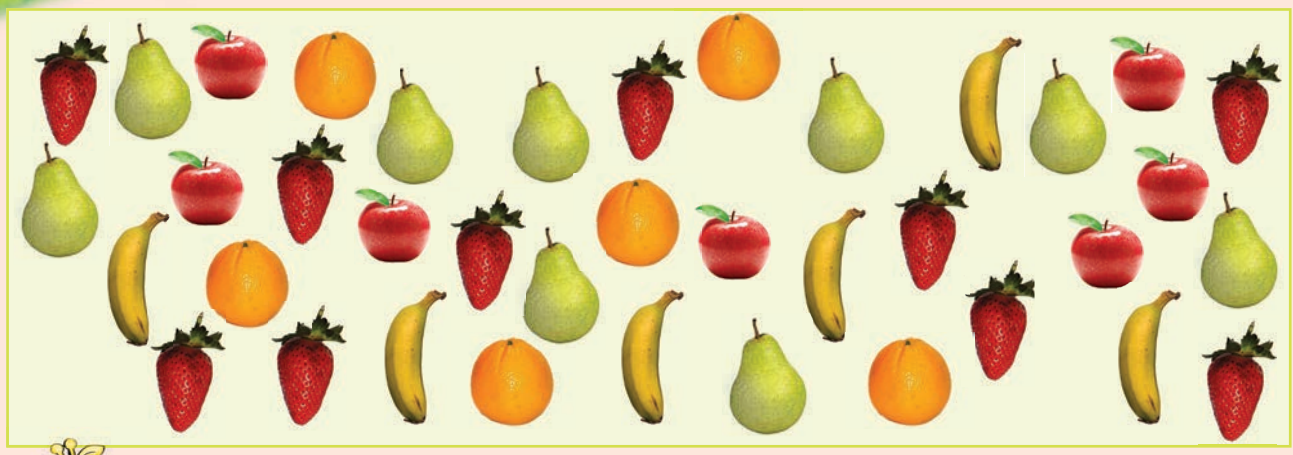

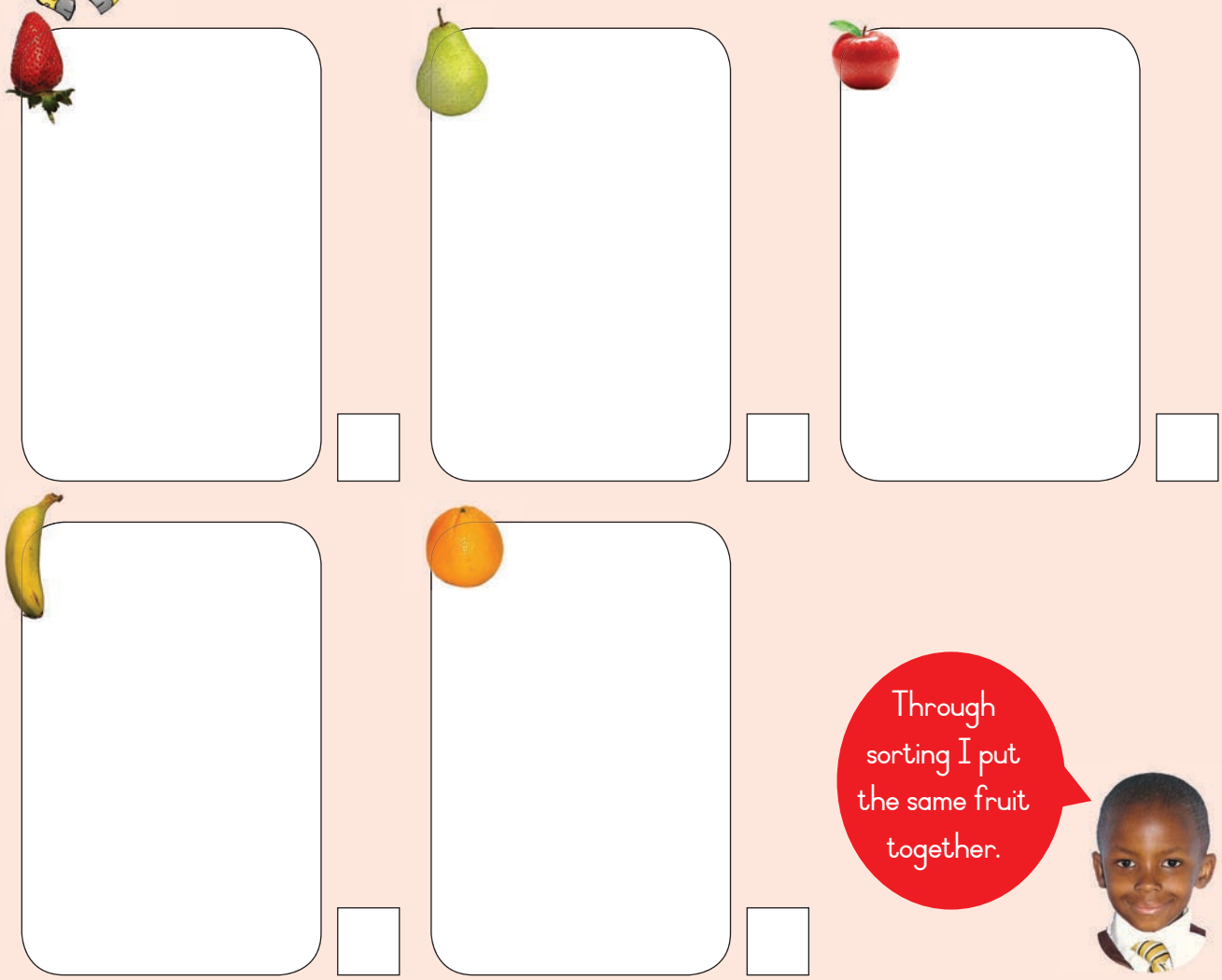

Sort the fruit. Make your own drawing to show it.
Write the total in the box.

Through sorting I put the same fruit together.

ENG NUM G2 BK2_BODY.indb 62 2014/07/03 10:33 PM

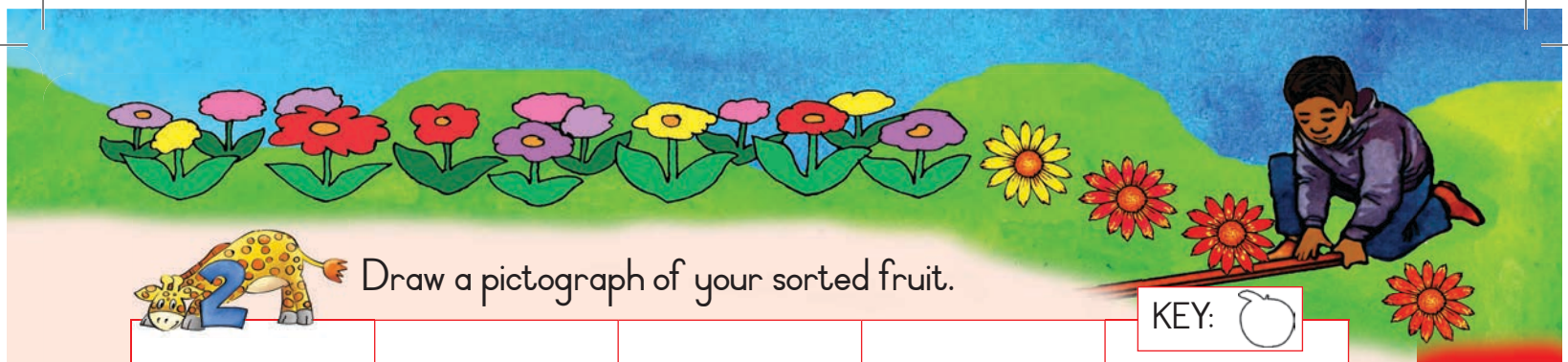

2 Draw a pictograph of your sorted fruit.

KEY:

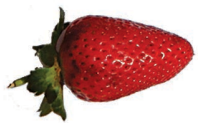	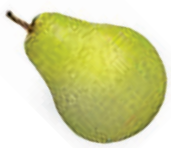	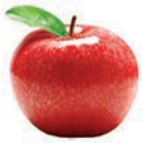	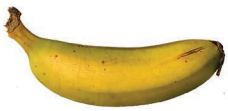	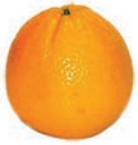

3 Use the information in the pictograph above to complete the bar graph.

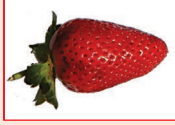	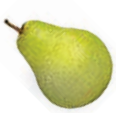	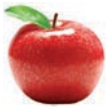	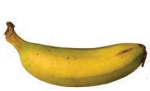	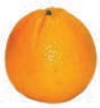

Answer the questions:

Which fruit do we have the most of?

Which fruit do we have the least of?

Teacher:

Sign:

Date:

11 12 13 14 15 16 17 18 19 20

ENG NUM G2 BK2_BODY.indb 63 2014/07/03 10:33 PM

Date:

Fractions – quarters

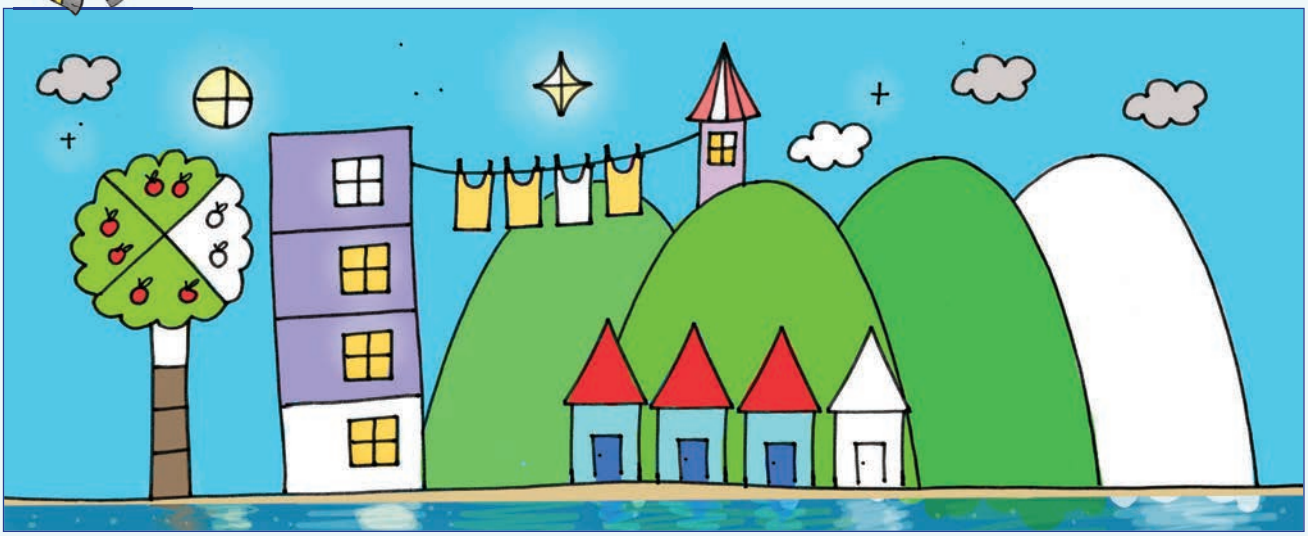

1 Colour the last quarter the same colour.

2 Tick the shapes that show quarters.
Colour one quarter of each shape that is divided into quarters.

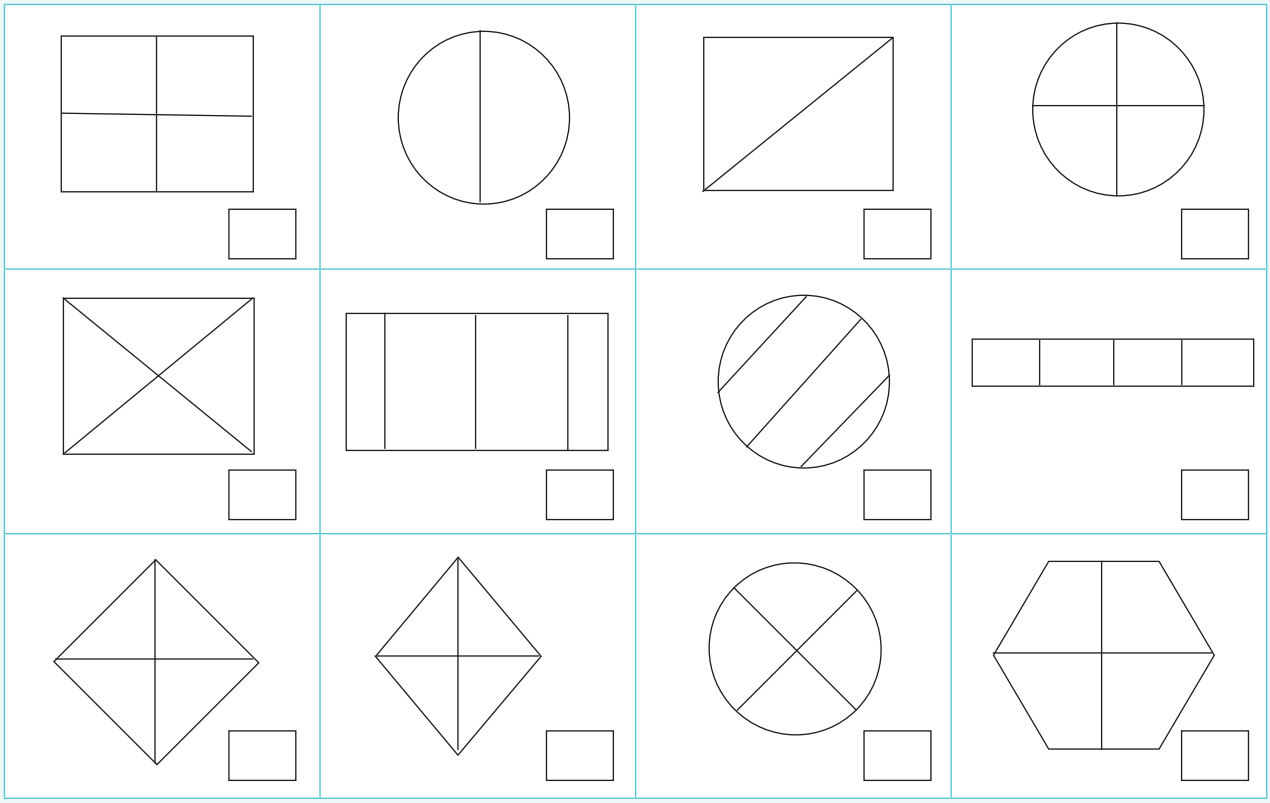

ENG NUM G2 BK2_BODY.indb 64 2014/07/03 10:33 PM

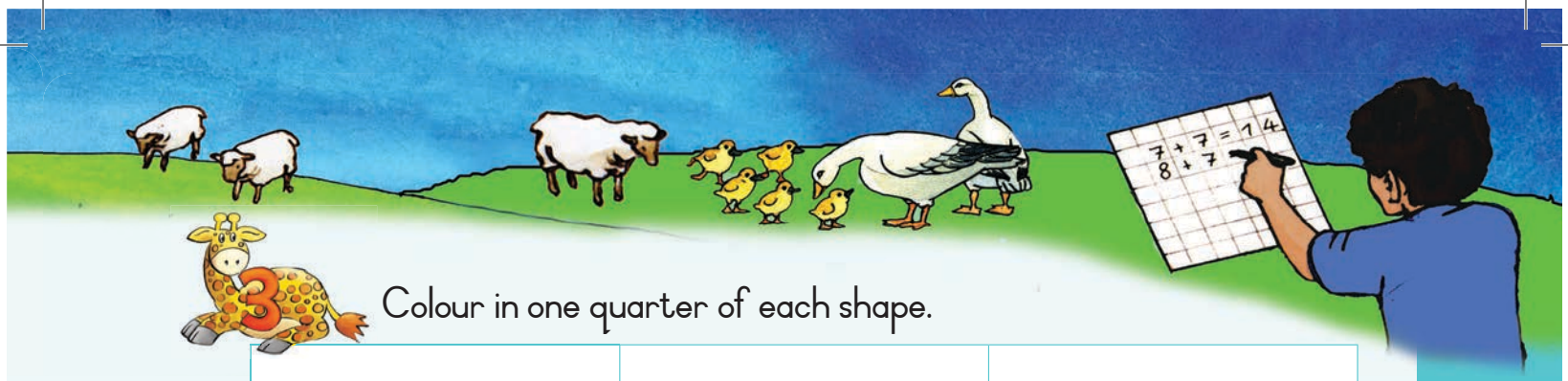

3 Colour in one quarter of each shape.

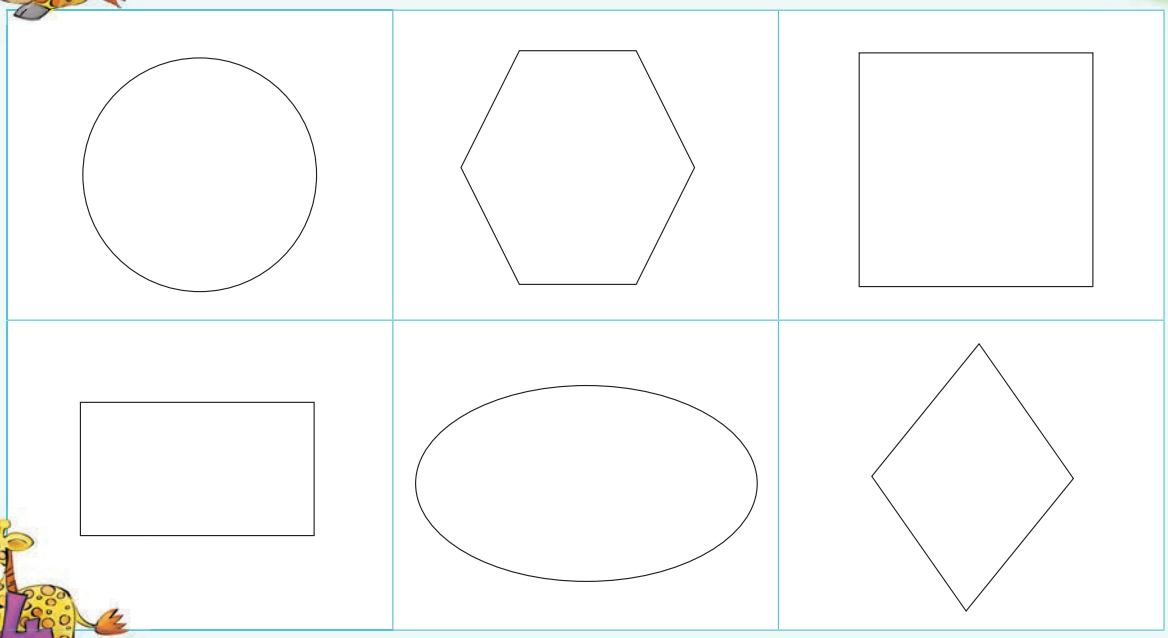

4 Colour in one quarter of each group of animals.

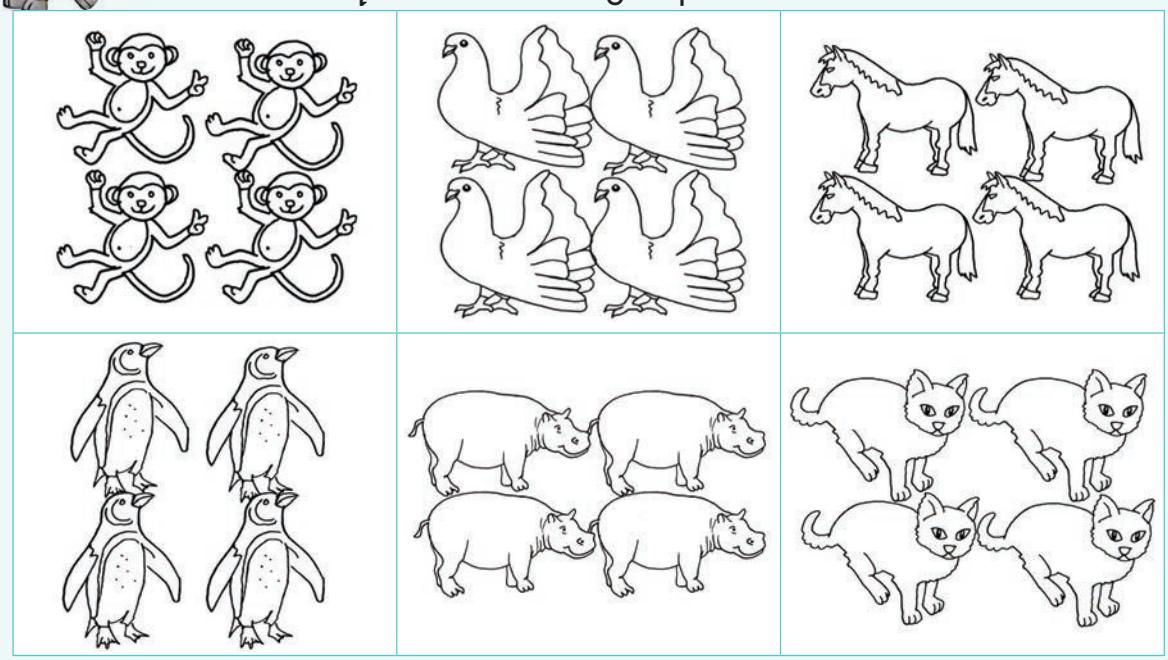

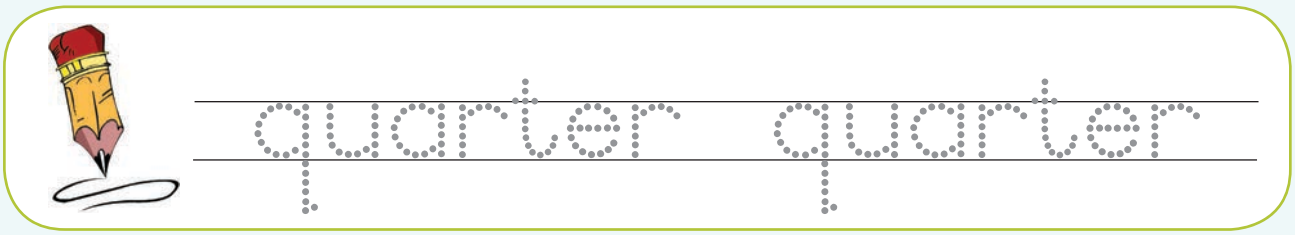

Teacher:
Sign:
Date:

11 12 13 14 15 16 17 18 19 20

ENG NUM G2 BK2_BODY.indb 65 2014/07/03 10:33 PM

Date:

Fractions – more quarters

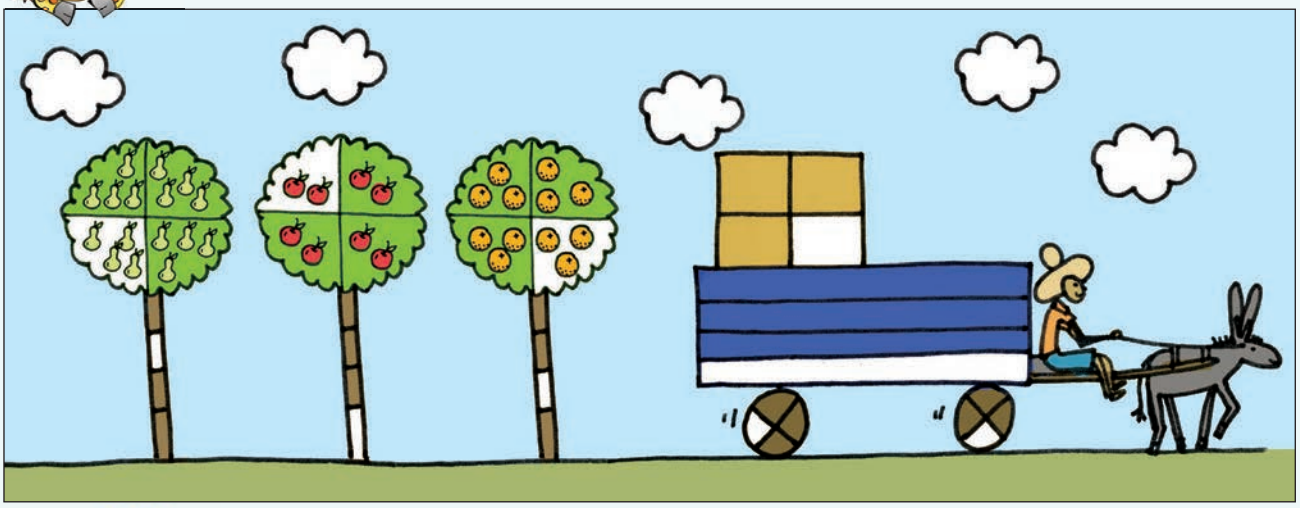

1 Colour the last quarter the same colour.

2 Answer the following:

one quarter of the pears on the tree is _____.

one quarter of the apples on the tree is _____.

one quarter of the oranges on the tree is _____.

3 Colour in a quarter of the fruit in each group. What is a quarter of the number of the fruit in each group?

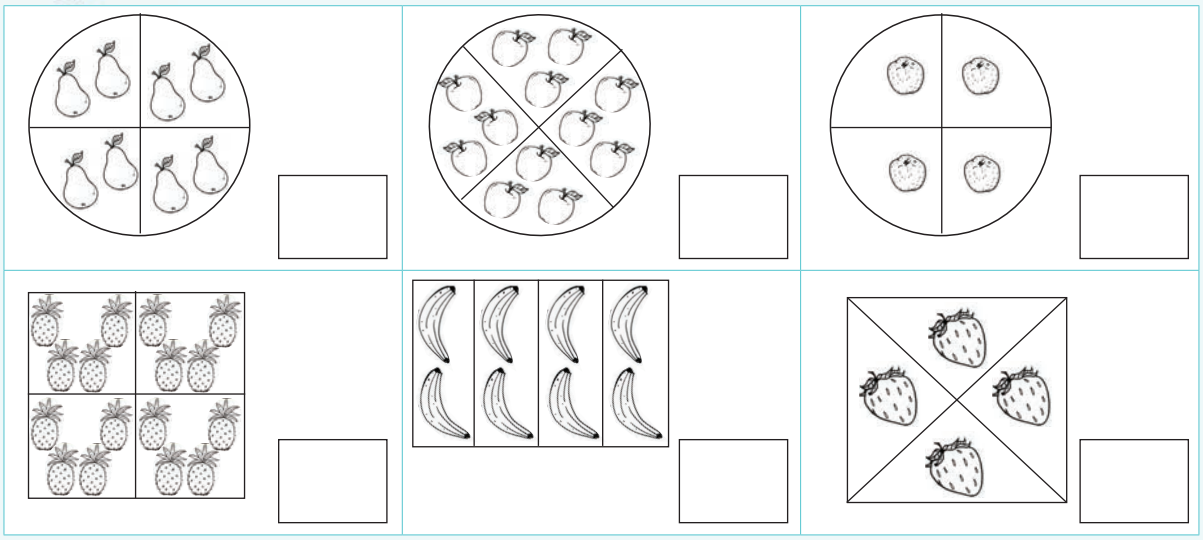

ENG NUM G2 BK2_BODY.indb 66 2014/07/03 10:33 PM

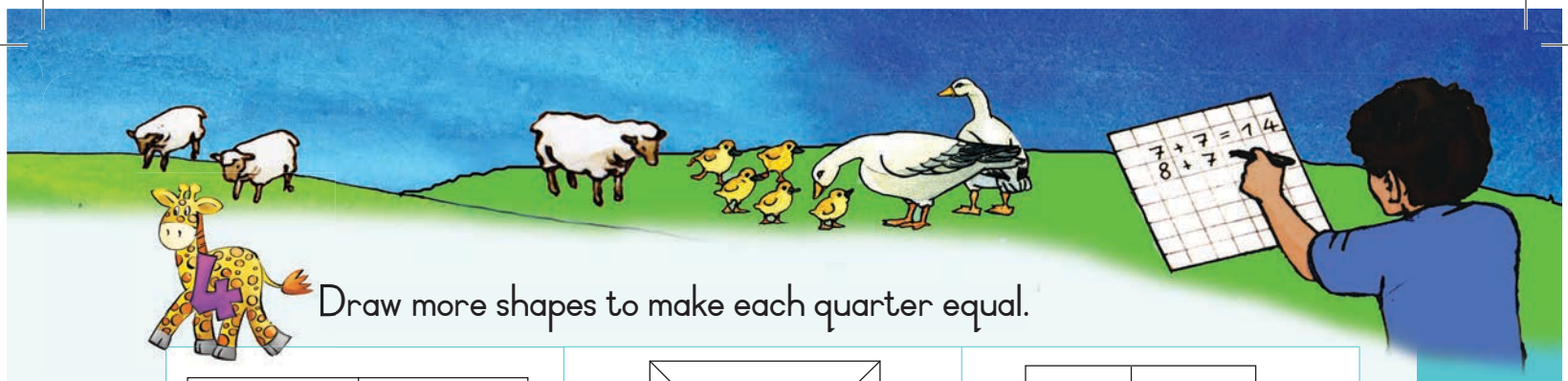

4 Draw more shapes to make each quarter equal.

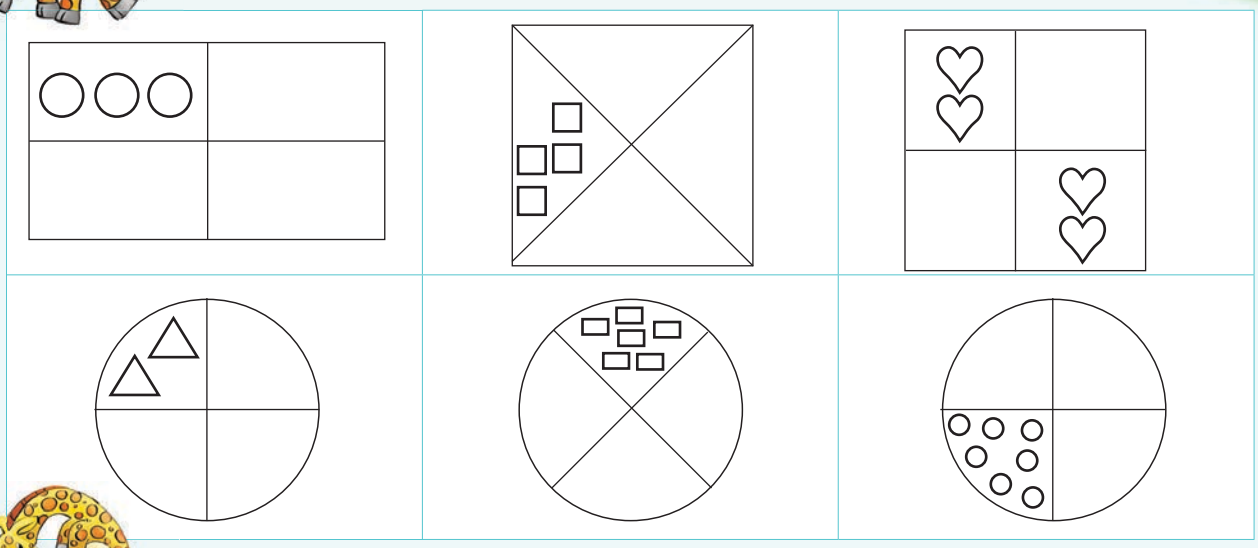

5 Show one quarter of the shapes.

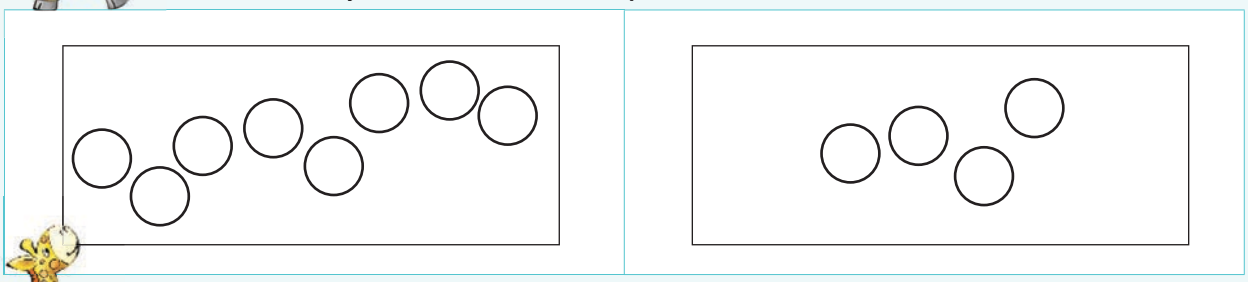

6 Which is bigger? Tick the correct answer.

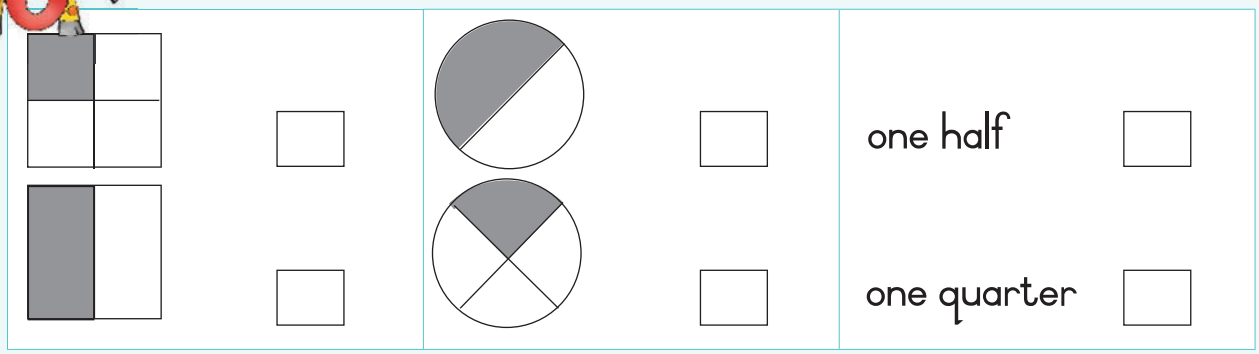

quarter quarters

Teacher:
Sign:
Date:

11 12 13 14 15 16 17 18 19 20

ENG NUM G2 BK2_BODY.indb 67 2014/07/03 10:33 PM

Date:

Geometric patterns

1 Match the pattern.

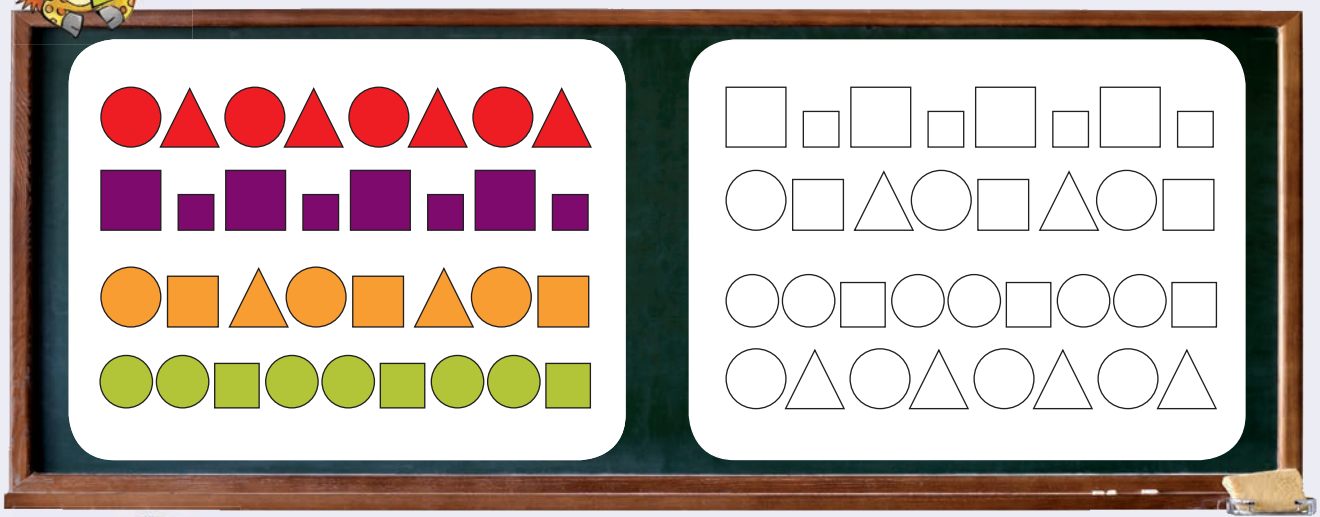

2 Copy the following pattern.

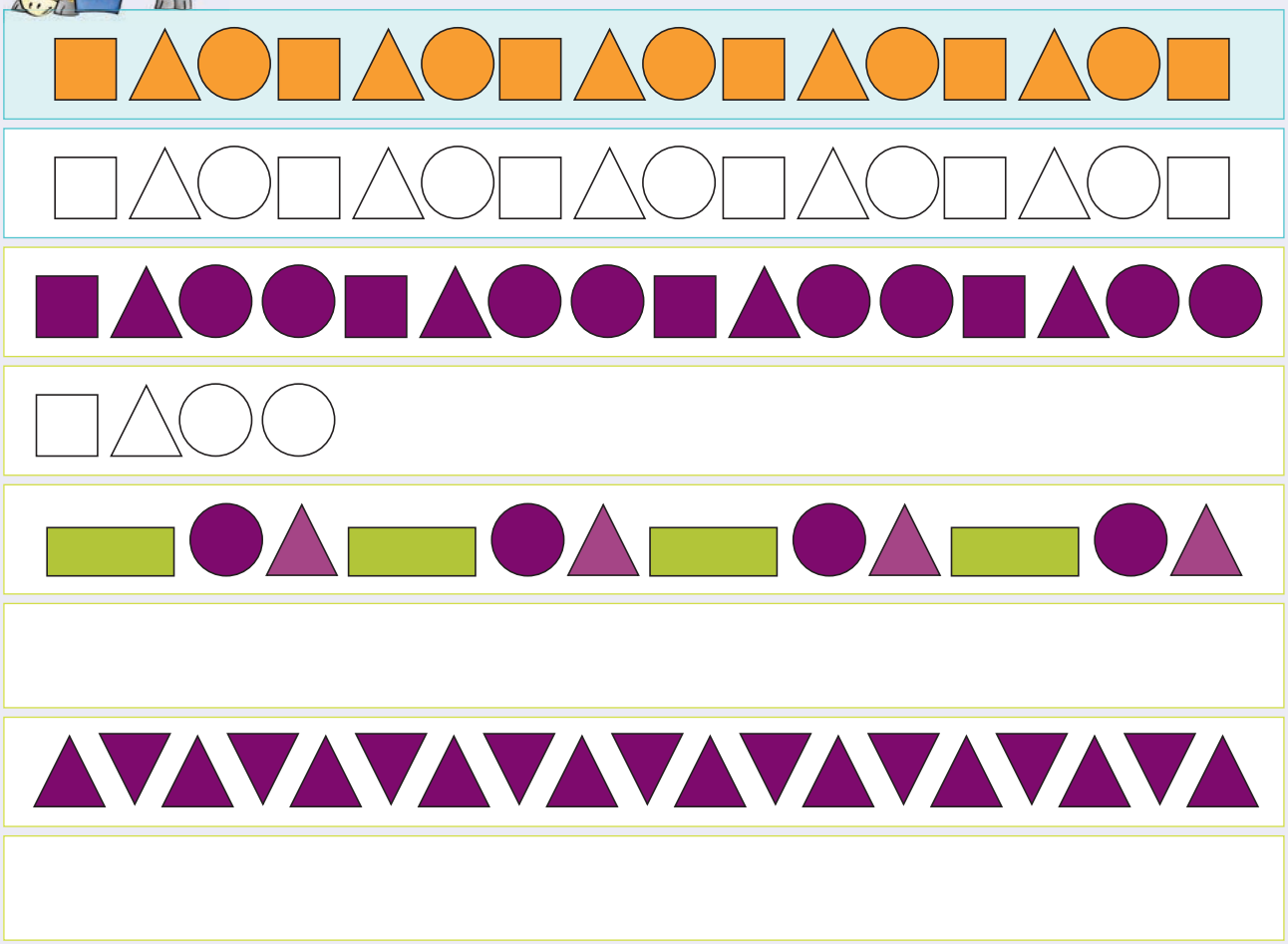

ENG NUM G2 BK2_BODY.indb 68 2014/07/03 10:33 PM

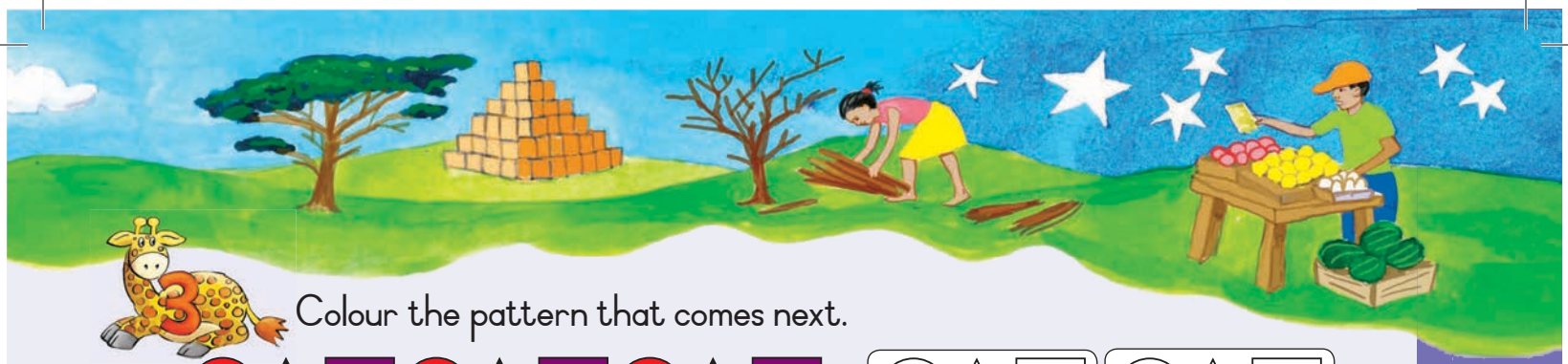

3 Colour the pattern that comes next.

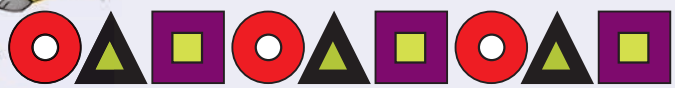

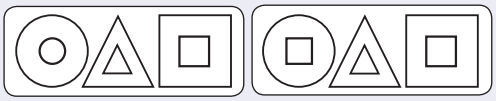

4 Draw the next pattern.

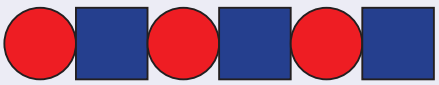

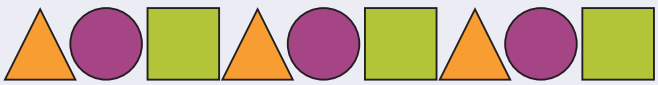

5 Extend the pattern.

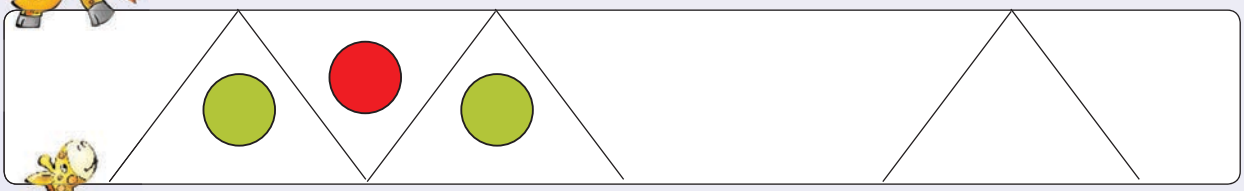

6 Draw the next pattern.

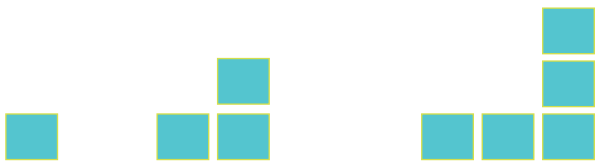

7 Draw your own pattern.

Teacher:

Sign:

Date:

11 12 13 14 15 16 17 18 19 20

ENG NUM G2 BK2_BODY.indb 69 2014/07/03 10:33 PM

Data sorting

Date:

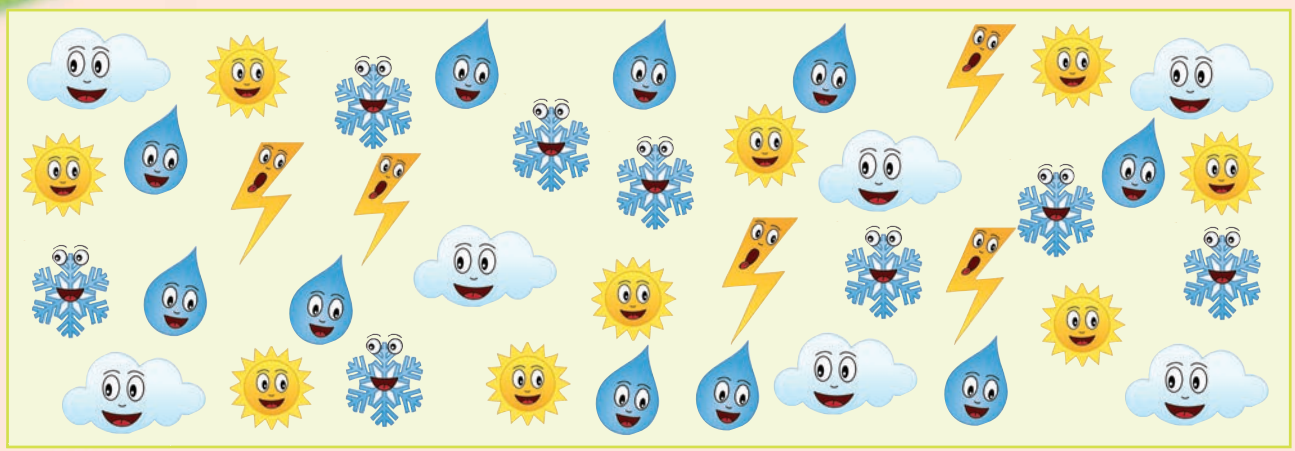

Sort the weather objects. Make your own drawing.
Write the total in the box.

ENG NUM G2 BK2_BODY.indb 70 2014/07/03 10:33 PM

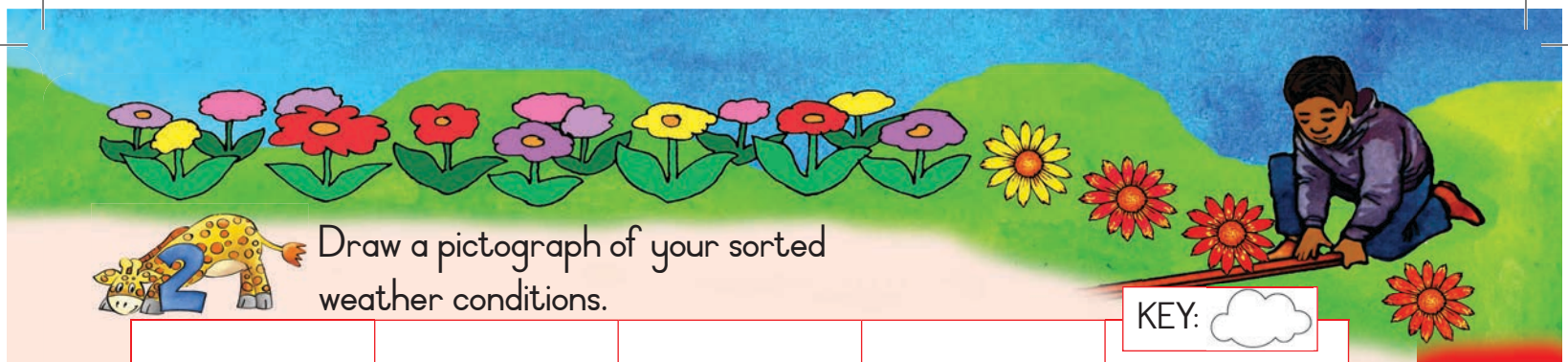

2 Draw a pictograph of your sorted weather conditions.

KEY:

Numbers 150 to 180

Date:

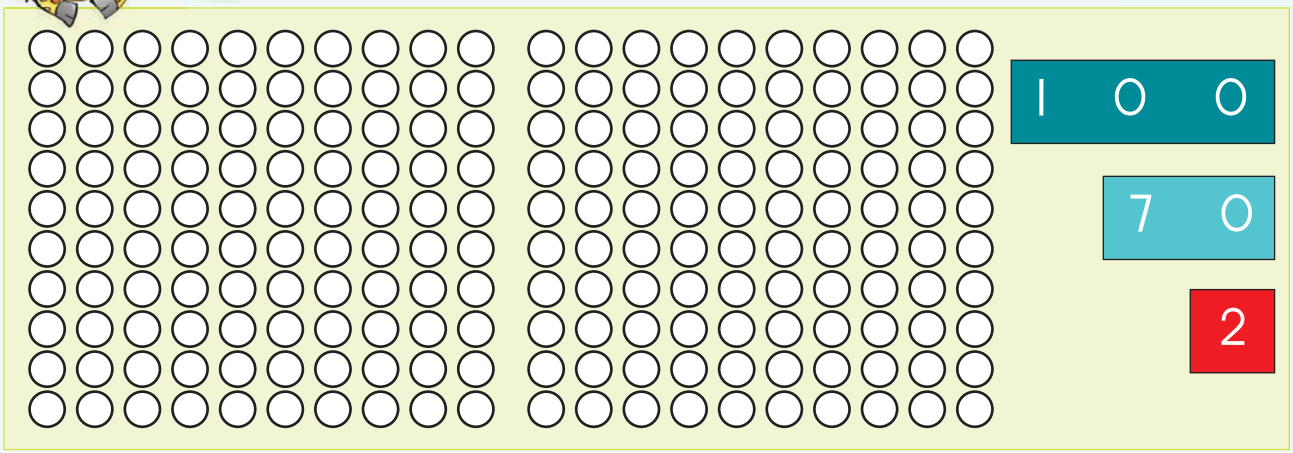

1 Colour in 172 circles.

2 Write a number sentence for:

100 50 8 100 + 50 + 8 = 158	100 50 9 =	100 70 2 =
100 50 =	100 60 7 =	100 5 =

3 Which numbers come between:

150 and 158 _____

172 and 177 _____

180 and 175 _____

160 and 155 _____

165 and 160 _____

ENG NUM G2 BK2_BODY.indb 72 2014/07/03 10:34 PM

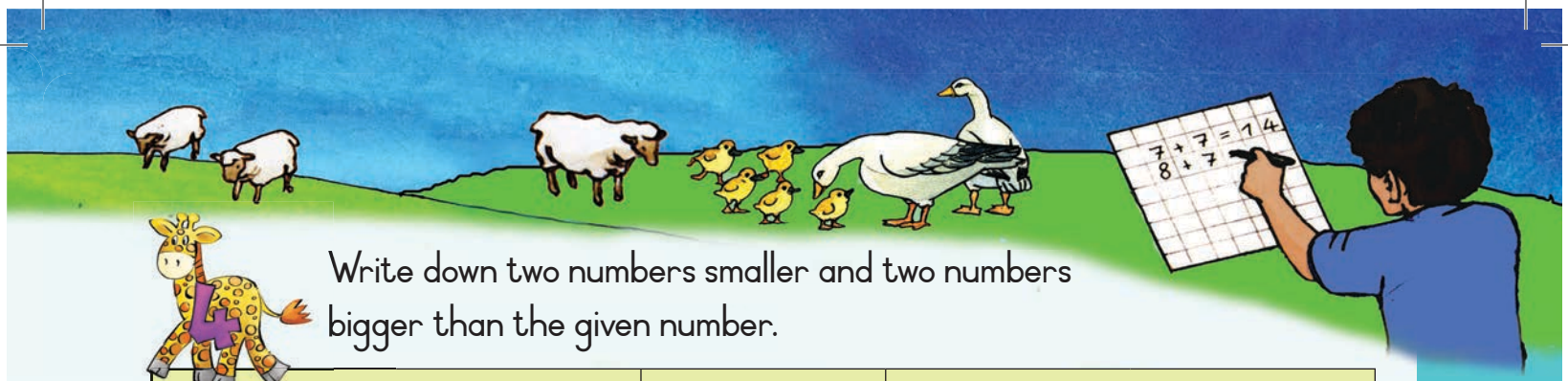

Write down two numbers smaller and two numbers bigger than the given number.

Smaller		Number	Bigger	
		157		
		165		
		178		
		161		
		174		

Complete these number lines.

150 151 ☐ 153 ☐ ☐ 156 ☐ ☐ ☐ 160

180 179 178 ☐ ☐ ☐ ☐ ☐ ☐ ☐ ☐

166 167 ☐ ☐ ☐ ☐ 172 ☐ ☐ 175 176

Cut three numbers between 150 and 180 from a magazine or newspaper. Paste them here from biggest to smallest.

Teacher:
Sign:
Date:

11 12 13 14 15 16 17 18 19 20

ENG NUM G2 BK2_BODY.indb 73 2014/07/03 10:34 PM

98

Date:

Numbers 170 to 200

Term 4

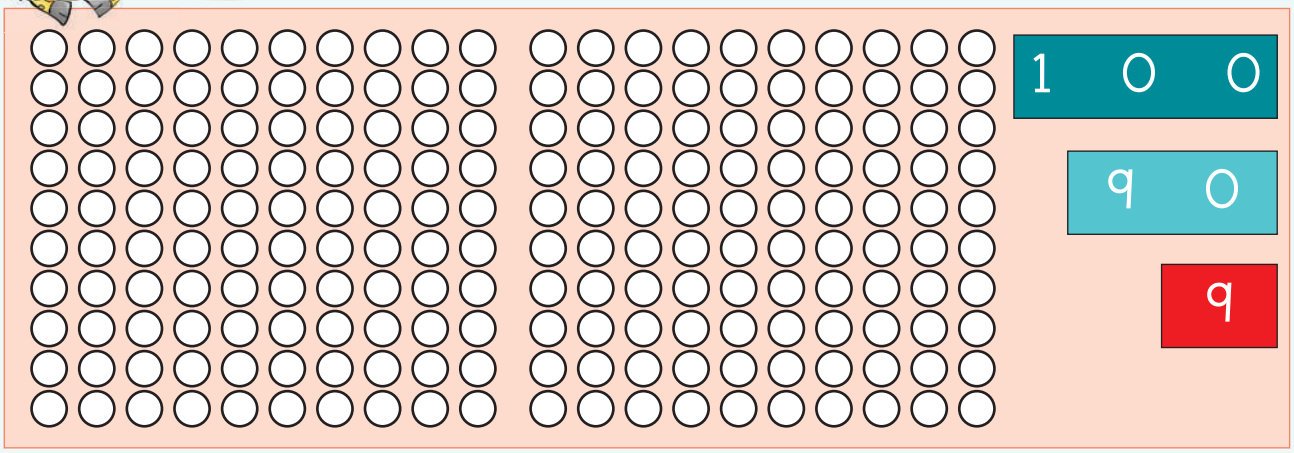

1 Colour in 199 circles.

2 Write a number sentence for:

1 0 0 + 7 0 + 7 100 + 70 + 7 = 177	1 0 0 + 9 0 + 3 =	1 0 0 + 8 0 + 1 =
1 0 0 + 9 0 + 5 =	1 0 0 + 9 0 + 9 =	1 0 0 + 7 0 + 9 =

3 Which numbers come between:

170 and 175 _____

198 and 195 _____

180 and 175 _____

168 and 173 _____

200 and 196 _____

ENG NUM G2 BK2_BODY.indb 74 2014/07/03 10:34 PM

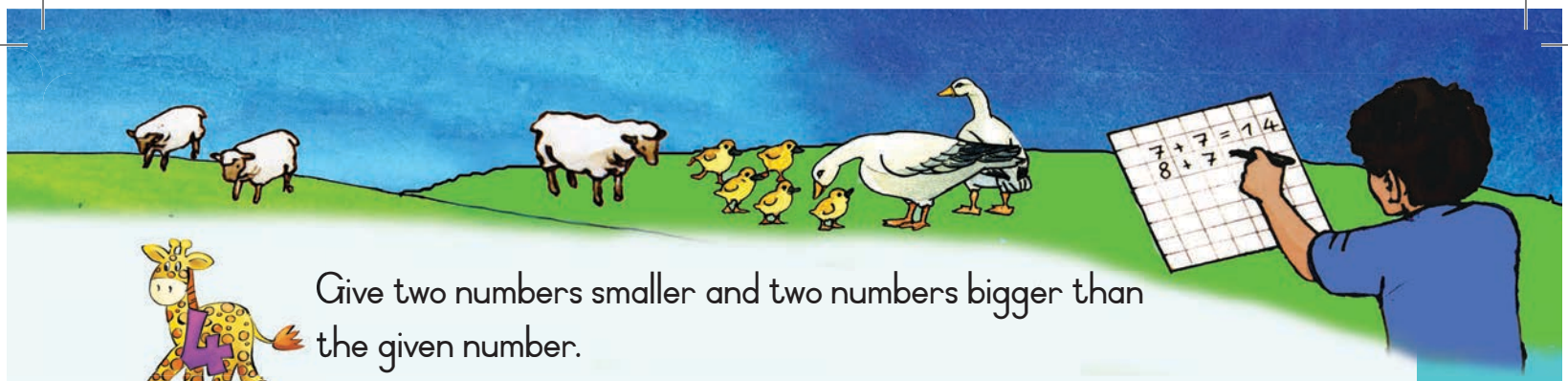

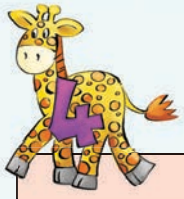

Give two numbers smaller and two numbers bigger than the given number.

Smaller		Number	Bigger	
		170		
		198		
		185		
		174		
		181		

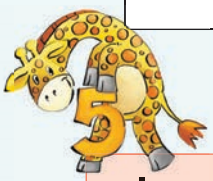

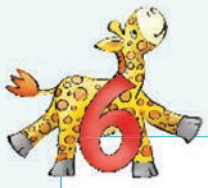

Complete the number lines.

170 171 172 ☐ ☐ ☐ ☐ ☐ ☐ ☐ 180

175 176 177 ☐ ☐ ☐ ☐ ☐ ☐ ☐ ☐

190 ☐ 192 193 194 ☐ ☐ ☐ ☐ 199 200

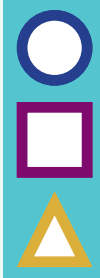

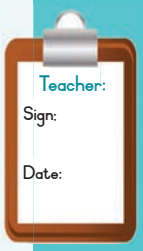

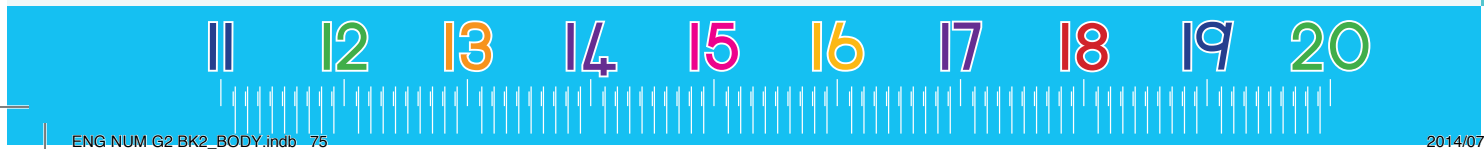

Cut three numbers between 170 and 200 from a magazine or newspaper. Paste them here from biggest to smallest.

ENG NUM G2 BK2_BODY.indb 75 2014/07/03 10:34 PM

Date:

2-D shapes

Trace all the shapes. Colour all the circles red, triangles green, squares yellow and rectangles blue.

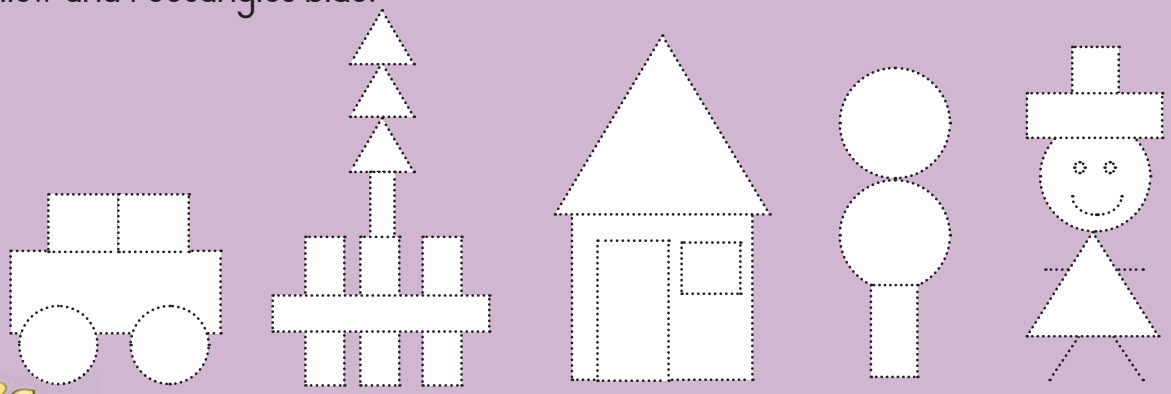

1 Fit the word with the shape.

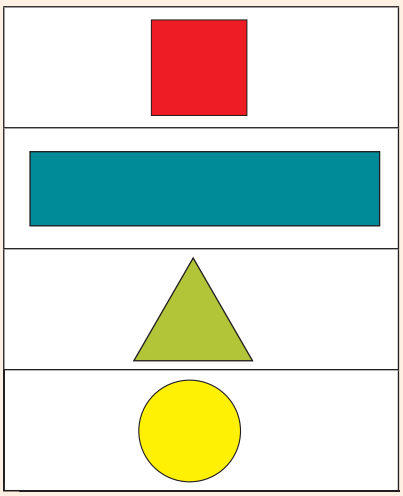

triangle
circle
square
rectangle

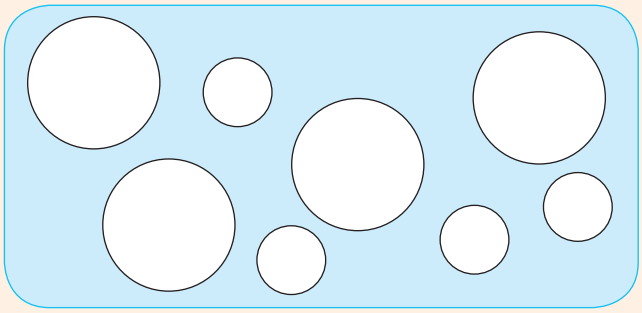

2 Colour:

- Big circles red
- Small circles yellow

Colour:

- Big rectangles red
- Small rectangles yellow

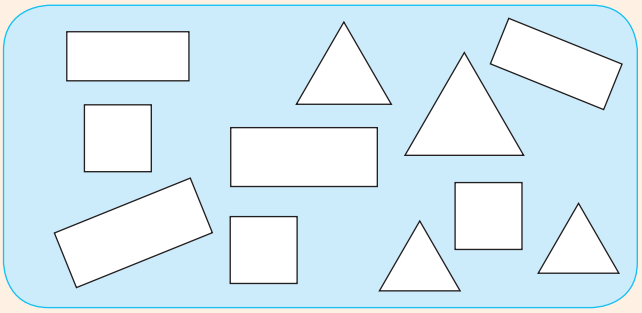

ENG NUM G2 BK2_BODY.indb 76 2014/07/03 10:34 PM

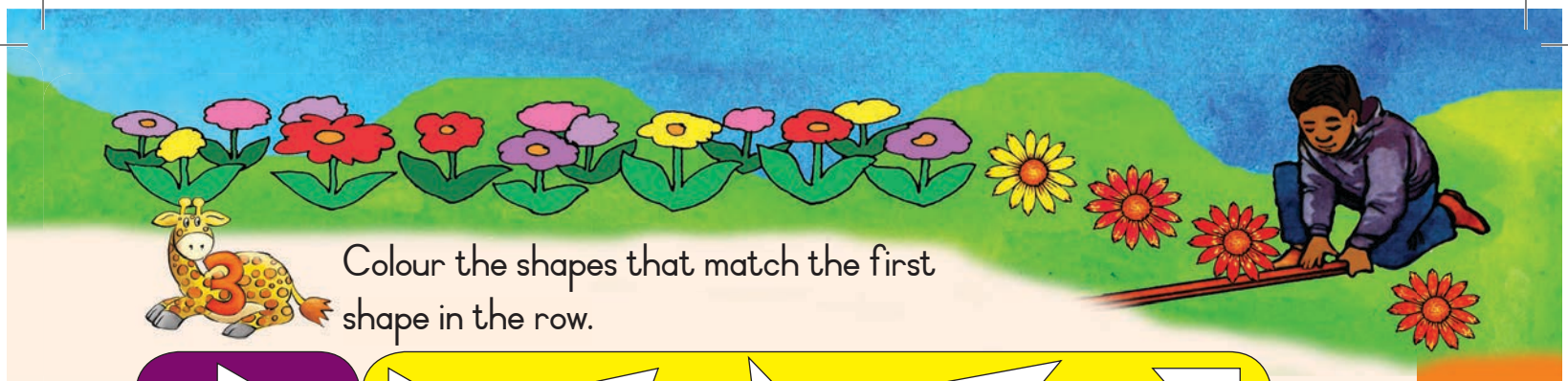

3 Colour the shapes that match the first shape in the row.

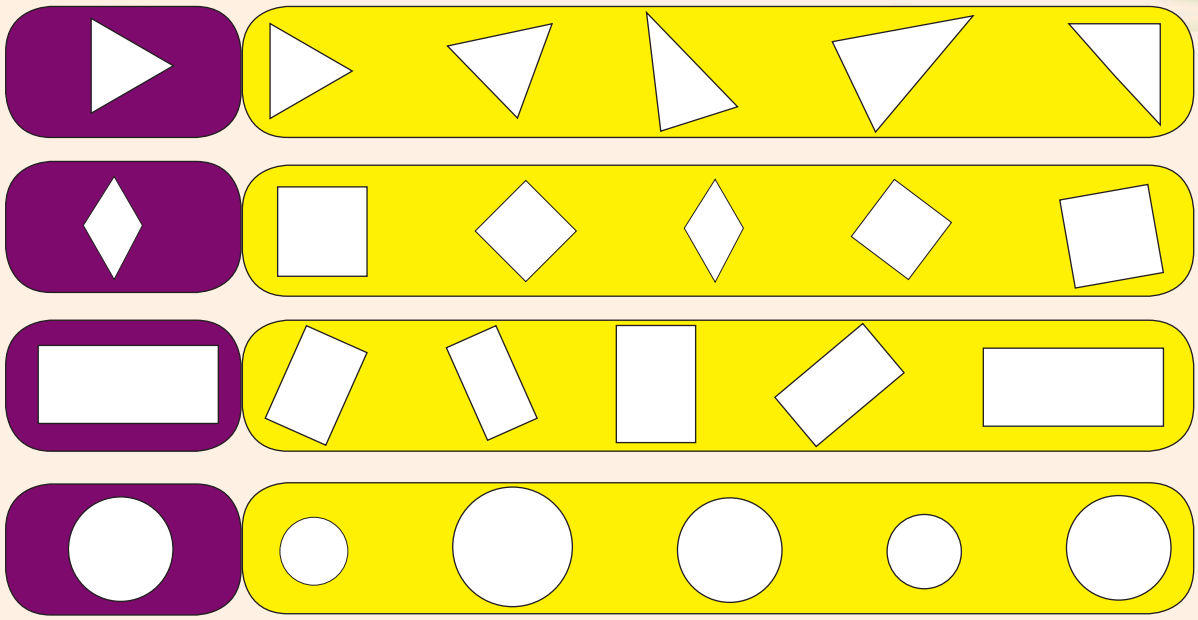

4 Draw your own picture using only squares, rectangles, triangles and circles.

Cut out from old paper and make your own picture using squares, rectangles, circles and triangles.

Teacher:
Sign:
Date:

11 12 13 14 15 16 17 18 19 20

ENG NUM G2 BK2_BODY.indb 77 2014/07/03 10:34 PM

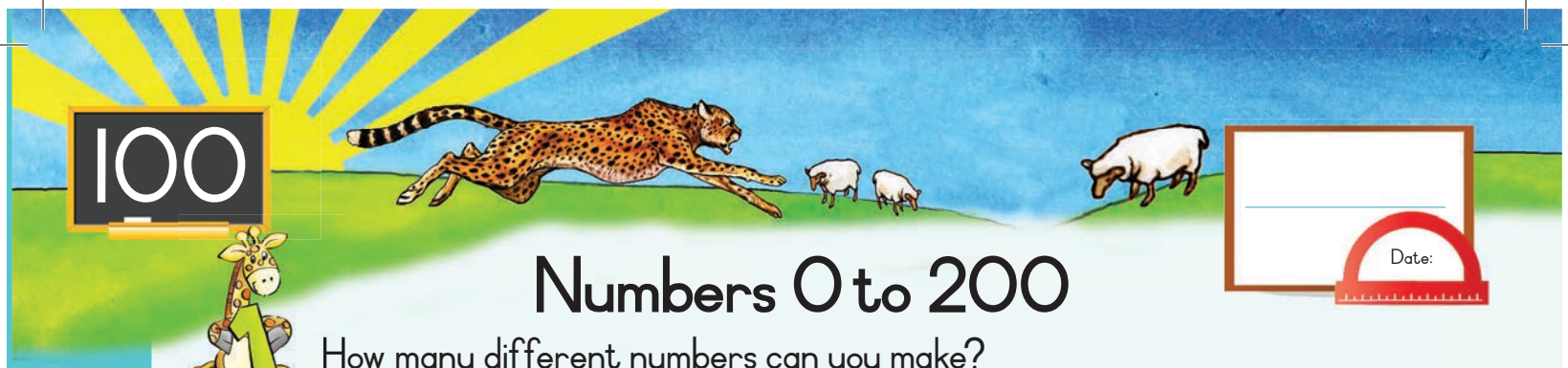

Date:

Numbers 0 to 200

How many different numbers can you make?

100 40 2 50 100 100 9 20 1 70 8

Complete the following.

100 40 9 100 + 40 + 9 = ☐	100 70 3 100 + 70 + 3 = ☐	100 20 8 100 + 20 + 8 = ☐
100 10 7 100 + 10 + 7 = ☐	100 90 2 100 + 90 + 2 = ☐	

Fill in the empty boxes using hundreds, tens and units to complete the sums.

181 = ☐ + ☐ + ☐

144 = ☐ + ☐ + ☐

135 = ☐ + ☐ + ☐

156 = ☐ + ☐ + ☐

169 = ☐ + ☐ + ☐

ENG NUM G2 BK2_BODY.indb 78 2014/07/03 10:34 PM

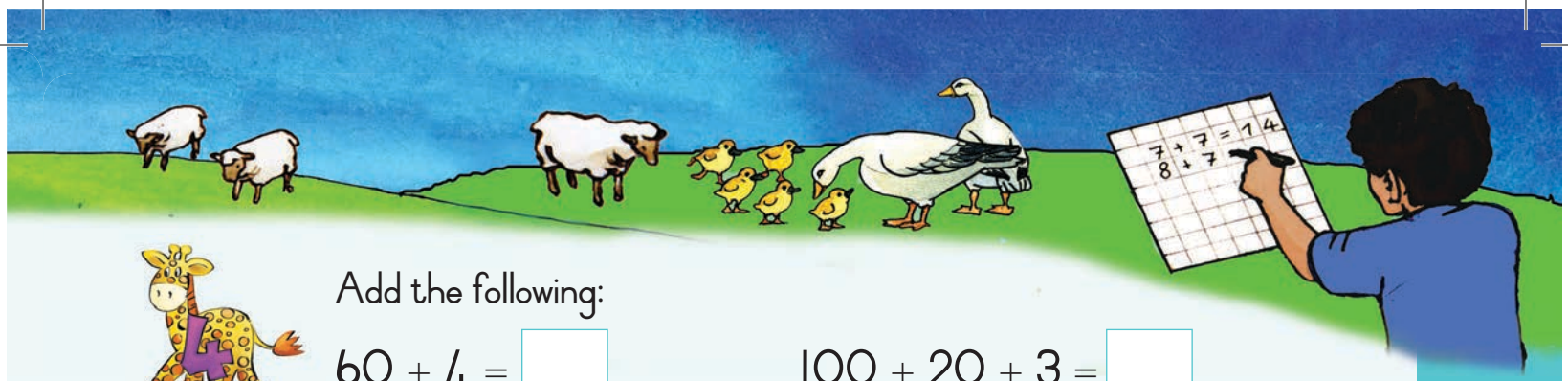

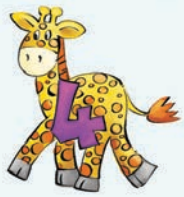

Add the following:

60 + 4 = ☐

90 + 8 = ☐

40 + 7 = ☐

30 + 6 = ☐

50 + 2 = ☐

100 + 20 + 3 = ☐

100 + 40 + 9 = ☐

100 + 70 + 8 = ☐

100 + 60 + 1 = ☐

100 + 50 + 5 = ☐

Fill in the missing number:

70 + ☐ = 71

30 + ☐ = 38

60 + ☐ = 69

20 + ☐ = 24

80 + ☐ = 85

100 + ☐ + 3 = 153

100 + ☐ + 9 = 169

☐ + 70 + 8 = 178

100 + ☐ + 1 = 191

100 + 50 + ☐ = 157

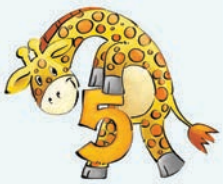

Make your own sums using hundreds, tens and units.

☐ + ☐ + ☐ = ☐

☐ + ☐ + ☐ = ☐

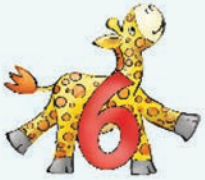

What number is the biggest (B)? What number is the smallest (S)?

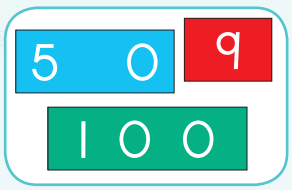

☐

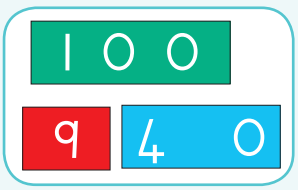

☐

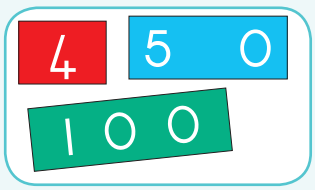

☐

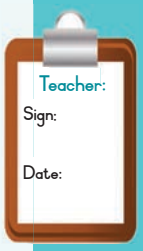

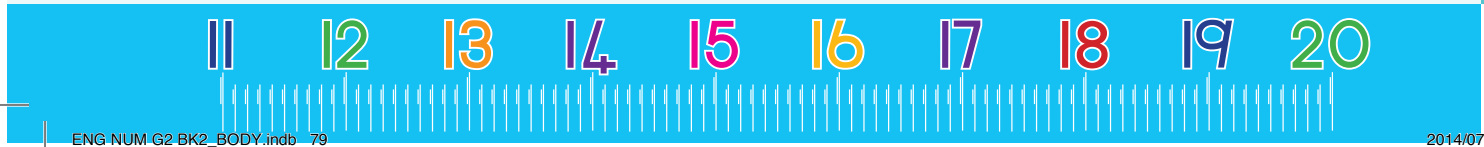

ENG NUM G2 BK2_BODY.indb 79 2014/07/03 10:34 PM

Date:

Addition and subtraction

1 Look at the number board and beads. Talk about it.

1	2	3	4	5	6	7	8	9	10
11	12	13	14	15	16	17	18	19	20
21	22	23	24	25	26	27	28	29	30
31	32	33	34	35	36	37	38	39	40
41	42	43	44	45	46	47	48	49	50
51	52	53	54	55	56	57	58	59	60
61	62	63	64	65	66	67	68	69	70
71	72	73	74	75	76	77	78	79	80
81	82	83	84	85	86	87	88	89	90
91	92	93	94	95	96	97	98	99	100

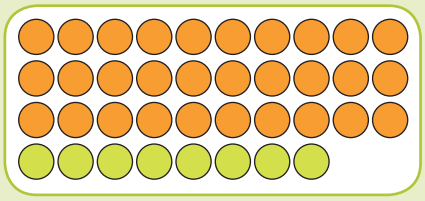

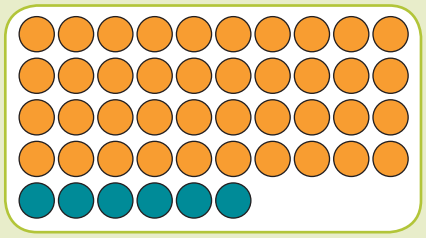

2 Add or subtract the beads.

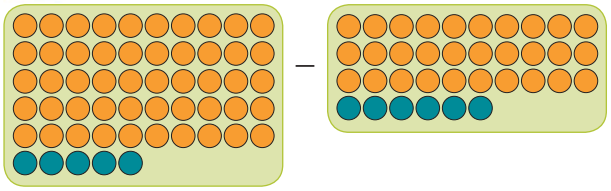

50 5 – 30 6
= 40 + 15 – 30 – 6
= 10 + 9
= 19

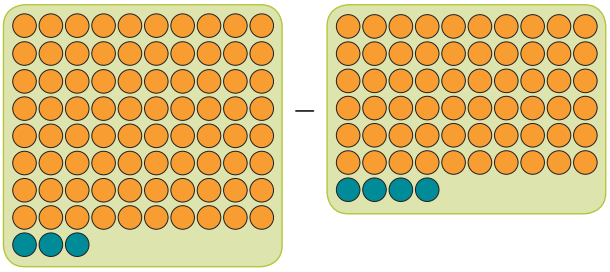

= + – =
= + – –
= +
=

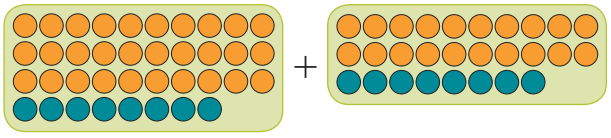

+ +
= + +
= + + +
= +
=

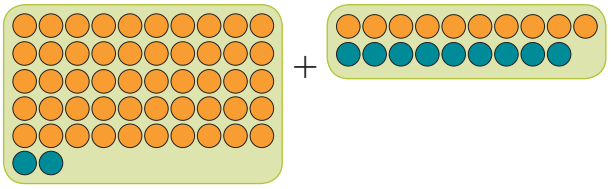

+ +
= + +
= +
=

ENG NUM G2 BK2_BODY.indb 80 2014/07/03 10:34 PM

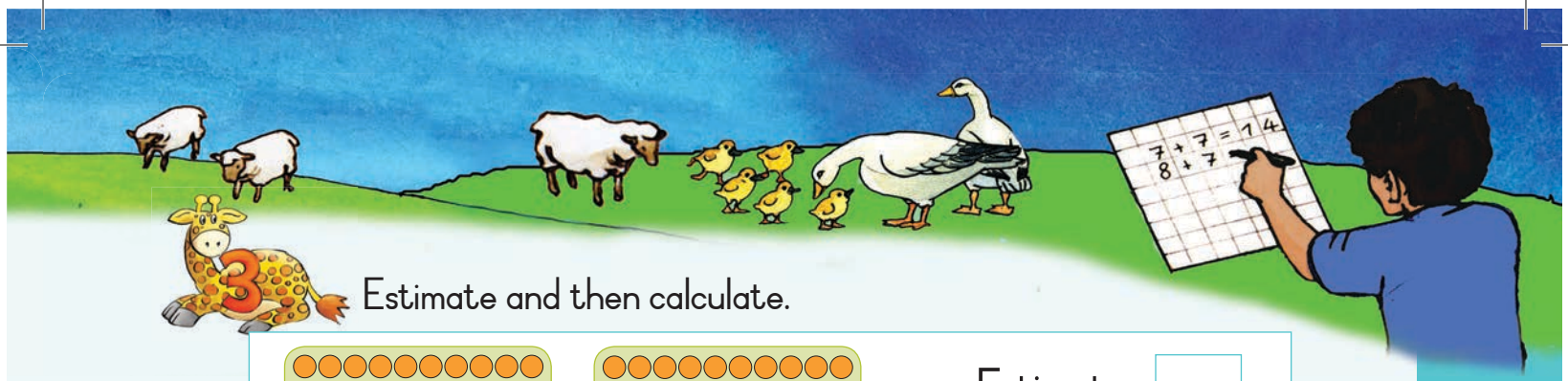

3 Estimate and then calculate.

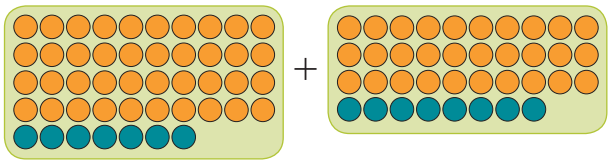

Estimate ☐

Calculate ☐

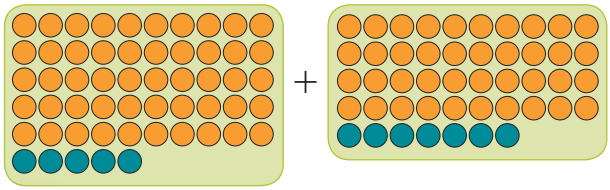

Estimate ☐

Calculate ☐

4 Calculate using your own method.

53 + 39	92 – 48

5

Add 39 and 29.

Subtract 45 from 74.

What is 43 less 19?

What is 82 take away 69?

Teacher:

Sign:

Date:

11 12 13 14 15 16 17 18 19 20

ENG NUM G2 BK2_BODY.indb 81 2014/07/03 10:34 PM

Date:

Addition and subtraction again

Term 4

1 Look at the abacuses on the left and right. What do you see?

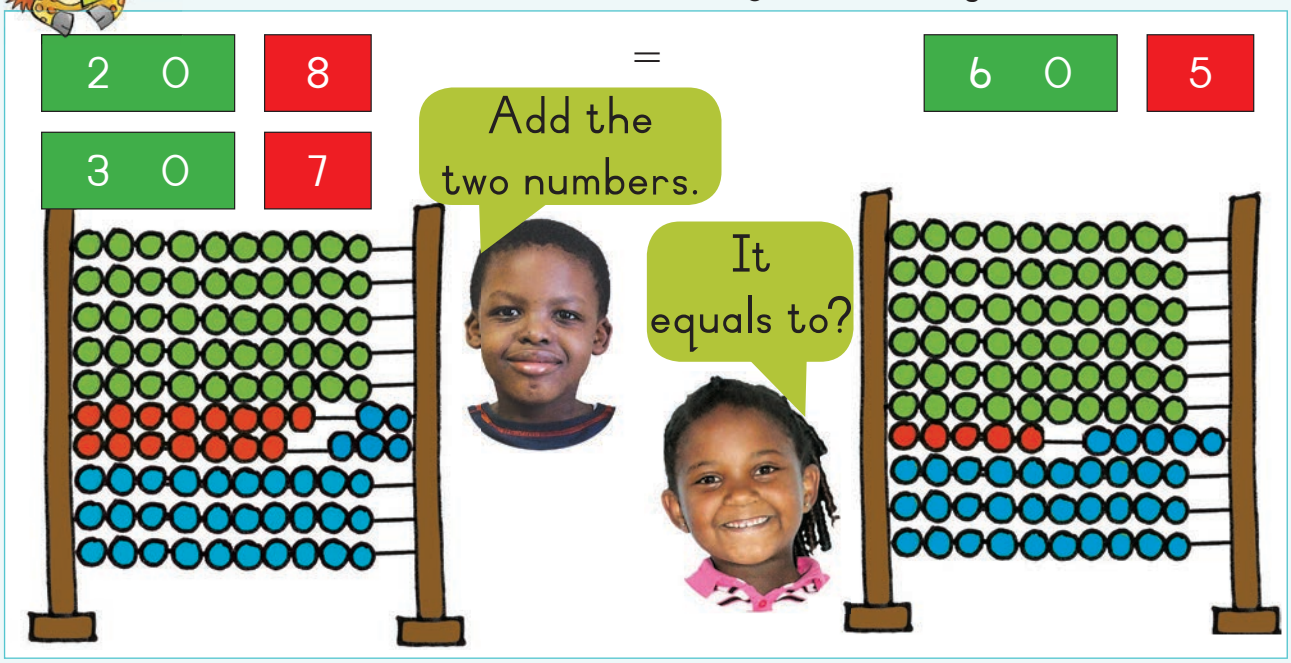

2 Write an addition and subtraction sum. Calculate it.

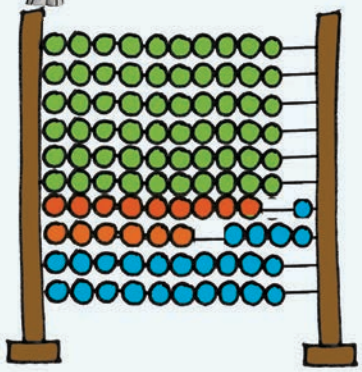

Addition sum	Subtraction sum

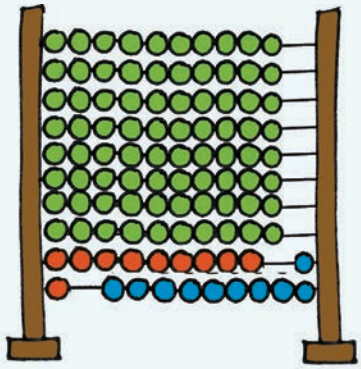

Addition sum	Subtraction sum

ENG NUM G2 BK2_BODY.indb 82 2014/07/03 10:34 PM

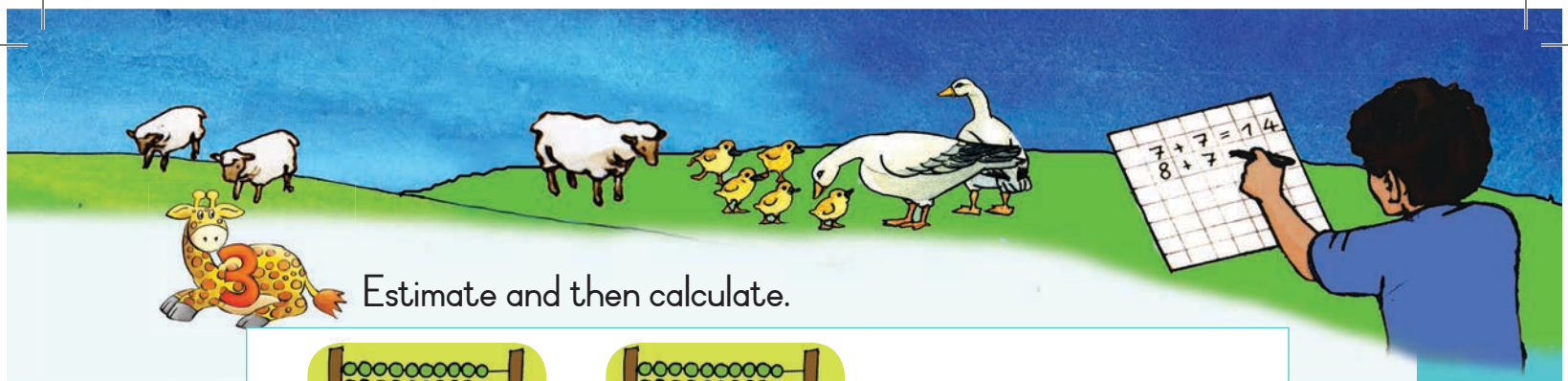

3 Estimate and then calculate.

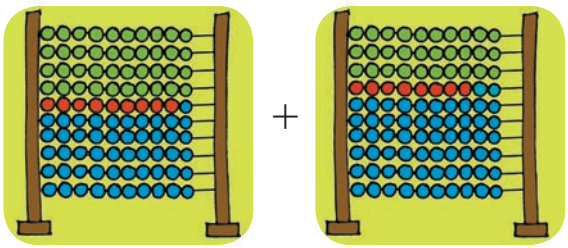

Estimate ☐

Calculate ☐

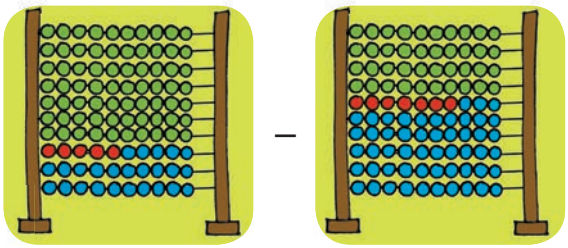

Estimate ☐

Calculate ☐

4 Calculate using your own method.

58 + 35	34 – 26

5

What is 74 and 19?

The sum of 46 and 27.

Take away 34 from 72.

The difference between 81 and 36.

Teacher:

Sign:

Date:

11 12 13 14 15 16 17 18 19 20

ENG NUM G2 BK2_BODY.indb 83 2014/07/03 10:34 PM

Date:

Shape patterns

Term 4

1 Describe the pattern.

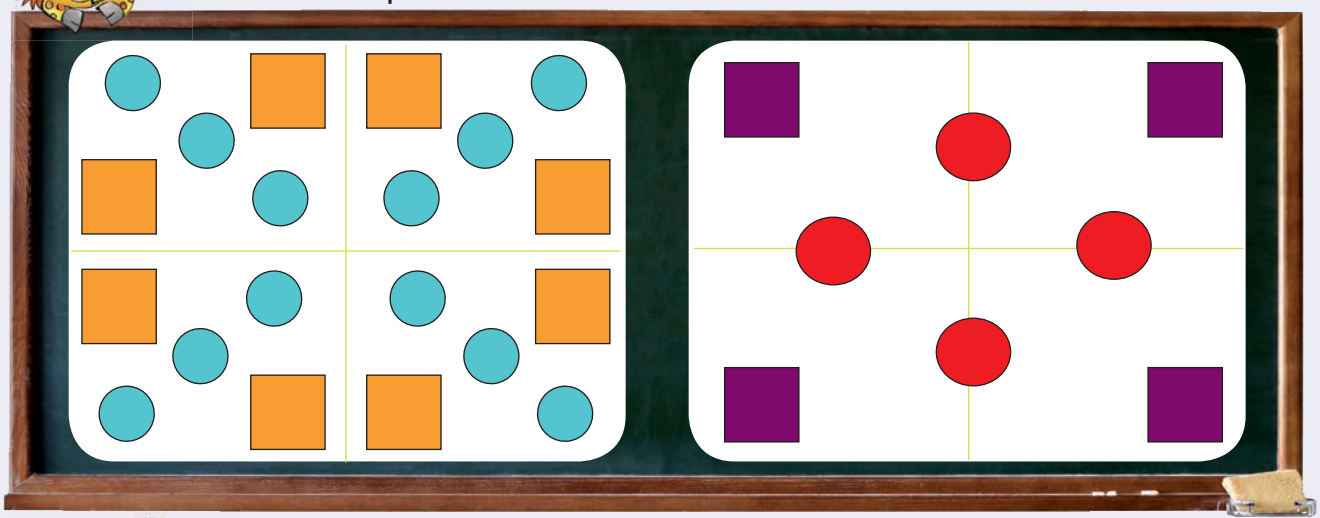

2 Trace the pattern and then colour it.

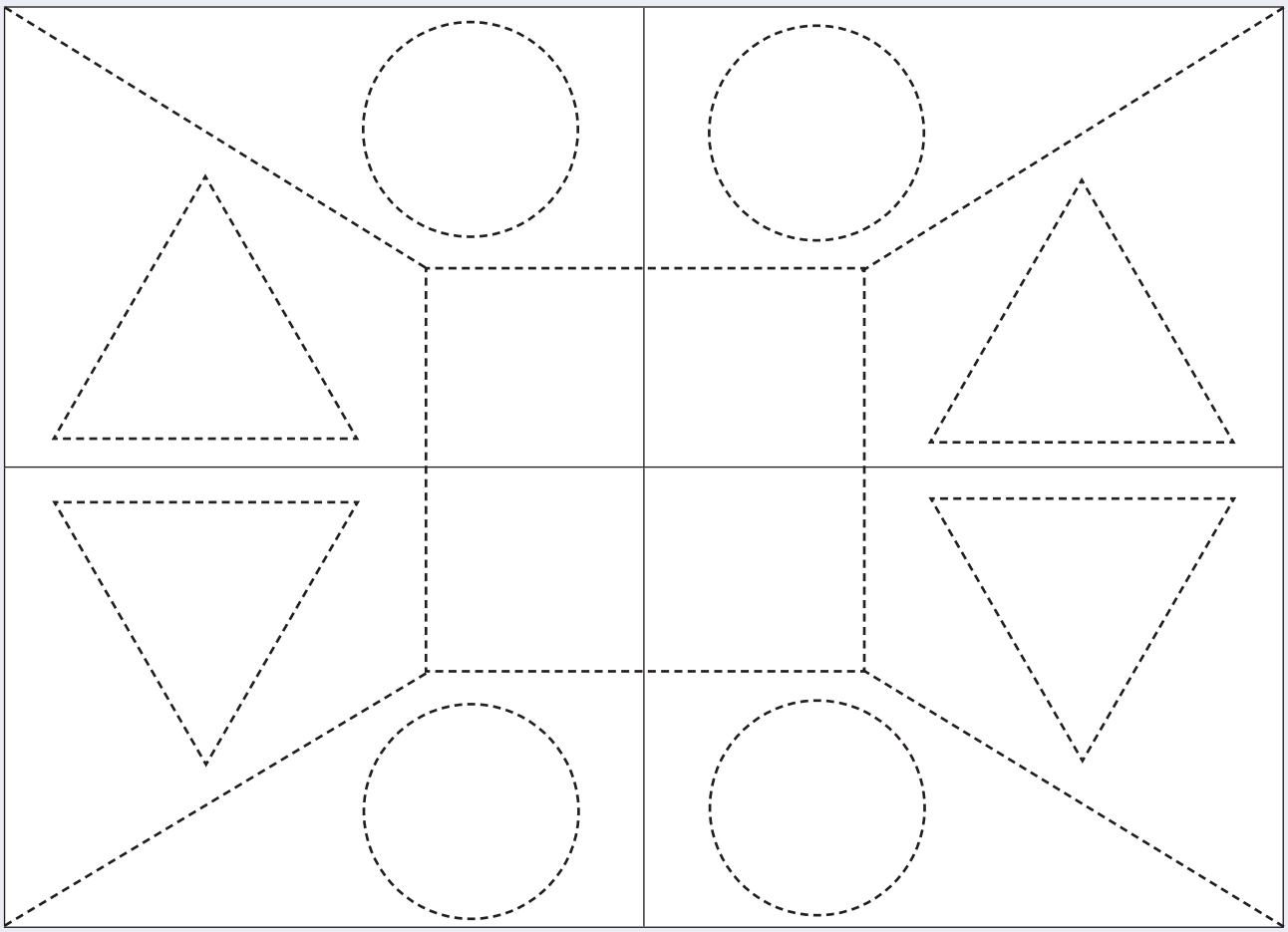

ENG NUM G2 BK2_BODY.indb 84 2014/07/03 10:34 PM

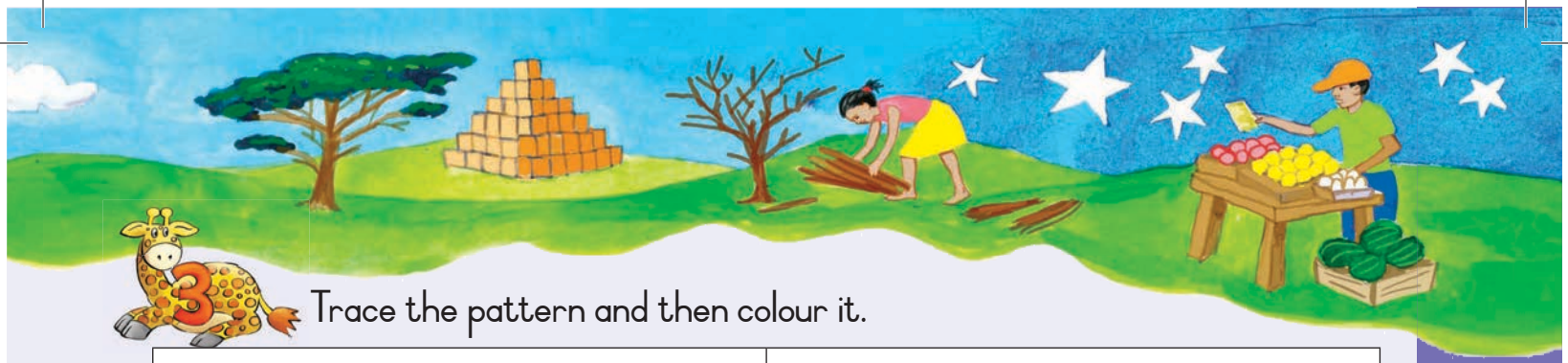

3 Trace the pattern and then colour it.

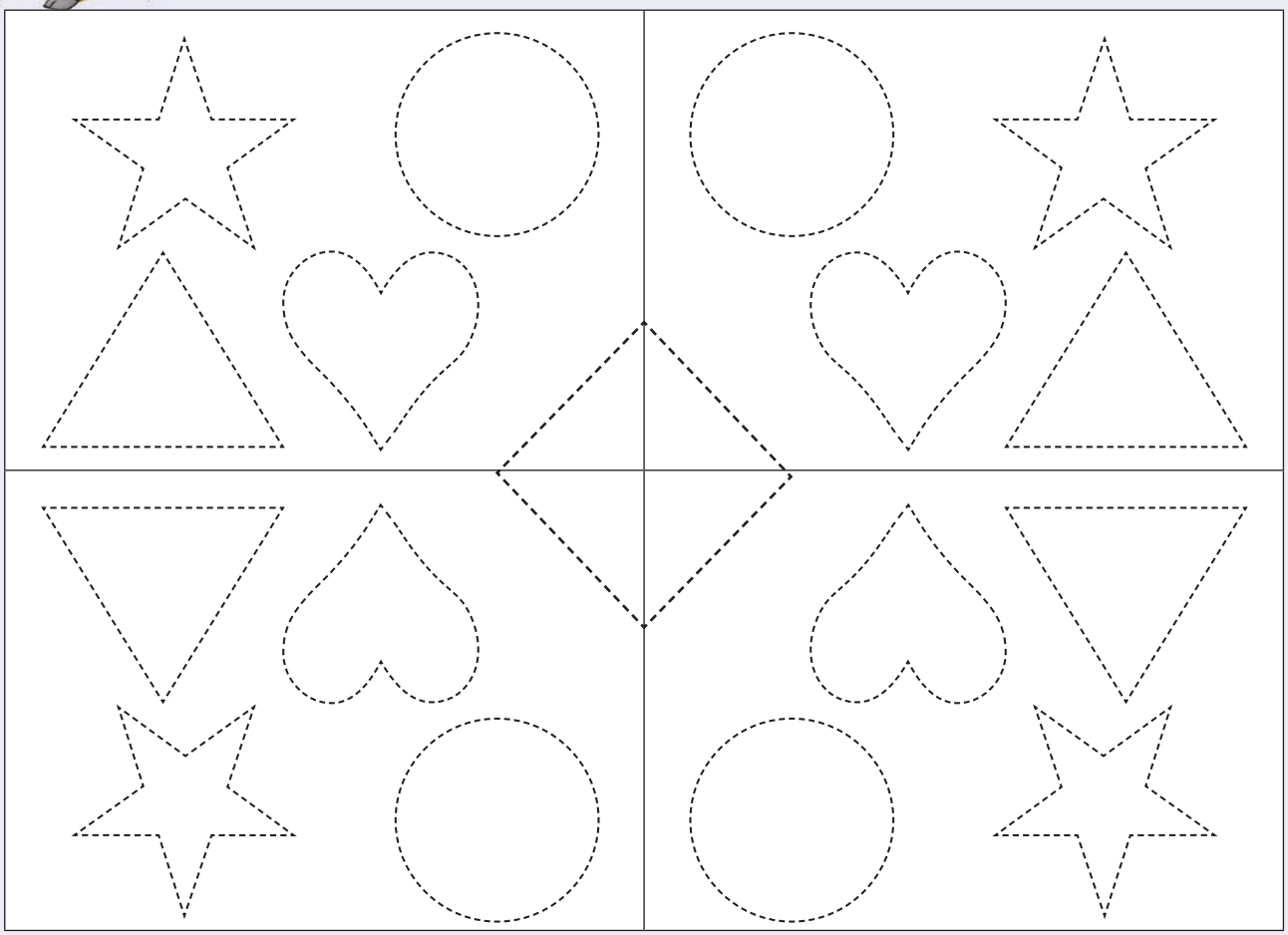

4 Create your own pattern using shapes.

Teacher:

Sign:

Date:

11 12 13 14 15 16 17 18 19 20

ENG NUM G2 BK2_BODY.indb 85 2014/07/03 10:34 PM

104 More addition and subtraction

Date:

1 Look at the number lines. Talk about them.

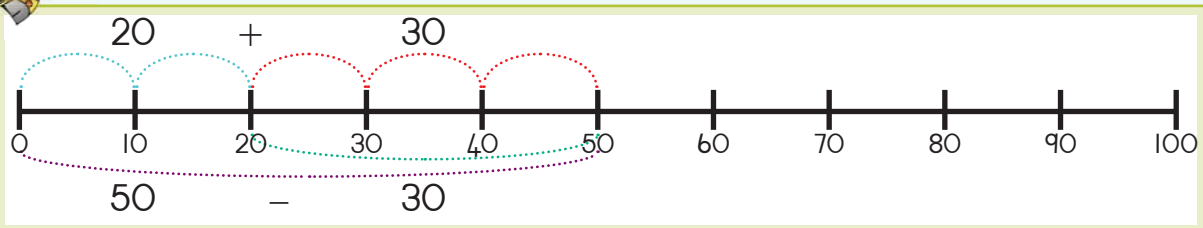

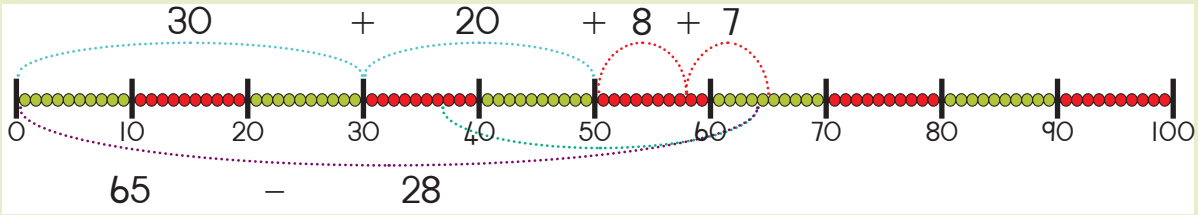

2 Write an addition and subtraction sum using the number line.

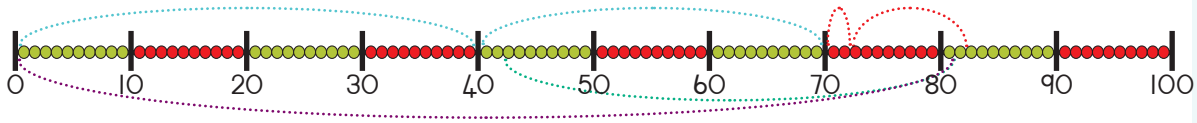

Addition sum: _____ Subtraction sum: _____

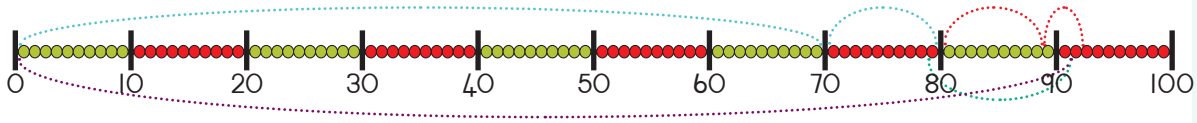

Addition sum: _____ Subtraction sum: _____

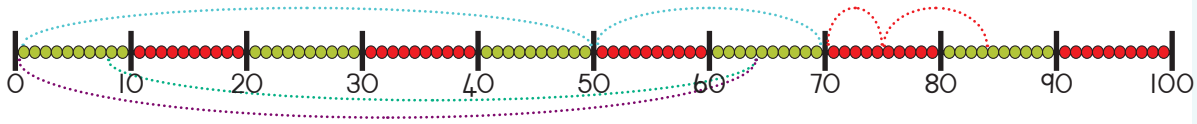

Addition sum: _____ Subtraction sum: _____

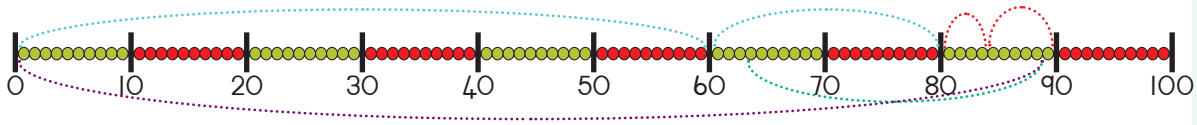

Addition sum: _____ Subtraction sum: _____

ENG NUM G2 BK2_BODY.indb 86 2014/07/03 10:34 PM

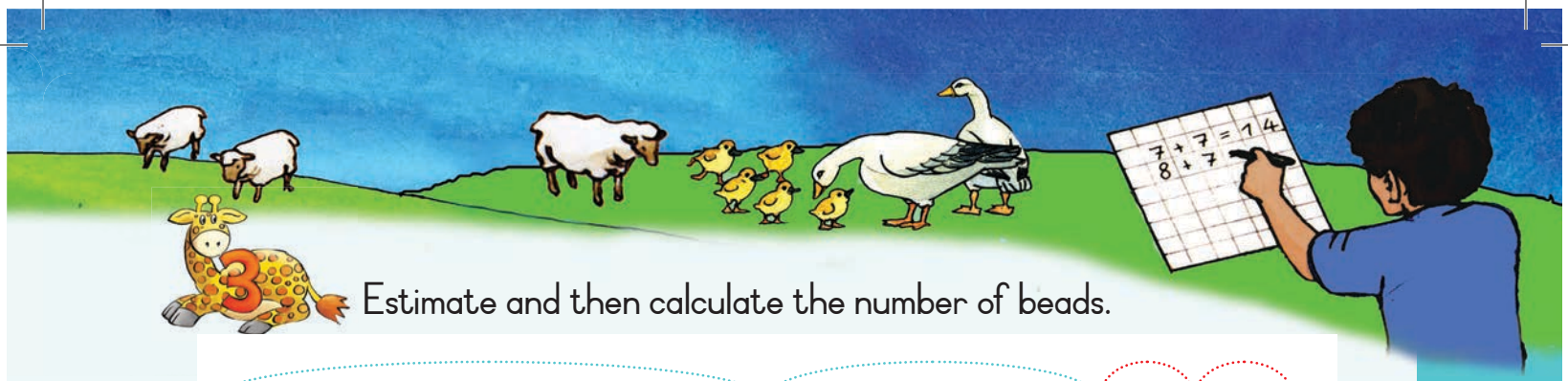

3 Estimate and then calculate the number of beads.

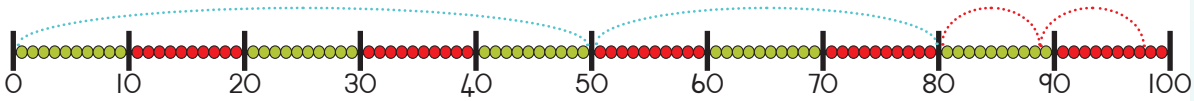

Estimate: _____ Calculate: _____

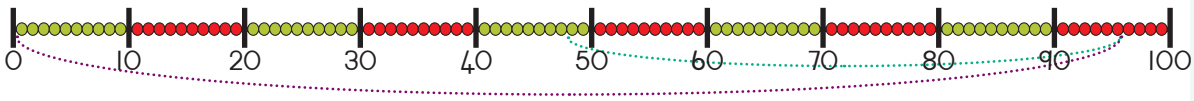

Estimate: _____ Calculate: _____

4 Calculate using your own method.

74 + 18	72 – 43

5

What is 82 and 9?

The sum of 79 and 13.

Take away 44 from 52.

The difference between 98 and 59.

Teacher:
Sign:
Date:

11 12 13 14 15 16 17 18 19 20

ENG NUM G2 BK2_BODY.indb 87 2014/07/03 10:34 PM

105

Even more addition and subtraction

Date:

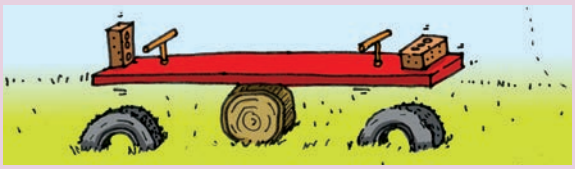

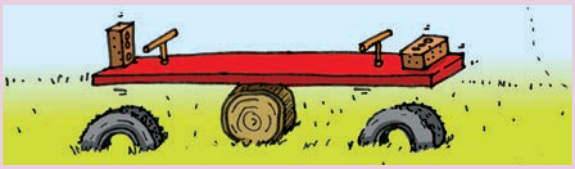

1 Make the sides equal.

10 + 4 + 5 9 + ☐ + ☐

90 – 50 ☐ – 20

2 Complete the following.

1 more		1 less		10 more		10 less	
6	7	4	3	40	50	40	30
5		8		10		150	
3		10		60		20	
9		9		70		110	
2		2		20		200	
7		7		80		60	
4		6		30		180	
8		3		100		70	

3 Complete the following diagrams.

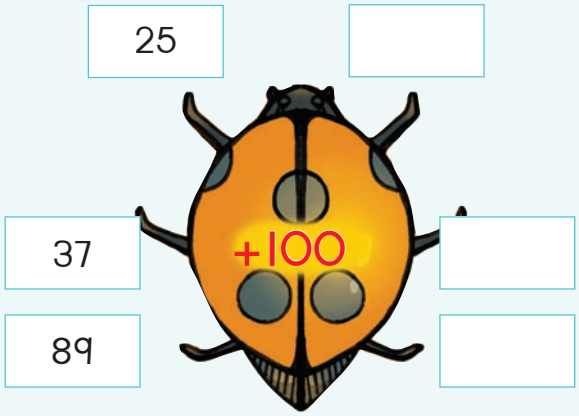

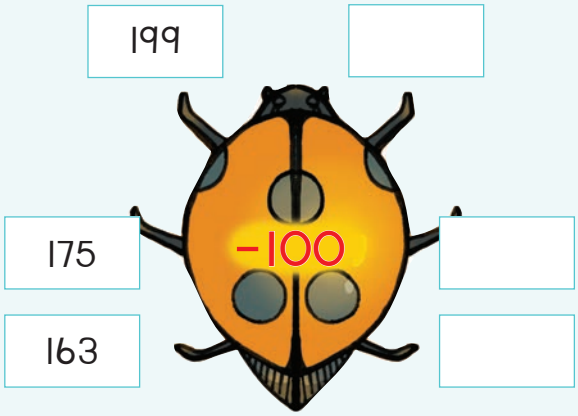

ENG NUM G2 BK2_BODY.indb 88 2014/07/03 10:34 PM

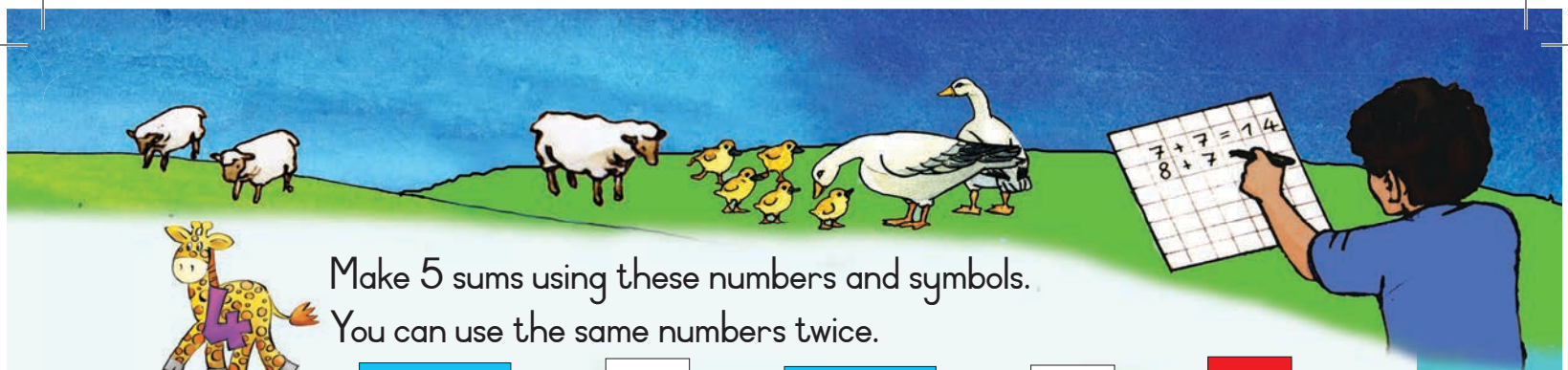

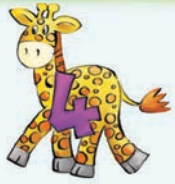

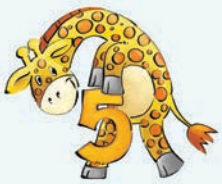

Make 5 sums using these numbers and symbols.
You can use the same numbers twice.

90	–	20	+	5
100	4	3	30	

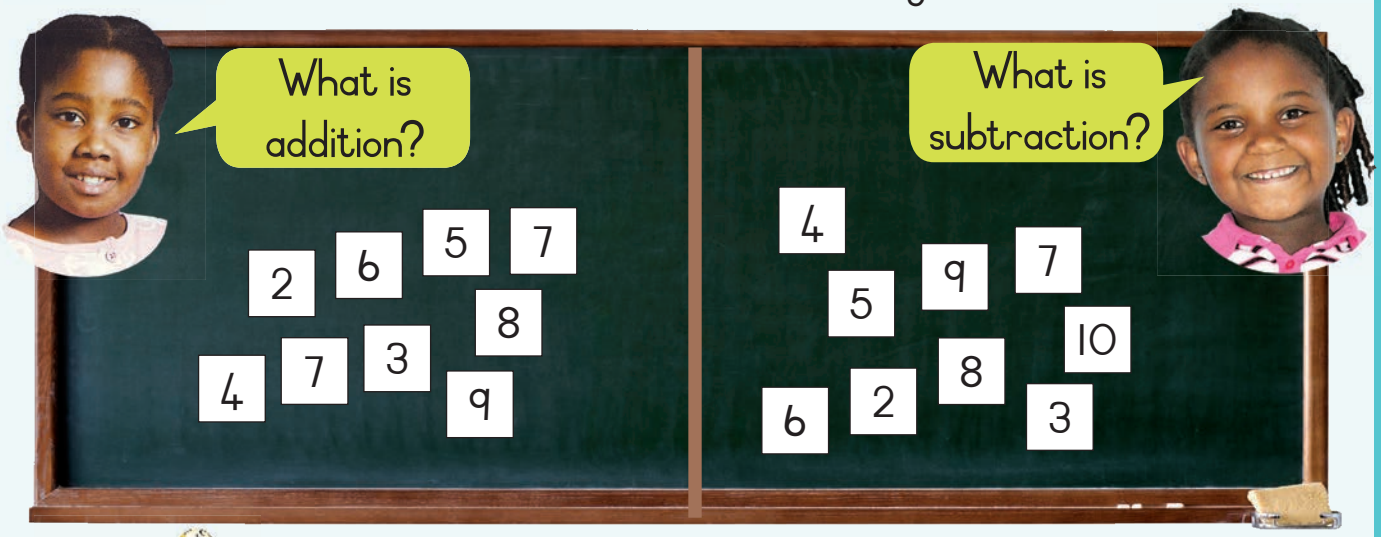

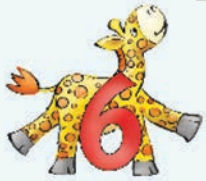

Look at the numbers and make as many addition or subtraction sums that has an answer written on the board, e.g. 3 + 4 = $\boxed{7}$.

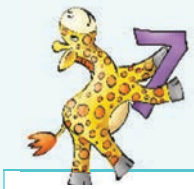

Calculate the following using your own method.
Show all your calculations.

48 + 36	85 – 59

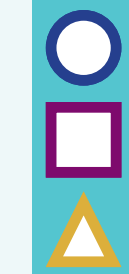

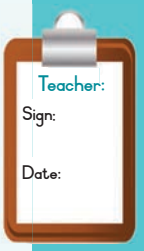

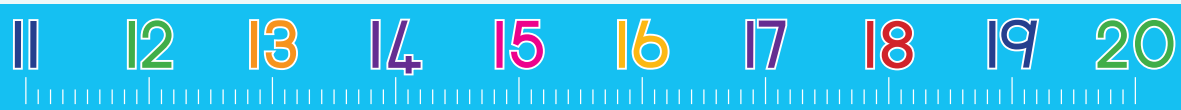

Solve the word sum. Make a drawing to show your answer.

I saved R42 and my father gave me R29. How much money do I have?	I have R78 and I bought stationary for R34. How much money do I have left?

ENG NUM G2 BK2_BODY.indb 89 2014/07/03 10:34 PM

3-D objects

Date:

Where are the boxes, balls and cylinders?

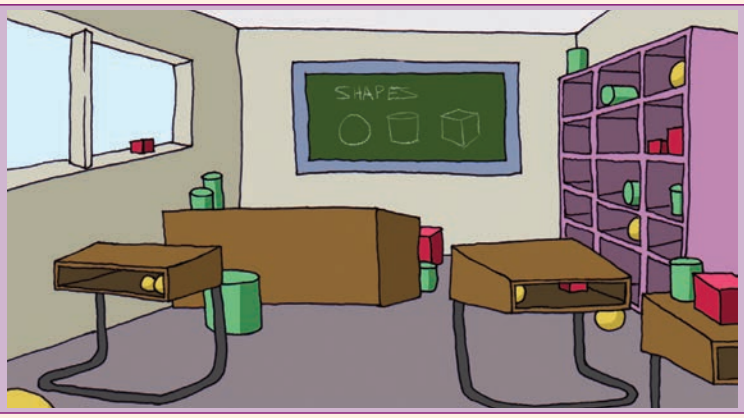

1 Say if it is a box, ball or a cylinder.

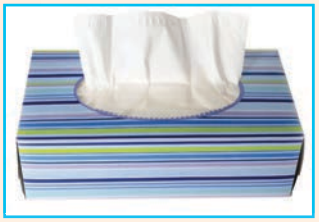

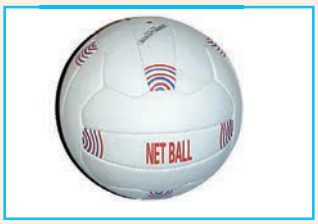

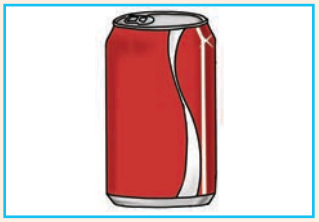

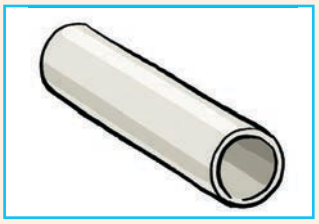

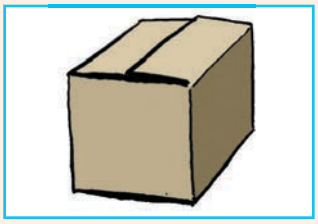

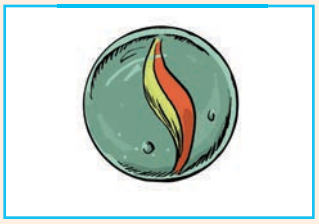

2 Find pictures of the following and paste it here.

Ball	Box	Cylinder

ENG NUM G2 BK2_BODY.indb 90 2014/07/03 10:35 PM

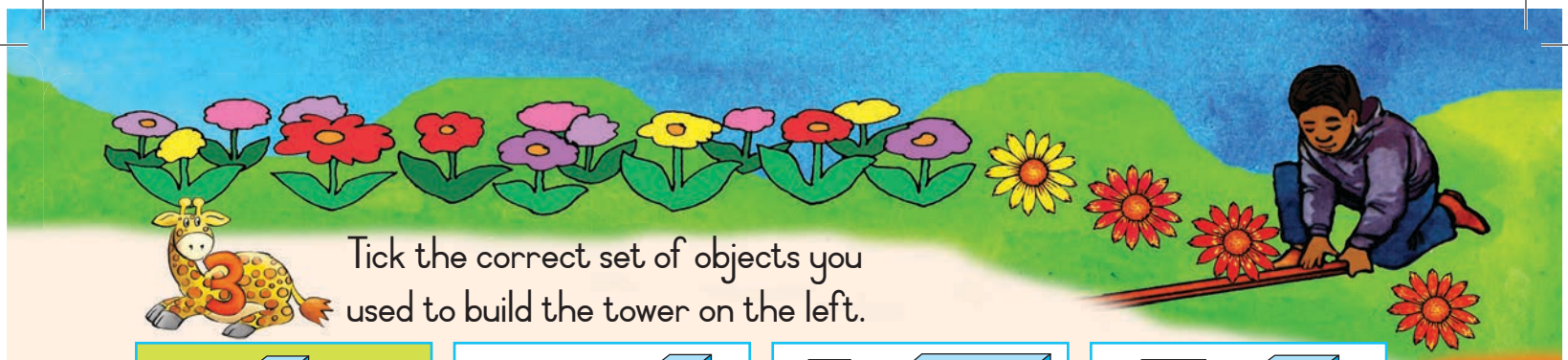

3 Tick the correct set of objects you used to build the tower on the left.

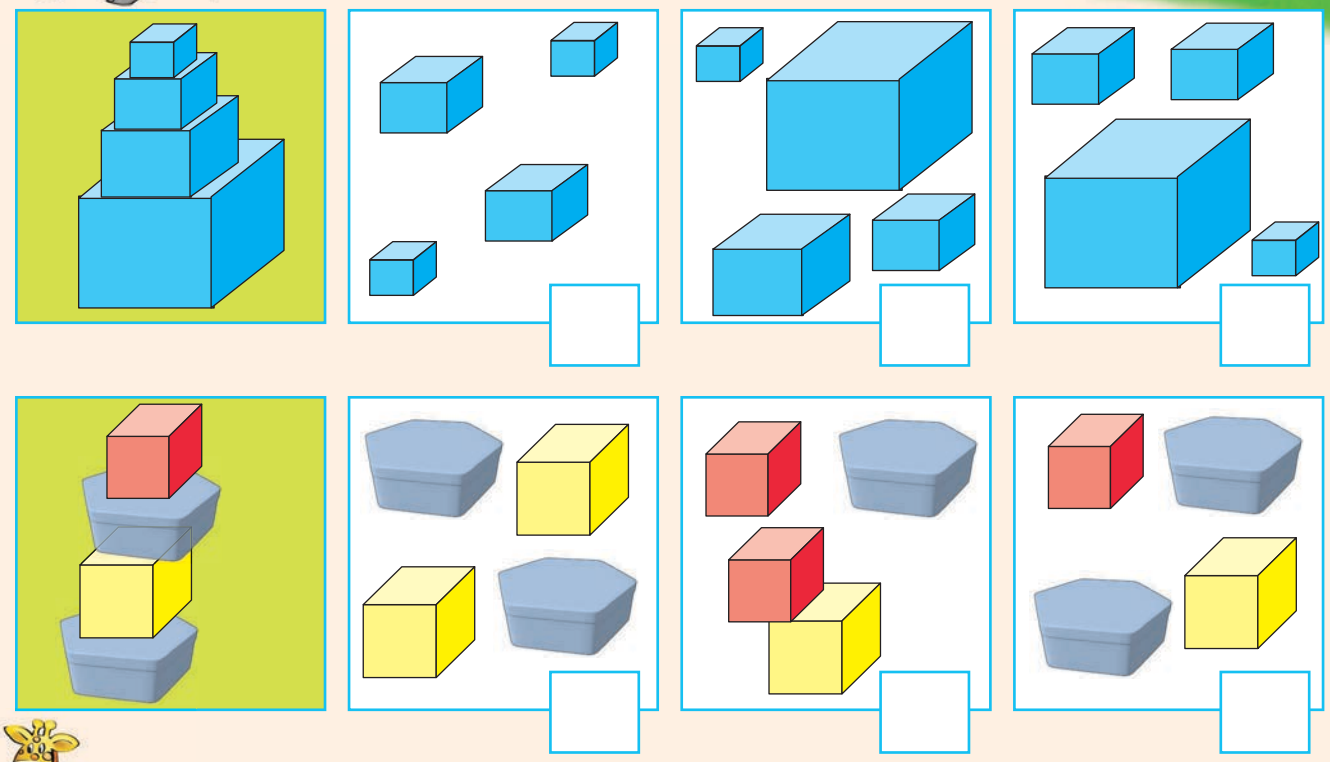

4 Say if the following will roll or slide.

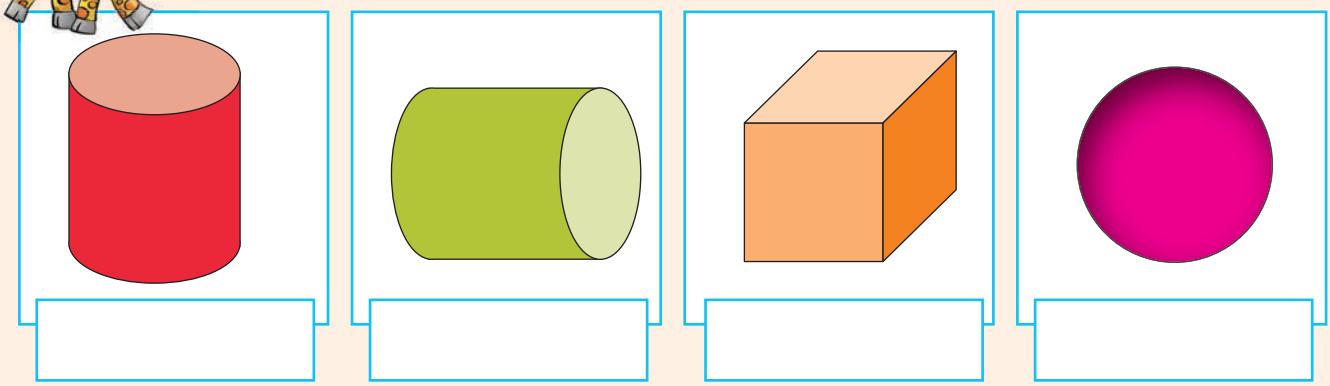

In your house or any place around your house what looks like a:

- Cylinder _____
- Ball _____
- Box _____

Teacher:
Sign:
Date:

11 12 13 14 15 16 17 18 19 20

ENG NUM G2 BK2_BODY.indb 91 2014/07/03 10:35 PM

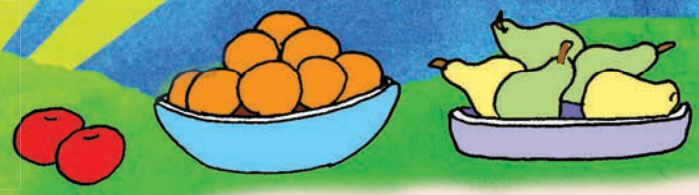

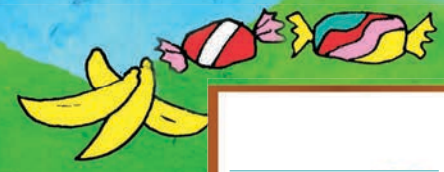

Date:

Even more data

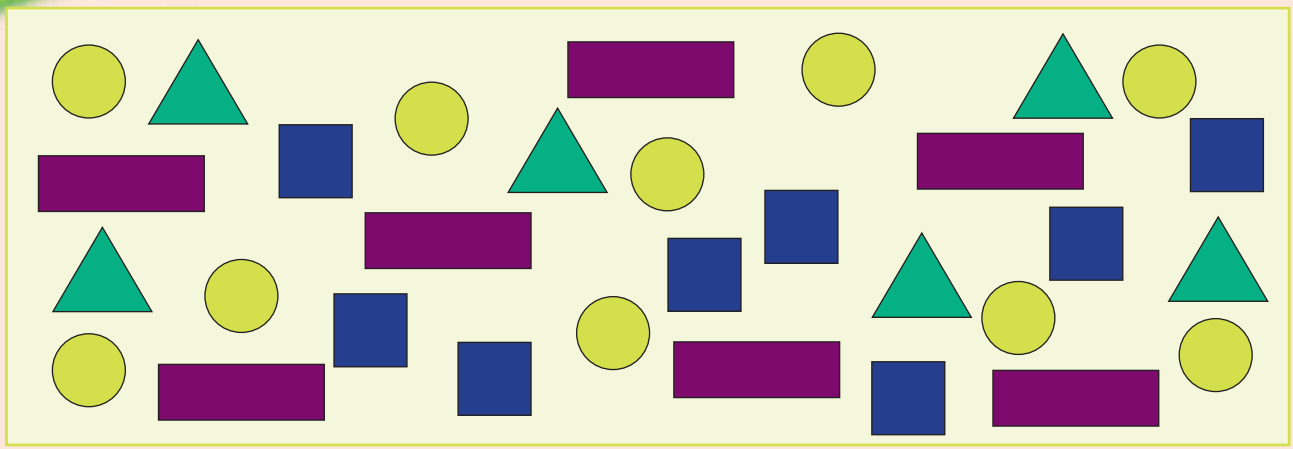

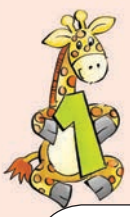

1 Sort the shapes. Make your own drawing. Write the total in the box.

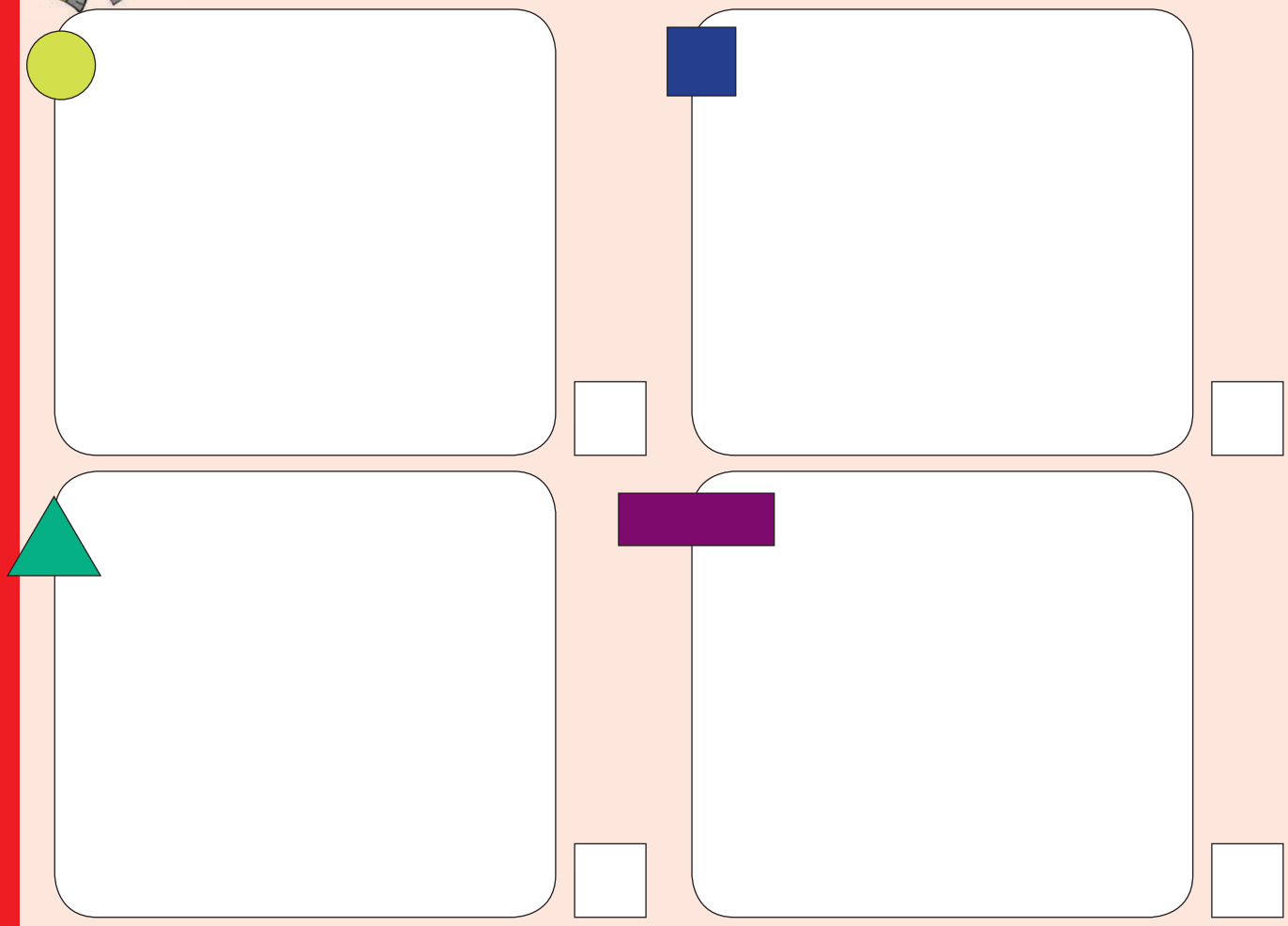

ENG NUM G2 BK2_BODY.indb 92 2014/07/03 10:35 PM

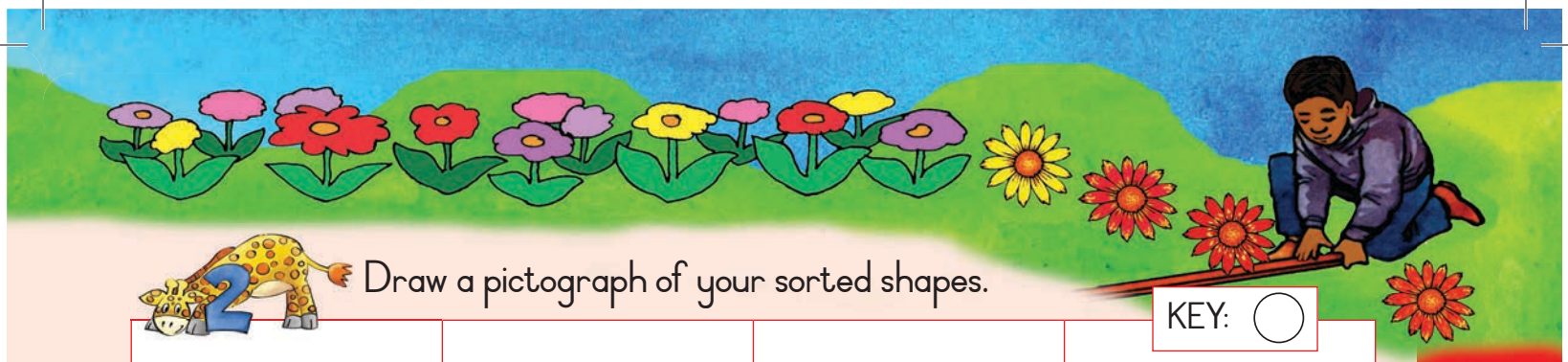

2 Draw a pictograph of your sorted shapes.

KEY: ◯

●	■	▬	▲

3 Colour the blocks to complete your bar graph.

●	■	▬	▲

How many circles are there? ☐

How many squares are there? ☐

How many rectangles are there? ☐

How many triangles are there? ☐

Teacher:
Sign:
Date:

11 12 13 14 15 16 17 18 19 20

ENG NUM G2 BK2_BODY.indb 93 2014/07/03 10:35 PM

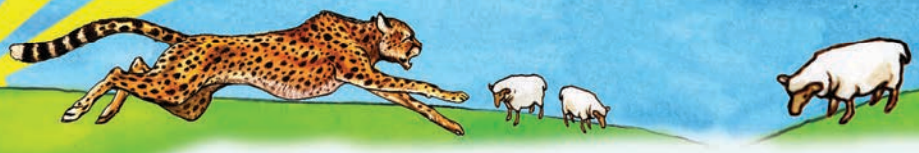

Date:

Calculating money

Colour the coins that will make 95c.

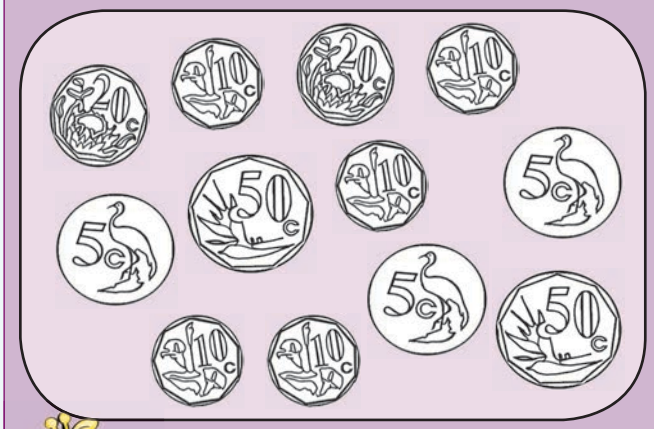

Colour the money that will make R99.

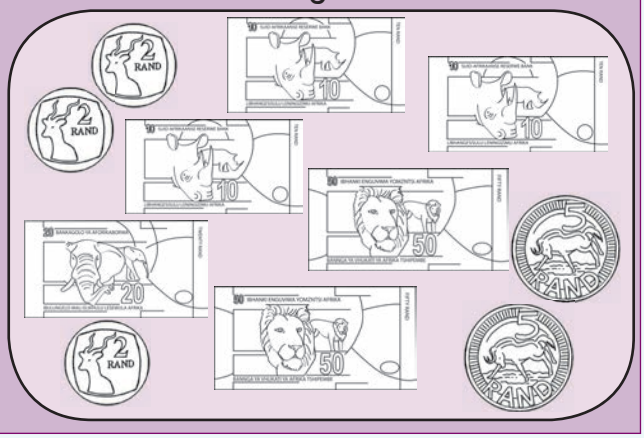

1 Colour the coins that will give you. Is this the only combination?

		Yes	No
75c	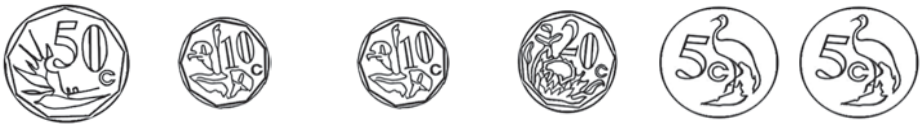		
85c	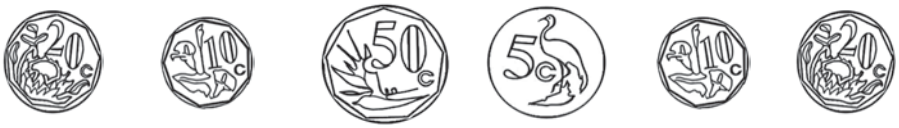		
90c	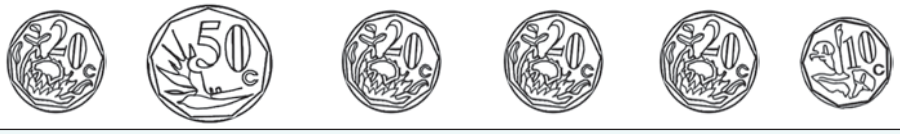		

2 Colour the coins and notes that will give you the following:
Is this the only combination?

		Yes	No
R87	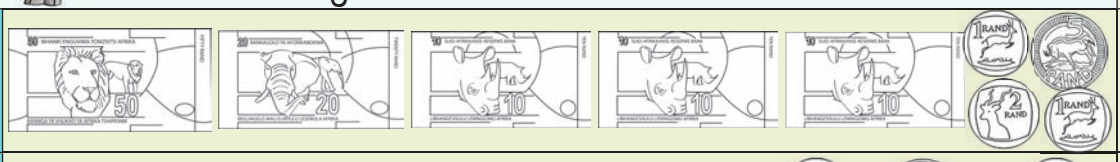		
R75	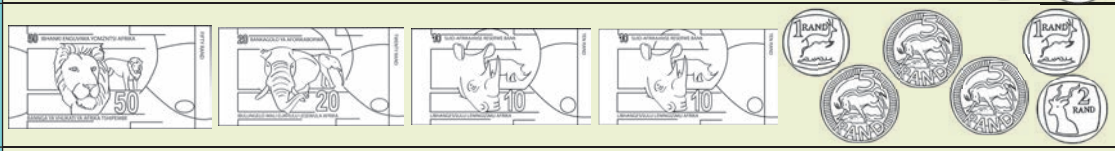		
R94	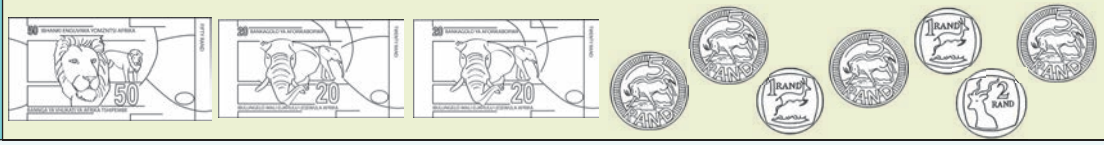		

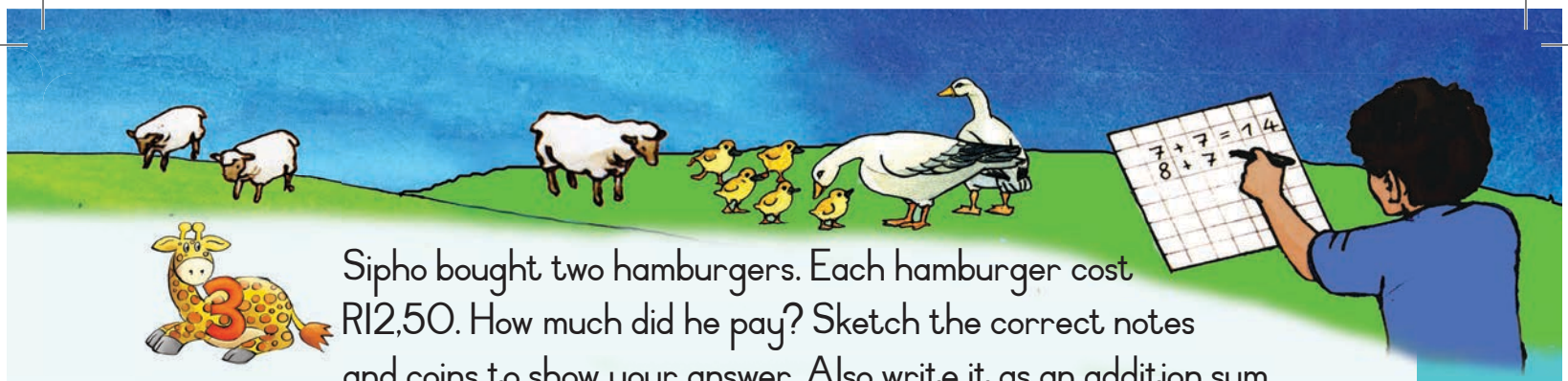

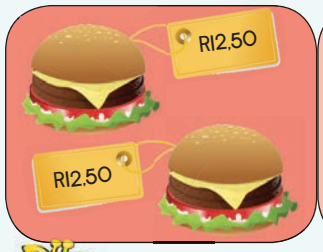

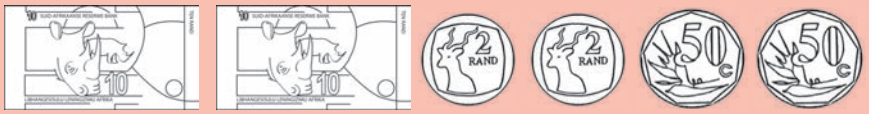

3 Sipho bought two hamburgers. Each hamburger cost R12,50. How much did he pay? Sketch the correct notes and coins to show your answer. Also write it as an addition sum.

Number sentence:
R12,50 + R12,50 =

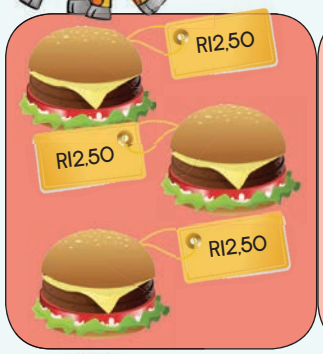

4 What if Sipho buys three hamburgers?

Number sentence:

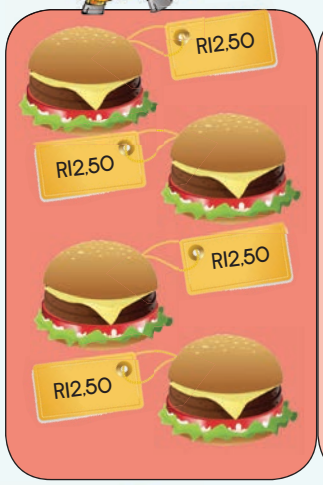

5 What if Sipho buys four hamburgers?

Number sentence:

6 How many hamburgers can Sipho buy for R87,50. Make a similar drawing like the ones above to help you to solve the problem. Use a separate sheet of paper.

Teacher:
Sign:
Date:

ENG NUM G2 BK2_BODY.indb 95 2014/07/03 10:35 PM

109

Solve money problems

Date:

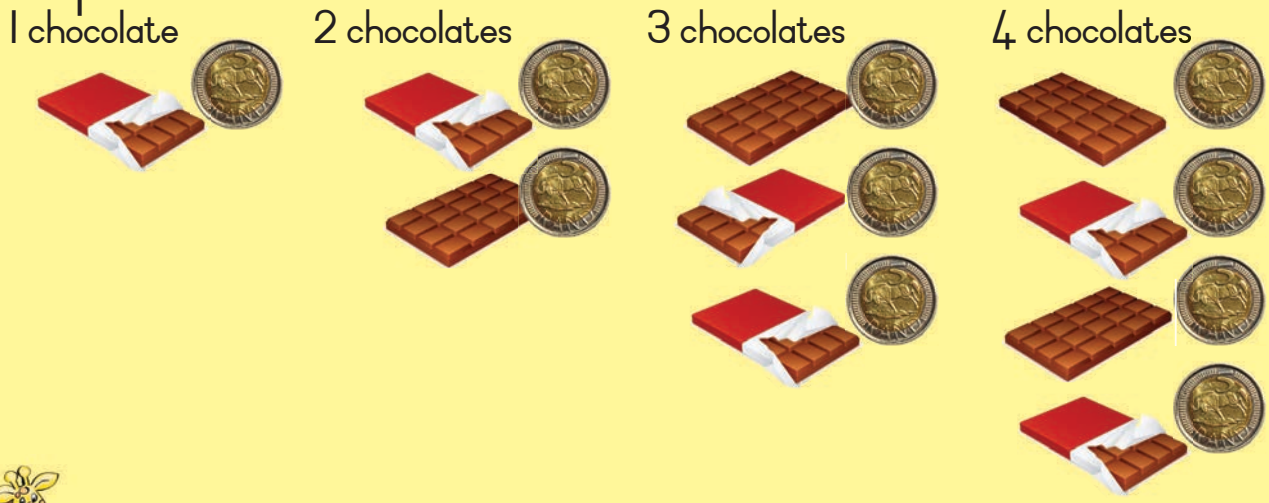

What will I get if I sell 10 chocolates? Look at the pictures and continue the pattern?

1 Sheila sells hot dogs at R4 each. Complete the table to help her to find the amount for large orders.

Number of hotdogs	1	2	3	4	5	6	7	8	9	10
Coins										
Cost in Rand	R4									

2 What if Sheila ask R5 per hot dog?

Number of hotdogs	1	2	3	4	5	6	7	8	9	10
Coins										
Cost in Rand	R5									

ENG NUM G2 BK2_BODY.indb 96 2014/07/03 10:35 PM

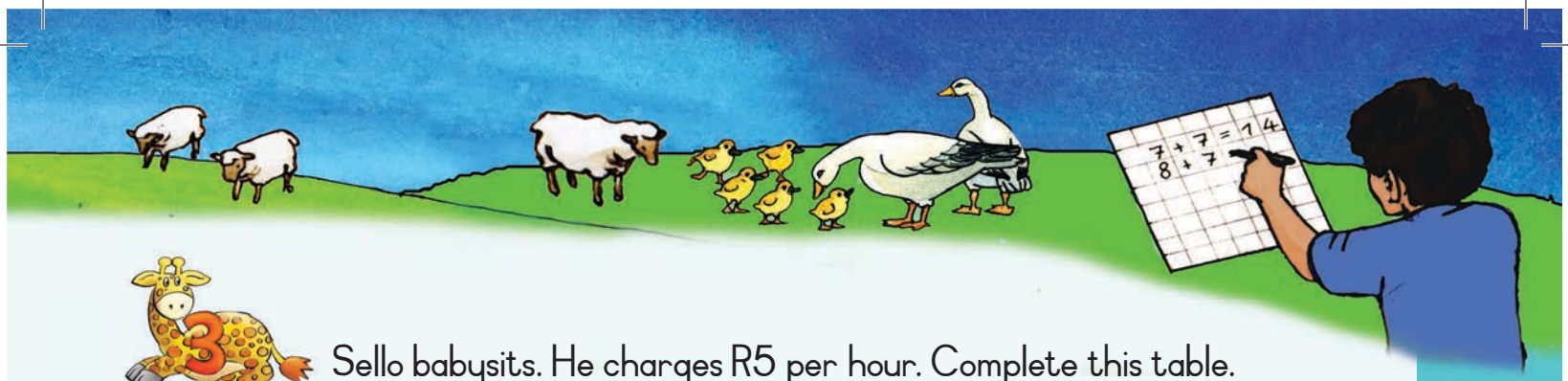

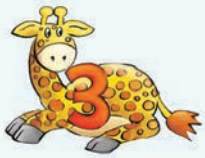

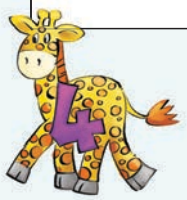

Sello babysits. He charges R5 per hour. Complete this table.

Number of hours	1	2	3	4	5	6	7	8	9	10
Cost in Rand										

Sello decides to double his cost per hour. Show it now in the table.

Number of hours	1	2	3	4	5	6	7	8	9	10
Cost in Rand	10	20								

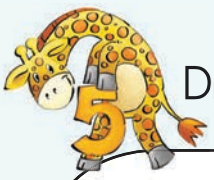

Draw a picture to show Sello's cost for 8 babysitting hours at R5 per hour.

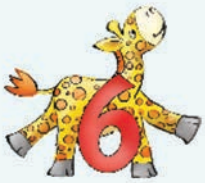

You want to buy 10 muffins. Each muffin costs R10. How much will you pay for 1, 2, 3, 4, 5, 6, 7, 8, 9 or 10 muffins. Show it in a table on a separate sheet of paper.

Teacher:
Sign:
Date:

11 12 13 14 15 16 17 18 19 20

ENG NUM G2 BK2_BODY.indb 97 2014/07/03 10:35 PM

Date:

Grouping and sharing

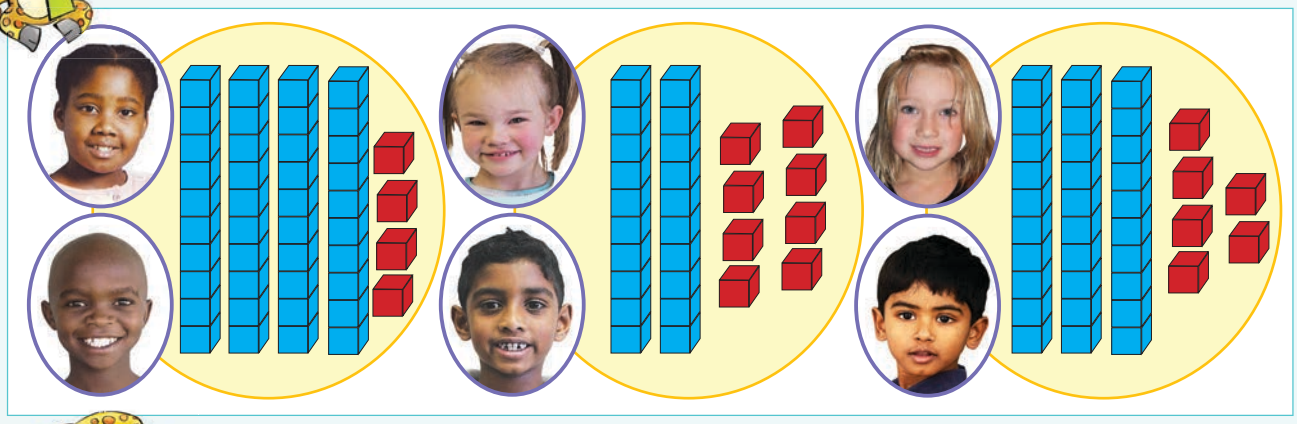

1 How many blocks are in each circle? Share them between the children.

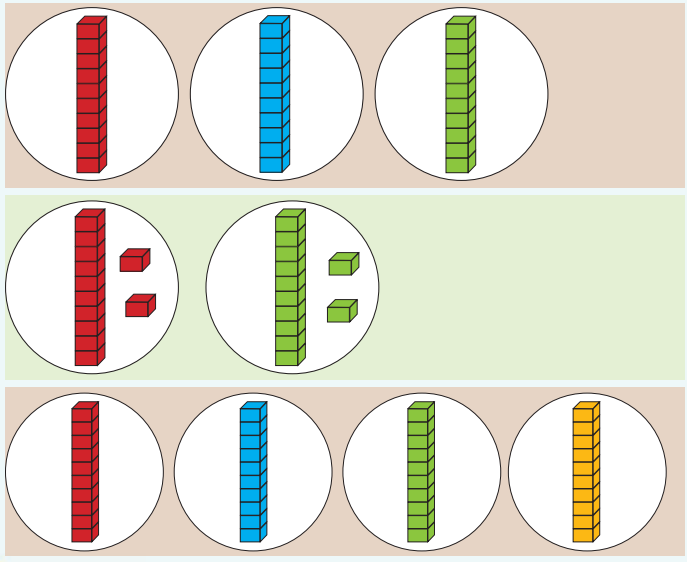

2 How many blocks are in each circle? Write the total in the blue circle. Write a multiplication sum for each.

☐ × ☐ = ☐

☐ × ☐ = ☐

☐ × ☐ = ☐

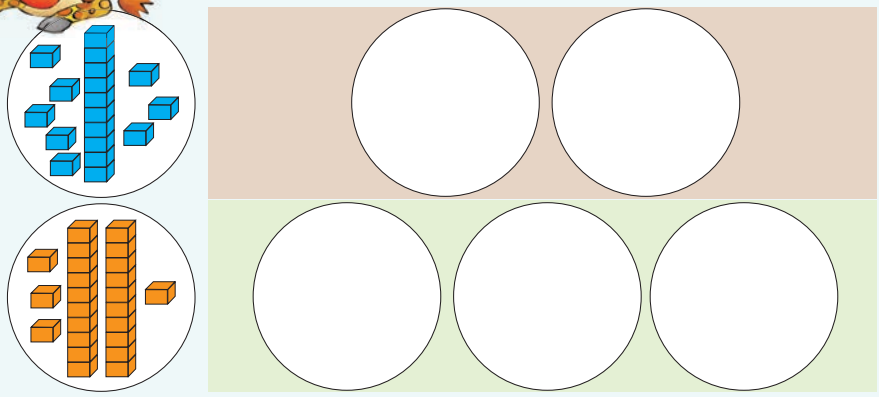

3 Share the blocks between the circles. Write a division sum for each.

☐ ÷ ☐ = ☐

☐ ÷ ☐ = ☐

ENG NUM G2 BK2_BODY.indb 98 2014/07/03 10:35 PM

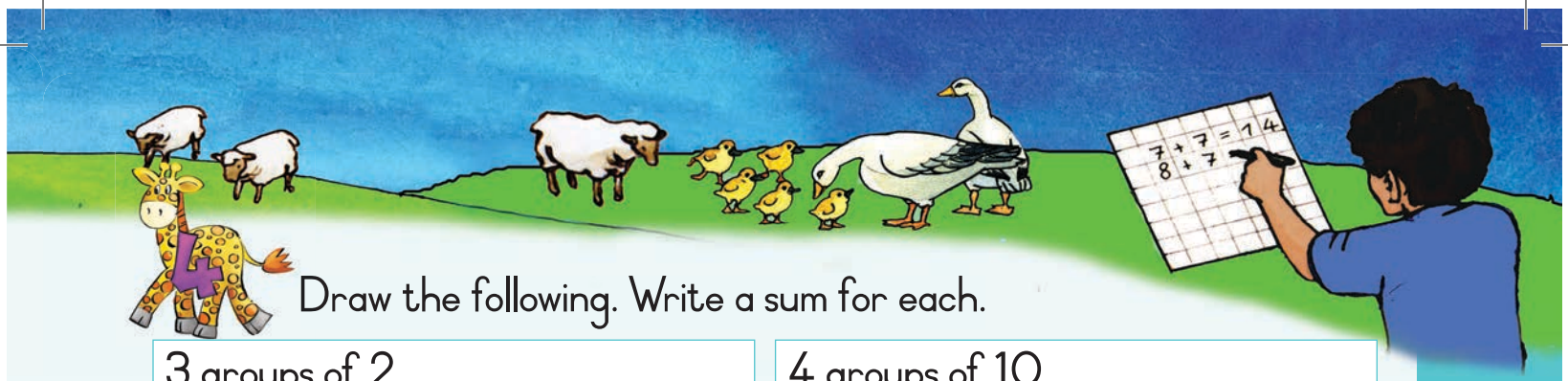

4 Draw the following. Write a sum for each.

3 groups of 2	4 groups of 10
+ Plus sum:	+ Plus sum:
× Times sum:	× Times sum:

Share 12 counters between 4.	Share 36 counters between 3.
− Minus sum:	− Minus sum:
÷ Division sum:	÷ Division sum:

5 Calculate.

2 groups of 7 _____	3 groups of 8 _____
4 groups of 5 _____	2 groups of 15 _____
Share 18 by 2 _____	Share 24 by 3 _____
Share 35 by 5 _____	Share 50 by 10 _____

double share

Teacher:
Sign:
Date:

11 12 13 14 15 16 17 18 19 20

ENG NUM G2 BK2_BODY.indb 99 2014/07/03 10:35 PM

Even more capacity

Date:

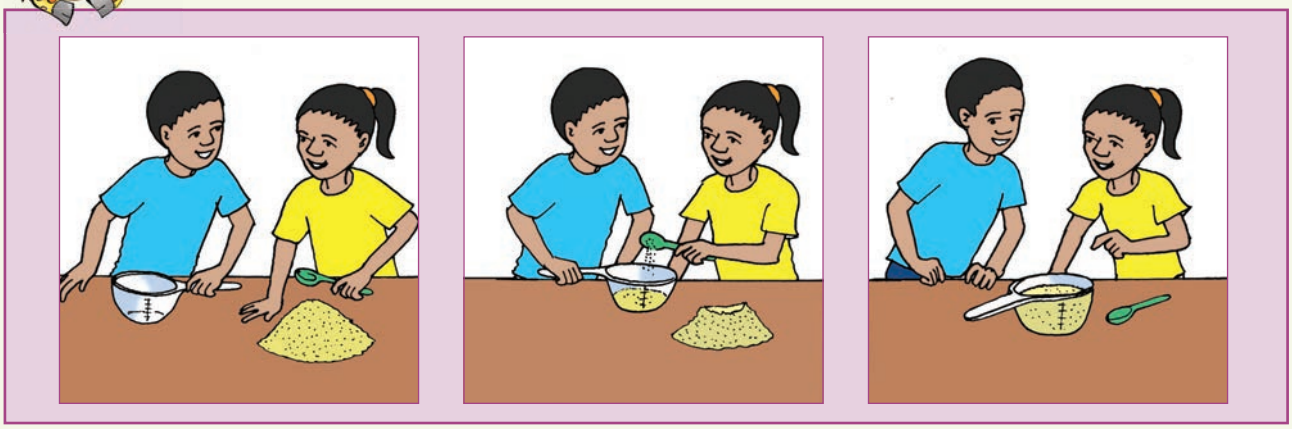

1 Look at the pictures. What are the children doing?

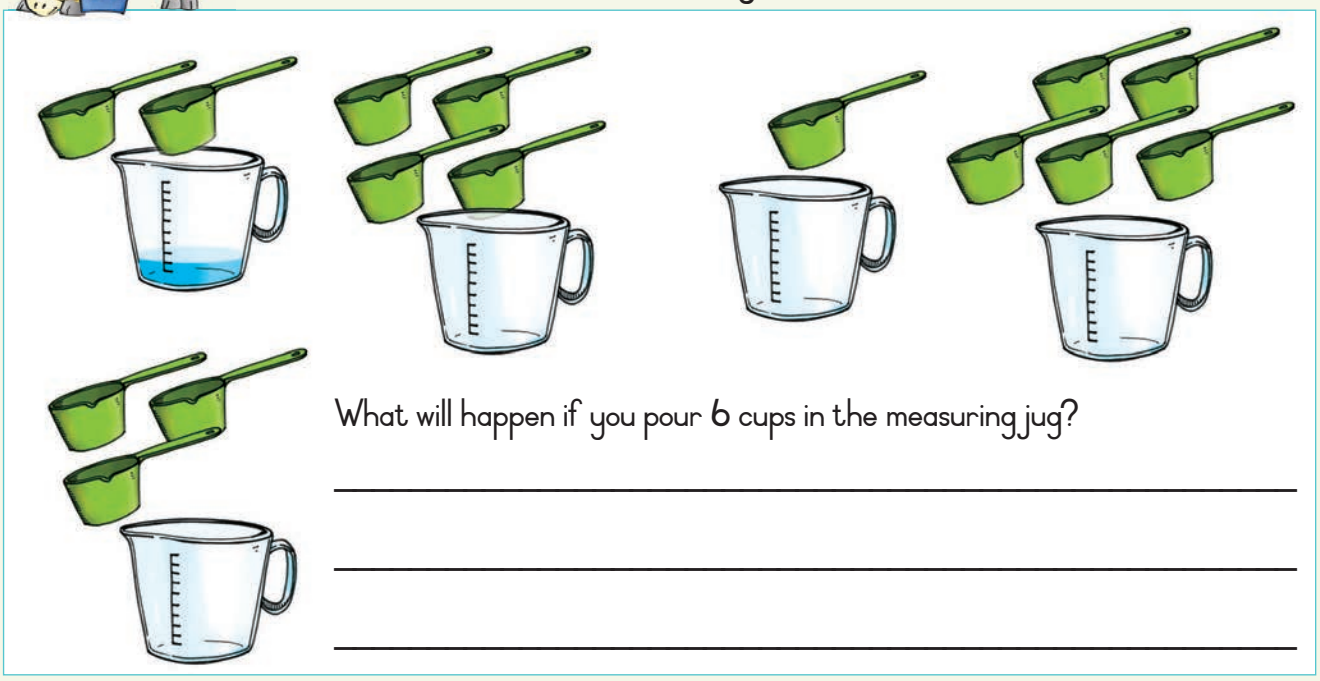

2 Colour in up to where the spoons fill the jug with liquid.
We have done the first one for you.

What will happen if you pour 6 cups in the measuring jug?

_____

_____

_____

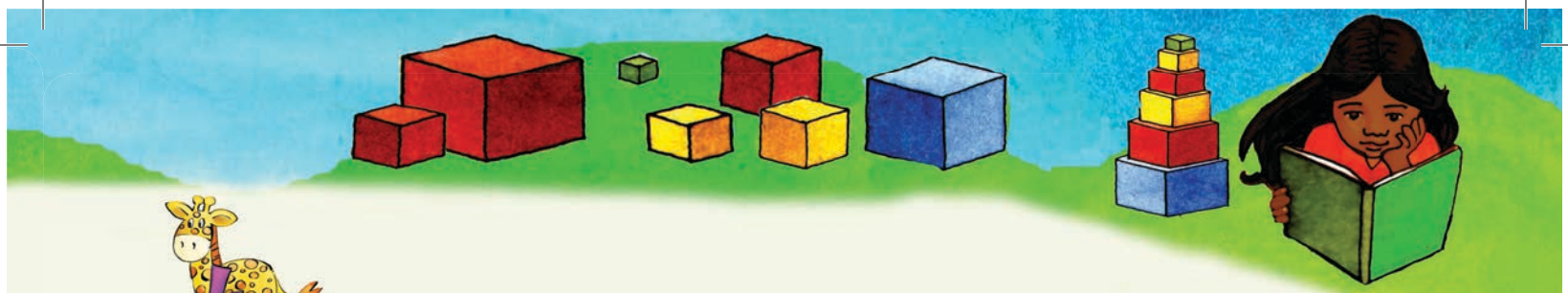

3 How many cups of water do you need to fill the following jugs?

2 jugs _____ 3 jugs _____

4 jugs _____ 5 jugs _____

ENG NUM G2 BK2_BODY.indb 100 2014/07/03 10:35 PM

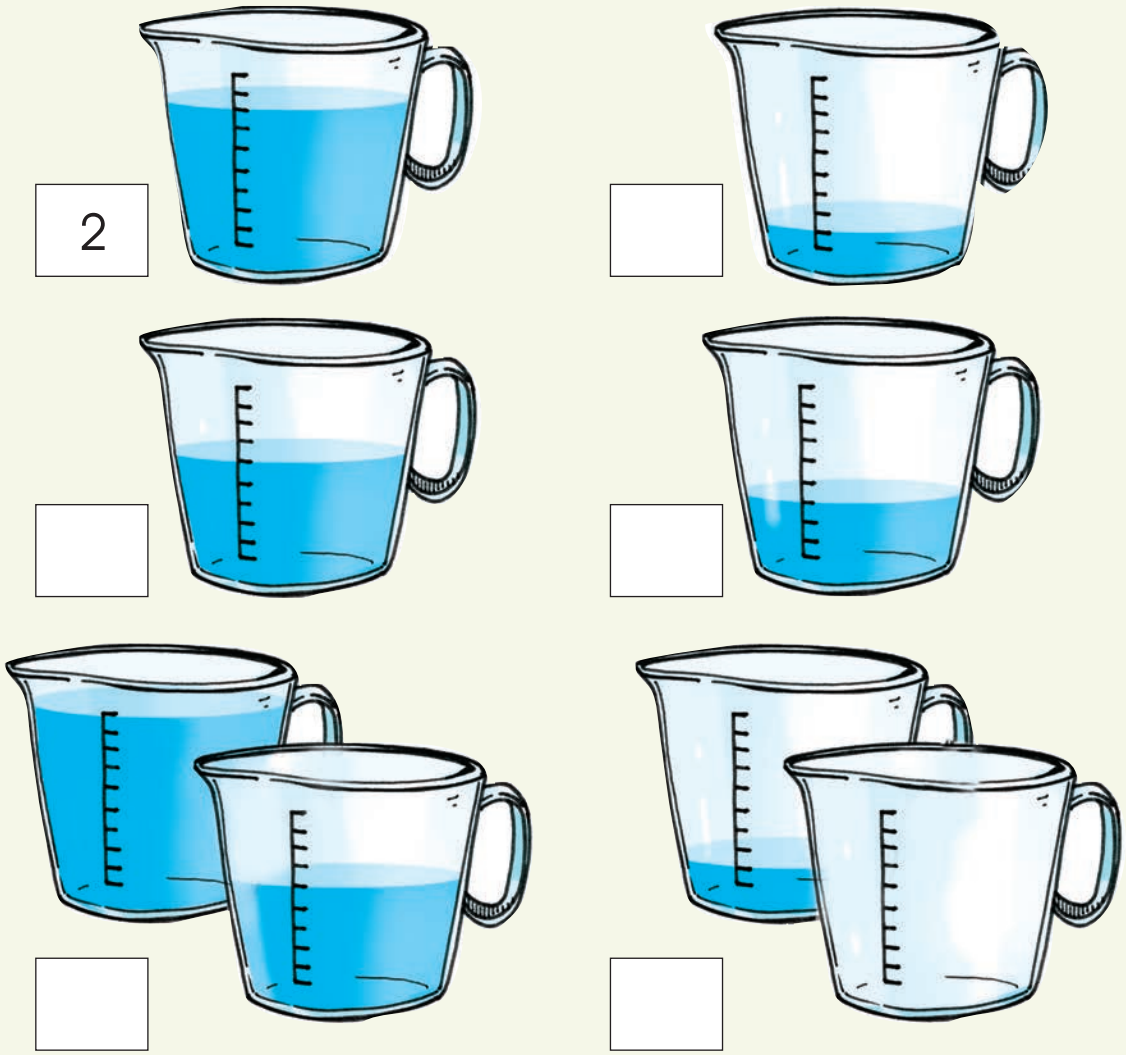

How many cups more do you need to fill the measuring jug or jugs?

Find pictures of containers that equal 1 litre, 2 litres and 5 litres. Paste them here or in an exercise book. Paste them from the containers that holds the most to the container that holds the least.

Teacher:
Sign:
Date:

ENG NUM G2 BK2_BODY.indb 101 2014/07/03 10:35 PM

112

Number patterns

Date:

1 Place the cards in order. First from big to small, then small to big.

5	3	8	1	9	7	6	2	4
61	66	64	69	62	68	67	63	65
136	132	140	138	131	135	133	137	134	139

2 Fill in the missing numbers.

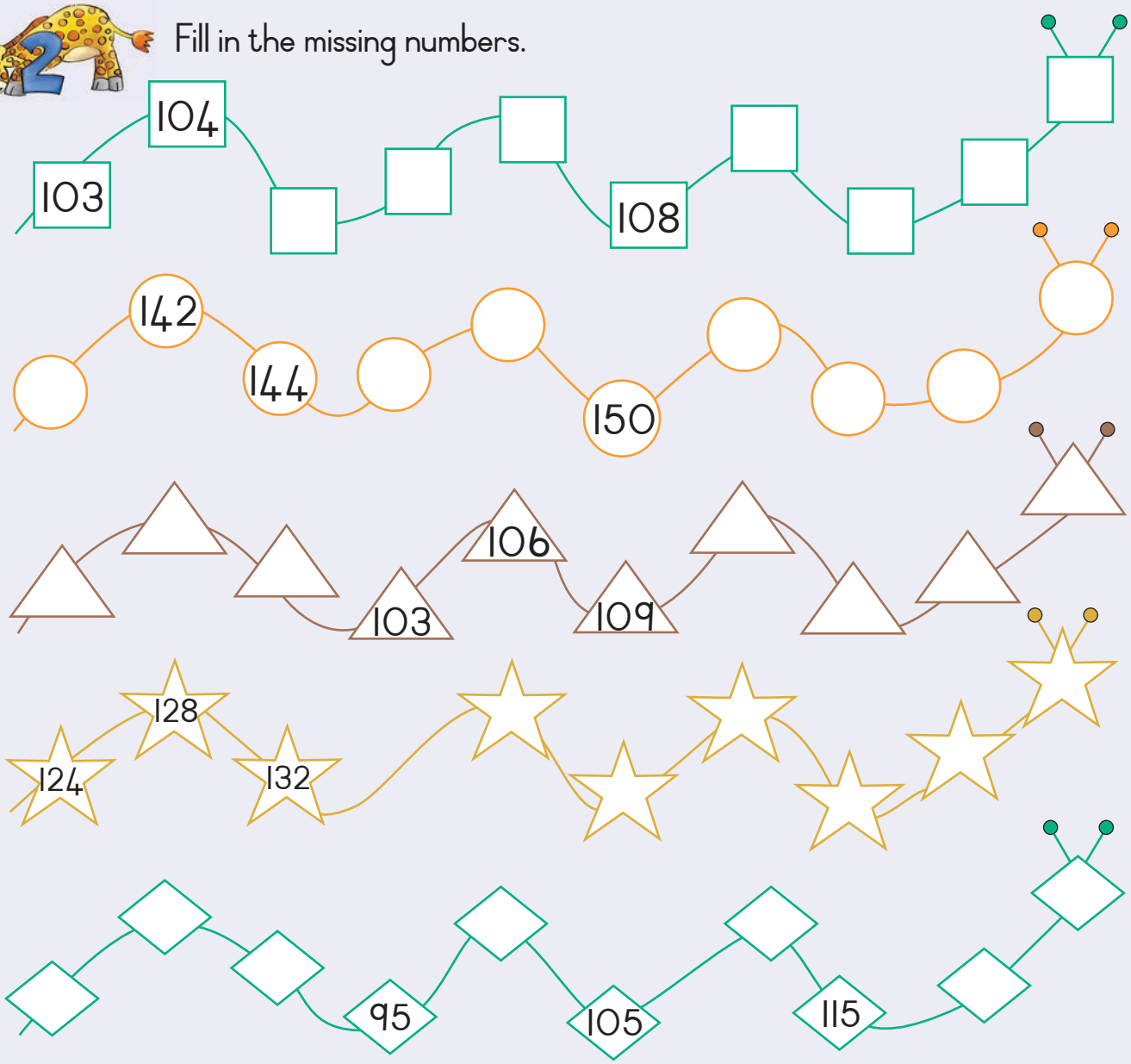

ENG NUM G2 BK2_BODY.indb 102 2014/07/03 10:35 PM

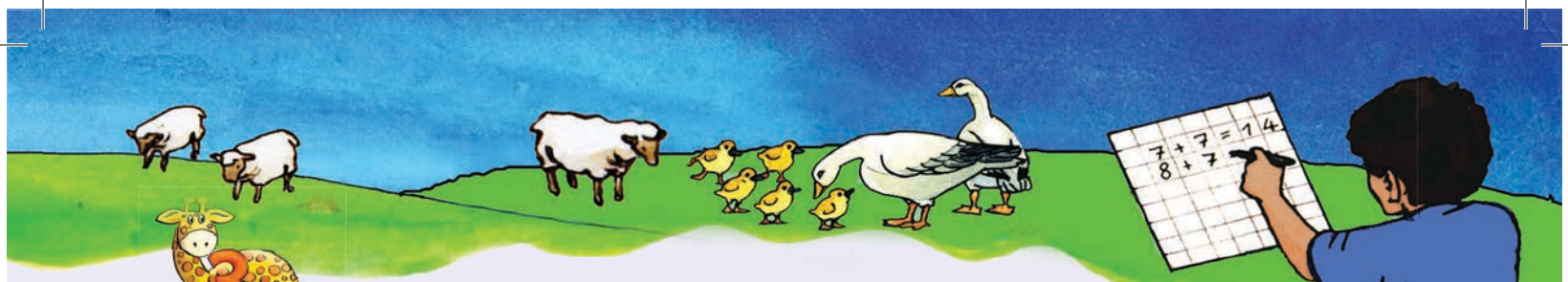

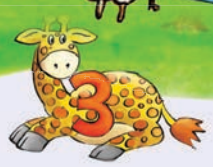

Complete the following counting backwards.

128	126	124			118				
160	157	154							
200	195	190							

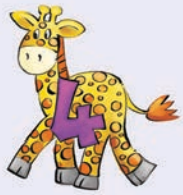

Complete the following by extending the pattern.

100, 102, 104, ____, ____, ____, ____, ____

160, 155, 150, ____, ____, ____, ____, ____

115, 118, 121, ____, ____, ____, ____, ____

200, 190, 180, ____, ____, ____, ____, ____

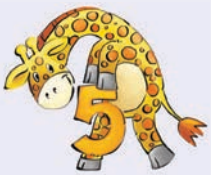

Complete the number line.

2 + 2 + 2

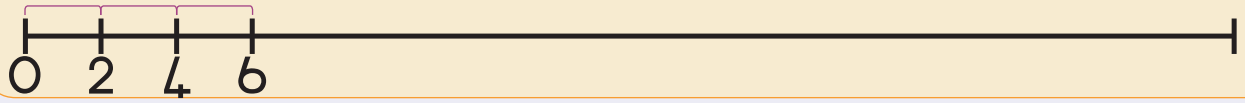

3 + 3 + 3

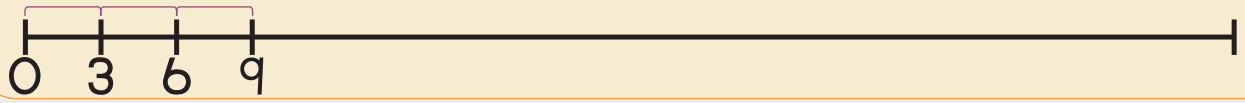

4 + 4 + 4

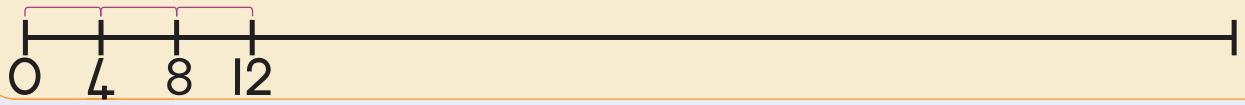

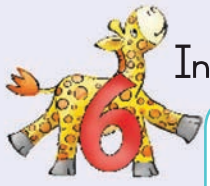

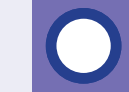

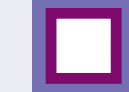

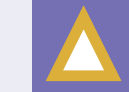

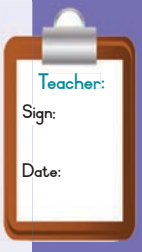

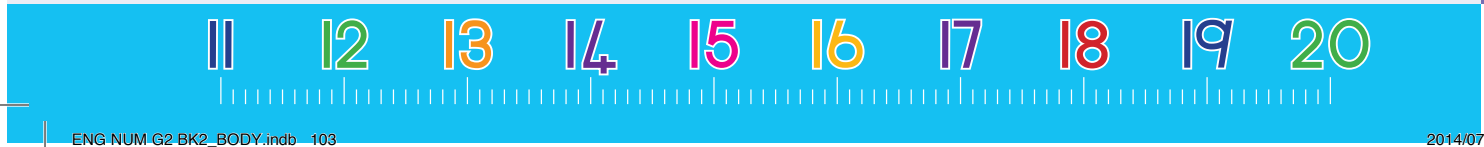

In what do we count?

4 8 20 16 12	2 8 14 12 10 4 6	5 25 15 30 10 20	3 15 21 6 18 9 12

ENG NUM G2 BK2_BODY.indb 103 2014/07/03 10:35 PM

113

Multiply by 3

Date:

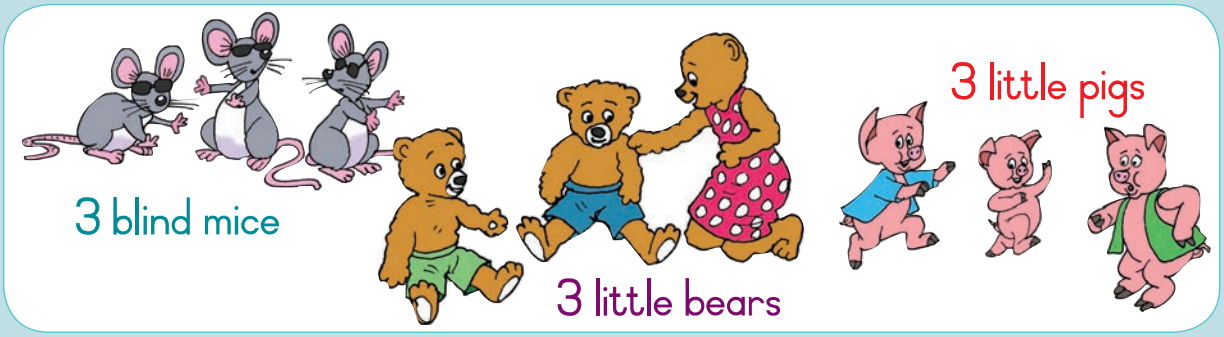

All these animals have 4 feet.

All these animals have 2 ears.

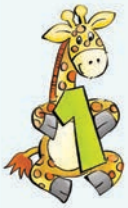

What is the total number of feet in this picture? ☐

What is the total number of ears in this picture? ☐

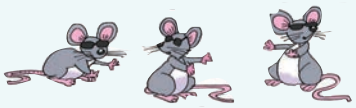

Look at the pictures and complete the following:

☐ × ☐ = ☐

Number of mice — Feet per animal

☐ × ☐ = ☐

Number of mice — Ears per animal

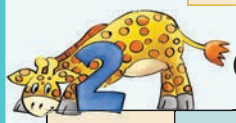

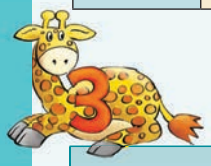

Complete the following:

3	6	9							
30	27	24							

Complete the following:

5 × 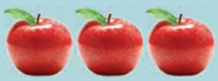 = ☐ apples	4 × 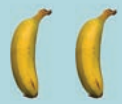 = ☐ bananas
6 × 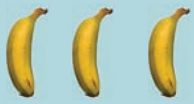 = ☐ bananas	7 × 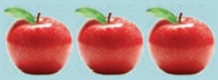 = ☐ apples

ENG NUM G2 BK2_BODY.indb 104 2014/07/03 10:35 PM

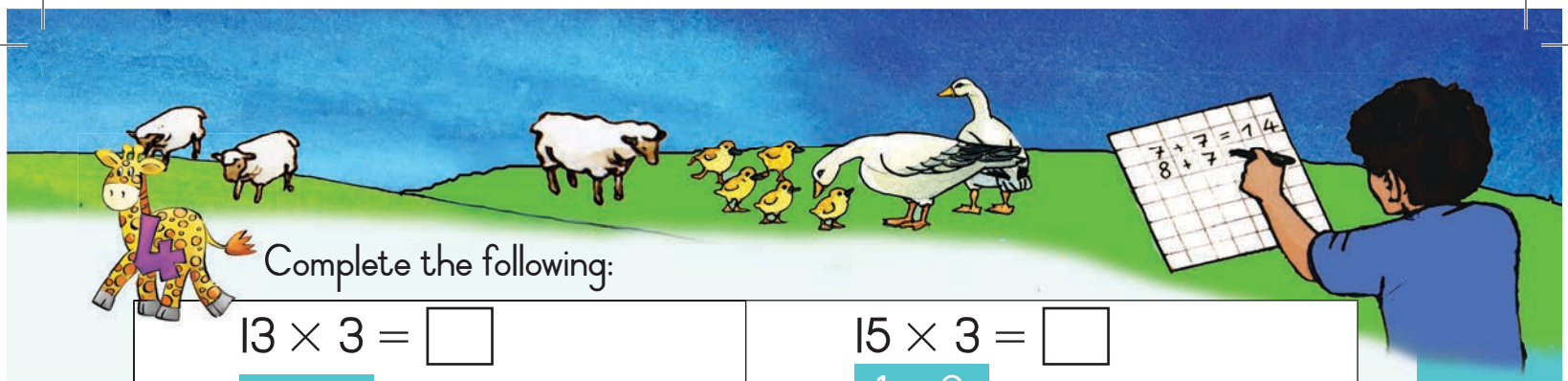

4 Complete the following:

$13 \times 3 = \square$ $10 + 3 \times 3$ $= 10 + 3 \times 3$ $= 10 \times 3 + 3 \times 3$ $= 30 + 9$ $= 39$	$15 \times 3 = \square$ $10 + 5 \times 3$ $= \square + \square \times \square$ $= \square \times \square + \square \times \square$ $= \square + \square$ $= \square$

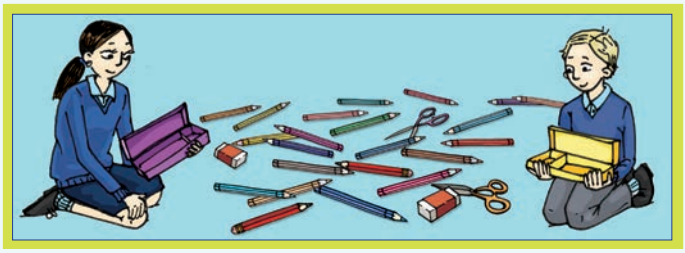

5 The two friends dropped their pencil cases. They had exactly the same stationary. Please help them to put it back.

6 Complete the following:

Share this chocolate equally between 2 children. Each get ☐	Share 15 toffees equally between 3 children. Each get ☐

7 Draw pictures to show your answers.

Share 9 pencils between 3 children. Each get ☐	Share 16 crayons between 3 children. Will there be any crayons left over? Each get ☐

Teacher:
Sign:
Date:

11 12 13 14 15 16 17 18 19 20

ENG NUM G2 BK2_BODY.indb 105 2014/07/03 10:35 PM

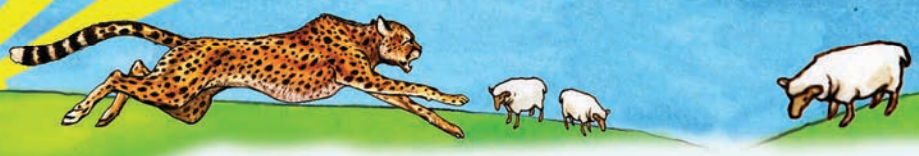

Date:

Mixed multiplication

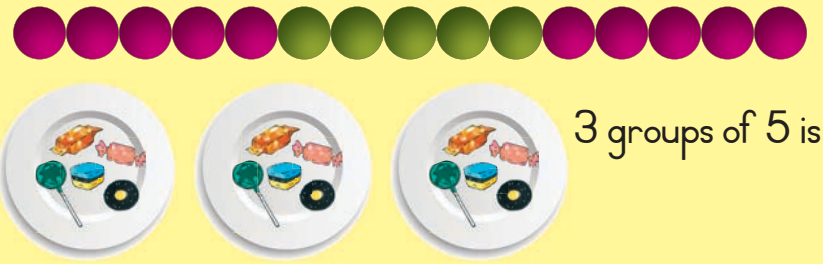

Look at the following. What do you notice?

5 + 5 + 5 = 15

3 lots of 5 = 15

3 groups of 5 is 15

3 times 5 = 15

3 × 5 = 15
5 × 3 = 15

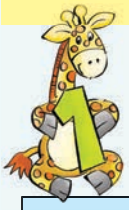

Complete the table below. The example will guide you.

Skip counting	Equal groups	Repeated addition	Arrays	Facts
3, 6, 9, 12	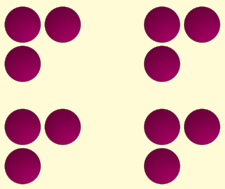	3 + 3 + 3 + 3	3 rows of 4 × × × × × × × × × × × ×	3 × 4 = 12 4 × 3 = 12
		4 + 4 + 4		
				6 × 5 = 30 5 × 6 = 30
2, 4, 6, 8, 10, 12				

ENG NUM G2 BK2_BODY.indb 106 2014/07/03 10:36 PM

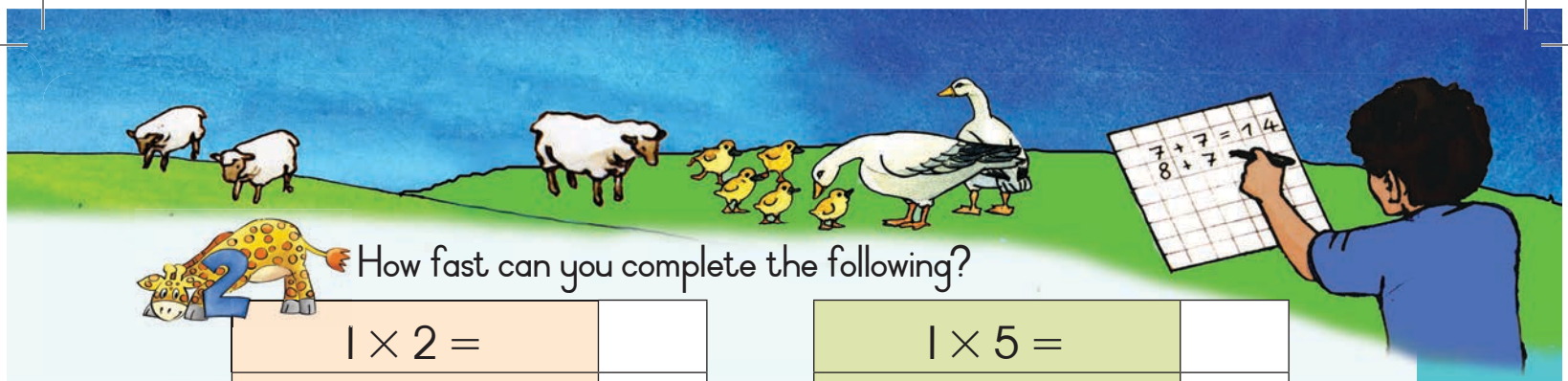

2 How fast can you complete the following?

$1 \times 2 =$	
$2 \times 2 =$	
$3 \times 2 =$	
$4 \times 2 =$	
$5 \times 2 =$	
$6 \times 2 =$	
$7 \times 2 =$	
$8 \times 2 =$	
$9 \times 2 =$	
$10 \times 2 =$	

$1 \times 5 =$	
$2 \times 5 =$	
$3 \times 5 =$	
$4 \times 5 =$	
$5 \times 5 =$	
$6 \times 5 =$	
$7 \times 5 =$	
$8 \times 5 =$	
$9 \times 5 =$	
$10 \times 5 =$	

3 Answer the following questions. What is:

four fives	
double 6	
6 times 5	
2 multiplied by 4	
8 times 2	

4 Replace the place holder with a number.

3 groups of 2 are 6 or 3 times 2 is 6 or $3 \times 2 = \square$	
4 groups of 3 are 12 or 4 times 3 is 12 or $4 \times 3 = \square$	
6 groups of 3 are 18 or 6 times 3 is 18 or $6 \times \square = 18$	

Problem: There are three counters in a row. There are 4 rows. How many counters altogether? Draw a picture to show your answer.

Teacher:
Sign:
Date:

11 12 13 14 15 16 17 18 19 20

ENG NUM G2 BK2_BODY.indb 107 2014/07/03 10:36 PM

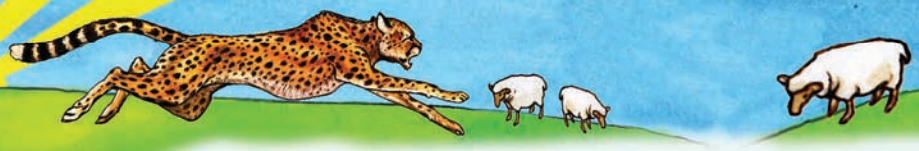

Date:

More multiplication

Term 4

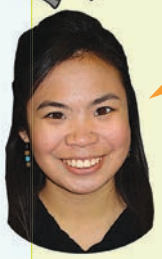

Look at the examples.

What is multiplication?

25 – 10 – 2013

$4 \times 2 =$ 8

$3 \times 4 =$ 12

$4 \times 5 =$ 20

$2 \times 6 =$ 12

What is 2 times 7?

$1 \times 5 = 5$
$2 \times 5 = 10$
$3 \times 5 = 15$
$4 \times 5 = 20$
$5 \times 5 = 25$
$6 \times 5 = 30$
$7 \times 5 = 35$
$8 \times 5 = 40$
$9 \times 5 = 45$
$10 \times 5 = 50$

Complete:

	1	2	3	4	5	6	7	8	9	10
× 2	2	4	6							

Use your own method to solve this.

12 × 2	16 × 2

Complete:

	1	2	3	4	5	6	7	8	9	10
× 3	3	6	9							

Use your own method to solve this.

13 × 3	15 × 3

ENG NUM G2 BK2_BODY.indb 108 2014/07/03 10:36 PM

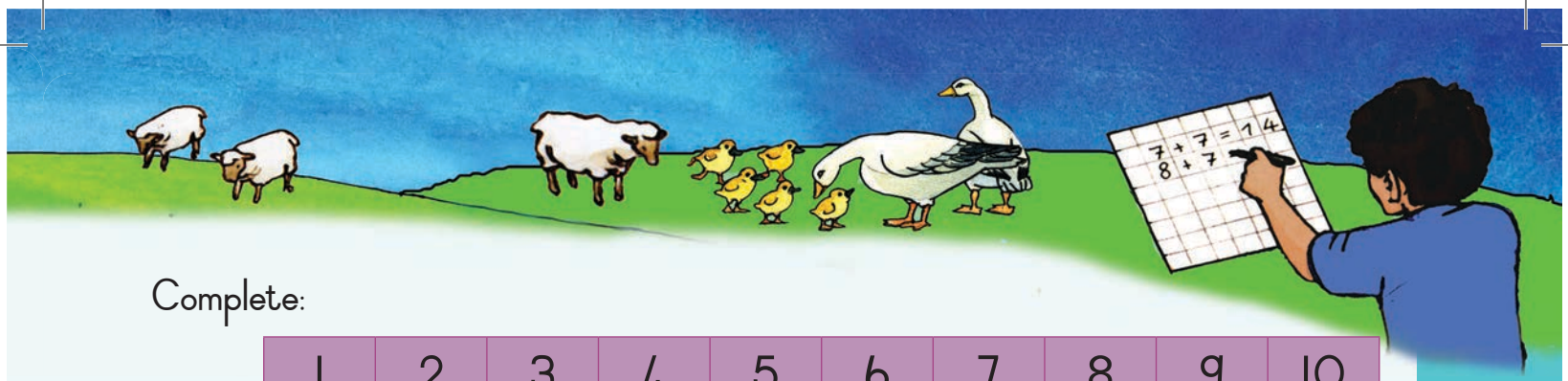

Complete:

	1	2	3	4	5	6	7	8	9	10
× 4	4	8	12							

Use your own method to solve this.

11 × 4	14 × 4

Complete:

	1	2	3	4	5	6	7	8	9	10
× 5	5	10	15							

Use your own method to solve this.

12 × 5	16 × 5

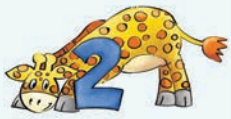

There are 12 oranges in a bag. How many oranges are there in:

4 bags?	5 bags?	3 bags?	2 bags?

Teacher:
Sign:
Date:

11 12 13 14 15 16 17 18 19 20

ENG NUM G2 BK2_BODY.indb 109 2014/07/03 10:36 PM

Date:

Days of the week

1 Unscramble the letters of the days of the week.

AYUETSD

DNYUAS

ONAYDM

ENEDSDWAY

UAYTSRHD

ASTDAUYR

IFADRY

2 Fill in the missing days.

Monday		Wednesday	
Sunday		Tuesday	

3 Write down the days of the week.

Sunday						

4 How many days is it from:

Monday to Thursday? _____

Tuesday to Friday? _____

Thursday to Saturday? _____

5 How many days are between:

Tuesday and Saturday? _____

Wednesday and Friday? _____

Thursday and Sunday? _____

ENG NUM G2 BK2_BODY.indb 110 2014/07/03 10:36 PM

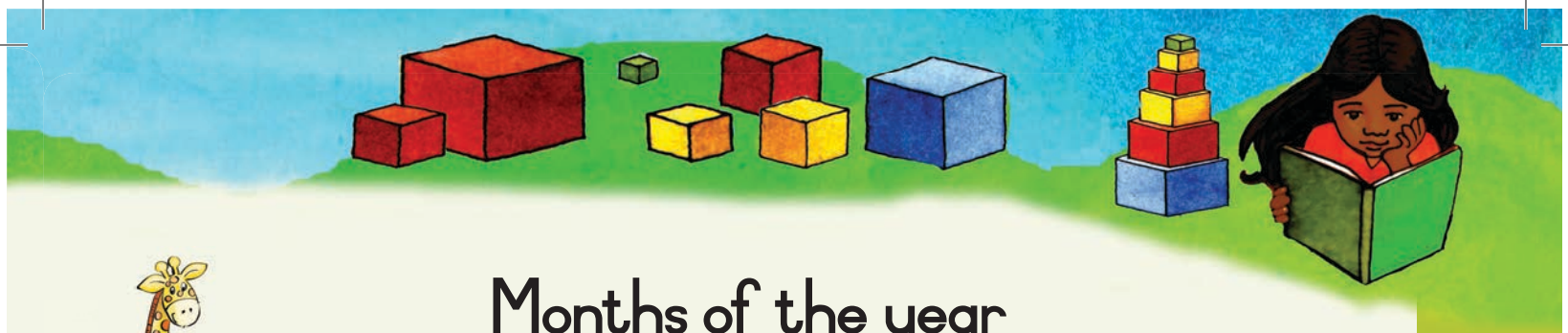

Months of the year

1 Unscramble the letters of the months of the year.

AURJNAY EARUBFRY JYLU RBCOTOE

EVEMONBR MEBERCED GTUUSA UEJN

AMCHR AMY PRLAI EEMTSPEBR

2 How many days are there in each month?

January 31	February	March	April
May	June	July	August
September	October	November	December

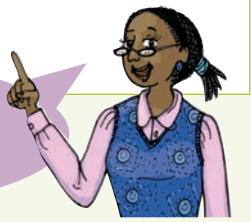

3 Answer the following:

What comes before March? _____

What comes after June? _____

4 If it is July, how many months is it before:

September? _____

Your birthday? _____

Teacher:
Sign:
Date:

ENG NUM G2 BK2_BODY.indb 111 2014/07/03 10:36 PM

Days, weeks and months

Date:

December 2015

Sun	Mon	Tues	Wed	Thu	Fri	Sat
	1	2	3	4	5	6
7	8	9	10	11	12	13
14	15	16	17	18	19	20
21	22	23	24	25	26	27
28	29	30	31			

1 Look at the calendar and answer the following:

What day is the 1st of December? _____

What day is the 15th of December? _____

What day is the 24th of December? _____

What day is the 12th of December? _____

2 Answer these questions:

How many days are there in December? _____

How many weeks are there in December? _____

How many days are there in a week? _____

When is the school closing in December? _____

What happens on the 25th of December? _____

What happens on the 31st of December? _____

What day comes after the 31st of December? _____

ENG NUM G2 BK2_BODY.indb 112 2014/07/03 10:36 PM

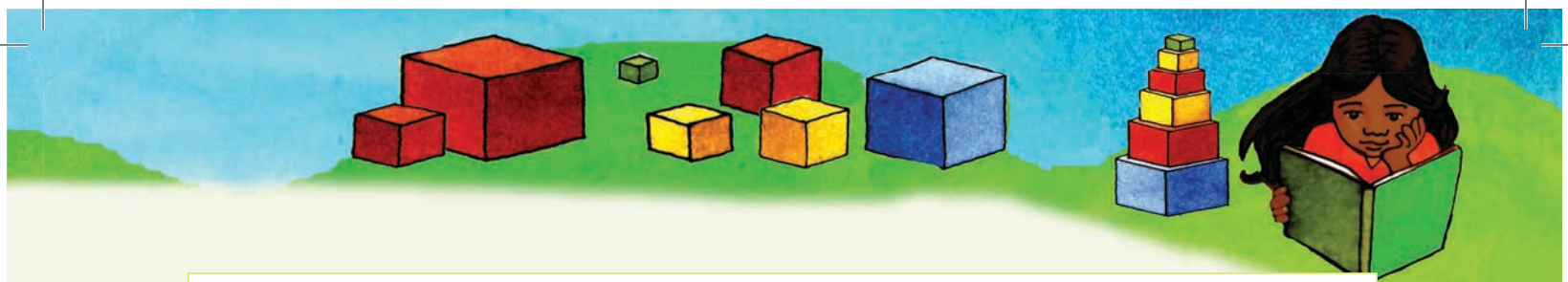

Colour all the odd numbers yellow on the calendar.

What do you notice? _____

Colour all the even numbers red on the calendar.

What do you notice? _____

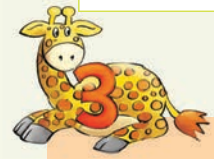

Complete this calendar. Fill in the year and the dates.

April ____

Sun	Mon	Tues	Wed	Thu	Fri	Sat

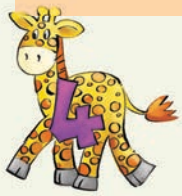

What date and day is it?

	Date	Day

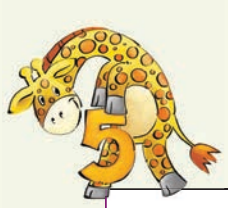

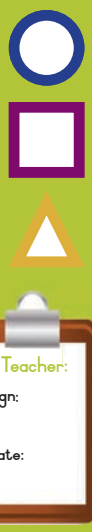

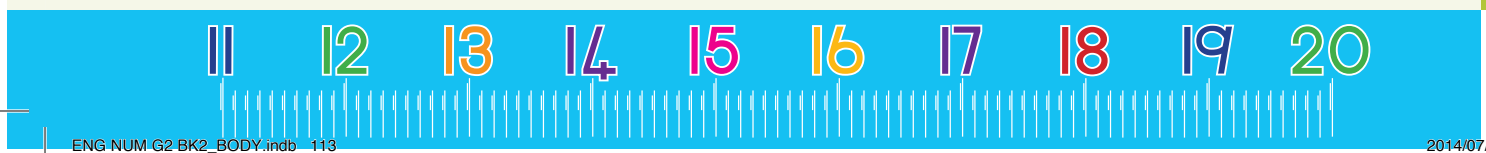

How many days is it from:

	to		
	to		
	to		
	to		

ENG NUM G2 BK2_BODY.indb 113 2014/07/03 10:36 PM

Date:

More number patterns

Term 4

1 Explain the pattern on each board.

101	102	103	104	105	106	107	108	109	110
111	112	113	114	115	116	117	118	119	120
121	122	123	124	125	126	127	128	129	130
131	132	133	134	135	136	137	138	139	140
141	142	143	144	145	146	147	148	149	150

151	152	153	154	155	156	157	158	159	160
161	162	163	164	165	166	167	168	169	170
171	172	173	174	175	176	177	178	179	180
181	182	183	184	185	186	187	188	189	190
191	192	193	194	195	196	197	198	199	200

2 Complete the pattern.

1	2	3	4	5	6	7	8	9	10
11	12	13	14	15	16	17	18	19	20
21	22	23	24	25	26	27	28	29	30
31	32	33	34	35	36	37	38	39	40
41	42	43	44	45	46	47	48	49	50
51	52	53	54	55	56	57	58	59	60
61	62	63	64	65	66	67	68	69	70
71	72	73	74	75	76	77	78	79	80
81	82	83	84	85	86	87	88	89	90
91	92	93	94	95	96	97	98	99	100
101	102	103	104	105	106	107	108	109	110
111	112	113	114	115	116	117	118	119	120
121	122	123	124	125	126	127	128	129	130
131	132	133	134	135	136	137	138	139	140
141	142	143	144	145	146	147	148	149	150
151	152	153	154	155	156	157	158	159	160
161	162	163	164	165	166	167	168	169	170
171	172	173	174	175	176	177	178	179	180
181	182	183	184	185	186	187	188	189	190
191	192	193	194	195	196	197	198	199	200

ENG NUM G2 BK2_BODY.indb 114 2014/07/03 10:36 PM

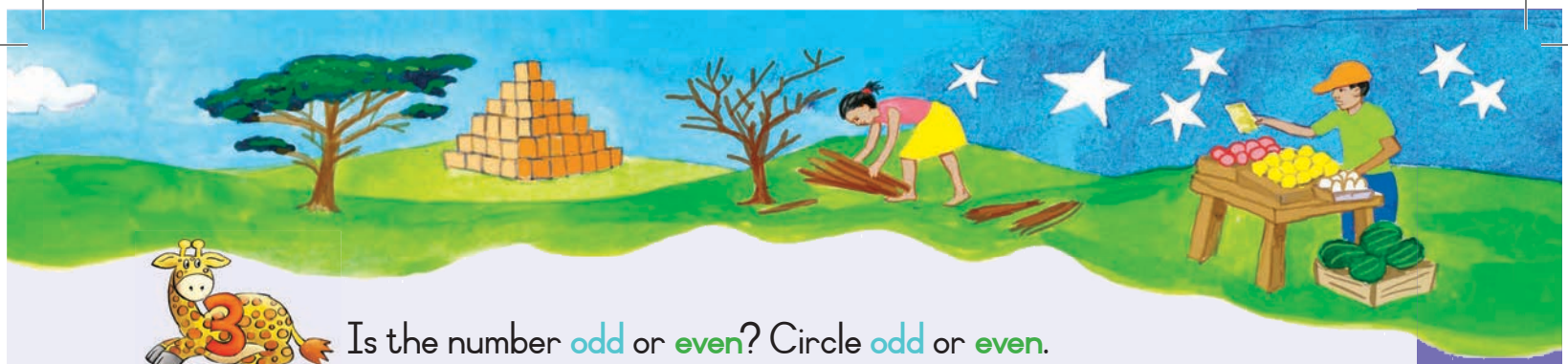

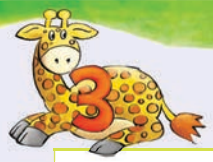

Is the number odd or even? Circle odd or even.

4 odd even	19 odd even	21 odd even
26 odd even	20 odd even	18 odd even

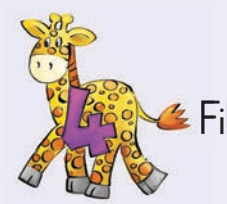

Fill in the missing number to complete the repeated pattern.

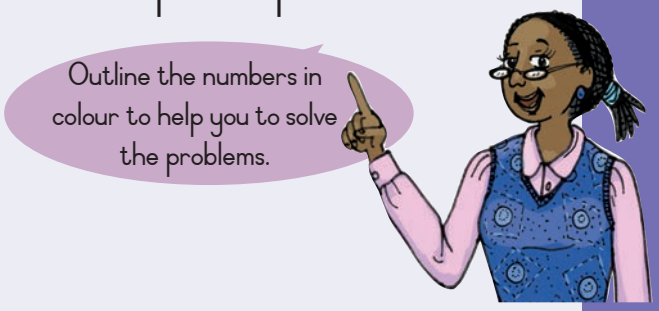

33, 39, 33, ☐, 33, 39, 33, 39

96, 74, 96, 74, 96, 74, 96, ☐

38, 45, 38, 45, ☐, 45

49, 5, 46, 20, 49, 5, ☐, 20, 49, 5, 46, 20, 49, 5, 46

☐, 78, 21, 11, 78, 21, 11, 78, 21, 11

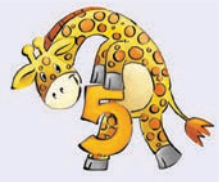

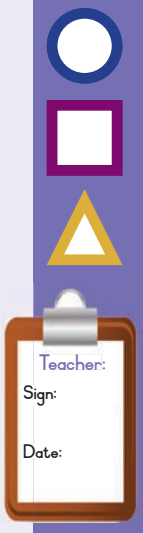

Fill in the missing number to complete the repeated pattern.

55, 21, 19, 63, 55, 21, 19, 63, 55, 21, 19, 63, 55, 21, 19, ☐

18, 28, 36, 18, 28, 36, 18, 28, 36, 18, 28, 36, 18, ☐

11, 76, 11, 76, 11, 76, 11, 76, ☐

60, 91, 94, 60, 91, 94, 60, 91, 94, 60, ☐

28, 47, 78, 28, 47, 78, 28, 47, 78, 28, 47, 78, 28, ☐

11 12 13 14 15 16 17 18 19 20

ENG NUM G2 BK2_BODY.indb 115 2014/07/03 10:36 PM

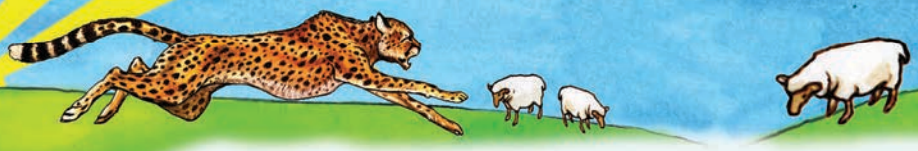

Date:

Equal sharing leading to fractions

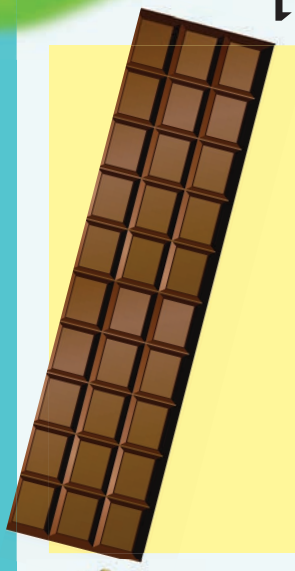

Share the chocolate slab saying how many blocks each child will get.

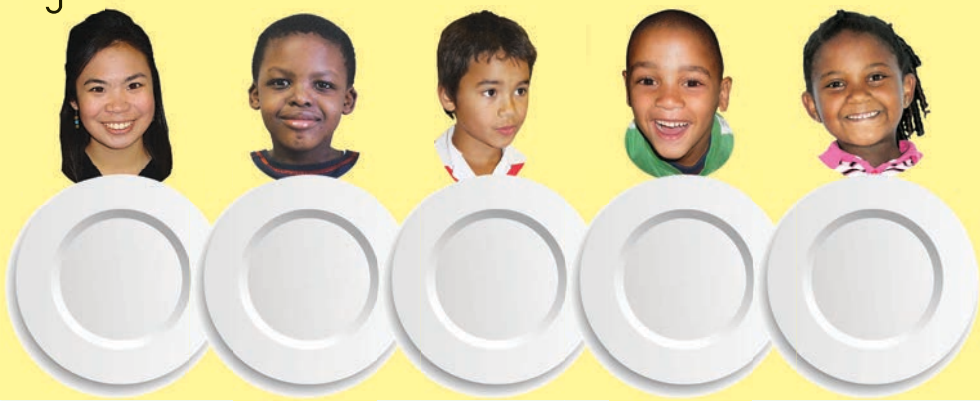

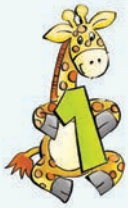

Now share 6 chocolate slabs among 3 children.

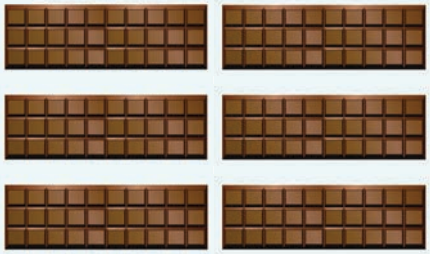

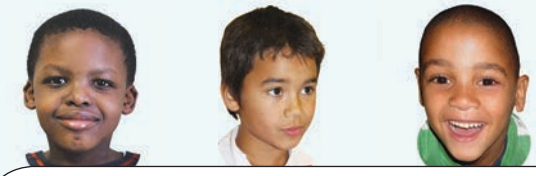

Show your answer by making a drawing below.

Each child gets one third of the chocolate.

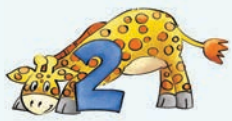

You have 3 cakes. Share it equally among 4 friends.

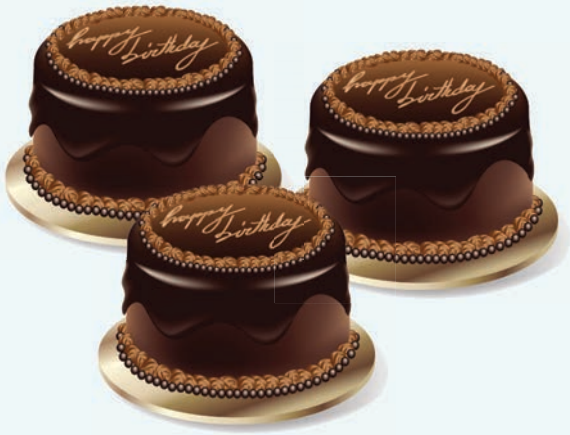

Show your answer by making a drawing below.

Each child gets one _____ of the cakes.

ENG NUM G2 BK2_BODY.indb 116 2014/07/03 10:36 PM

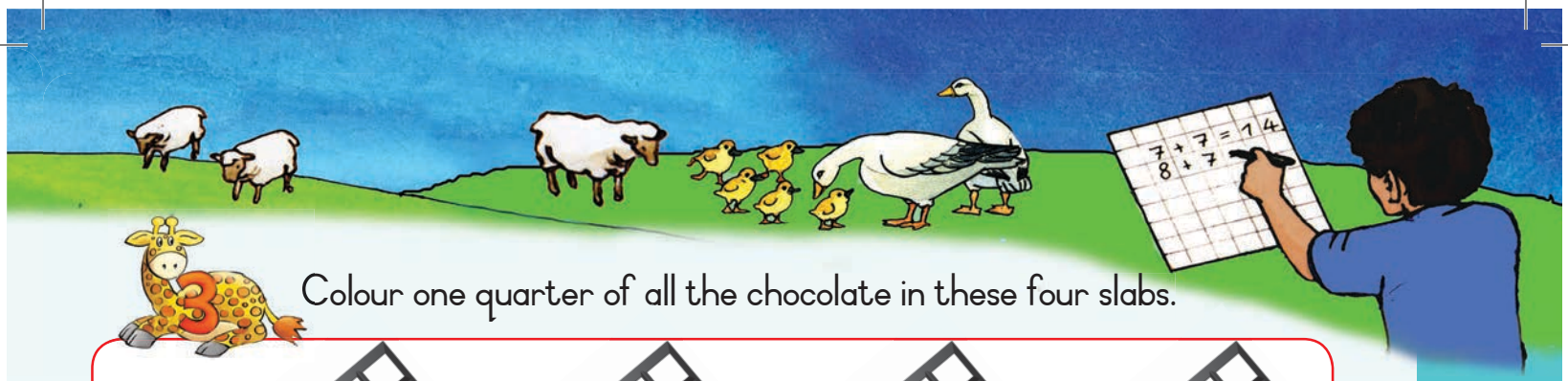

3 Colour one quarter of all the chocolate in these four slabs.

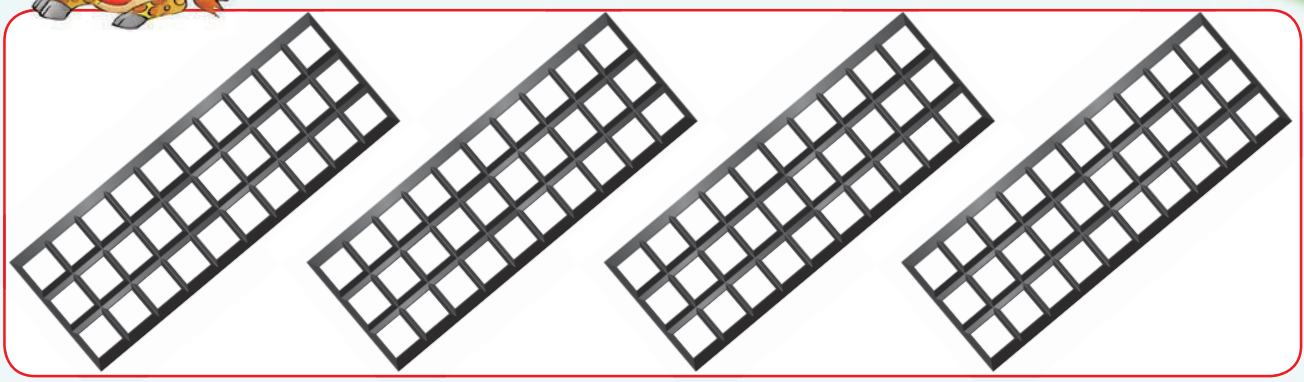

How many blocks of chocolate is one quarter? _____

How many blocks of chocolate is one fifth? _____

4 Show one half of the following.

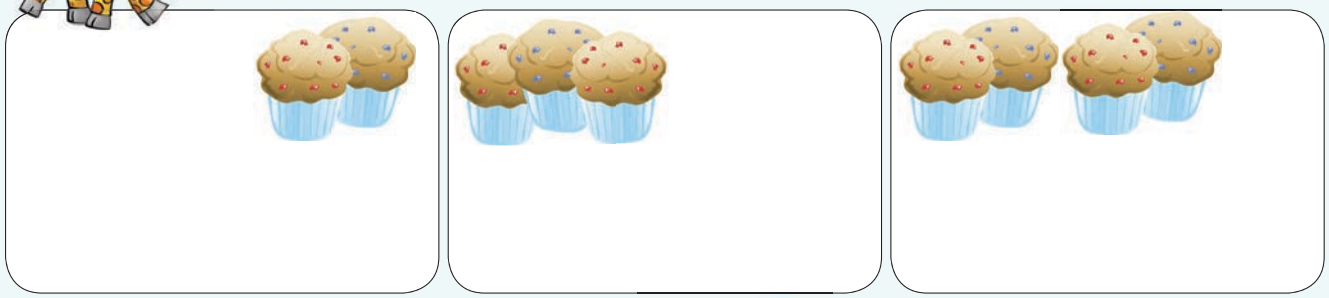

5 Show one third of the sweets.

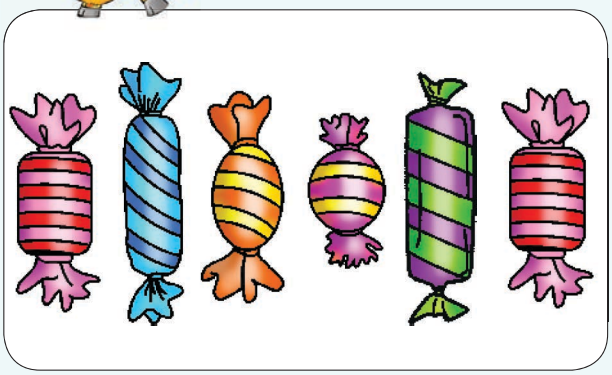

6 Show one sixth of the sweets.

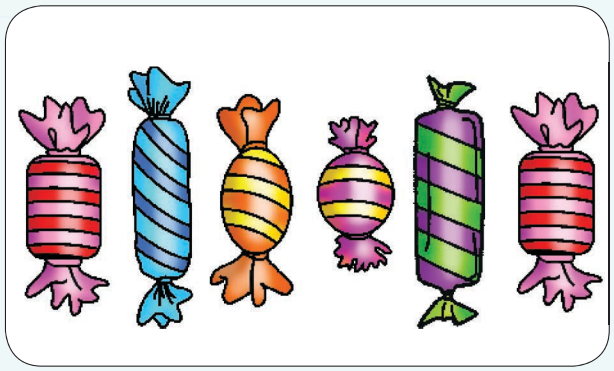

Teacher:
Sign:
Date:

Share 11 chocolate bars among four friends so that they all get the same amount of chocolate and there is nothing left over.

11 12 13 14 15 16 17 18 19 20

ENG NUM G2 BK2_BODY.indb 117 2014/07/03 10:36 PM

Length

Date:

Term 4

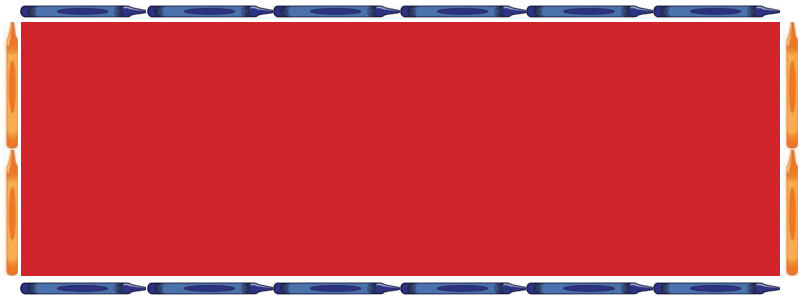

1 Which sides are short and which sides are long?

The long side is _____ crayons.
The short side is _____ crayons.

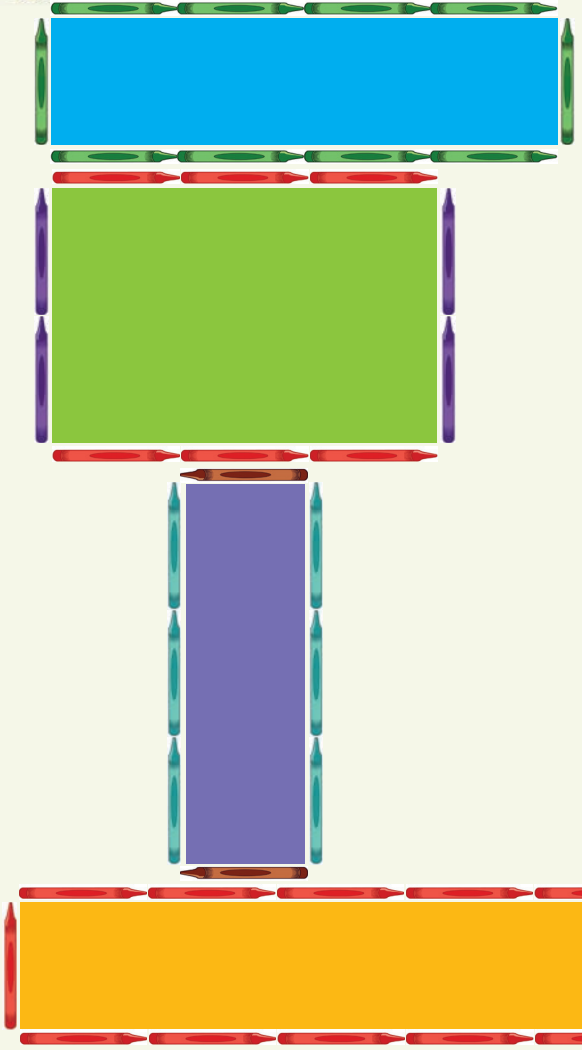

2 Answer the following.

The long side is _____ crayons.
The short side is _____ crayons.

The long side is _____ crayons.
The short side is _____ crayons.

The long side is _____ crayons.
The short side is _____ crayons.

The long side is _____ crayons.
The short side is _____ crayons.

ENG NUM G2 BK2_BODY.indb 118 2014/07/03 10:36 PM

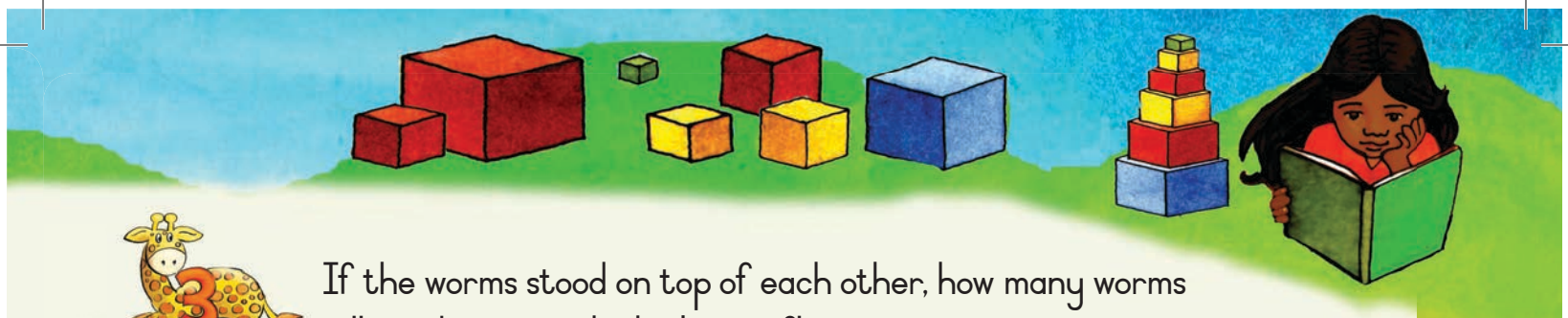

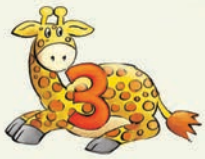

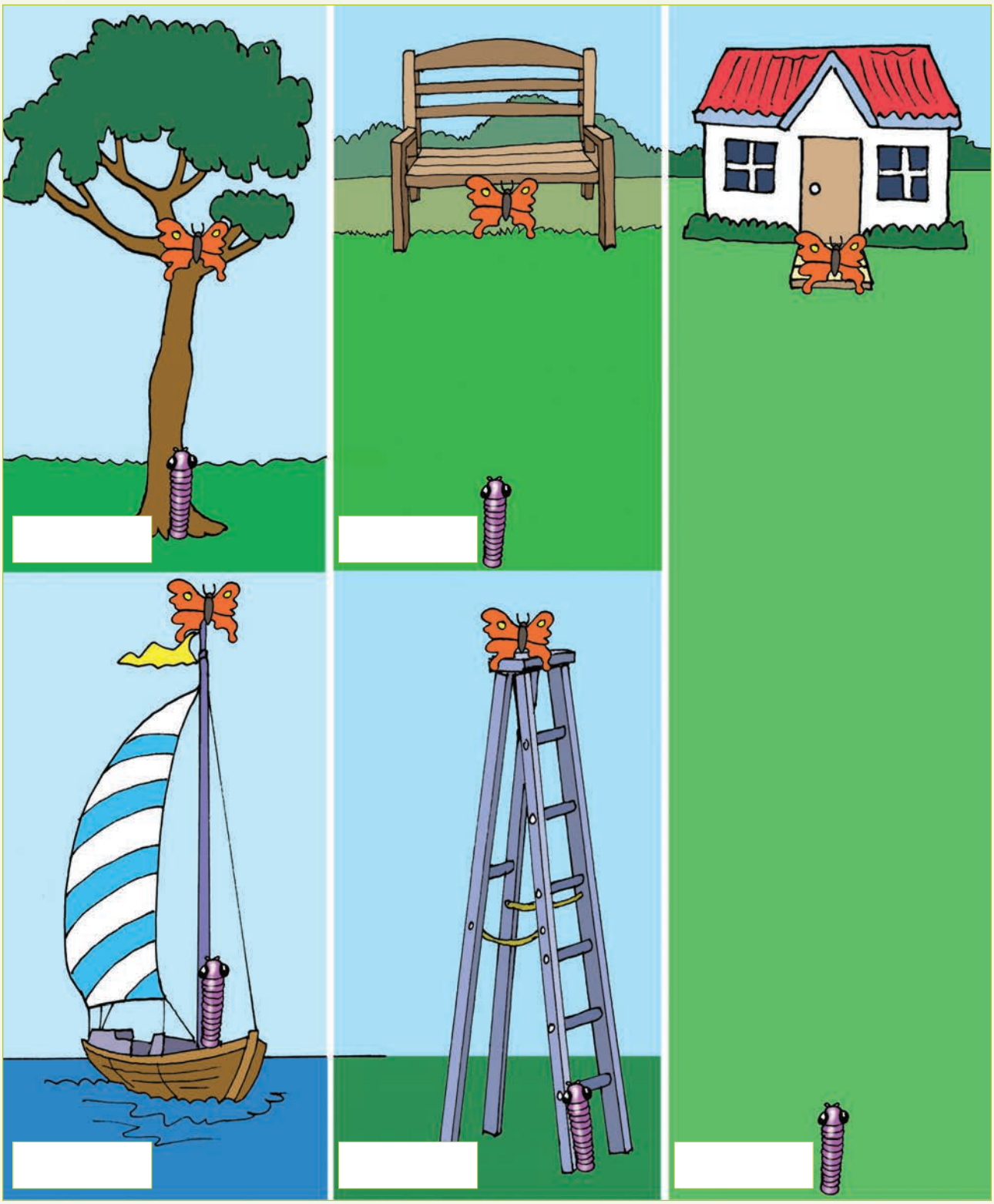

If the worms stood on top of each other, how many worms will it take to reach the butterfly.

Teacher:

Sign:

Date:

11 12 13 14 15 16 17 18 19 20

ENG NUM G2 BK2_BODY.indb 119 2014/07/03 10:36 PM

Date:

More heavier and lighter

1 What does heavier and lighter mean?

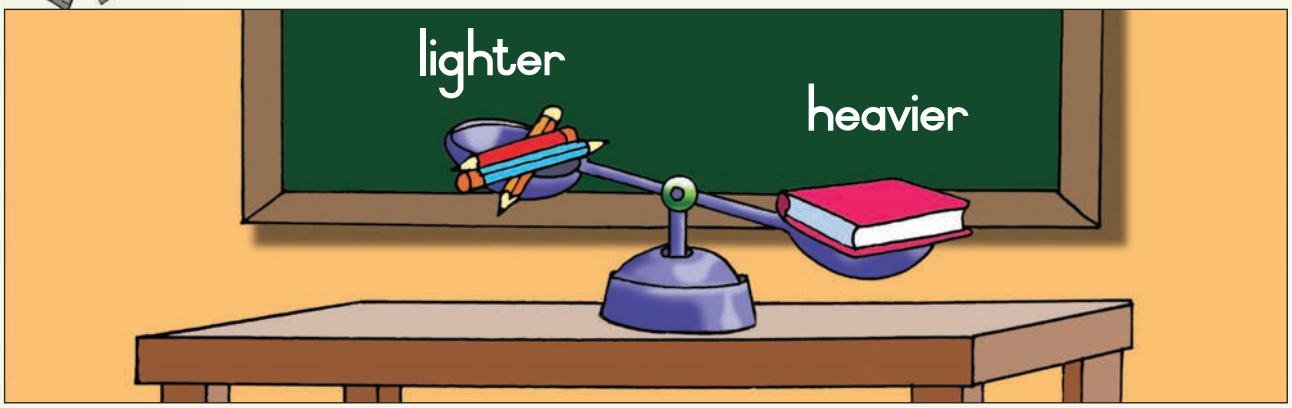

2 Colour the picture or pictures that show things lighter than the one in the green block.

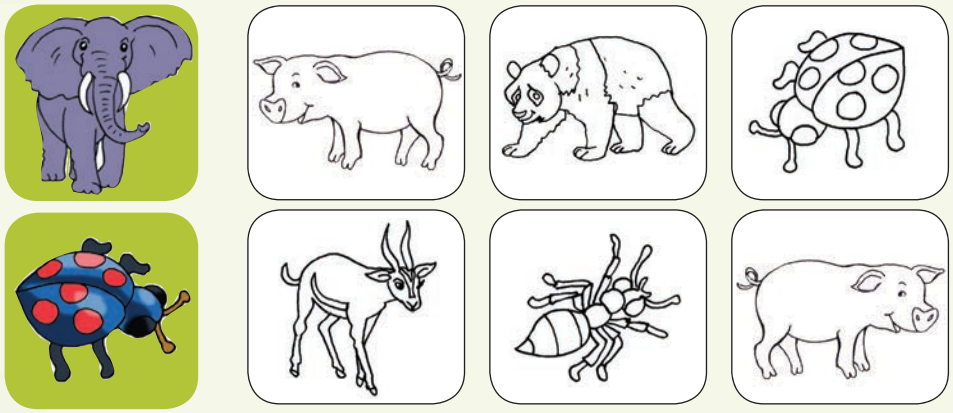

3 Look at the picture. Find 2 pictures of objects that are heavier. Paste them here.

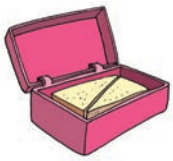

4 Look at the picture. Find 2 pictures of objects that are lighter. Paste them here.

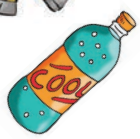

ENG NUM G2 BK2_BODY.indb 120 2014/07/03 10:36 PM

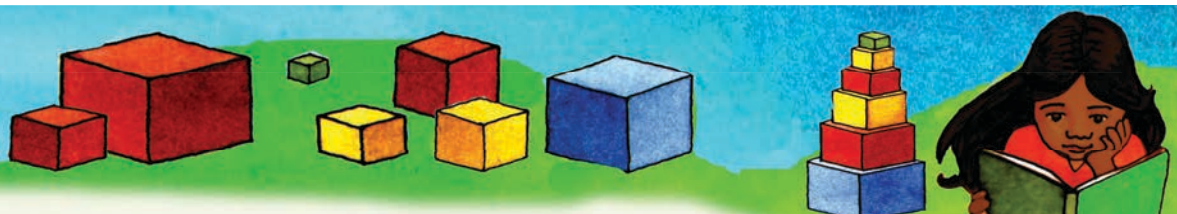

5 Say if the balance scales are equal or not.

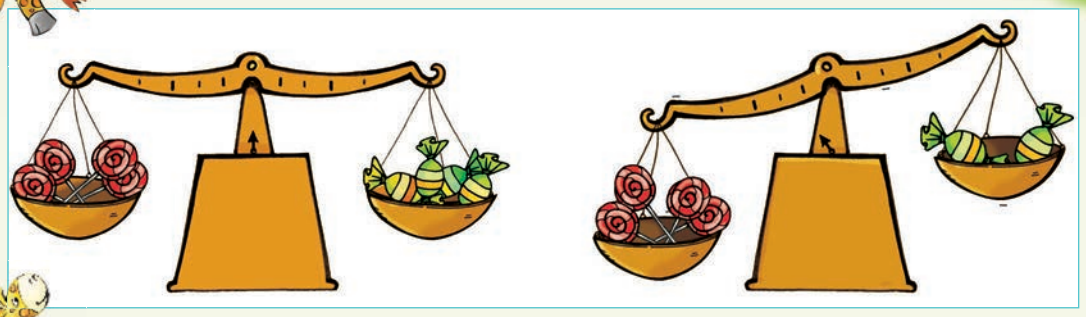

6 Make the balance scales equal. Make a drawing in empty scales.

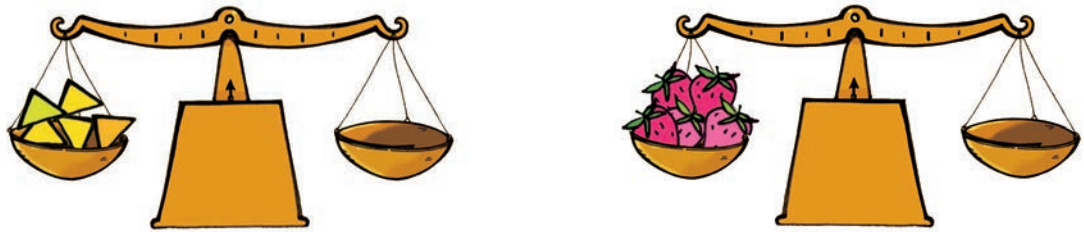

5			

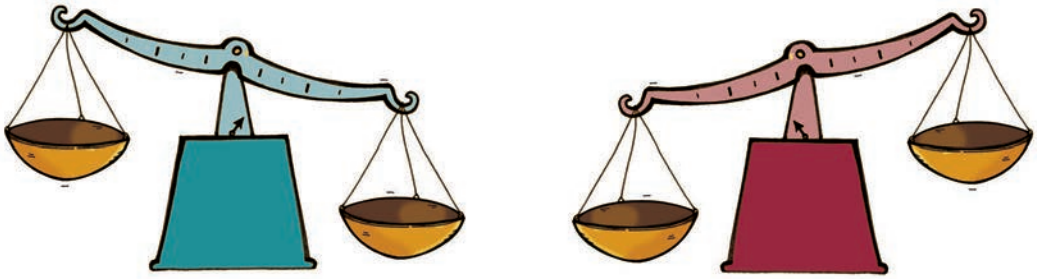

7 Make drawings to make the balance scales true.

8 Add blocks to make the scales balance if 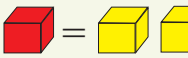 .

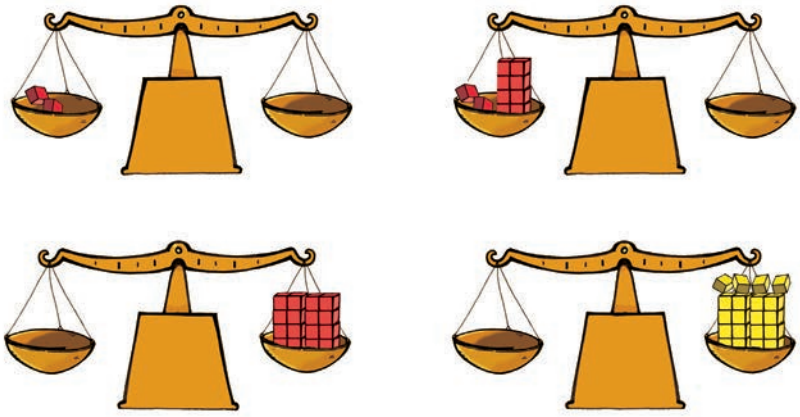

Teacher:
Sign:
Date:

11 12 13 14 15 16 17 18 19 20

ENG NUM G2 BK2_BODY.indb 121 2014/07/03 10:37 PM

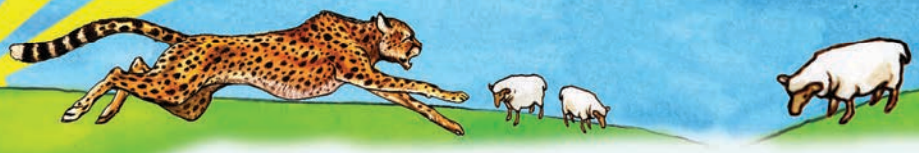

Date:

More sharing leading to fractions

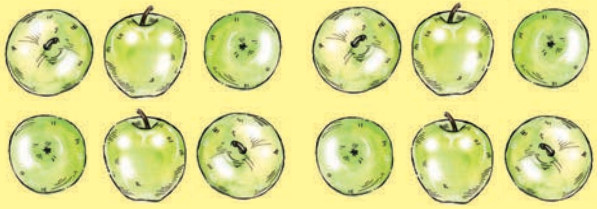

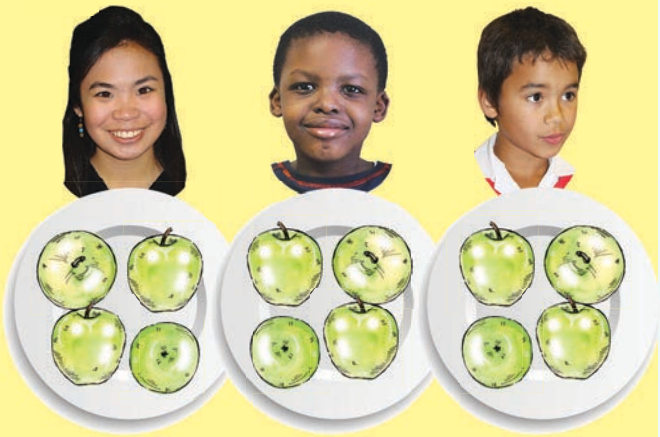

Share these apples between the three friends.

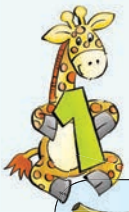

How many apples did each get? Four.
What fractions of all the apples did each get? One third.

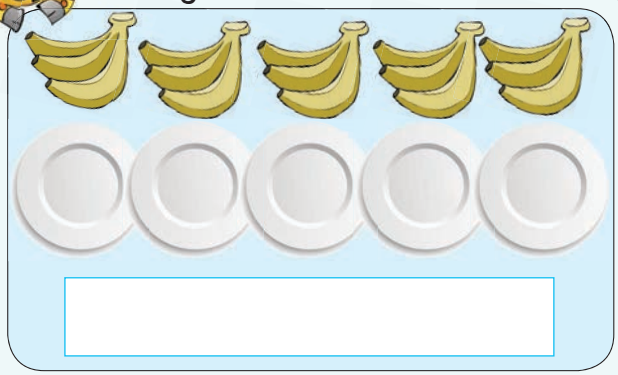

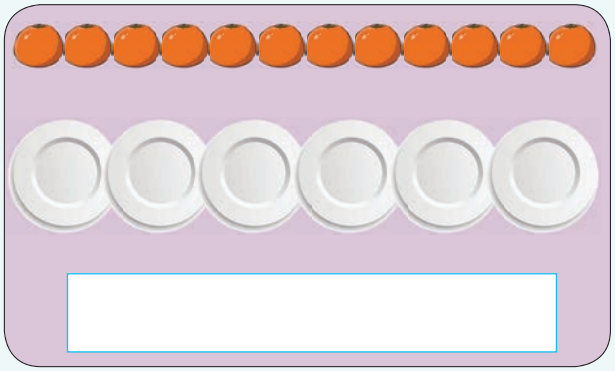

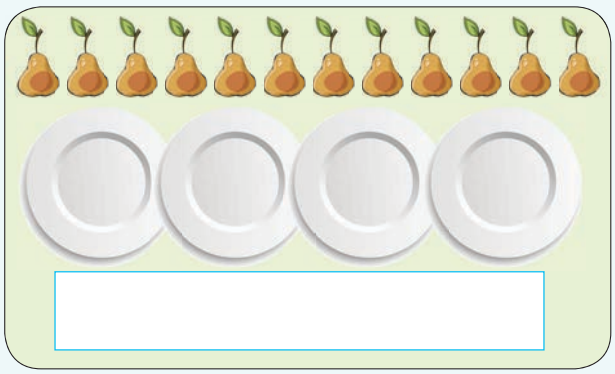

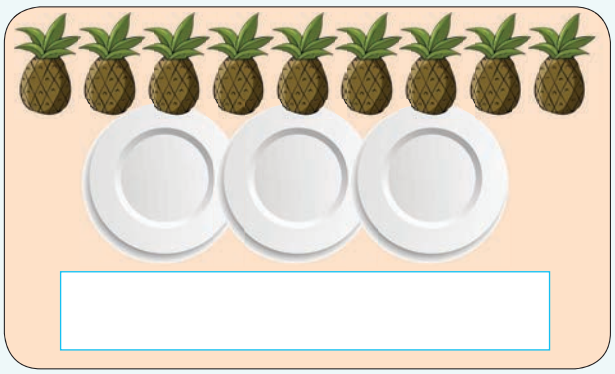

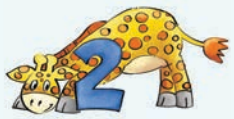

Look at the example above and complete the following.

- Share the fruit among the different numbers of friends.
- Say what fraction each friend gets.

Grandmother gives Kiki 12 oranges. Kiki makes juice with one third of the oranges. How many oranges did she use?

ENG NUM G2 BK2_BODY.indb 122 2014/07/03 10:37 PM

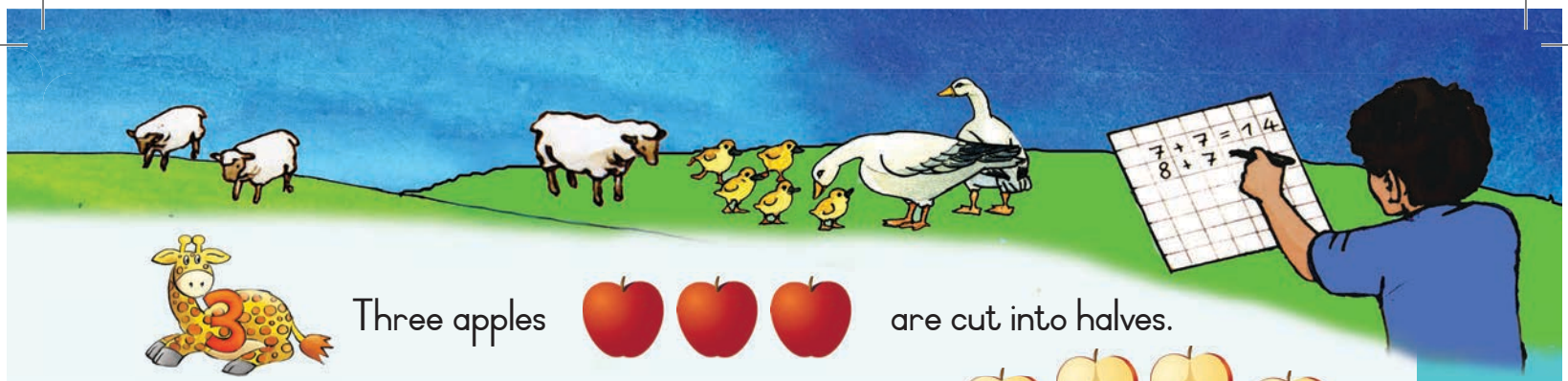

Three apples are cut into halves.

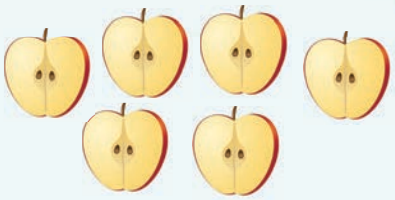

How many children can each get a half? _____

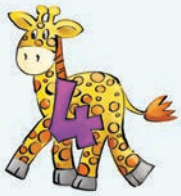

Four oranges 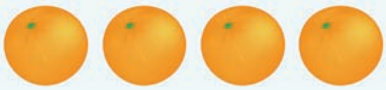 are cut into thirds.

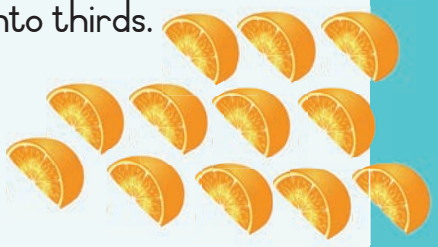

How many children can each get one third? _____

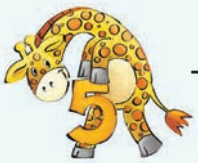

Two watermelons 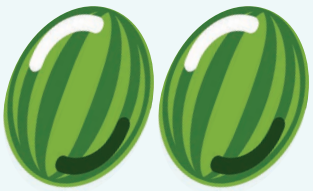 are cut into sixths.

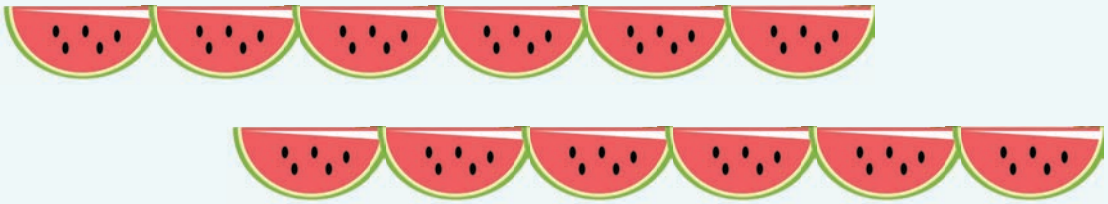

How many children can each get one sixth? _____

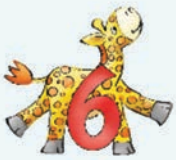

A netball coach gives half an orange to each player.
There are 14 players. How many oranges does she need?

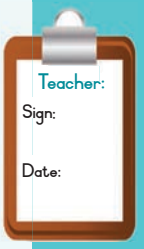

ENG NUM G2 BK2_BODY.indb 123 2014/07/03 10:37 PM

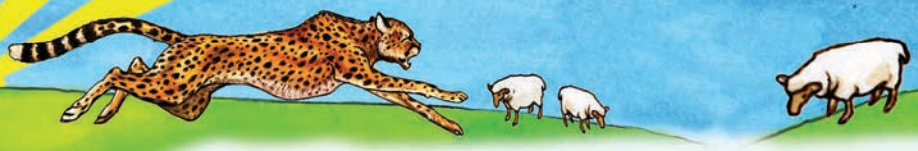

Date:

Fractions

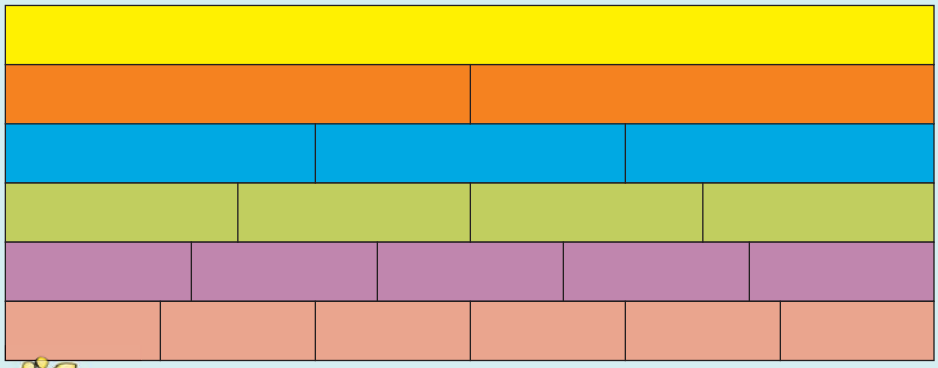

What does each strip mean? The words on the right may help you. Match the word with the strip.

- one third
- one fifth
- one half
- one sixth
- one quarter

1 Complete the following.

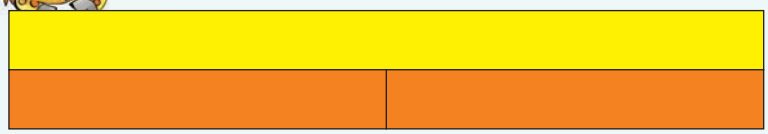

2 halves are the same as _____ whole.

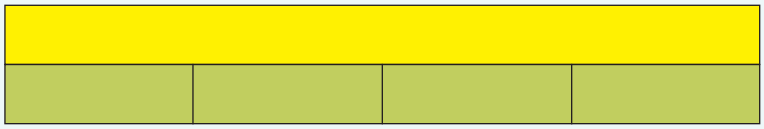

4 quarters are the same as _____ whole.

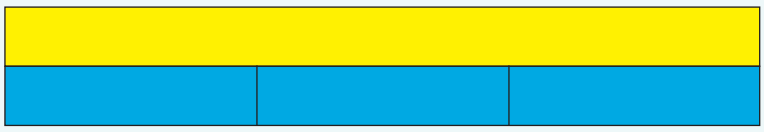

3 thirds are the same as _____ whole.

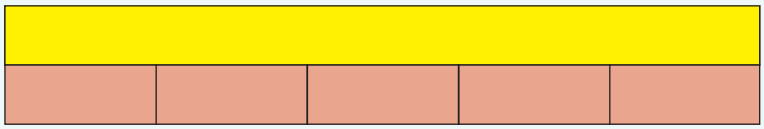

5 fifths are the same as _____ whole.

2 Colour one part of each of the following. What do you notice?

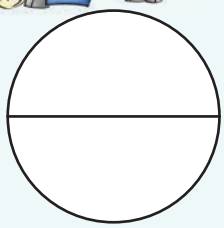

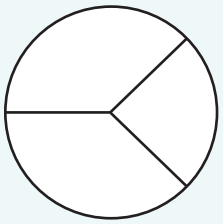

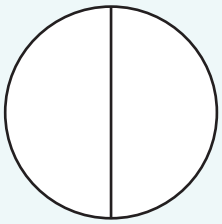

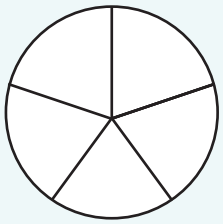

ENG NUM G2 BK2_BODY.indb 124 2014/07/03 10:38 PM

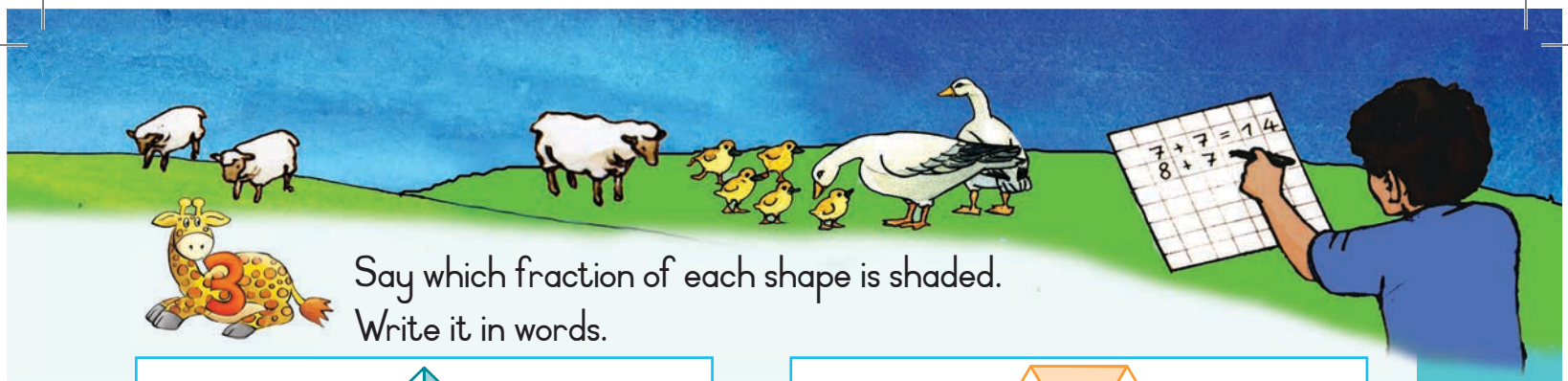

3 Say which fraction of each shape is shaded. Write it in words.

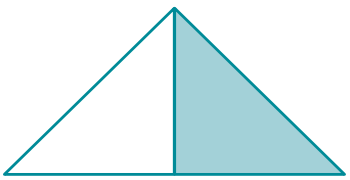

one half

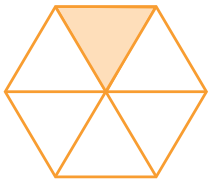

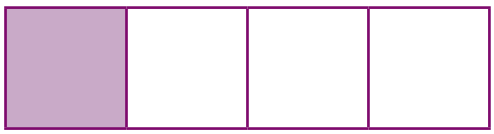

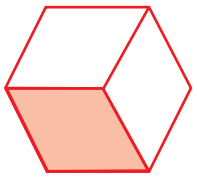

4 Draw shapes to show the following. Use squares, rectangles and circles.

one third

one half

one quarter

one fifth

Ask your mother or guardian what will she buy:

- one half of:
- one third of:
- one quarter of:
- one sixth of:

Teacher:
Sign:
Date:

11 12 13 14 15 16 17 18 19 20

ENG NUM G2 BK2_BODY.indb 125 2014/07/03 10:38 PM

More fractions

Date:

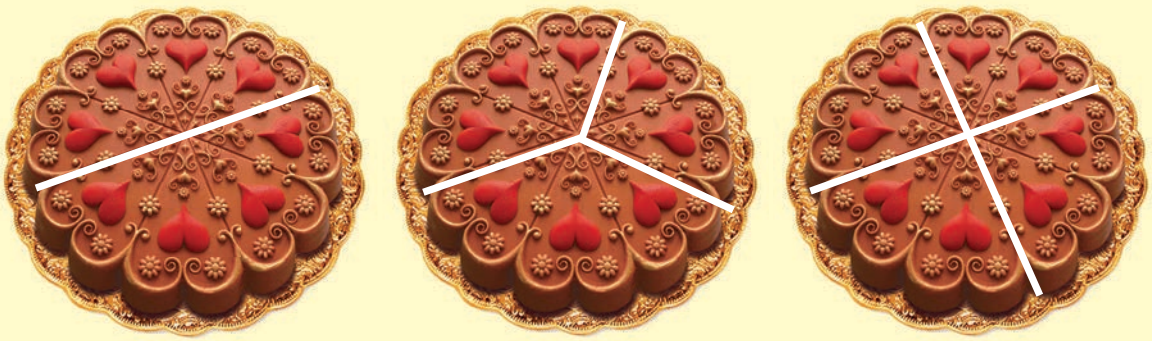

From which cake will you prefer a slice. Why?

1 Your friend asks you to divide three pizzas into equal slices.
Make a drawing to show each.

Halves	Thirds	Quarters

2 Tick the correct answer.

You and your friend ate two halves of the pizza. How much did you eat?

- One half of the pizza or ☐
- One whole pizza? ☐

Thabo, Sipho and John ate three thirds of the pizza. How much did they eat?

- One third of the pizza or ☐
- One whole pizza? ☐

Lindy, Susan, Lerato and Palesa ate one whole pizza. How much did they eat?

- One quarter or ☐
- Four quarters? ☐

Answer the following questions:

- If I divide a pizza into fifths how many fifths should we eat to eat the whole pizza? _____
- If I divide a cake into sixths how many sixths should we eat to eat the whole cake? _____

ENG NUM G2 BK2_BODY.indb 126 2014/07/03 10:38 PM

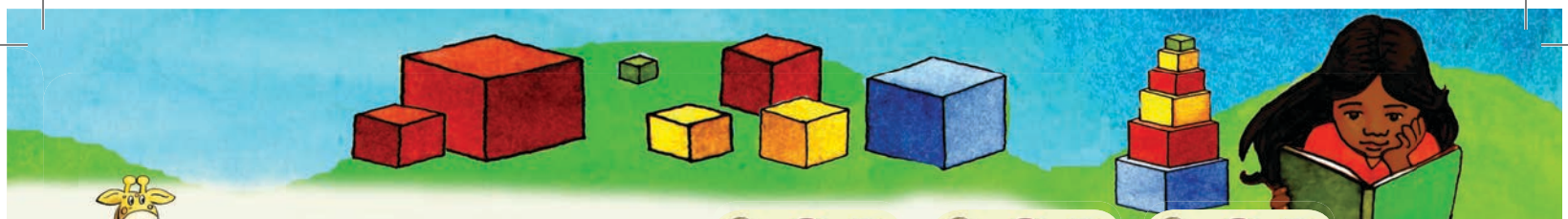

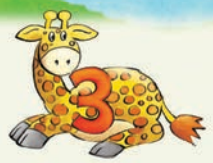

Each group of friends get a small packet of jelly tots.

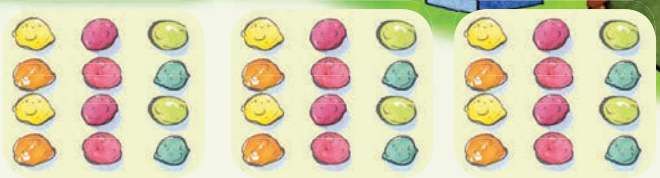

Group	1	2	3
Children in the group	2	3	4
How many jelly tots will each friend get if the jelly tots are shared equally?			
Tick the group that you want to be in. Why?			
How many sweets will the following be? What do you notice?	Two halves	Three thirds	Four quarters

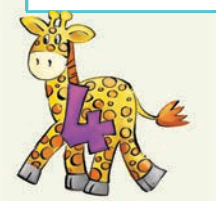

Colour the fractions that are the same as one whole.

three quarter

two quarters

three thirds

two thirds

four fifths

four fourths

three thirds

three fifths

two halves

four quarters

five fifths

two fifths

one quarter

five fifths

What will you prefer four quarters of a chocolate or one whole chocolate? Why?

Teacher:

Sign:

Date:

ENG NUM G2 BK2_BODY.indb 127 2014/07/03 10:38 PM

Date:

Symmetry and shapes

1 Look at the pictures of the shapes. Does the one side of the shape look the same as the other side? Are they symmetrical?

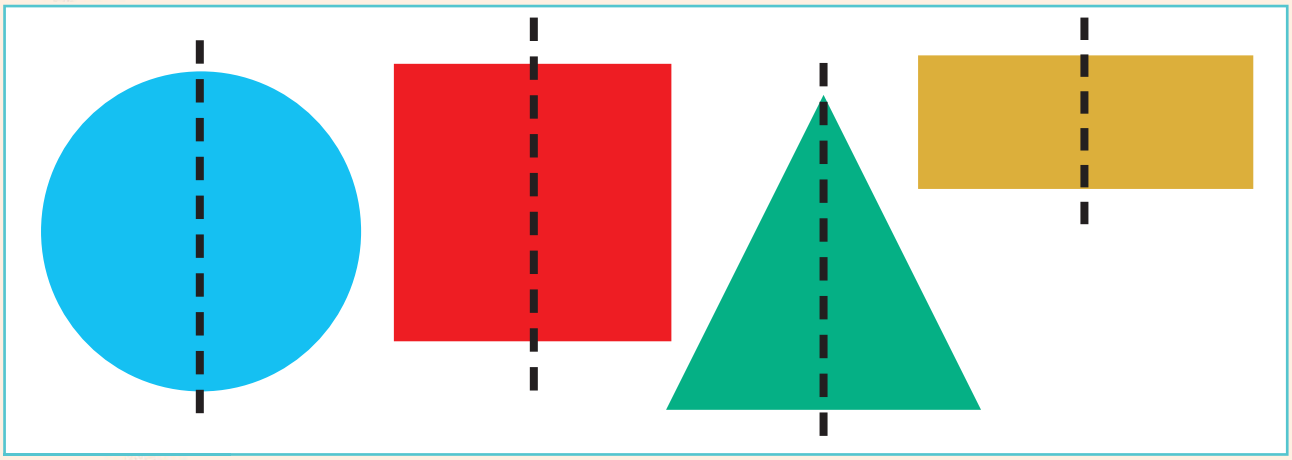

2 Draw a line so the one side of the shape looks the same as the other side.

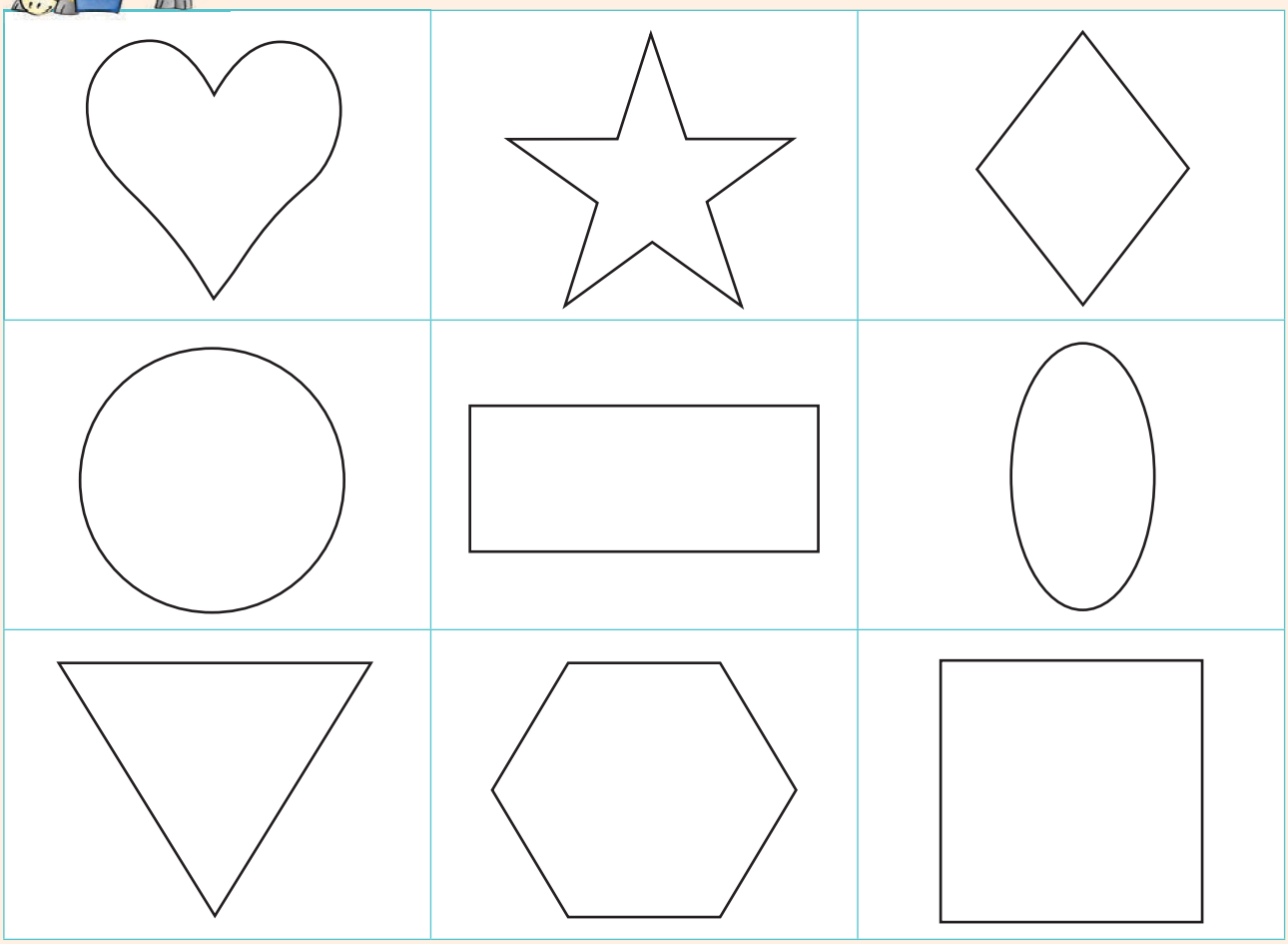

ENG NUM G2 BK2_BODY.indb 128 2014/07/03 10:38 PM

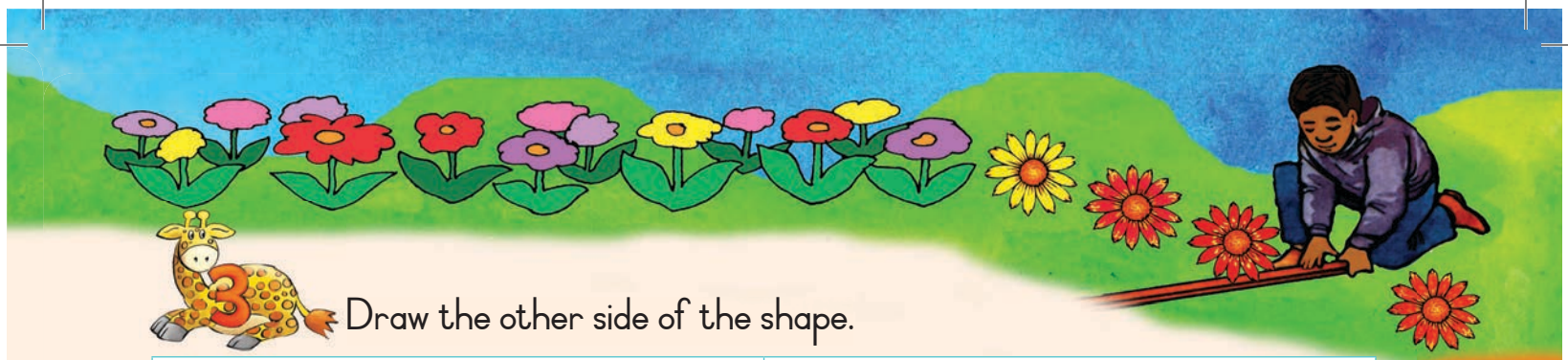

3 Draw the other side of the shape.

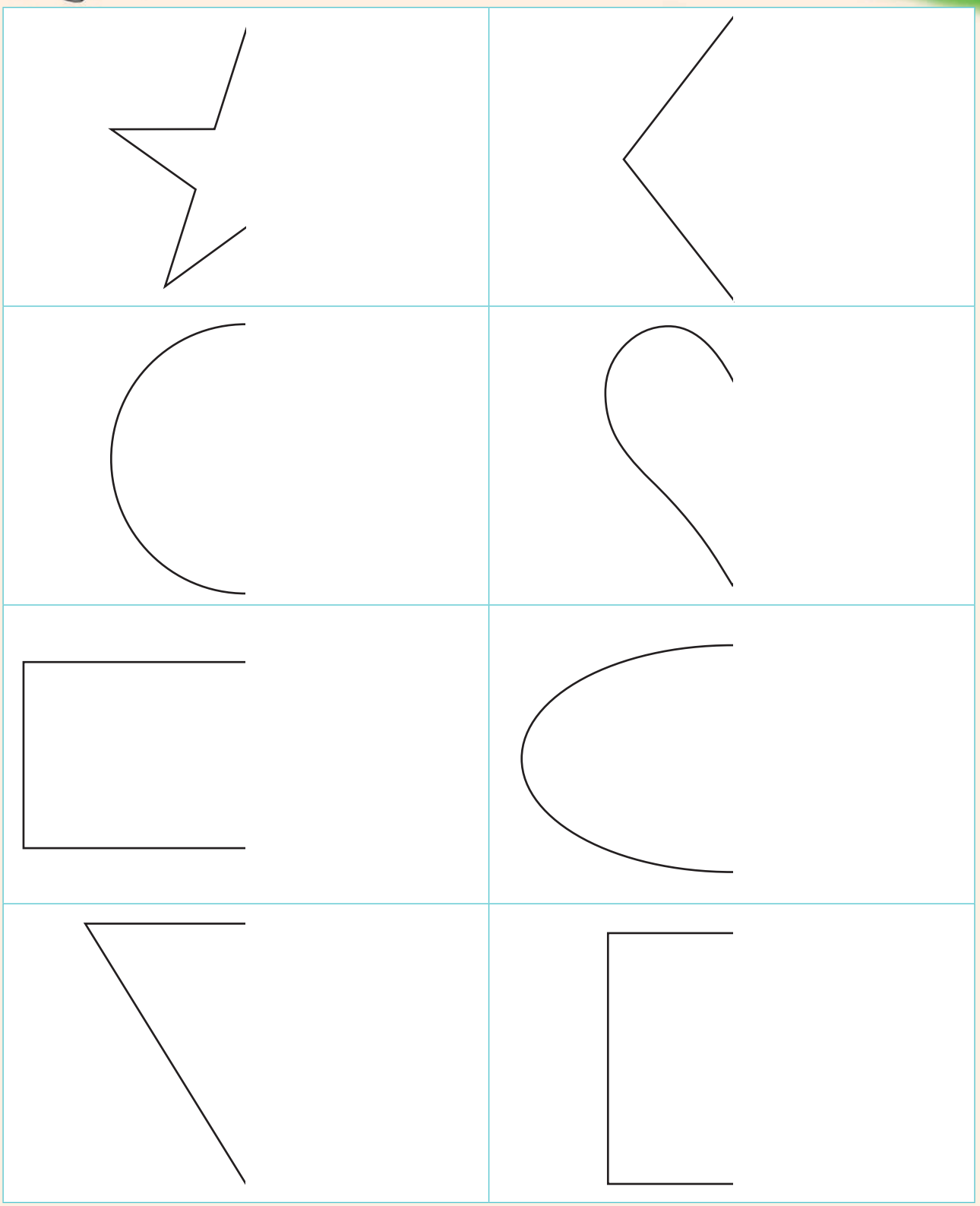

Teacher:

Sign:

Date:

11 12 13 14 15 16 17 18 19 20

ENG NUM G2 BK2_BODY.indb 129 2014/07/03 10:38 PM

125

Arrays and fractions

Date:

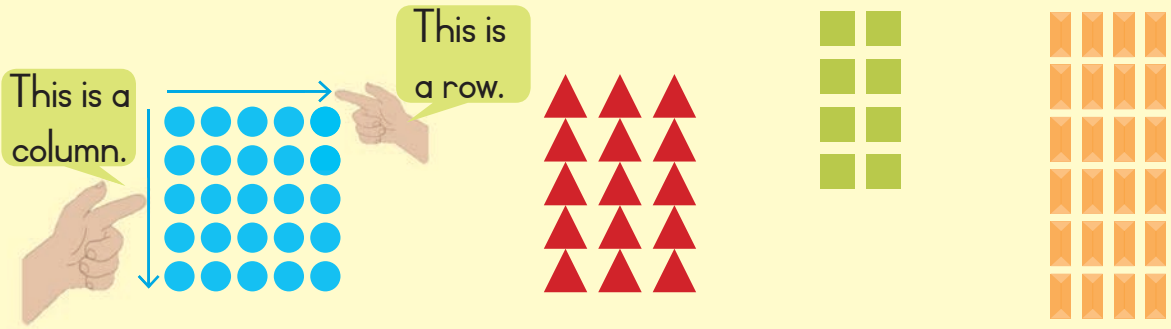

Look at these pictures. How fast can you count the shapes?

How did you use the columns and rows to help you?

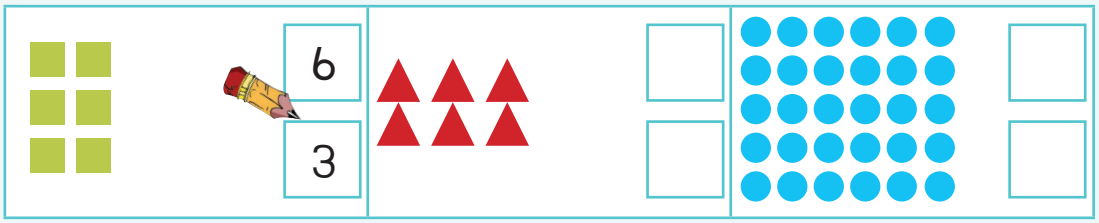

How many shapes are there? What is one **half** of the shapes?

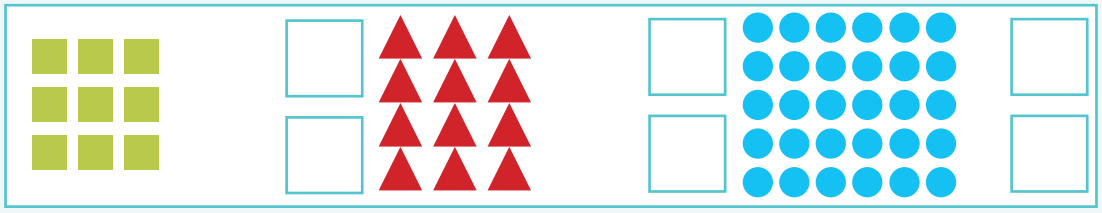

How many shapes are there? What is one **third** of the shapes?

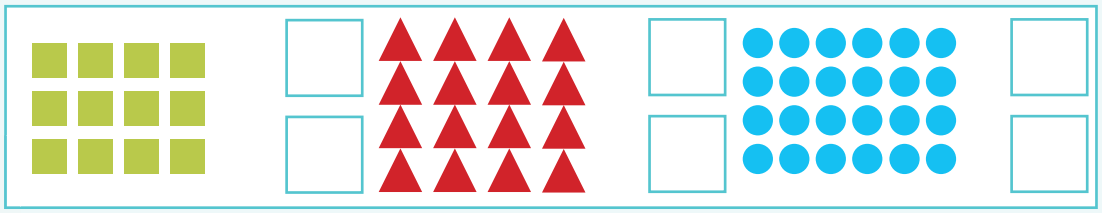

How many shapes are there? What is one **quarter** of the shapes?

How many shapes are there? What is one **fifth** of the shapes?

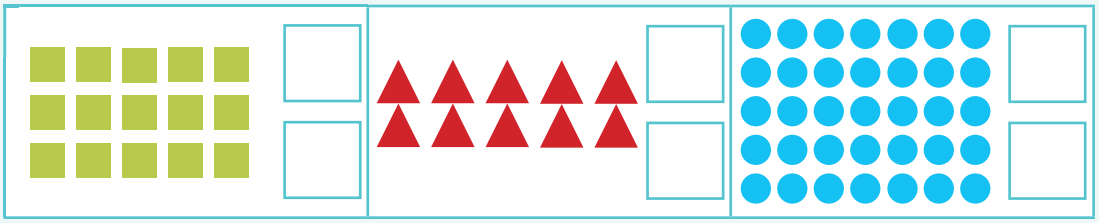

ENG NUM G2 BK2_BODY.indb 130 2014/07/03 10:38 PM

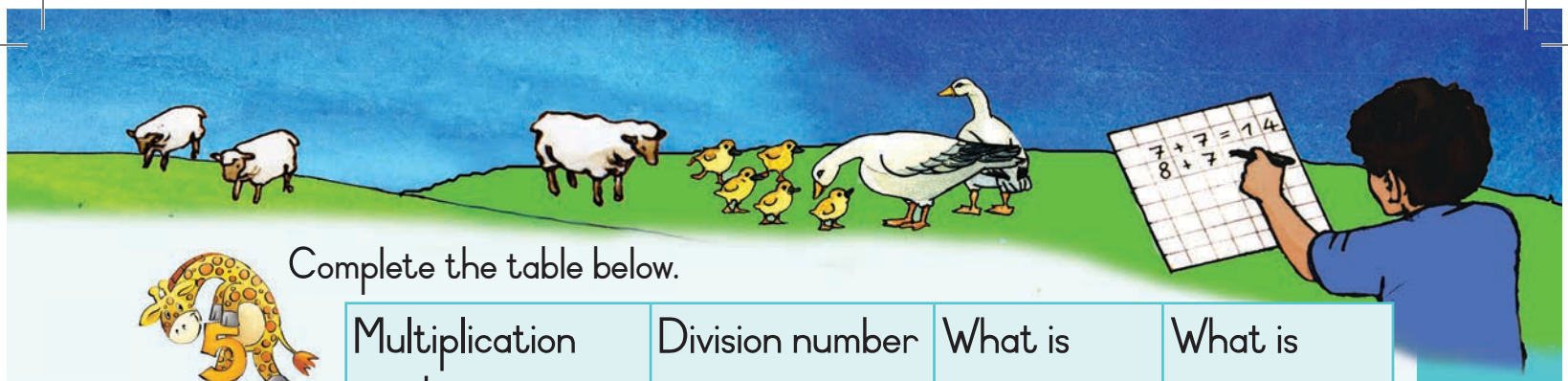

Complete the table below.

	Multiplication number sentence	Division number sentence	What is	What is
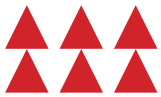	$2 \times 3 = 6$ or $3 \times 2 = 6$	$6 \div 2 = 3$ or $6 \div 3 = 2$	one half of the objects? 3	one third of the objects? 2
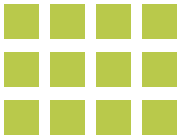			one third of the objects?	one quarter of the objects?
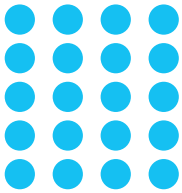			one quarter of the objects?	one fifth of the objects?

Use arrays to show:

One quarter of 12 sweets.	One third of 12 sweets.	One half of 12 sweets

My mother baked 24 cupcakes for each of the following home industries. This is what they ordered. Make use of the cupcake pictures to guide you.

one half strawberry and the rest vanilla	one quarter chocolate and the rest vanilla	one third caramel and the rest vanilla
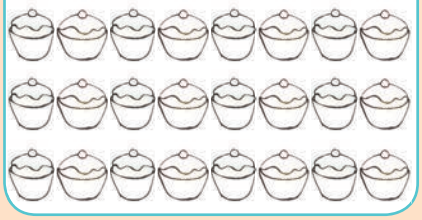	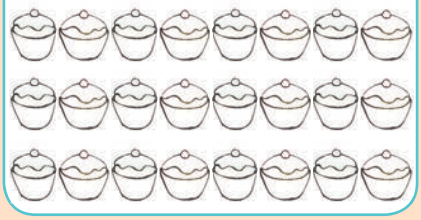	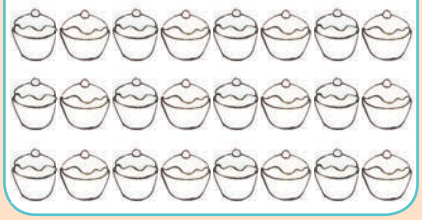

Teacher:
Sign:
Date:

11 12 13 14 15 16 17 18 19 20

ENG NUM G2 BK2_BODY.indb 131 2014/07/03 10:38 PM

126

A fraction of a collection of objects

Date:

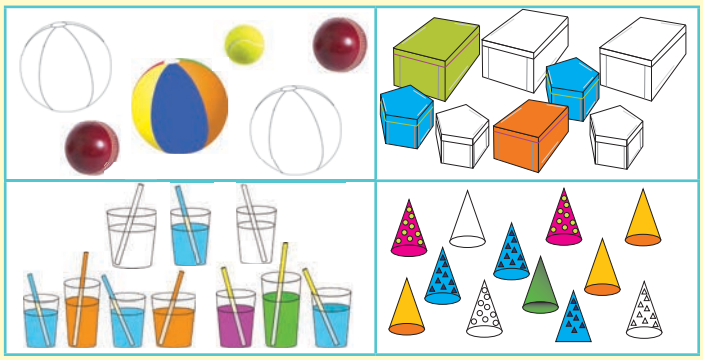

Look at the descriptions and match them with the pictures to show what fraction of the objects are coloured. Talk about it.

- 1 half of a collection of objects
- 1 third of a collection of objects
- 1 quarter of a collection of objects
- 1 fifth of a collection of objects

1 Make your own sentence on the pictures below. You need to add some fraction words to your sentences.

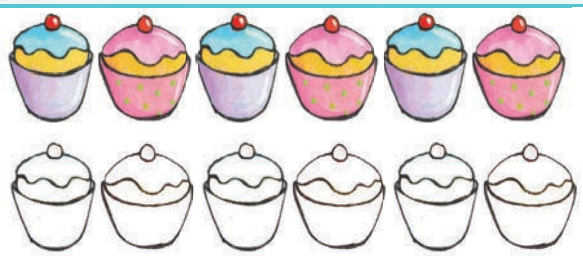

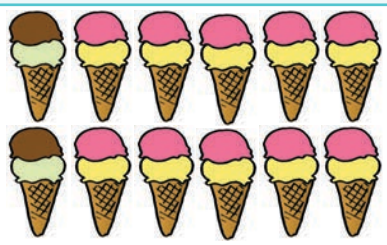

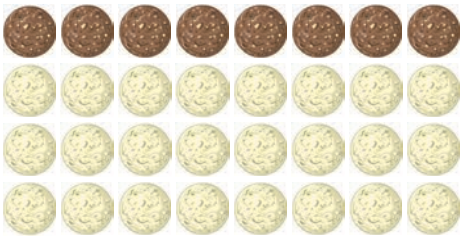

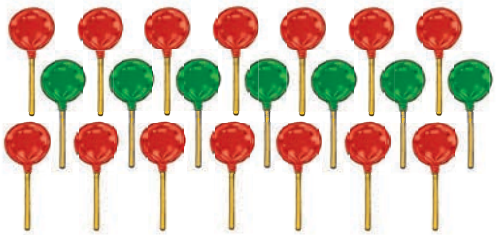

ENG NUM G2 BK2_BODY.indb 132 2014/07/03 10:38 PM

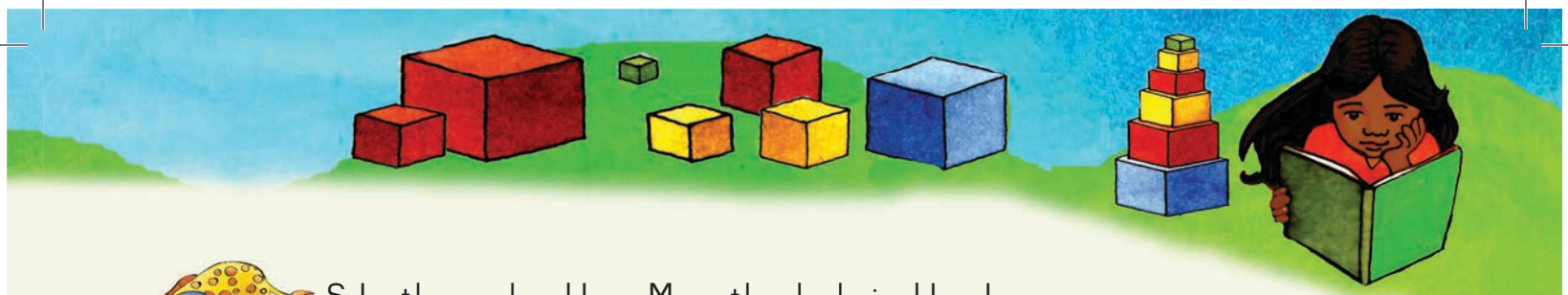

Solve the word problems. My mother had a jumble sale . . .

She had 15 T-shirts. She sold 5. **What fraction did she sell?** Underline the question. What are the key numbers? _____ Draw a picture to show your answer.	She had 18 jerseys. She sold 9. **What fraction did she sell?** Underline the question. What are the key numbers? _____ Draw a picture to show your answer.
She had 12 skits. She sold 3. **What fraction did she sell?** Underline the question. What are the key numbers? _____ Draw a picture to show your answer.	She had 20 jackets. She sold 4. **What fraction did she sell?** Underline the question. What are the key numbers? _____ Draw a picture to show your answer.

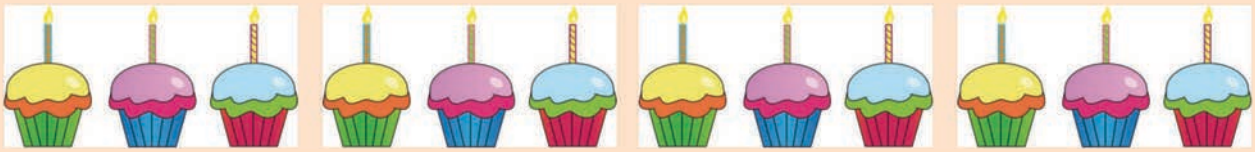

What fraction of the cup cakes has banana icing? Strawberry icing? Bubblegum icing?

Teacher:
Sign:
Date:

11 12 13 14 15 16 17 18 19 20

Eng Gr 2 Num cut-outs.indd 133 2014/07/03 10:43 PM

Date:

Symmetry in patterns

Term 4 – Week 6

1 Look at the pictures of the quilt. What do you notice?

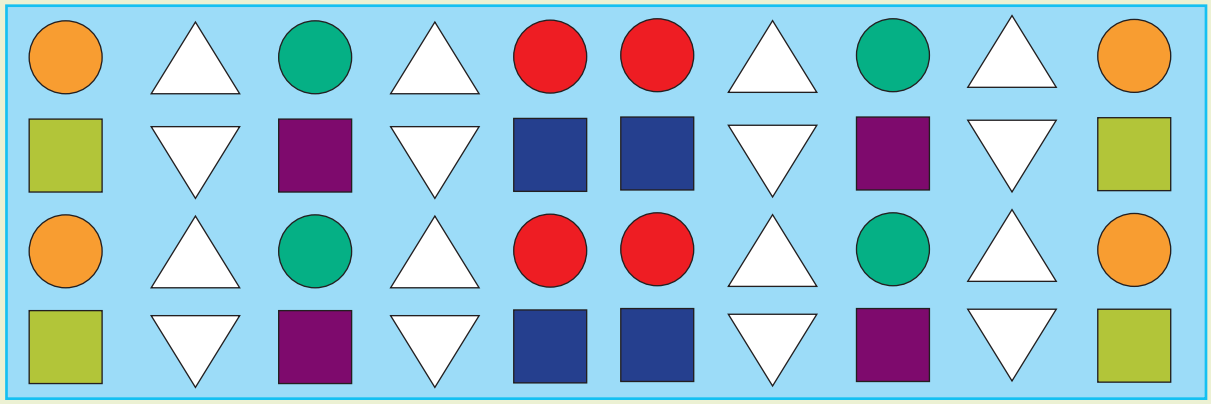

2 Draw lines so the one side of each of these quilts looks the same as the other side.

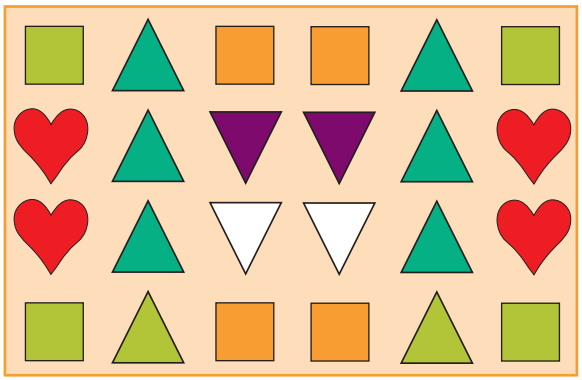

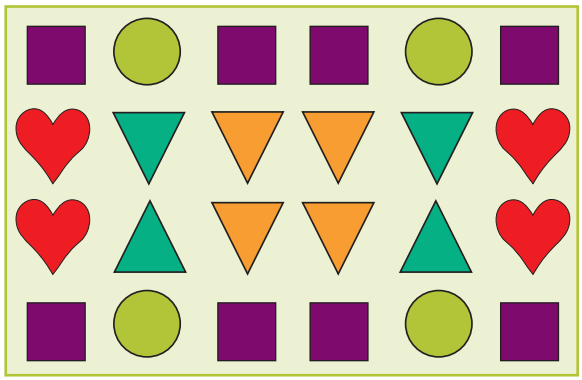

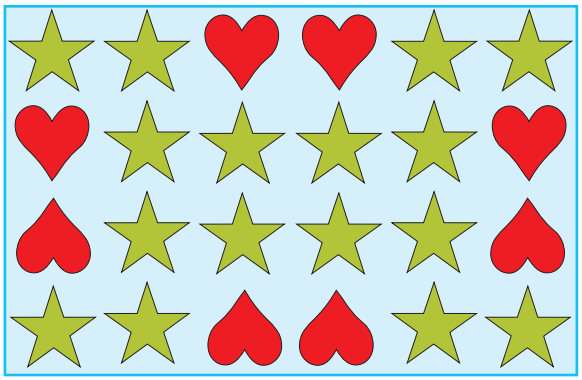

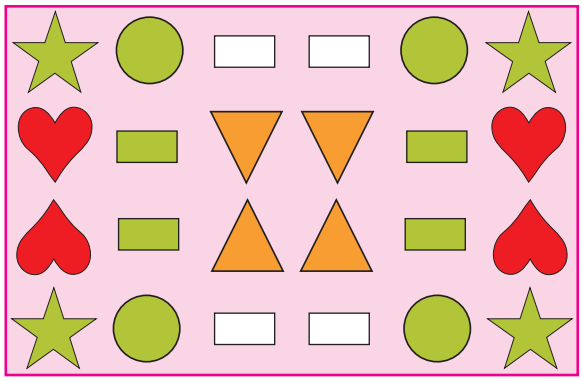

Eng Gr 2 Num cut-outs.indd 134 2014/07/03 10:43 PM

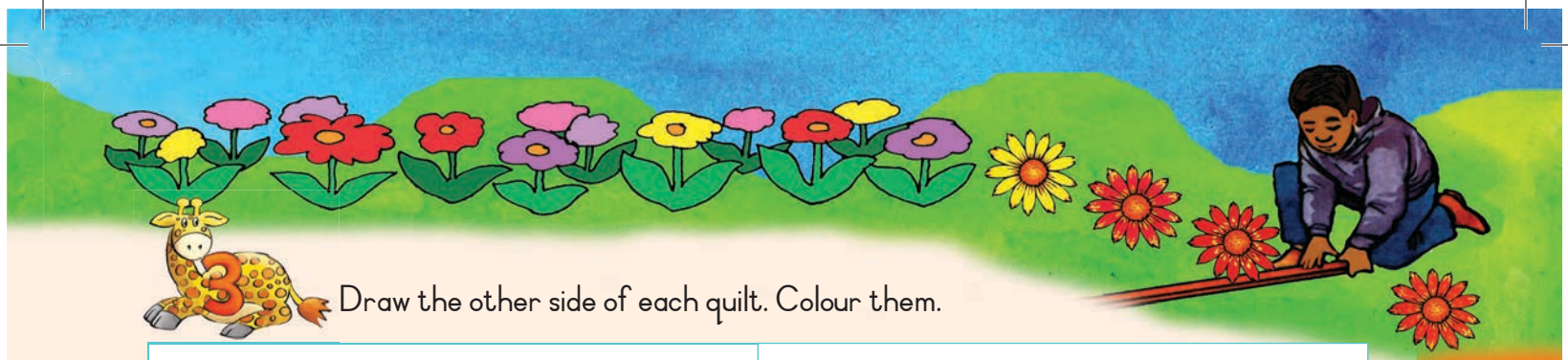

3 Draw the other side of each quilt. Colour them.

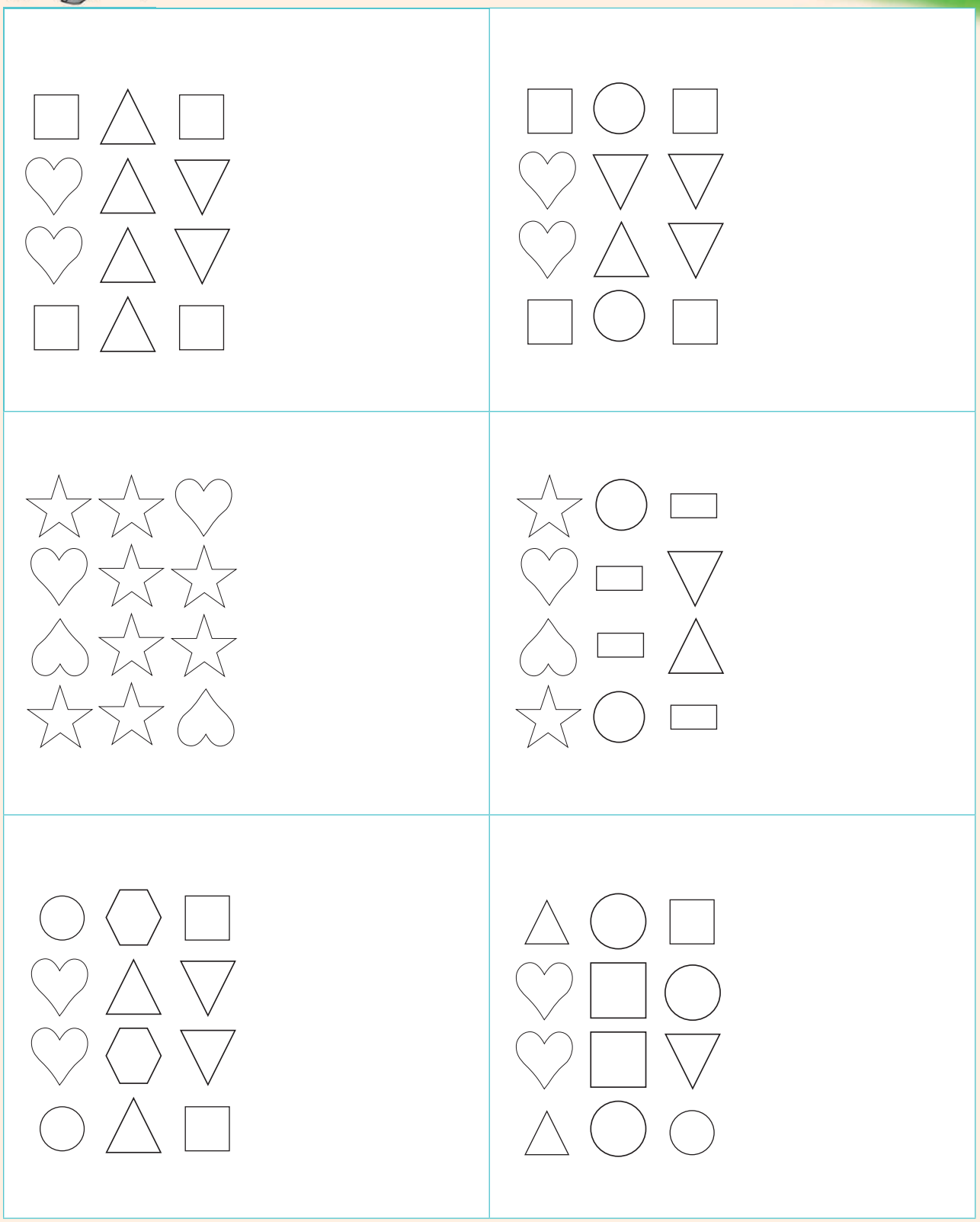

Teacher:
Sign:
Date:

11 12 13 14 15 16 17 18 19 20

Eng Gr 2 Num cut-outs.indd 135 2014/07/03 10:43 PM

Date:

More symmetry

1 Look at the pictures of the faces.
Does the one side of the face look the same as the other side?

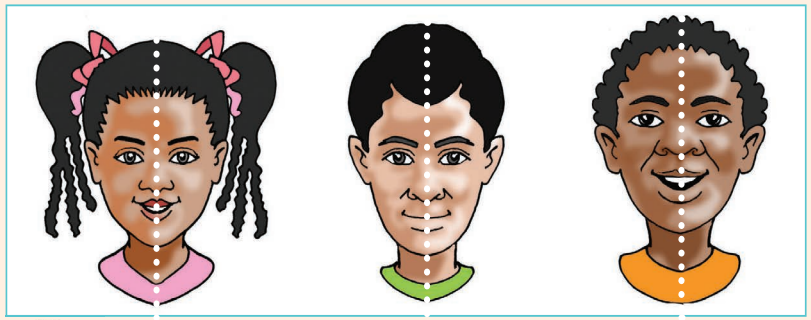

2 Draw a line so the one side of the face looks the same as the other side.

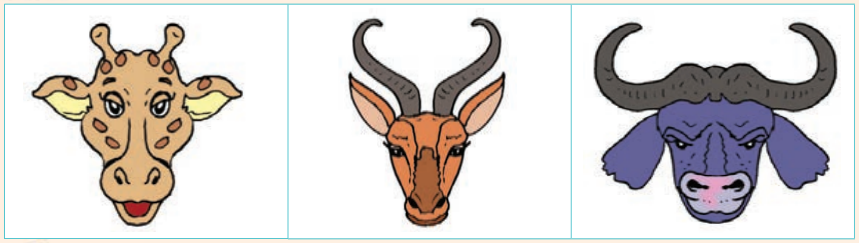

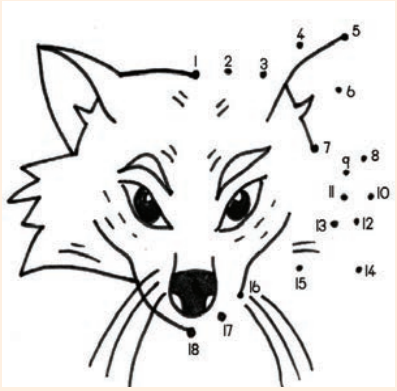

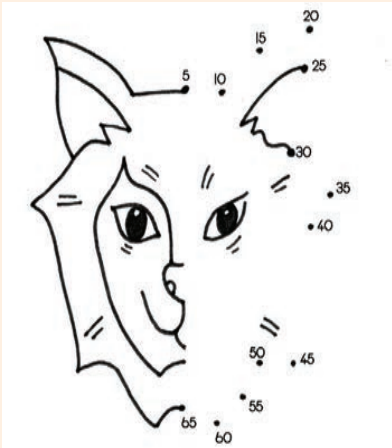

3 Draw the other side of the face.
The number patterns will help you.

4 Look at the pictures of the shapes. Does the one side of the insect look the same as the other side?

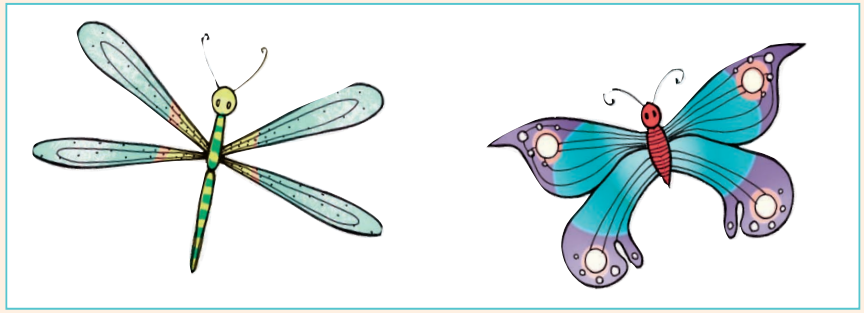

5 Draw a line so that the one side of the insect looks the same as the other side.

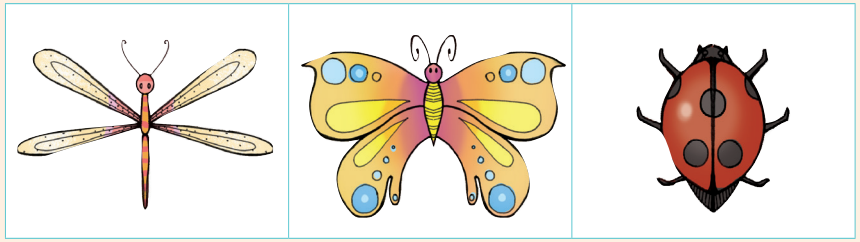

6 Draw the other side of the insects.

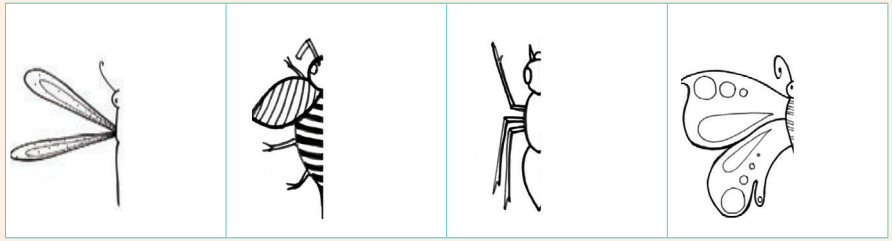

Teacher:
Sign:
Date:

Eng Gr 2 Num cut-outs.indd 136 2014/07/03 10:43 PM